Lines of symmetry

1

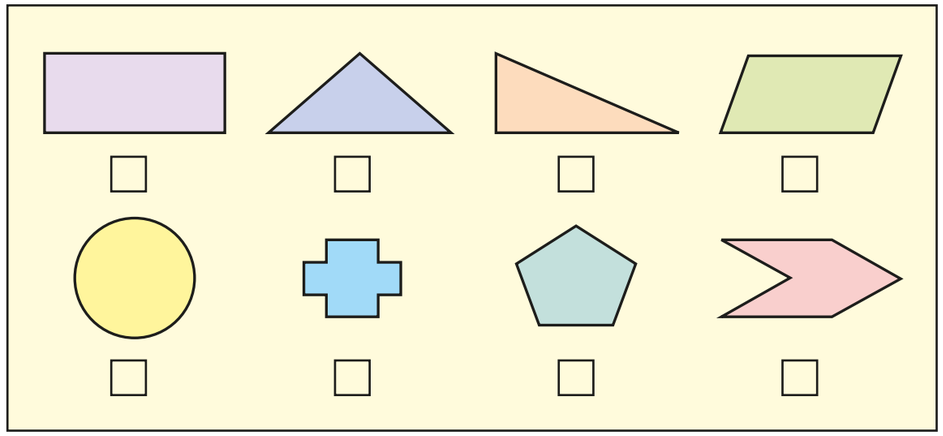

Tick the shapes that have at least one line of symmetry.

2

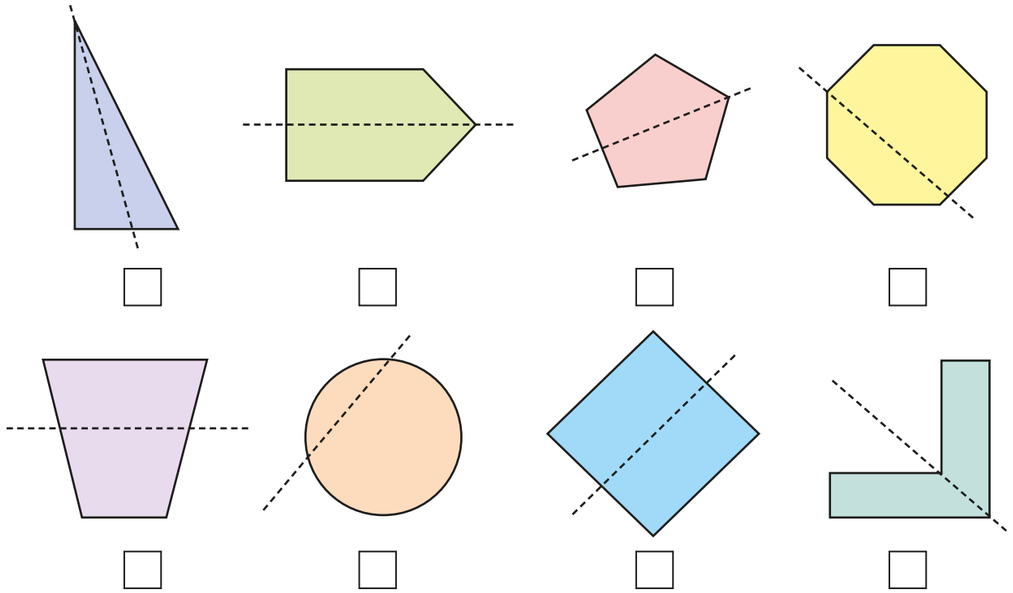

Tick the shapes that show a correct line of symmetry.

How did you know which shapes to tick?

3 Draw one line of symmetry on each shape.

a)

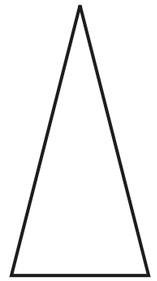

b)

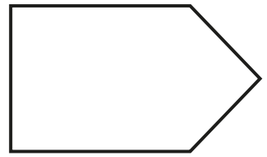

c)

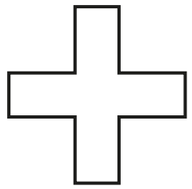

d)

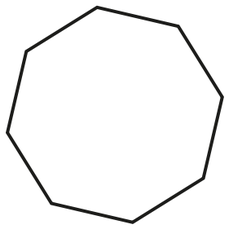

e)

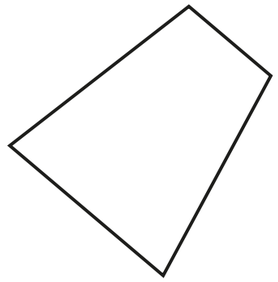

f)

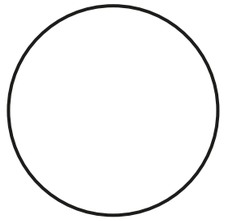

g)

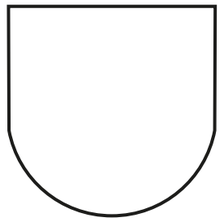

h)

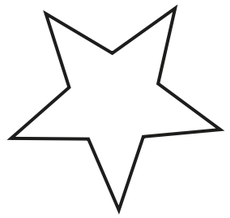

Is there more than one possible answer for each?

© White Rose Maths 2020

4

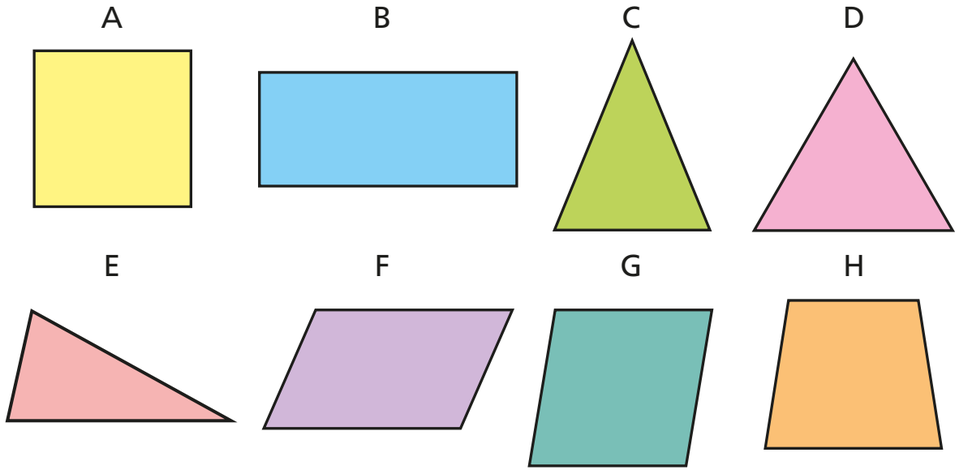

Sort the shapes into the table.

The first one has been done for you.

	1 line of symmetry	More than 1 line of symmetry	No lines of symmetry
Triangle			
Quadrilateral		A	

5

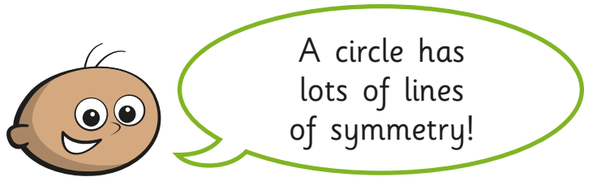

Tommy is folding a paper circle to find lines of symmetry.

Do you agree with Tommy? _____

Talk about it with a partner.

6

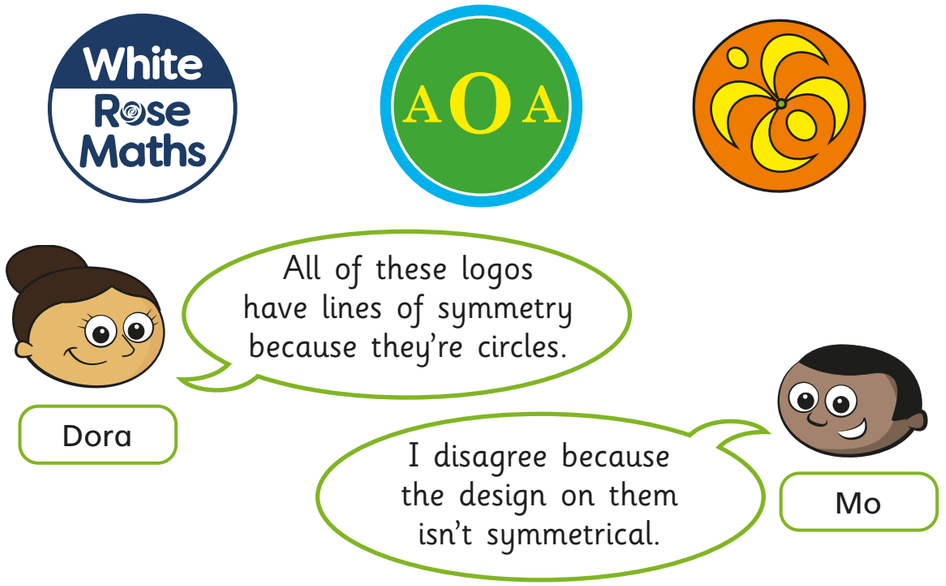

Here are 3 logos.

Who do you agree with? _____

Talk about it with a partner.

7 Shade a maximum of 8 squares to make a symmetrical shape.

Compare answers with a partner. How many different shapes can you make?

© White Rose Maths 2020