Form and solve equations and inequalities with unknowns on both sides

H

1 Mo has some sweets. He can share them between his x friends in two different ways.

7 sweets each with 2 left over or 6 sweets each with 7 left over.

a) Form and solve an equation to work out how many friends Mo is sharing his sweets between.

b) How many sweets does Mo have?

2

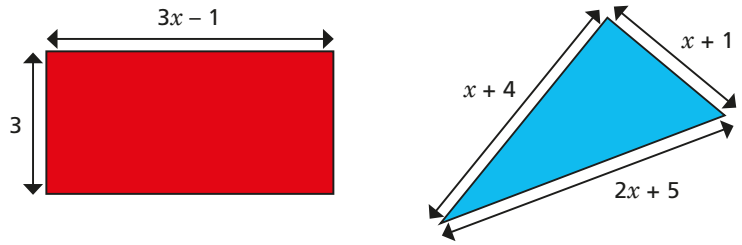

The red rectangle has a greater perimeter than the blue triangle.

Measurements are in centimetres.

a) Form and solve an inequality.

b) If the shortest side of the triangle has a length of 5 cm, what is the area of the rectangle?

3

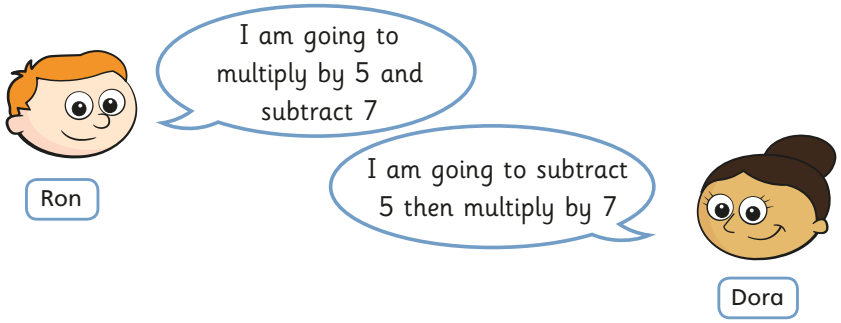

Ron, Dora and Whitney are thinking of the same number.

For what numbers will:

a) Ron have a greater result than Dora?

b) Ron have a smaller result than Dora?

c) Ron and Dora get the same result?

d)

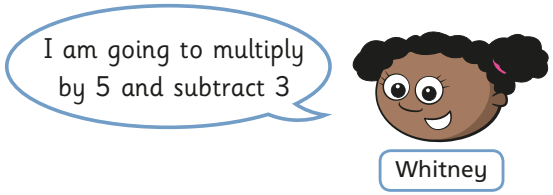

Explain why Ron and Whitney cannot get the same result.

4

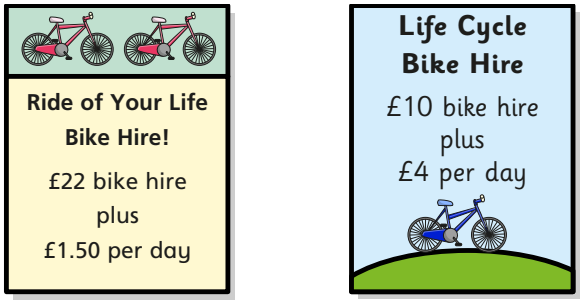

Nijah wants to hire a bike.

She has found two companies with different offers.

a) Form and solve an inequality to find the range of days Life Cycle has the better offer for.

b) Explain why the two companies will never be the same price.

© White Rose Maths 2019

For what numbers will:

a) Ron have a greater result than Dora?

b) Ron have a smaller result than Dora?

c) Ron and Dora get the same result?

d)

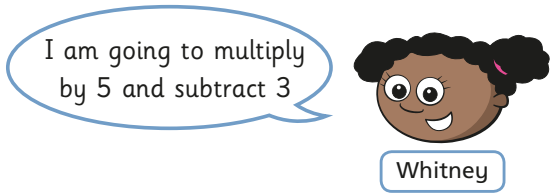

Explain why Ron and Whitney cannot get the same result.

4

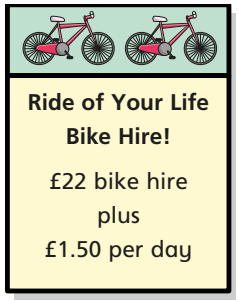

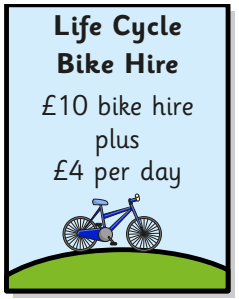

Nijah wants to hire a bike.

She has found two companies with different offers.

a) Form and solve an inequality to find the range of days Life Cycle has the better offer for.

b) Explain why the two companies will never be the same price.

5 This fraction is made from two expressions.

$$\frac{3x + 5}{7x - 3}$$

For what values of x will the fraction be:

a) greater than 1?

b) less than 1?

6

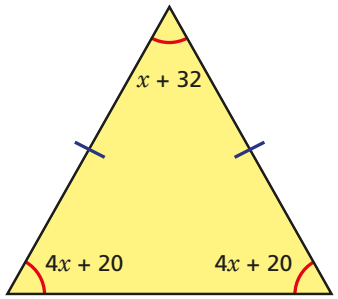

Here is a triangle.

Does the triangle contain an obtuse angle?

Explain your reasoning.

7

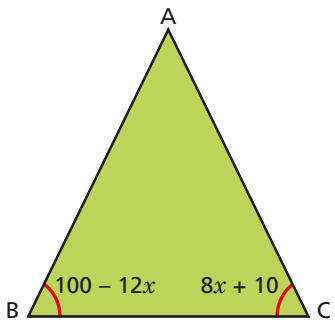

Here is a triangle.

a) Work out the value of x.

What assumption have you made?

b) In fact, ∠ABC > ∠ACB.

Work out all of the possible integer values of x.

© White Rose Maths 2019