1

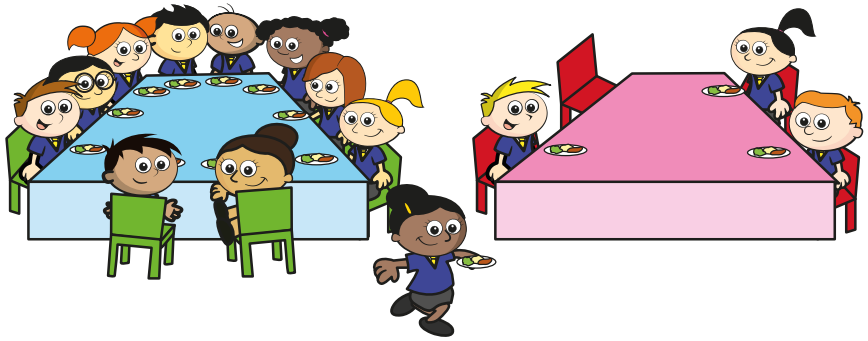

a) There are 13 children sitting down.

One more child sits down.

How many children are sitting down now?

b)

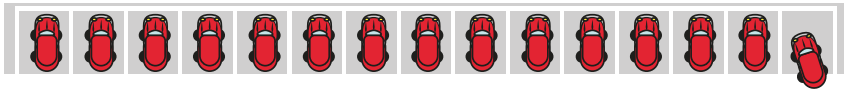

There are 15 cars in a car park.

One car leaves.

How many cars are in the car park now?

What is the same about your answers?

2 Colour these numbers on the track.

- One less than 19
- One more than 14
- One more than 11

10	11	12	13	14	15	16	17	18	19	20

3

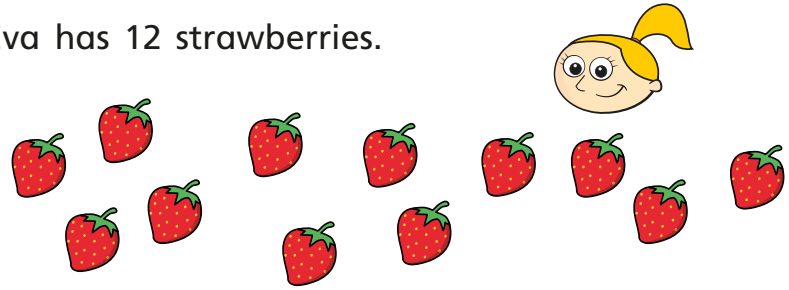

Eva has 12 strawberries.

Her sister gives her one more strawberry.

How many strawberries does Eva have now?

© White Rose Maths 2019

2 Colour these numbers on the track.

- One less than 19
- One more than 14
- One more than 11

10	11	12	13	14	15	16	17	18	19	20

3

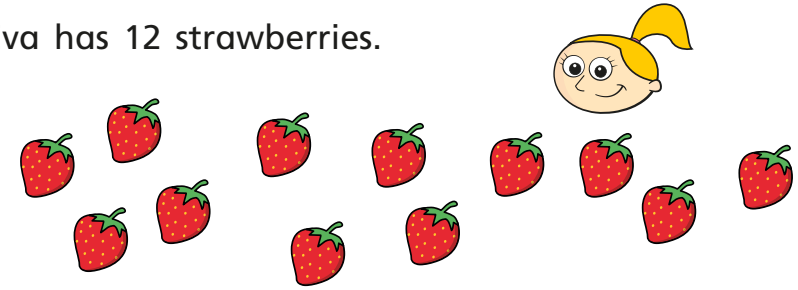

Eva has 12 strawberries.

Her sister gives her one more strawberry.

How many strawberries does Eva have now?

4 Complete the sentences.

a) One more than 17 is ☐

b) One less than twenty is _____.

c) One less than 1 ten and 5 ones is ☐

5 Complete the sentences.

a) ☐ is one less than 19

b) ☐ is one more than 11

c) 1 ten and 7 ones is one _____ than 16

6 How many ways can you complete the sentence?

One less than ☐ is one more than ☐

© White Rose Maths 2019