1 Draw the next two shapes in each pattern.

a)

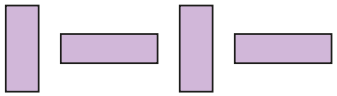

b)

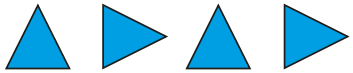

c)

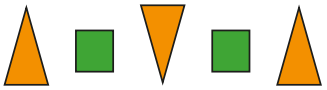

d)

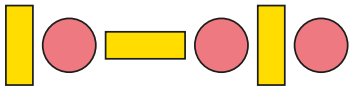

2 Tick the missing shape for each pattern.

a)

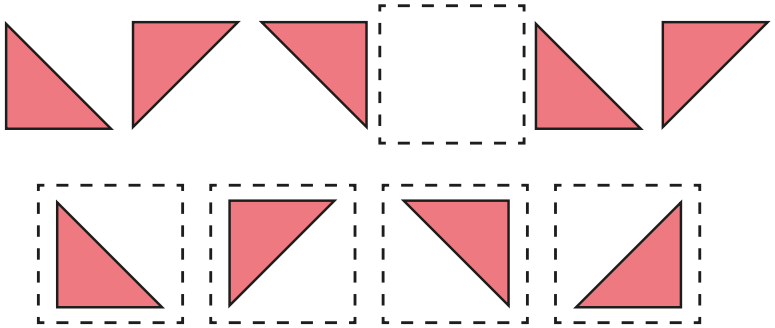

b)

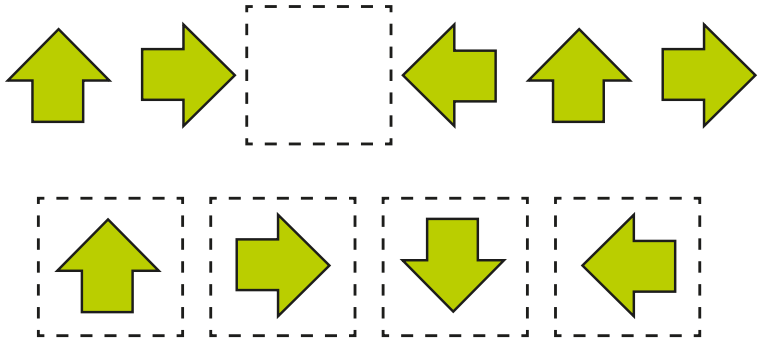

c)

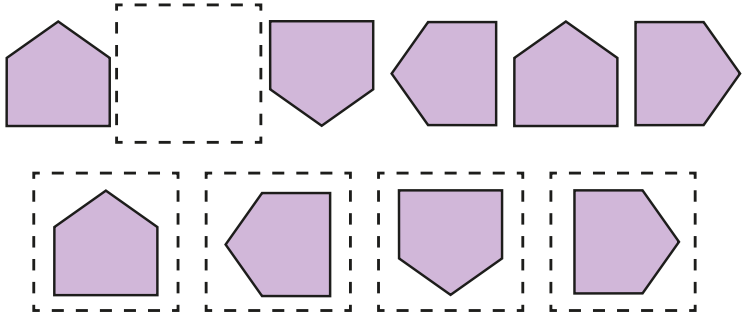

What is the turn in each pattern?

Talk about it with a partner.

3 Describe the turn in each pattern.

a)

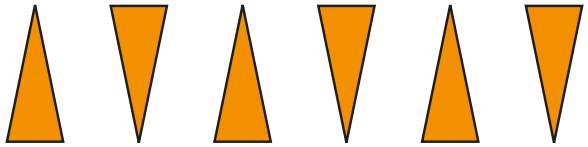

b)

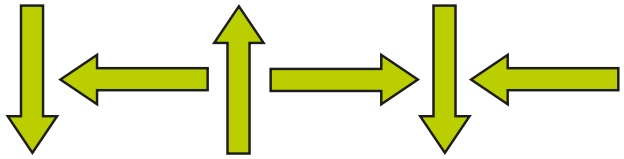

c)

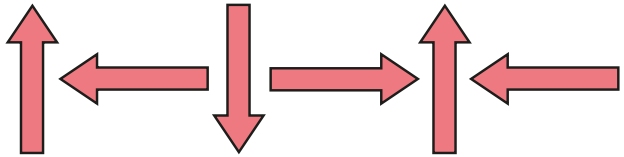

© White Rose Maths 2020

c)

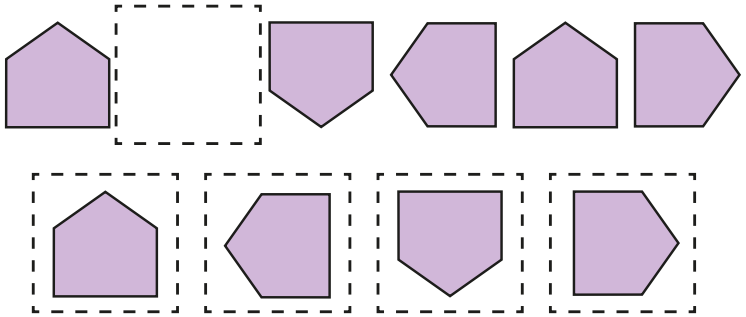

What is the turn in each pattern?

Talk about it with a partner.

3 Describe the turn in each pattern.

a)

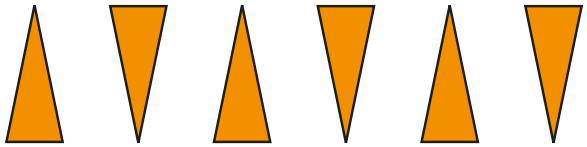

b)

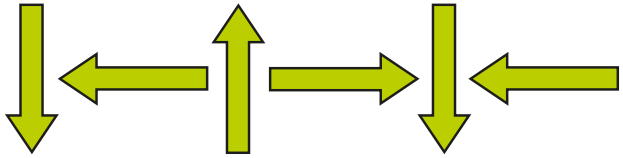

c)

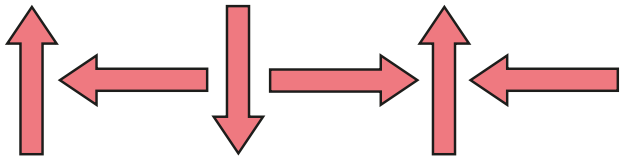

4

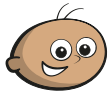

Tommy is describing a pattern.

The first shape is a triangle and it turns a quarter turn clockwise each time.

Draw the first five shapes in Tommy's pattern.

Compare answers with a partner.

5

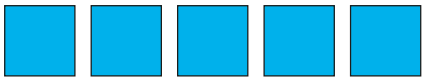

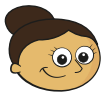

Dora, Eva, Amir and Ron are describing a pattern.

Dora

The square does not turn at all each time.

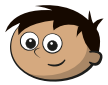

Amir

The square turns a quarter turn each time.

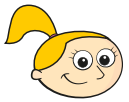

Eva

The square turns a half turn each time.

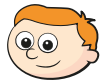

Ron

The square turns a three-quarter turn each time.

Who do you agree with?

Talk about it with a partner.

© White Rose Maths 2020