1

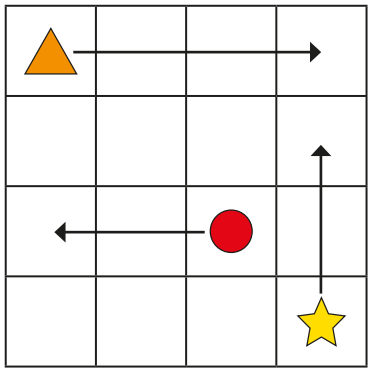

The arrows show where the shapes are moving to on the grid.

Use the word bank to help you complete the sentence for each shape.

up left right

The _____ is moving ☐ squares _____.

2

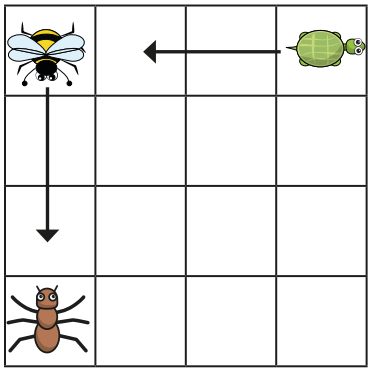

The arrows show where the animals are moving to on the grid.

a) Use the word bank to help you complete the sentence for each animal.

backwards forwards

The _____ is moving ☐ squares _____.

b) Draw an arrow to show the ant moving 3 squares to the right.

c) Does it matter which way the animals are facing?

3 Annie, Teddy and Amir are moving on a grid.

Teddy	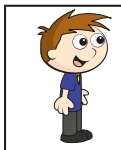		cinema	school
Annie	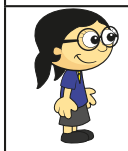			
Amir	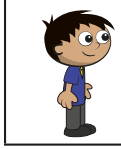		park	shop

© White Rose Maths 2020

a) Use the word bank to help you complete the sentence for each animal.

backwards forwards

The _____ is moving ☐ squares _____.

b) Draw an arrow to show the ant moving 3 squares to the right.

c) Does it matter which way the animals are facing?

3 Annie, Teddy and Amir are moving on a grid.

Teddy	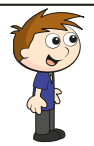		cinema	school
Annie	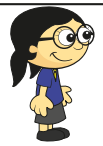			
Amir	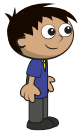		park	shop

a) Amir moves 2 squares forwards.

Where does Amir end up?

b) Annie moves 3 squares forwards and 2 squares left.

Where does she end up?

c) Teddy needs to get to the shop.

How could he get there?

4

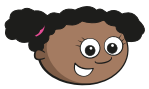

Whitney and Tommy are describing movement.

Whitney

The ant is moving 2 squares up.

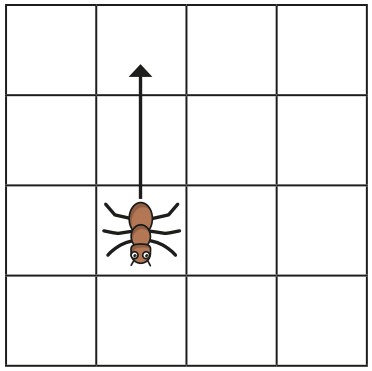

The ant is moving 2 squares backwards.

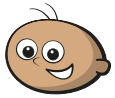

Tommy

Who do you agree with?

Talk about it with a partner.

© White Rose Maths 2020