1

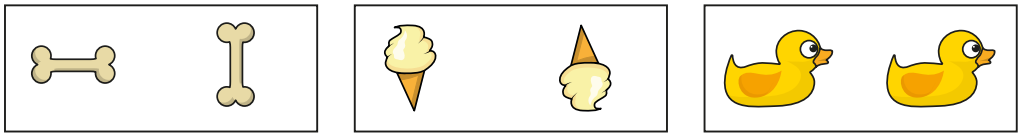

Match the picture to the turn.

full turn | half turn | quarter turn

2

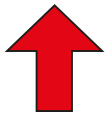

First, the arrow is pointing up.

Then, it turns half a turn.

a) Draw to show what the arrow looks like now.

b) Complete the sentence.

Now, the arrow is pointing _____.

3

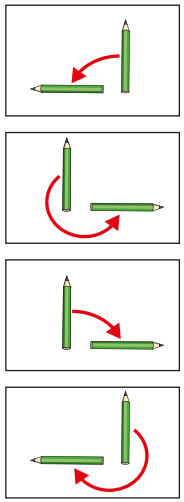

Match the picture to the turn.

quarter turn clockwise
quarter turn anticlockwise
three-quarter turn clockwise
three-quarter turn anticlockwise

4

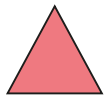

Draw to show what the triangle will look like after each turn.

a) A quarter turn clockwise.

b) A three-quarter turn anticlockwise.

What do you notice?

5

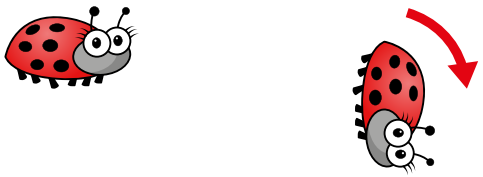

Choose words from the word bank to complete the sentence for each picture.

quarter | half | three-quarter

clockwise | anticlockwise

The _____ has turned a

_____ turn _____.

a) **before** **after**

© White Rose Maths 2020

4

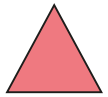

Draw to show what the triangle will look like after each turn.

a) A quarter turn clockwise.

b) A three-quarter turn anticlockwise.

What do you notice?

5 Choose words from the word bank to complete the sentence for each picture.

quarter | half | three-quarter

clockwise | anticlockwise

The _____ has turned a

_____ turn _____.

a)

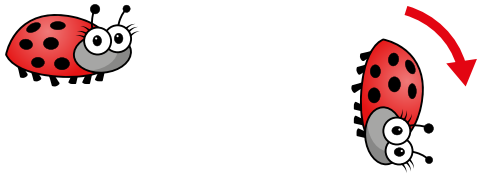

before **after**

b)

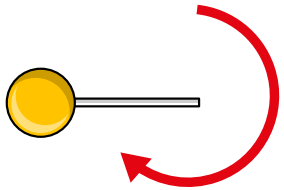

before **after**

c)

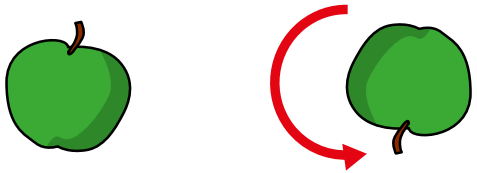

before **after**

6

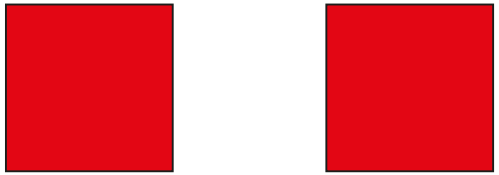

A square has been turned.

before **after**

Complete the sentence.

The square has turned a _____

turn _____.

Is there more than one answer?

© White Rose Maths 2020