Telling time to 5 minutes

1 Complete the table.

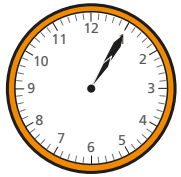	5 past 1
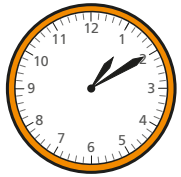	☐ past 1
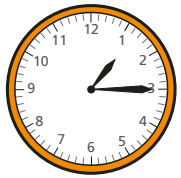	
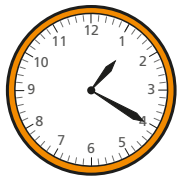	
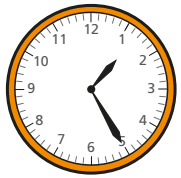	
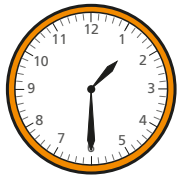	

2 Complete the table.

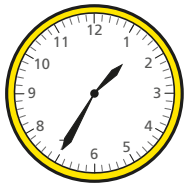	25 to 2
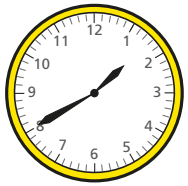	☐ to 2
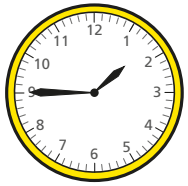	
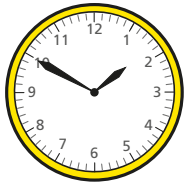	
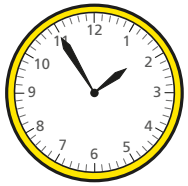	
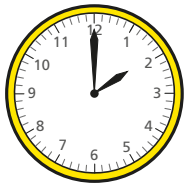	

© White Rose Maths 2020

2 Complete the table.

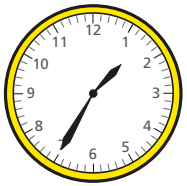	25 to 2
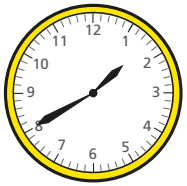	☐ to 2
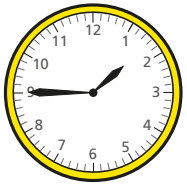	
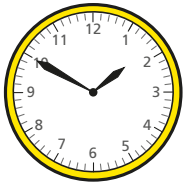	
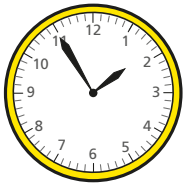	
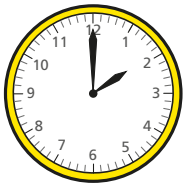	

3

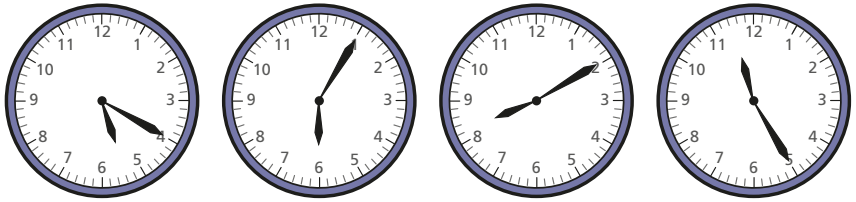

Write the time shown on each clock.

4

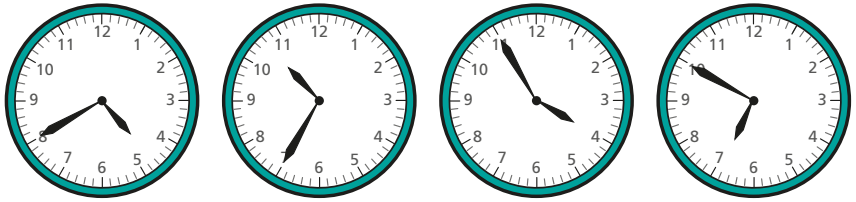

Write the time shown on each clock.

5

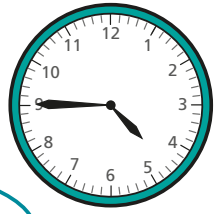

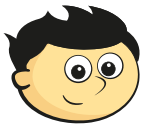

Jack and Mo read the time on the clock.

It is quarter to 5

Jack

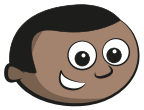

It is 15 minutes to 5

Mo

Who is correct?

How do you know?

6 Draw on a clock to show 25 minutes past 3

© White Rose Maths 2020