1

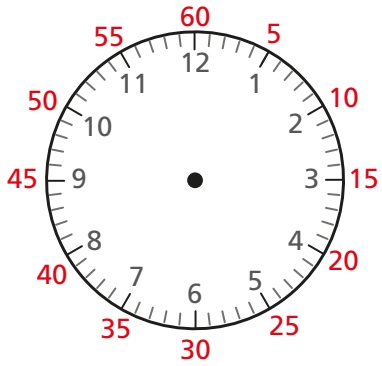

Complete the sentences.

You can use the clock to help you.

a) There are ☐ minutes in 1 hour.

b) There are ☐ minutes in half an hour.

c) There are ☐ minutes in quarter of an hour.

d) There are ☐ minutes in one and a half hours.

2 Complete the table.

60 minutes earlier	Time now	30 minutes later
3 o'clock	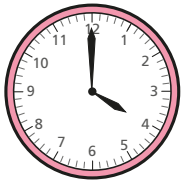	half past 4
	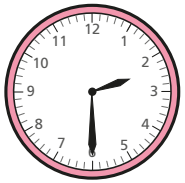	

60 minutes earlier	Time now	30 minutes later
	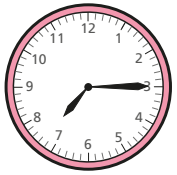	
	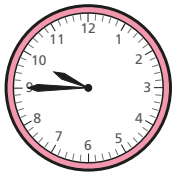	
	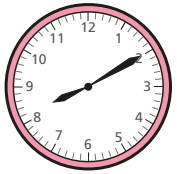	
	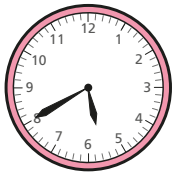	

3

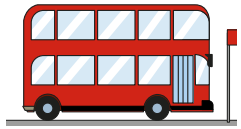

Annie and her mum take the bus to Gran's house.

The bus ride takes one hour.

a) What time will Annie and her mum arrive if the bus leaves at 9 o'clock?

b) Annie and her mum get the bus home.

They get off the bus at quarter to 2

What time did they get on the bus?

© White Rose Maths 2020

60 minutes earlier	Time now	30 minutes later
	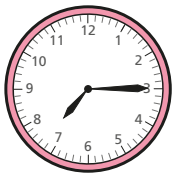	
	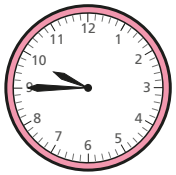	
	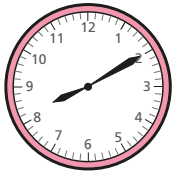	
	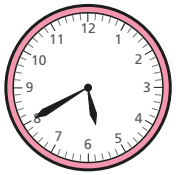	

3

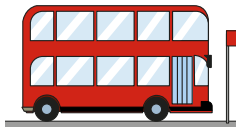

Annie and her mum take the bus to Gran's house.

The bus ride takes one hour.

a) What time will Annie and her mum arrive if the bus leaves at 9 o'clock?

b) Annie and her mum get the bus home.

They get off the bus at quarter to 2

What time did they get on the bus?

4

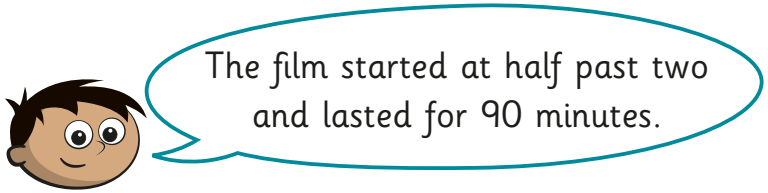

Amir went to the cinema.

What time did the film end?

5

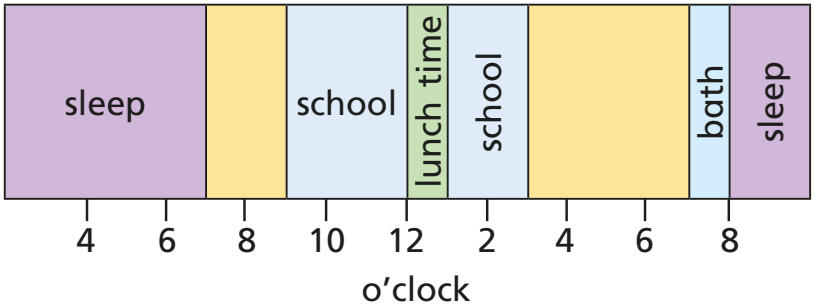

The bar model shows a section of Dexter's day.

a) What time did Dexter go to bed?

b) What time did Dexter get up?

c) What do you think Dexter did between 7 o'clock and 9 o'clock in the morning?

d) What was Dexter doing at 6 o'clock in the morning?

e) What could Dexter have been doing at 6 o'clock in the evening?

6 Work with a partner to draw a bar model showing your day.

© White Rose Maths 2020