


1 What is the mass of each object?


a)




b)



c)




2 How many grams does the ruler weigh?




3 What is the mass of each 3D shape?

a)




b)




4 What is the mass of each piece of fruit?

a)



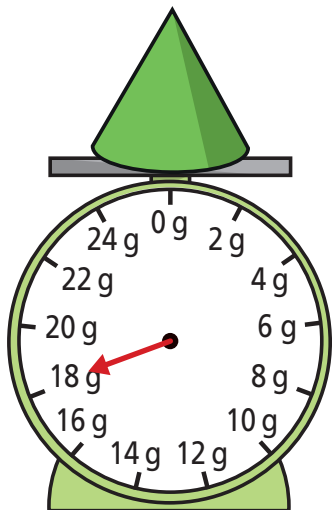
b)



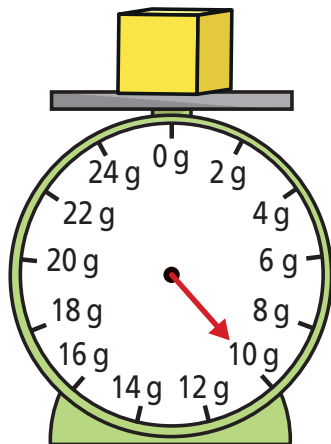
c) Which piece of fruit is heavier?

3 What is the mass of each 3D shape?

a)




b)




4 What is the mass of each piece of fruit?

a)




b)

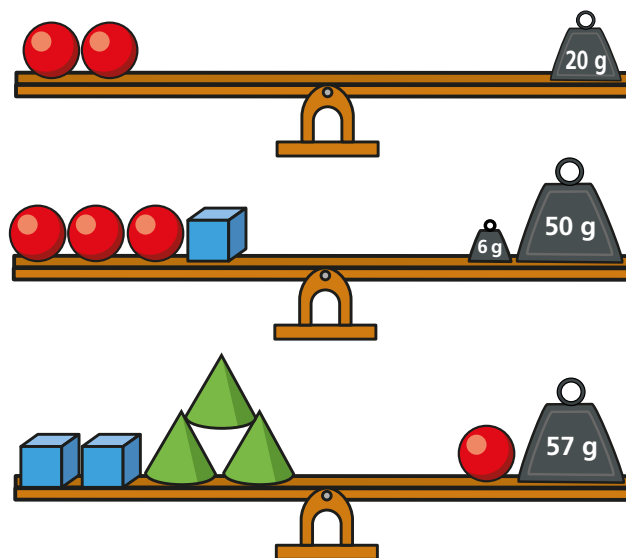


c) Which piece of fruit is heavier?

5 Estimate the mass of the apple.



6 Work out the mass of each 3D shape.



How did you work them out? Talk to a partner.