Divide by 3

1

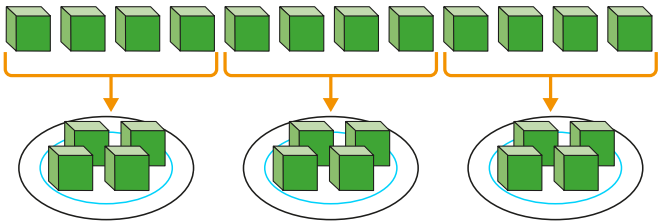

Complete the sentences.

There are 12 cubes.

There are ☐ plates.

Each plate has ☐ cubes.

12 divided into ☐ equal groups is ☐

2

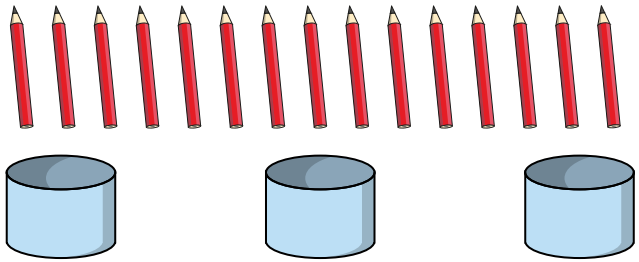

Mo has 15 pencils.

He shares them equally into 3 pots.

How many pencils will there be in each pot?

3 Divide 18 counters into groups of 3 counters.

Draw a picture to show what this would look like.

4

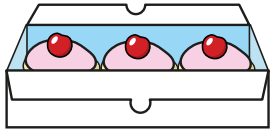

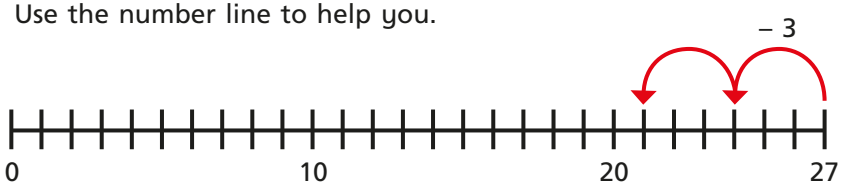

There are 27 cakes.

A box can hold 3 cakes.

How many boxes of 3 cakes can be filled?

Use the number line to help you.

5 Complete the bar model for the division 33 ÷ 3 = 11

33

Is there more than one way to do this?

6 Complete the division statements for each problem.

a) Esther has 21 balloons.

She puts them into 3 party bags.

How many balloons are in each party bag?

b) Nijah has 36 apples.

In each box there are 3 apples.

How many boxes are there?

c) 24 children stand in groups of 3

How many groups are there?

© White Rose Maths 2019

4

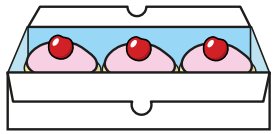

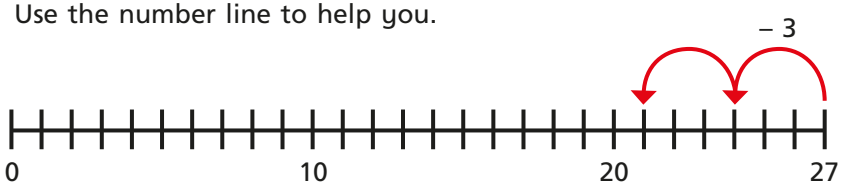

There are 27 cakes.

A box can hold 3 cakes.

How many boxes of 3 cakes can be filled?

Use the number line to help you.

5 Complete the bar model for the division 33 ÷ 3 = 11

33

Is there more than one way to do this?

6 Complete the division statements for each problem.

a) Esther has 21 balloons.

She puts them into 3 party bags.

How many balloons are in each party bag?

b) Nijah has 36 apples.

In each box there are 3 apples.

How many boxes are there?

c) 24 children stand in groups of 3

How many groups are there?

7

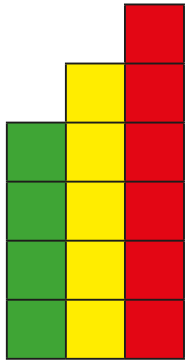

Numbers that follow each other when you count are called consecutive numbers.

Three consecutive numbers can form a staircase.

Here is 4, 5 and 6

When you add three consecutive numbers, the total can always be divided equally by 3

Is this statement correct?

Talk about it with a partner.

© White Rose Maths 2019