Multiply and divide by 6

1 Complete the sentences.

a)

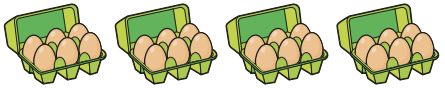

There are ☐ boxes.

There are ☐ eggs in each box.

There are ☐ eggs altogether.

b)

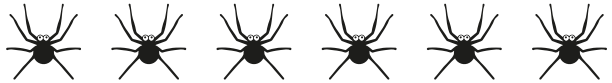

There are ☐ spiders.

There are ☐ legs on each spider.

There are ☐ legs altogether.

c)

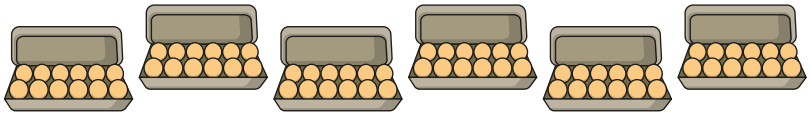

There are ☐ boxes.

There are ☐ eggs in each box.

There are ☐ eggs altogether.

2

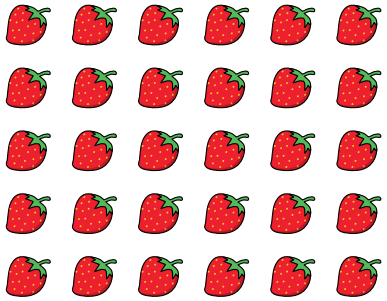

Rosie has 30 strawberries.

She shares them equally between 6 bowls.

a) Draw on the picture to show how Rosie shares the strawberries.

b) How many strawberries does Rosie put in each bowl?

3

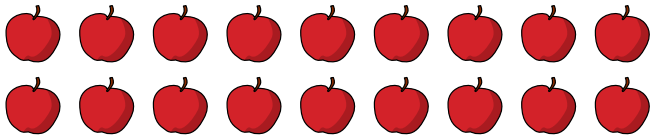

These apples are being put into bags of 6

How many bags are needed?

4

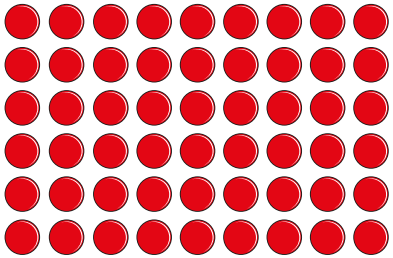

Write two multiplications and two divisions shown by the array.

© White Rose Maths 2019

2

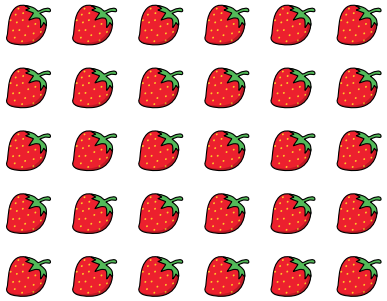

Rosie has 30 strawberries.

She shares them equally between 6 bowls.

a) Draw on the picture to show how Rosie shares the strawberries.

b) How many strawberries does Rosie put in each bowl?

3

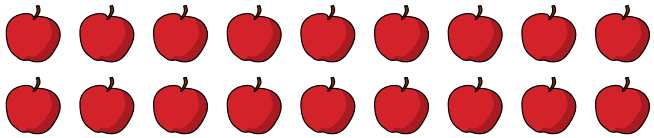

These apples are being put into bags of 6

How many bags are needed?

4

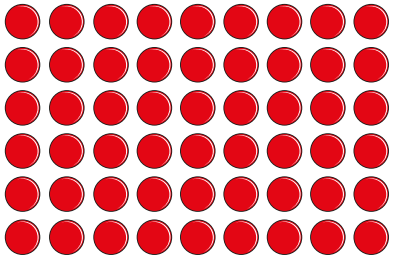

Write two multiplications and two divisions shown by the array.

5 A red ribbon is 6 cm long.

A yellow ribbon is 7 times as long as the red ribbon.

How long is the yellow ribbon?

6 There are 66 children sitting in rows.

There are 6 children in each row.

How many rows are there?

7

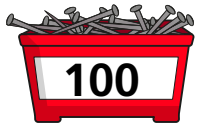

Nails come in boxes of 100

A crate holds 6 boxes.

A shop orders 4,800 nails.

How many **crates** does the shop order?

8

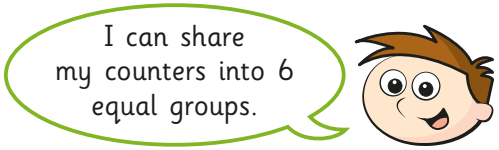

Teddy has an odd number of counters.

Do you agree with Teddy?

Why?

© White Rose Maths 2019