Multiply by 3

1 Complete the sentences.

Write an addition sentence and a multiplication sentence for each picture.

a)

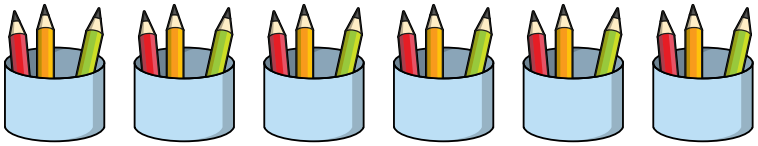

There are ☐ equal groups of ☐

b)

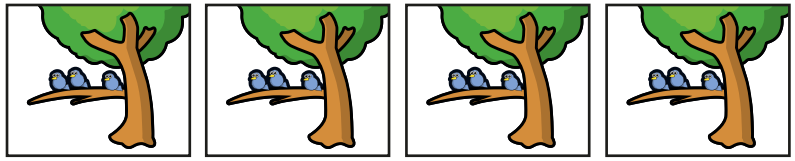

There are ☐ equal groups of ☐

c)

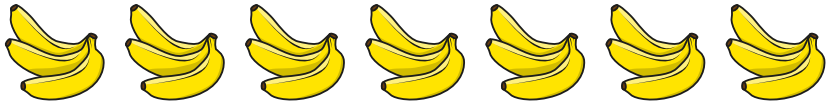

There are ☐ equal groups of ☐

Could you write the number sentences in a different way?

2 Write two multiplication sentences for each part of the question.

a)

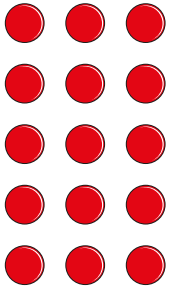

b)

3	3	3	3	3	3	3	3	3	3

3 Complete the diagram.

Number story	6 × 3 = 18	Bar model
Addition sentence		Draw it

4

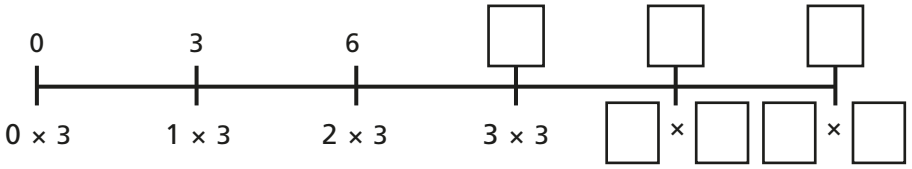

Complete the number line.

© White Rose Maths 2019

2 Write two multiplication sentences for each part of the question.

a)

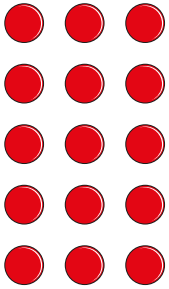

b)

3	3	3	3	3	3	3	3	3	3

3 Complete the diagram.

Number story	6 × 3 = 18	Bar model
Addition sentence		Draw it

4

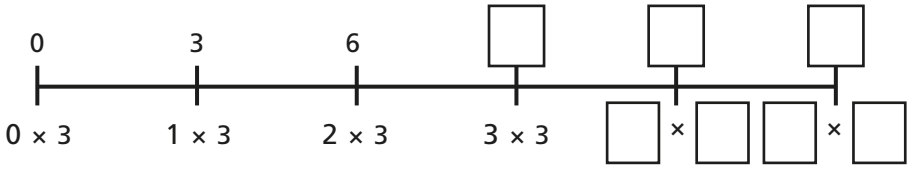

Complete the number line.

5

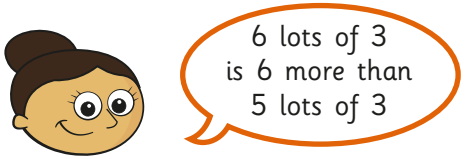

Do you agree with Dora?

Explain why.

6

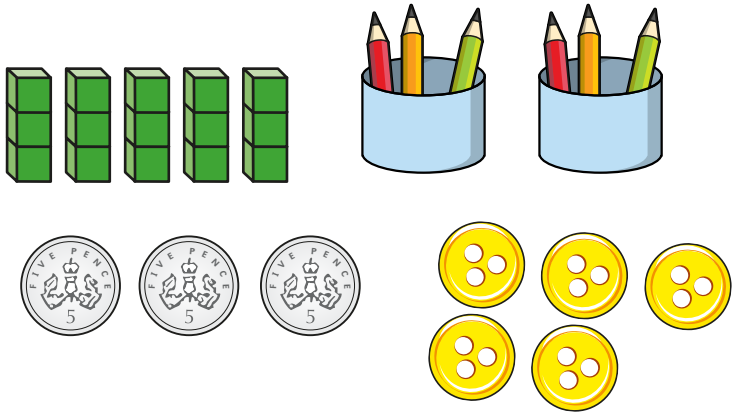

Which is the odd one out?

Tick your answer.

Explain your answer.

Is there more than one answer?

© White Rose Maths 2019