Number Activity Pack

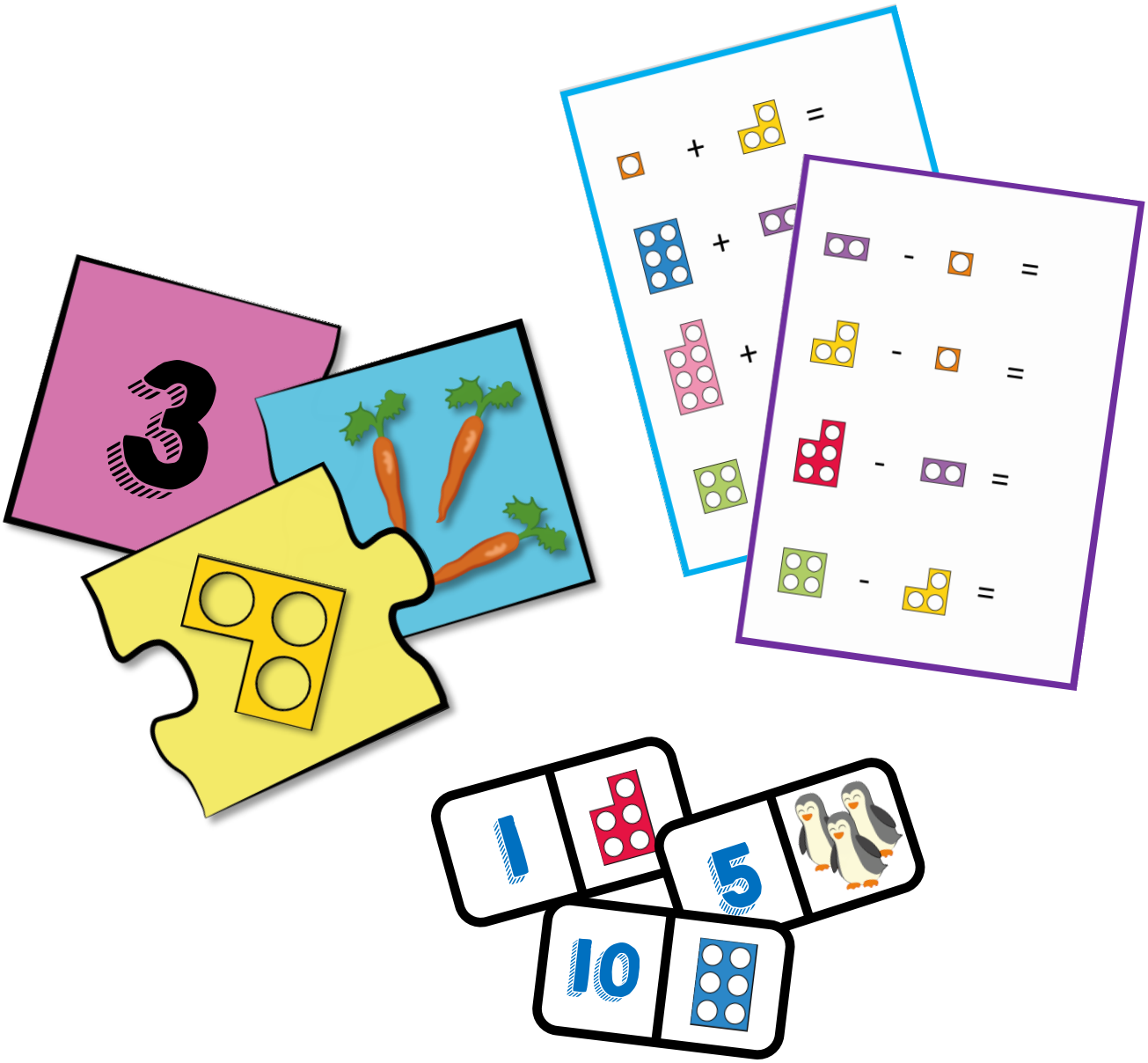

EYFS home learning

EC Primary

Counting dominoes

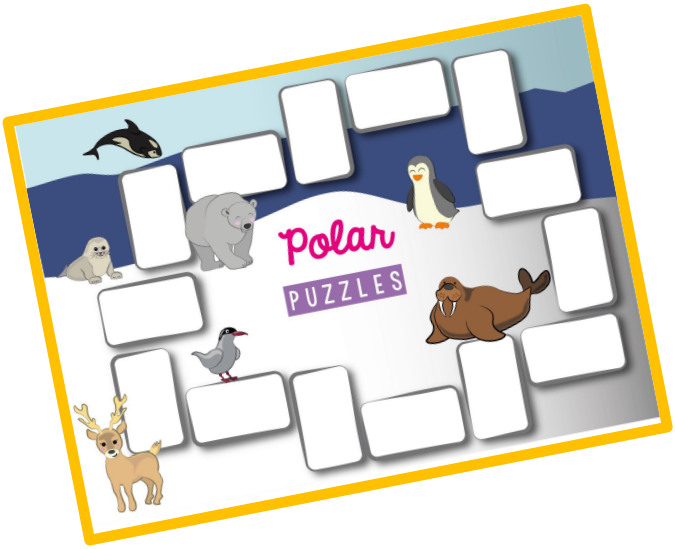

Print the game board on A4 or A3 paper.

The bigger the better!

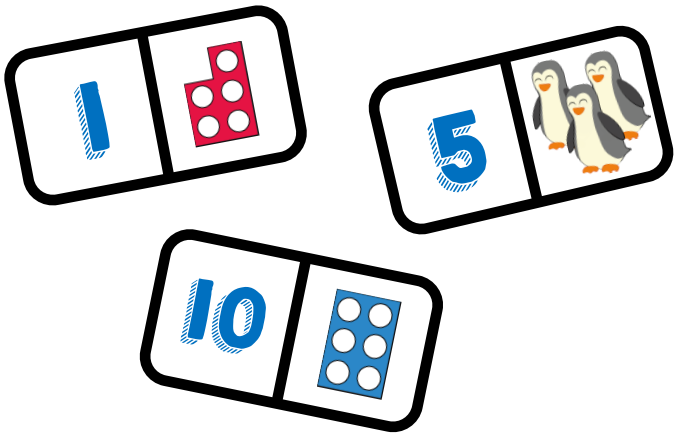

Cut out the dominoes at the same scale as the game board.

Match the dominoes to complete the loop.

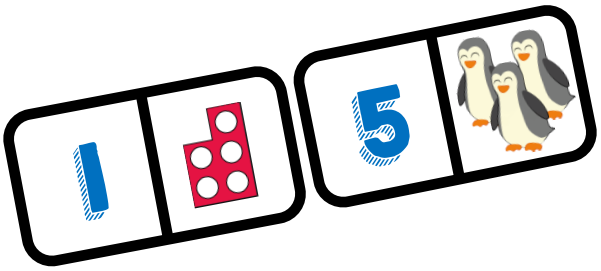

IA

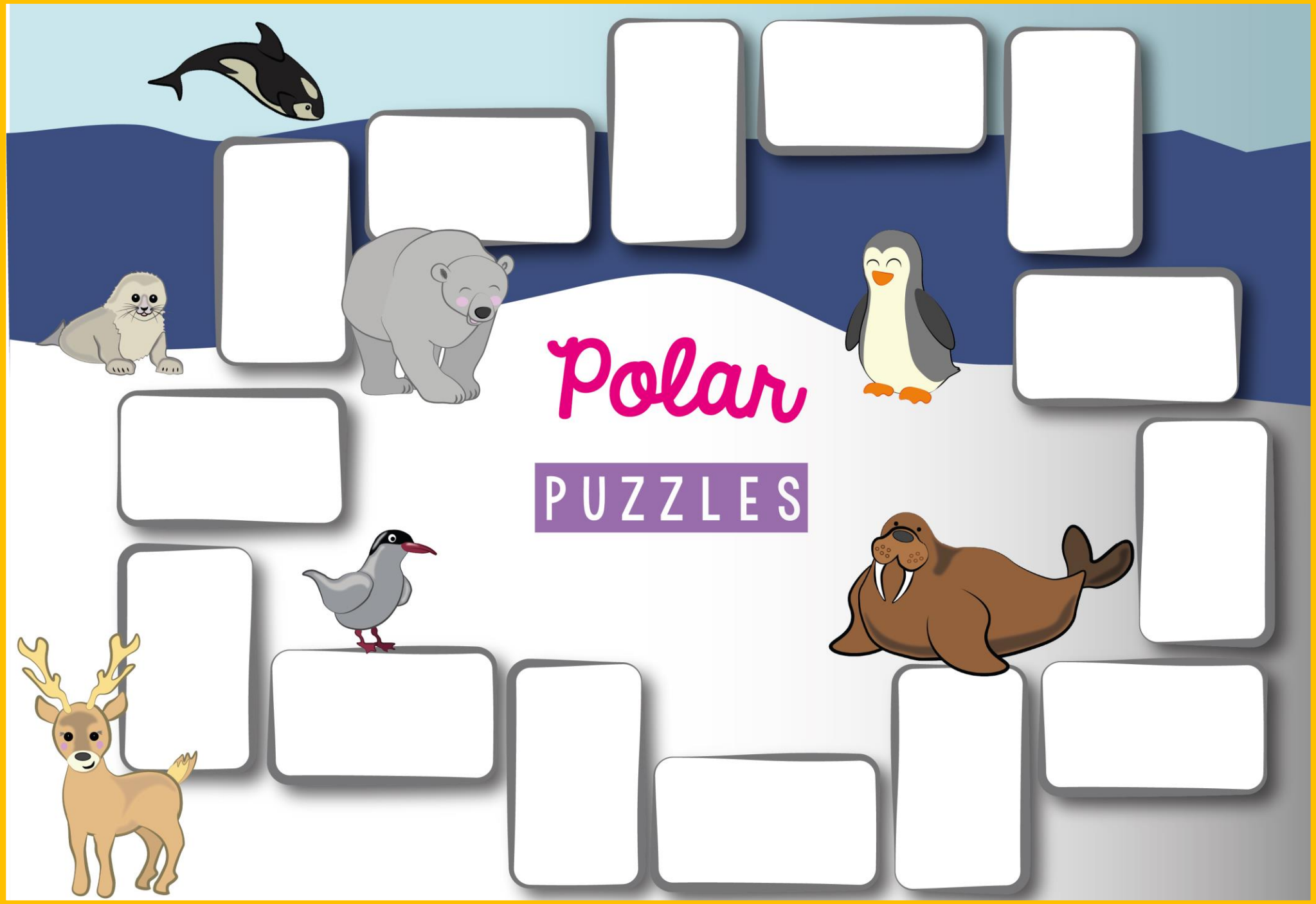
Polar
PUZZLES

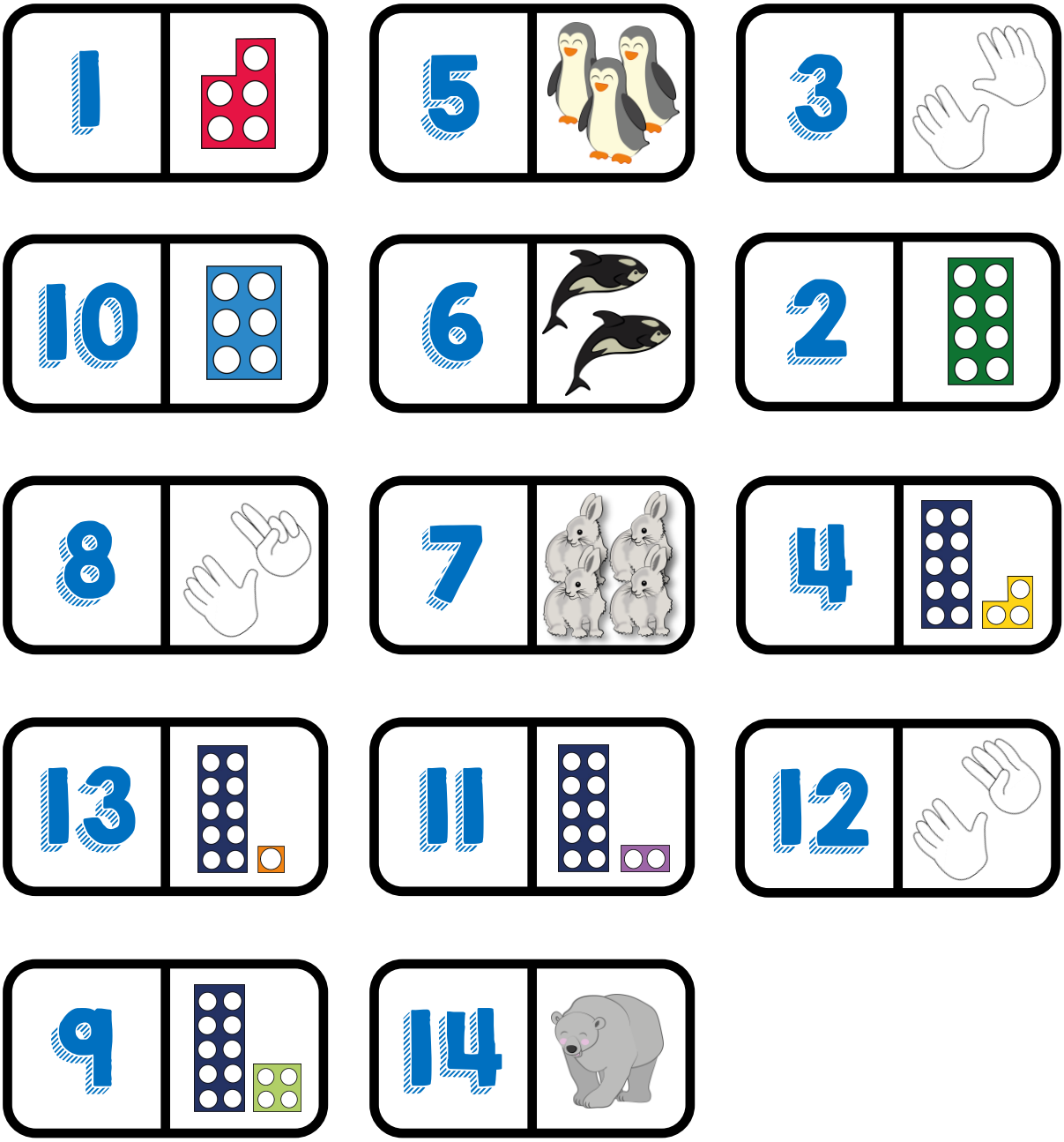

IA

Polar
PUZZLES
1
2
3
4
5
6
7
8
9
10
11
12
13
14

Counting jigsaw

1-12

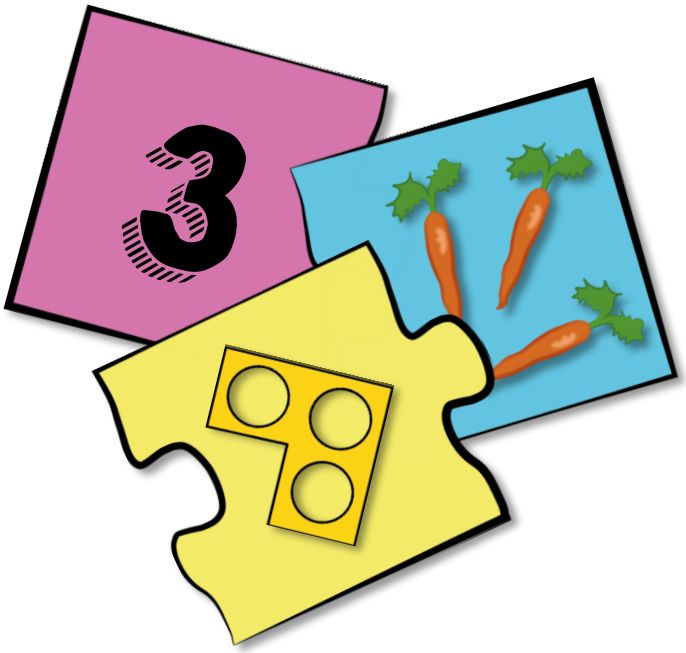

Cut and stick or laminate and reuse

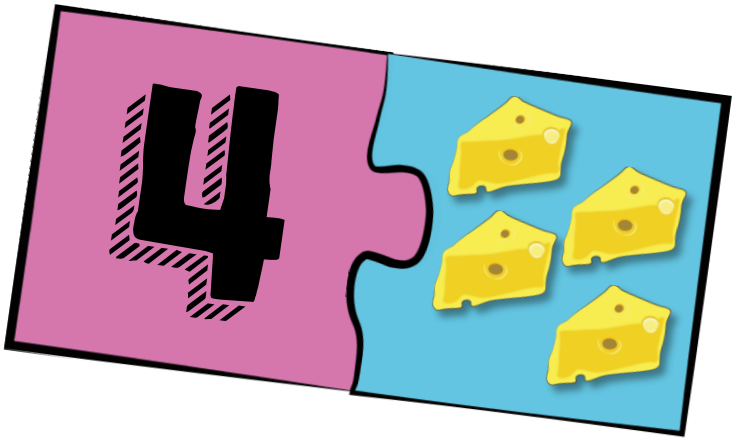

Make 2 or 3 piece jigsaws

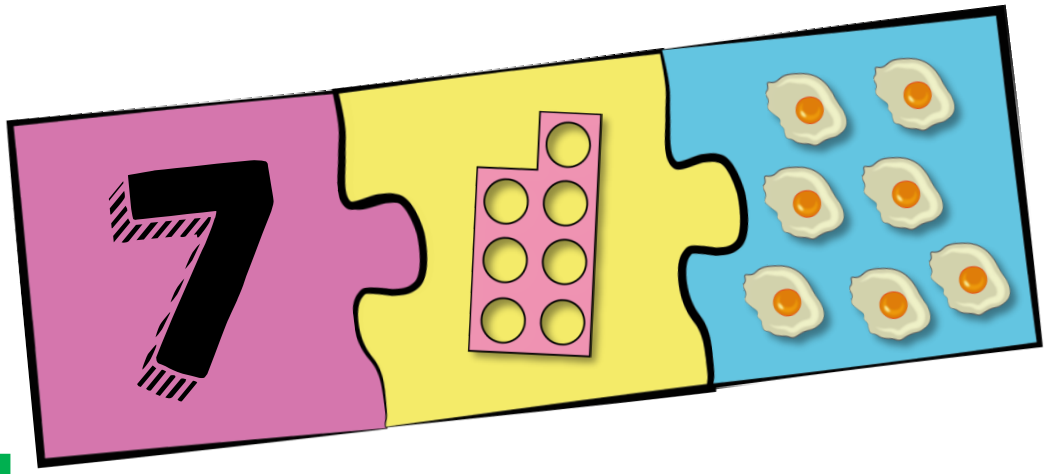

2 A

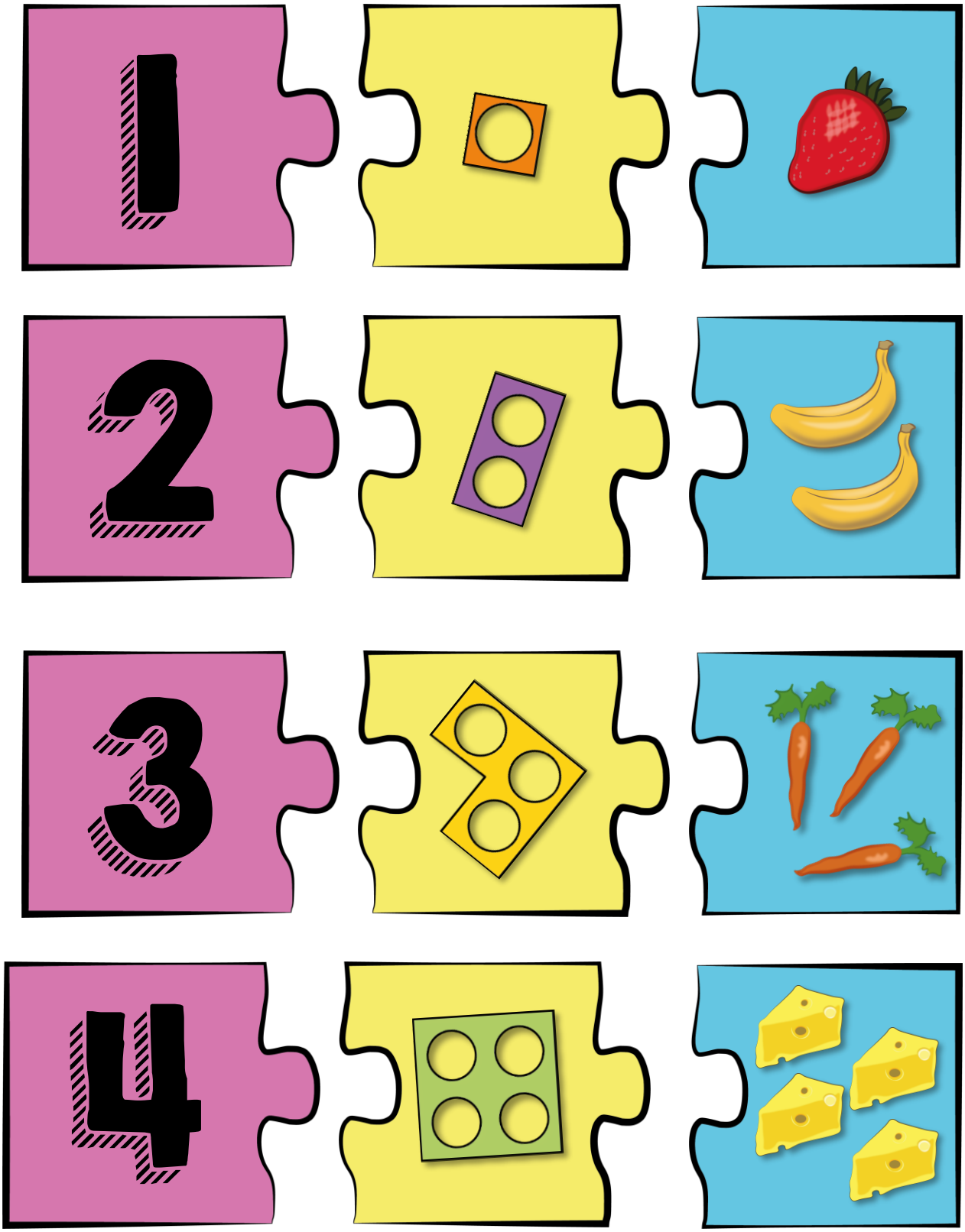

2 A

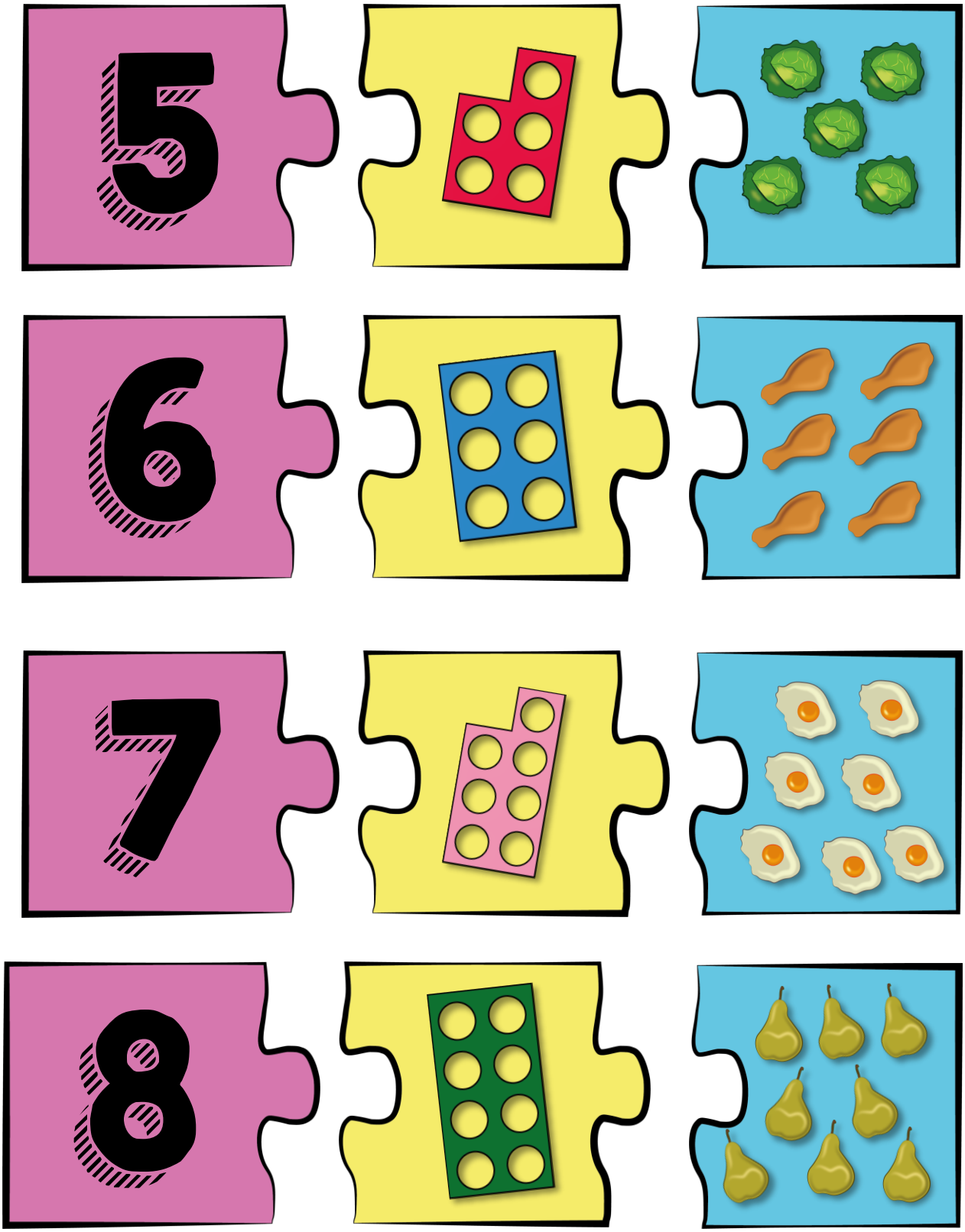
5
6
7
8

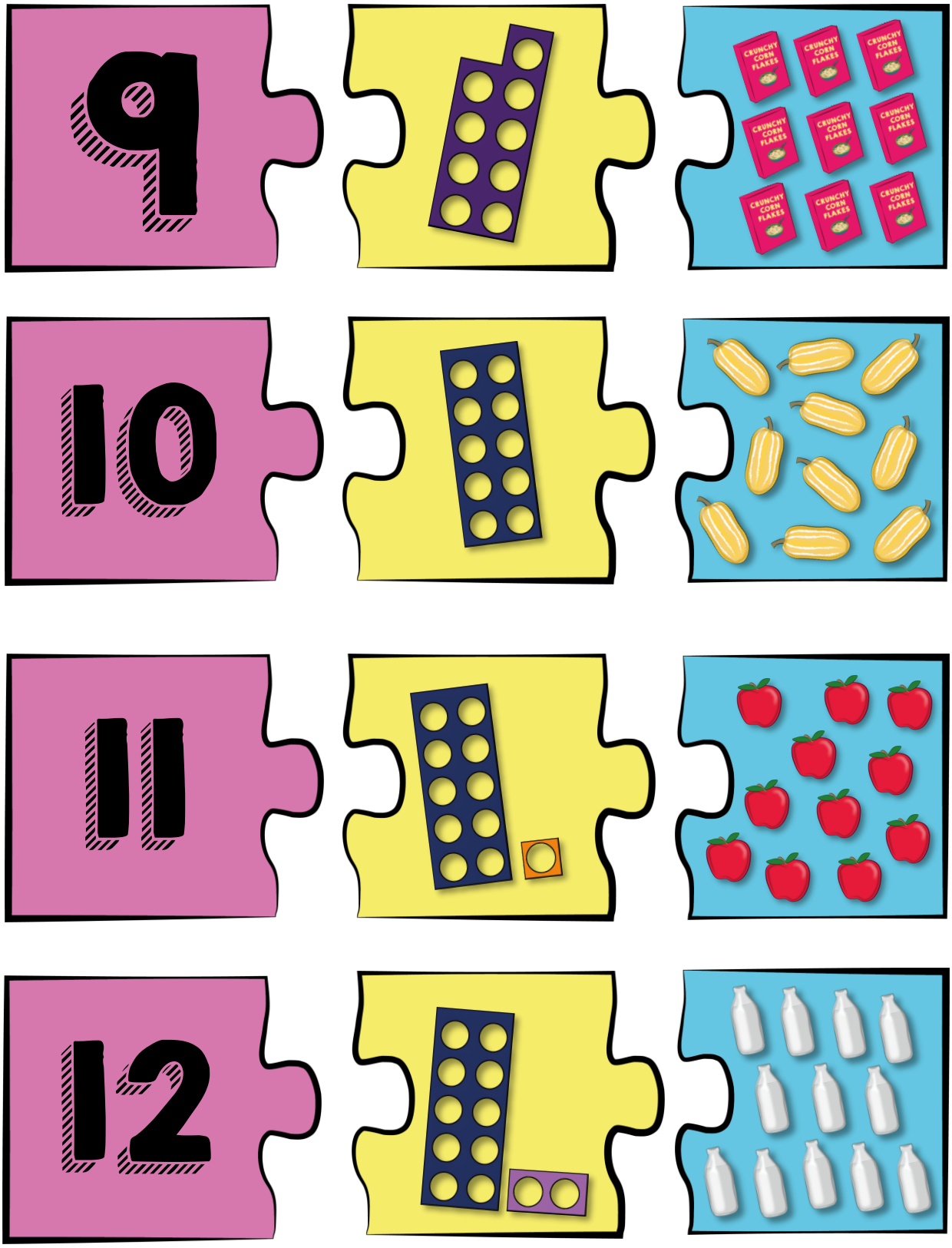
9
CRUNCHY CORN FLAKES
10
11
12

How many dino eggs?

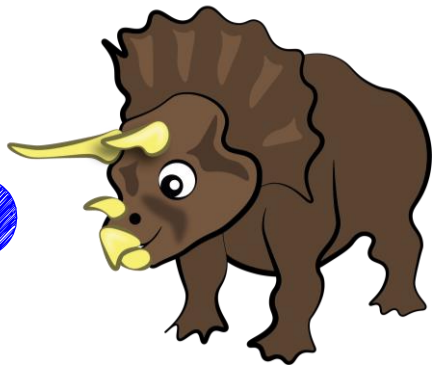

Activity 1

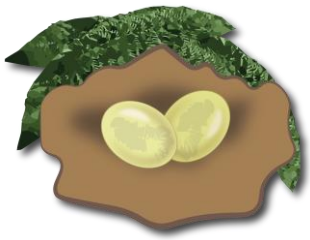

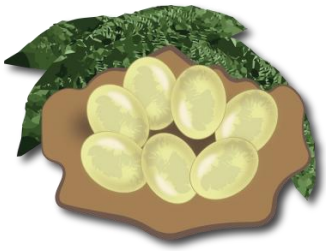

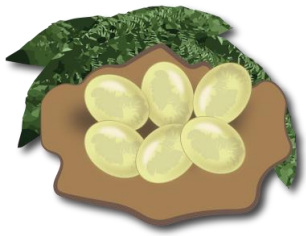

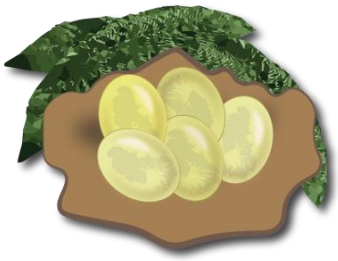

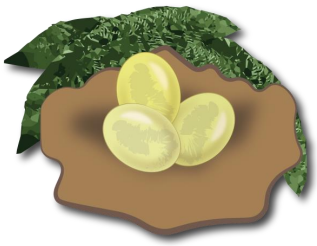

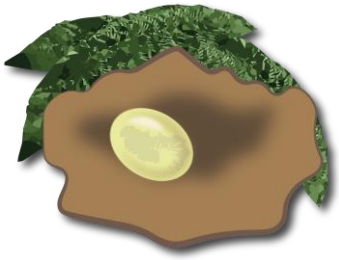

5	3	6	1	2	7

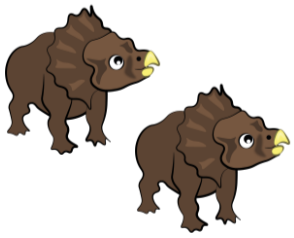

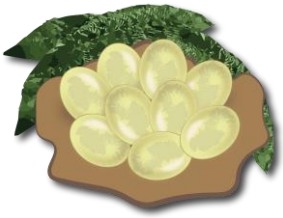

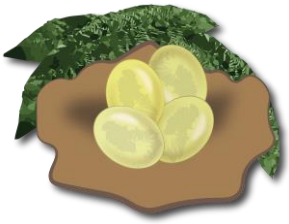

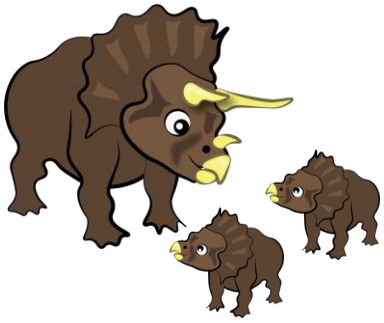

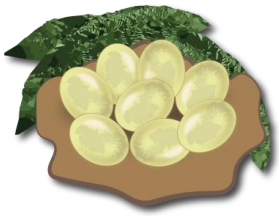

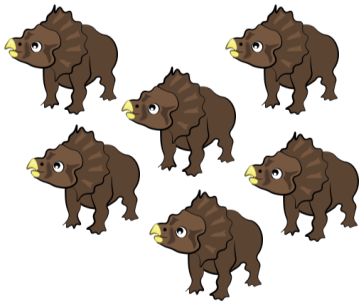

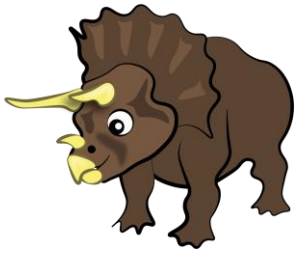

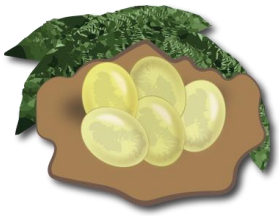

3	5	8	9
1	6	4	2

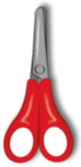

3 A

How many acorns?

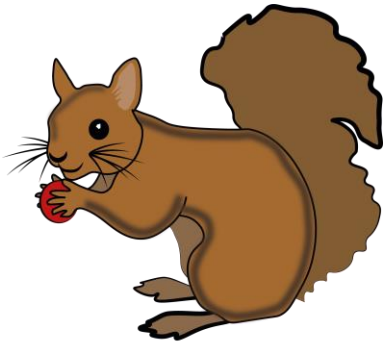

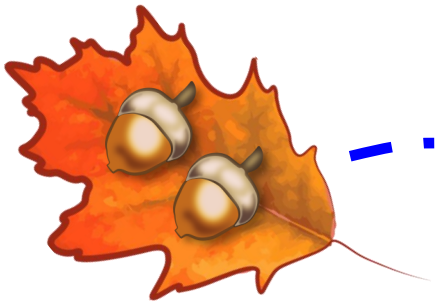

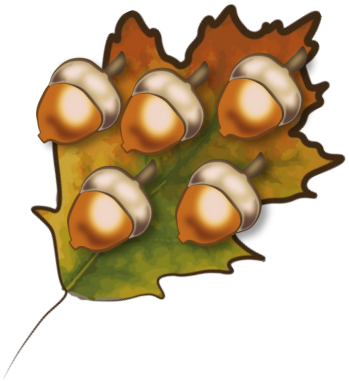

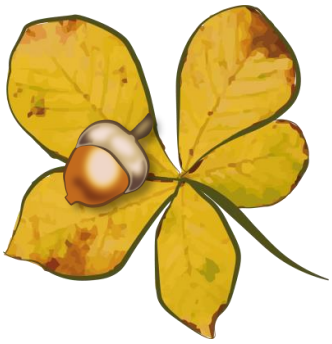

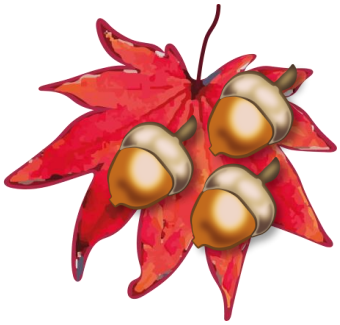

3

1

5

2

4 A

Draw a line to match to the correct number

How many acorns?

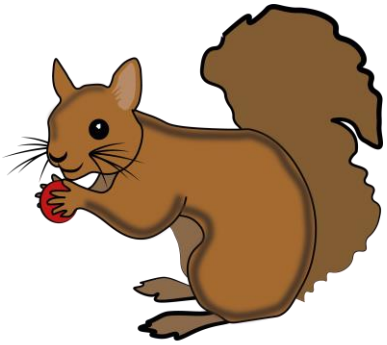

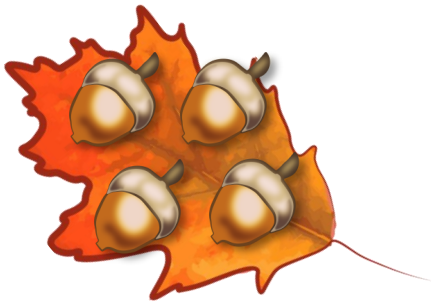

2

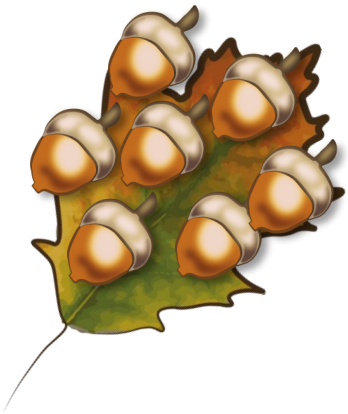

6

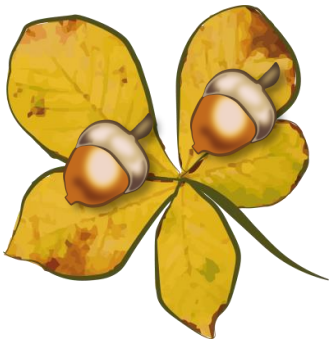

4

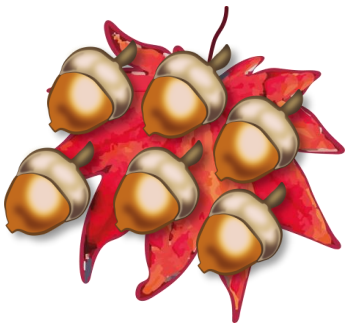

7

4 A

Draw a line to match to the correct number

How many acorns?

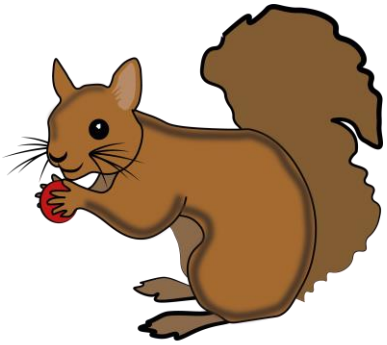

Colour the correct amount

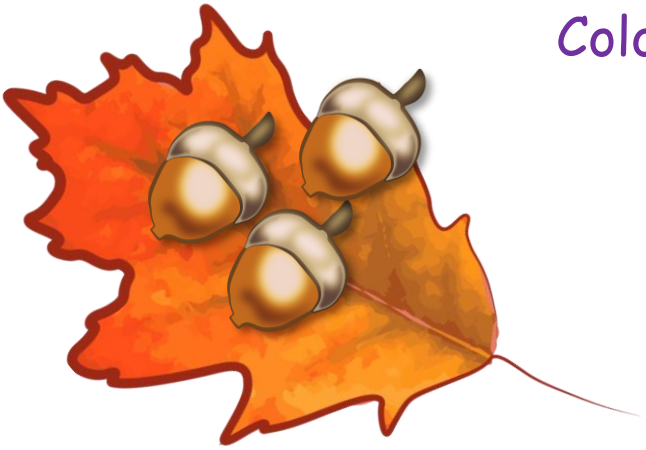

3 5 2

6 8 4

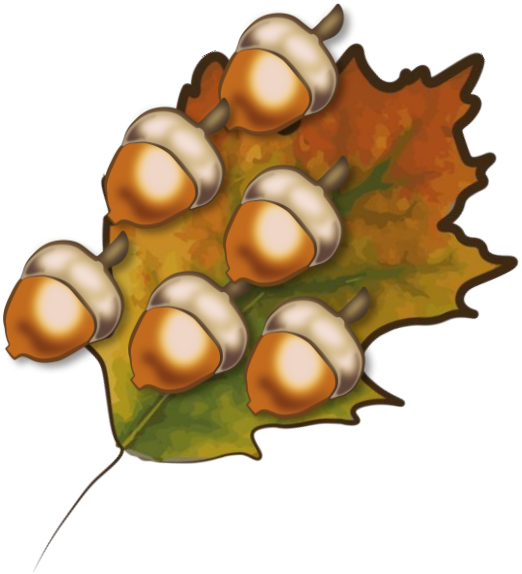

7 3 5

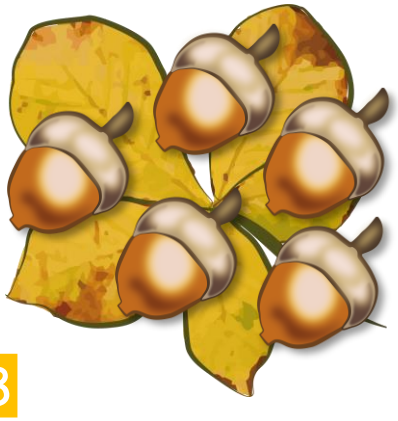

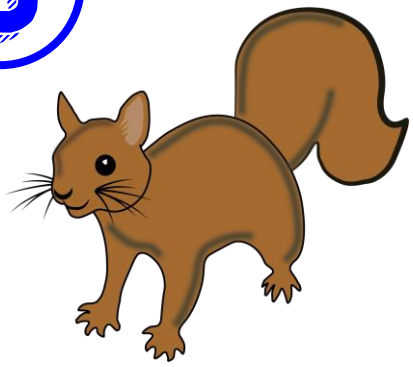

4B

How many acorns?

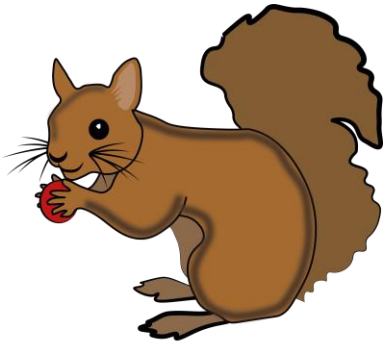

Colour the correct amount

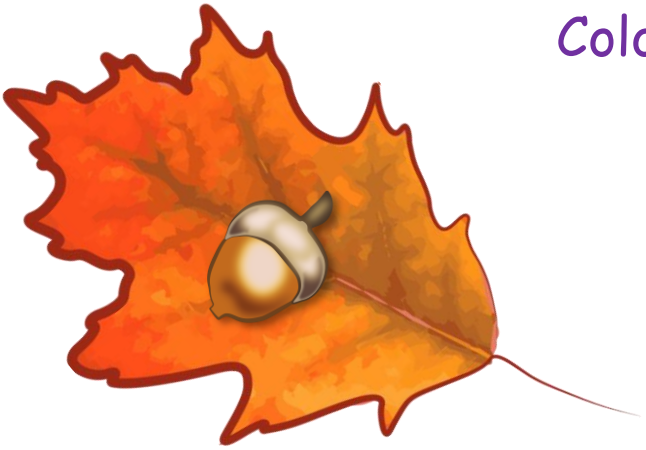

3 1 2

8 9 5

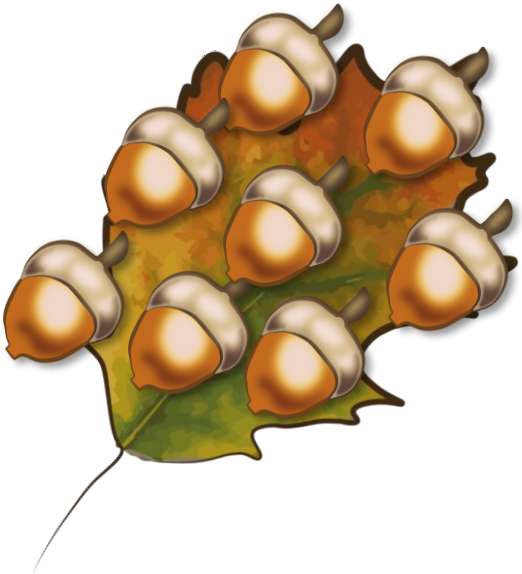

6 4 5

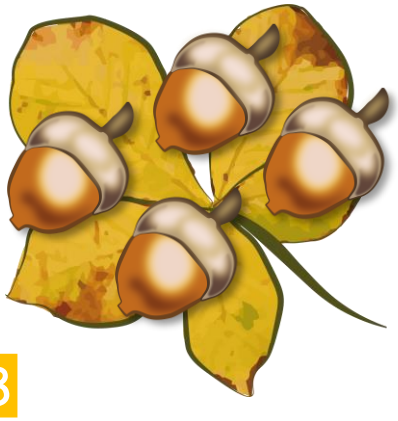

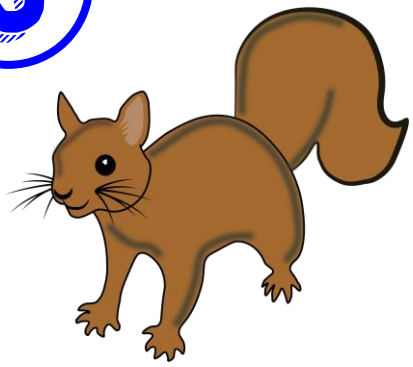

4B

How many acorns?

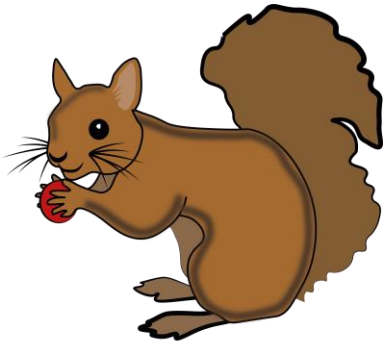

Cut out the acorns and add the correct amount to each leaf.

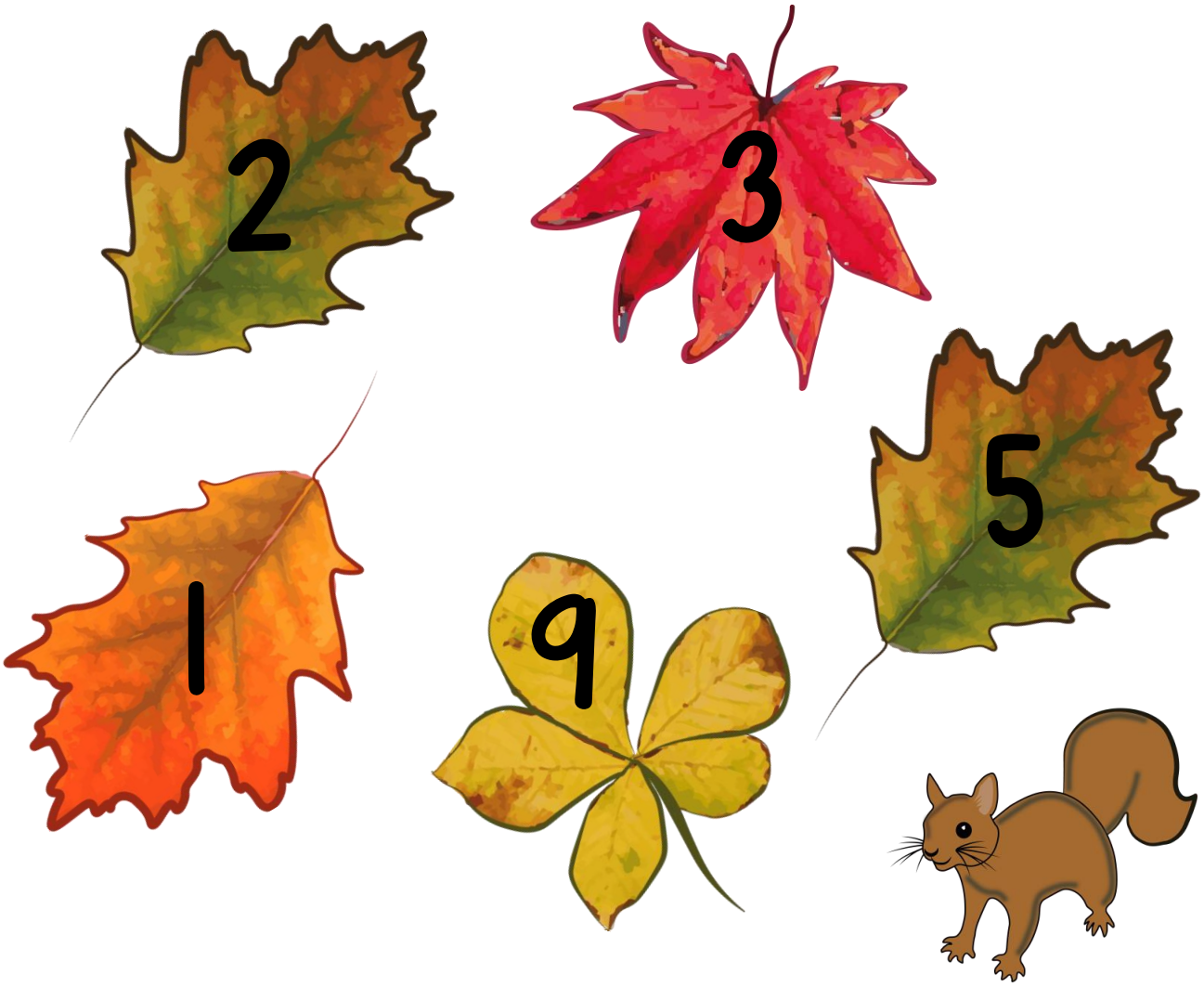

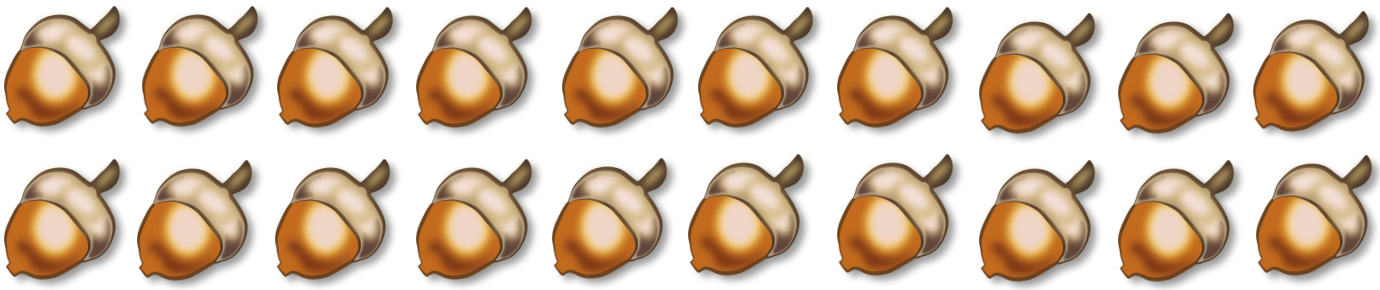

How many acorns?

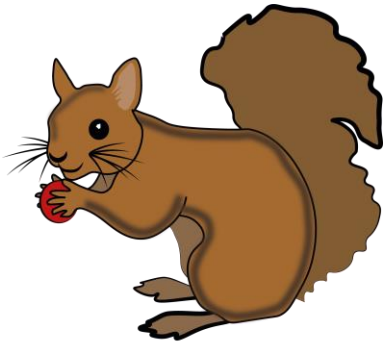

Put 7 acorns on the leaf

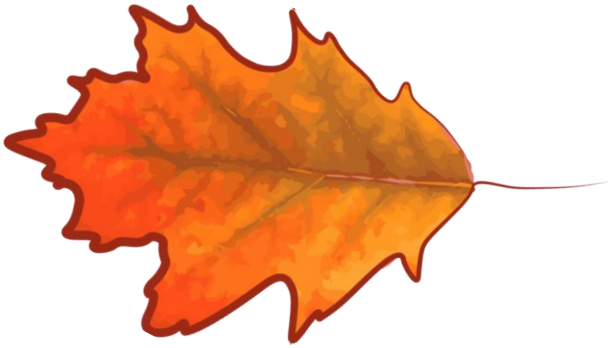

Put 6 acorns on the leaf

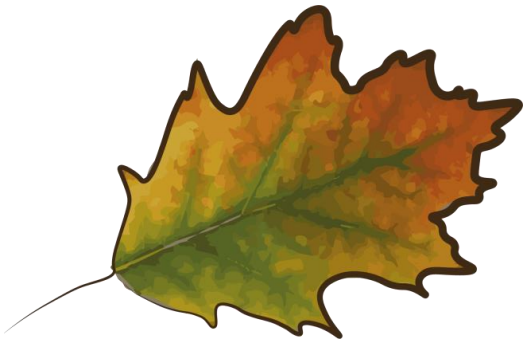

Put 4 acorns on the leaf

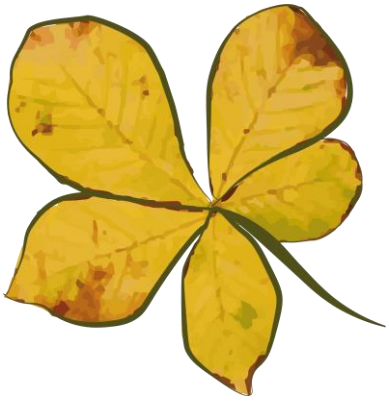

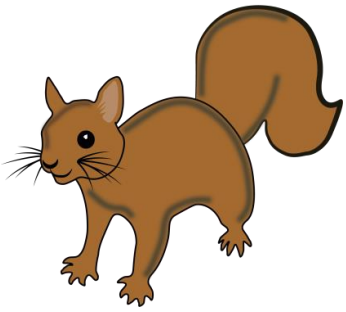

Put 3 acorns on the leaf

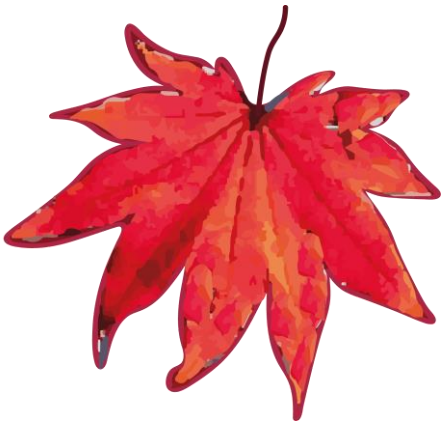

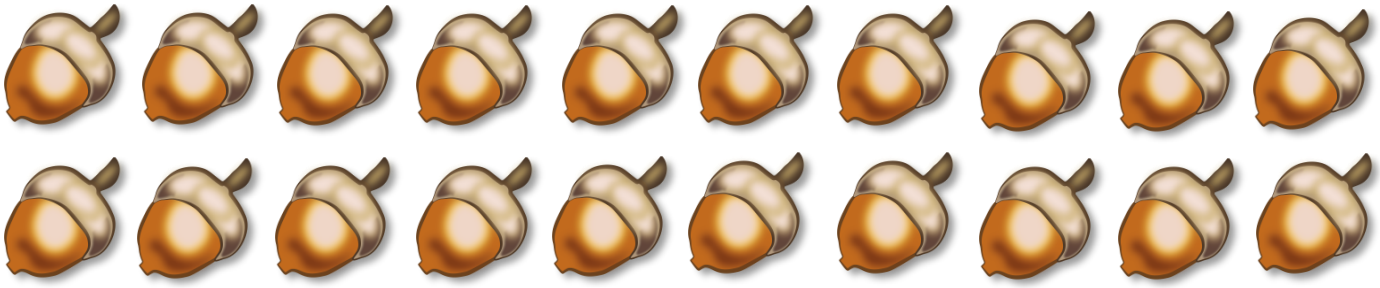

Numicon Addition

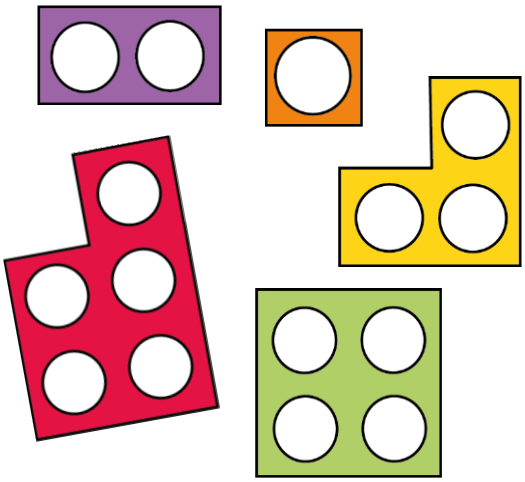

If you don't have your own numicon set cut out the numicon shapes on the following page

Example

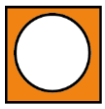

+

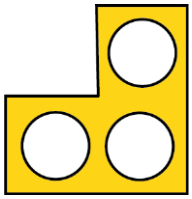

=

Put the '1' and '3' numicon pieces together

Count the new total and compare to the '4' numicon shape.

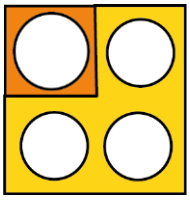

=

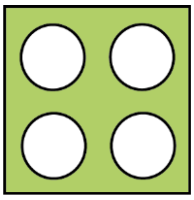

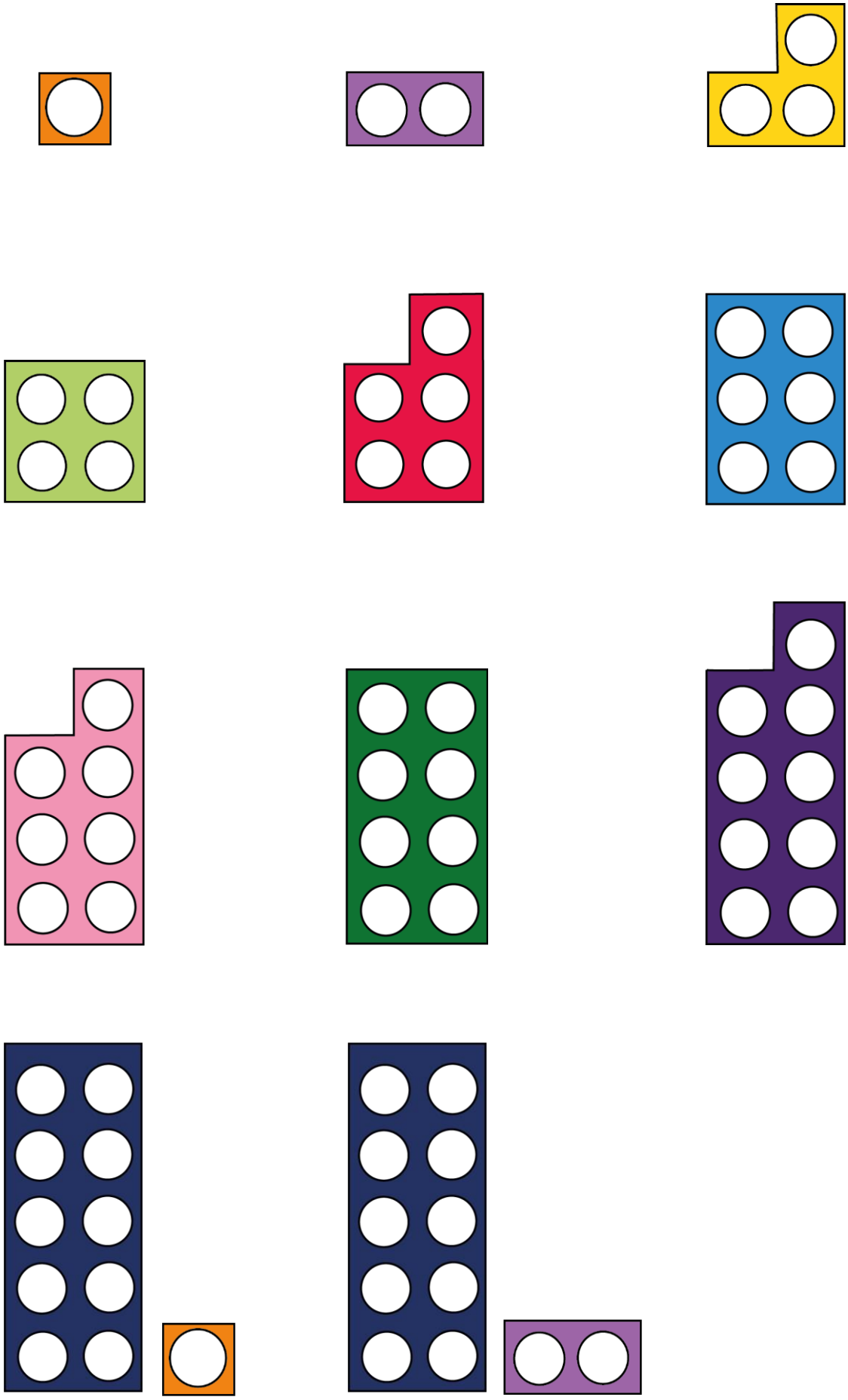

5 A

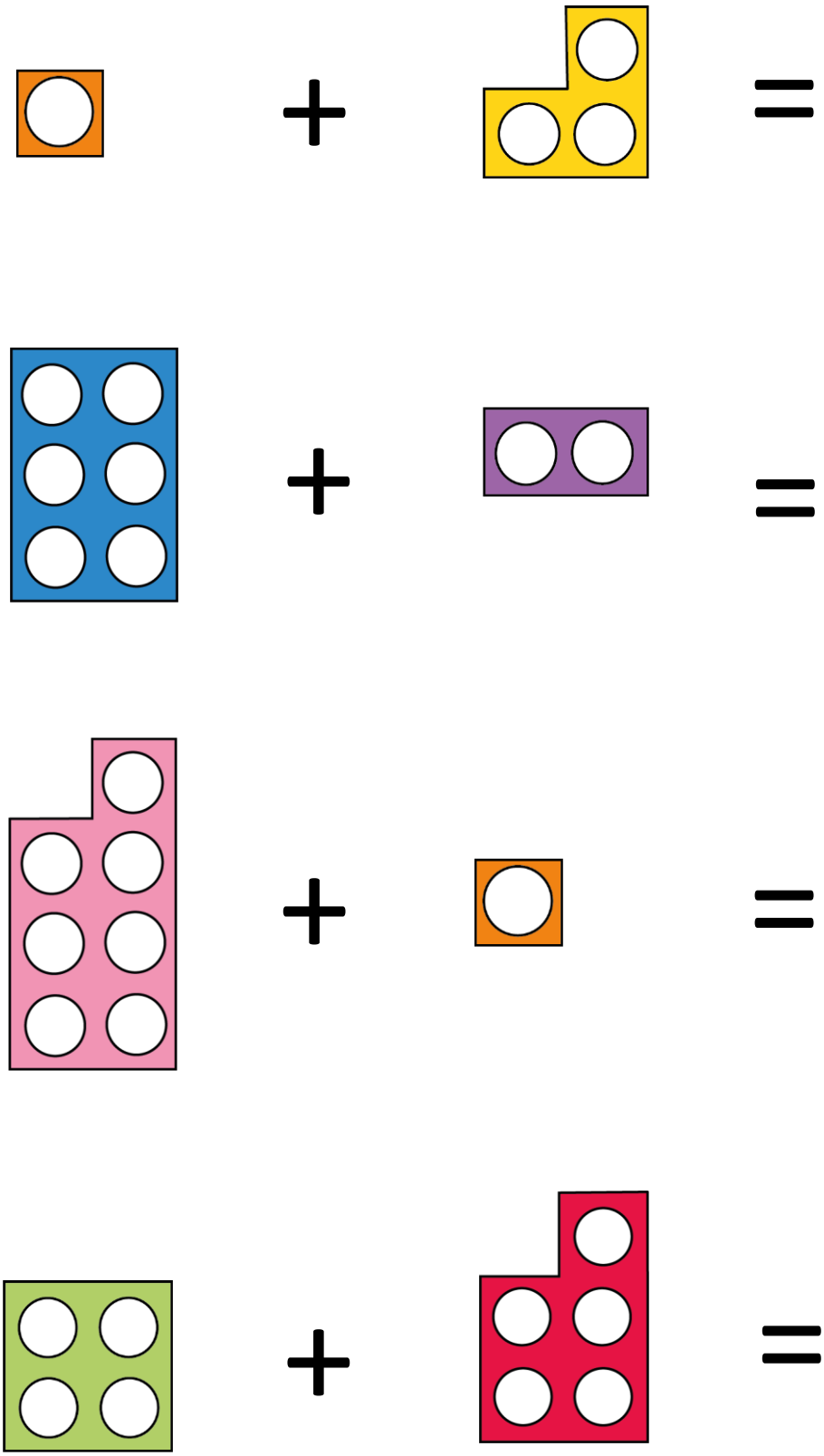

5 A

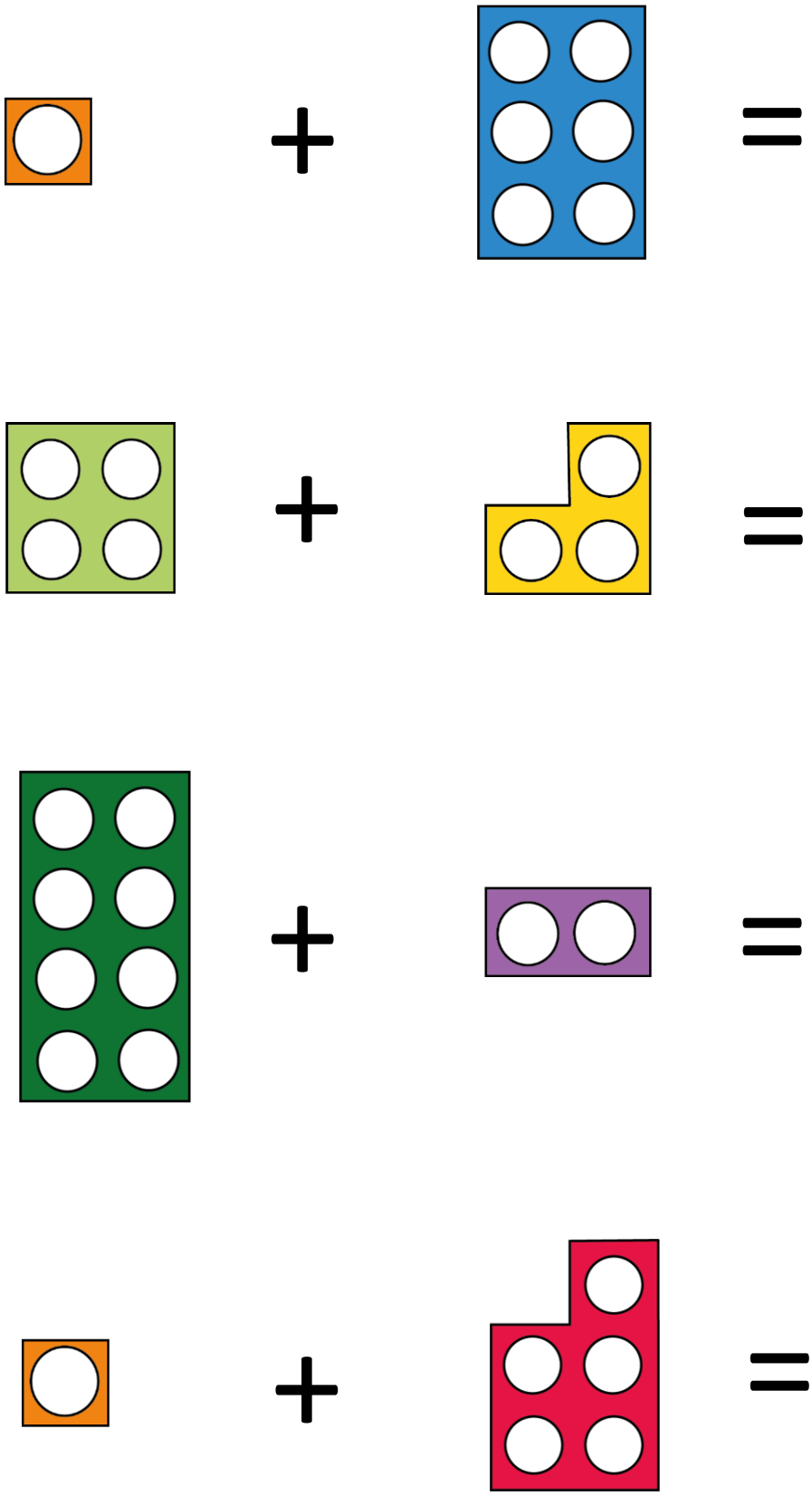

5 A

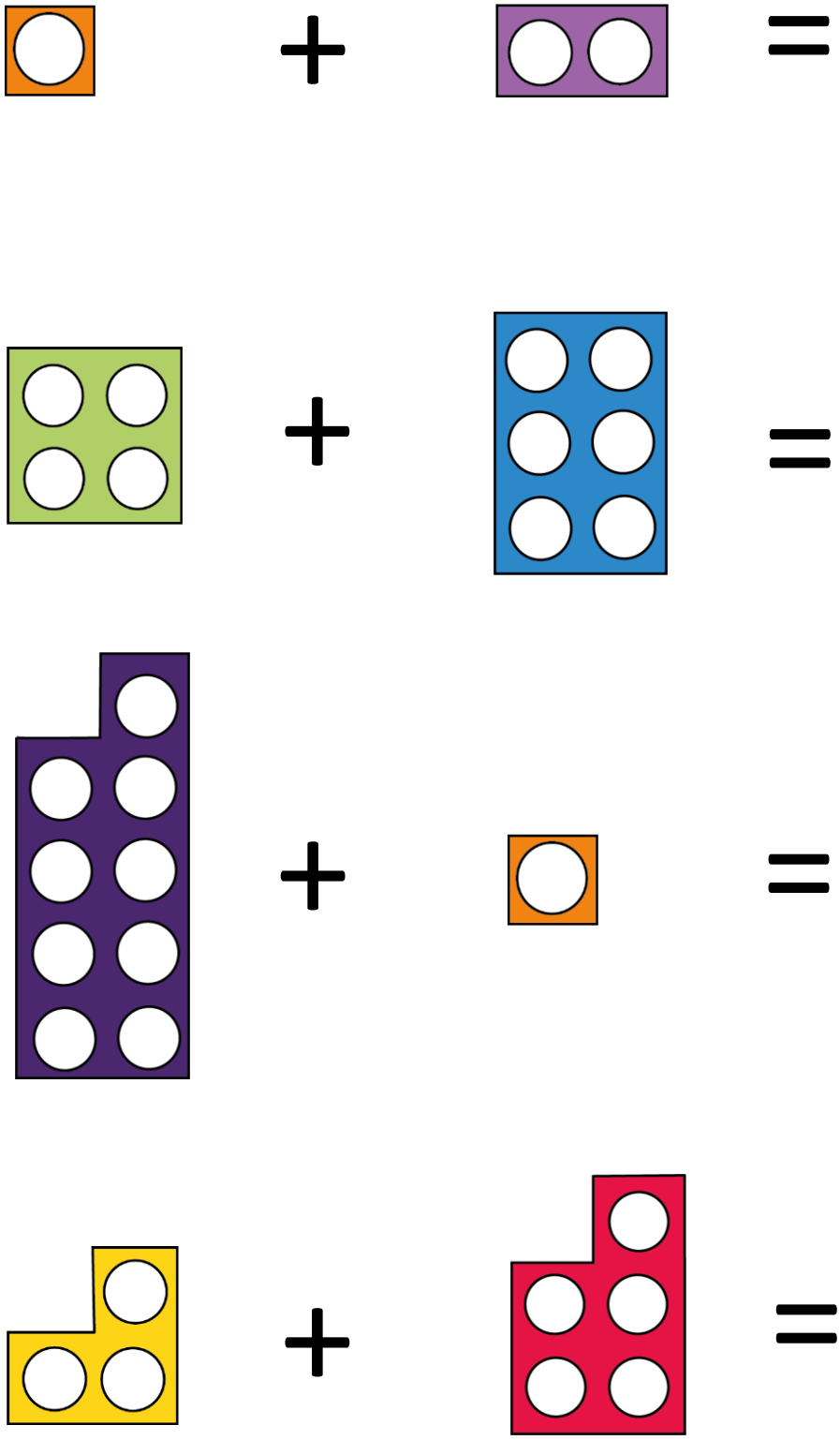

5 A

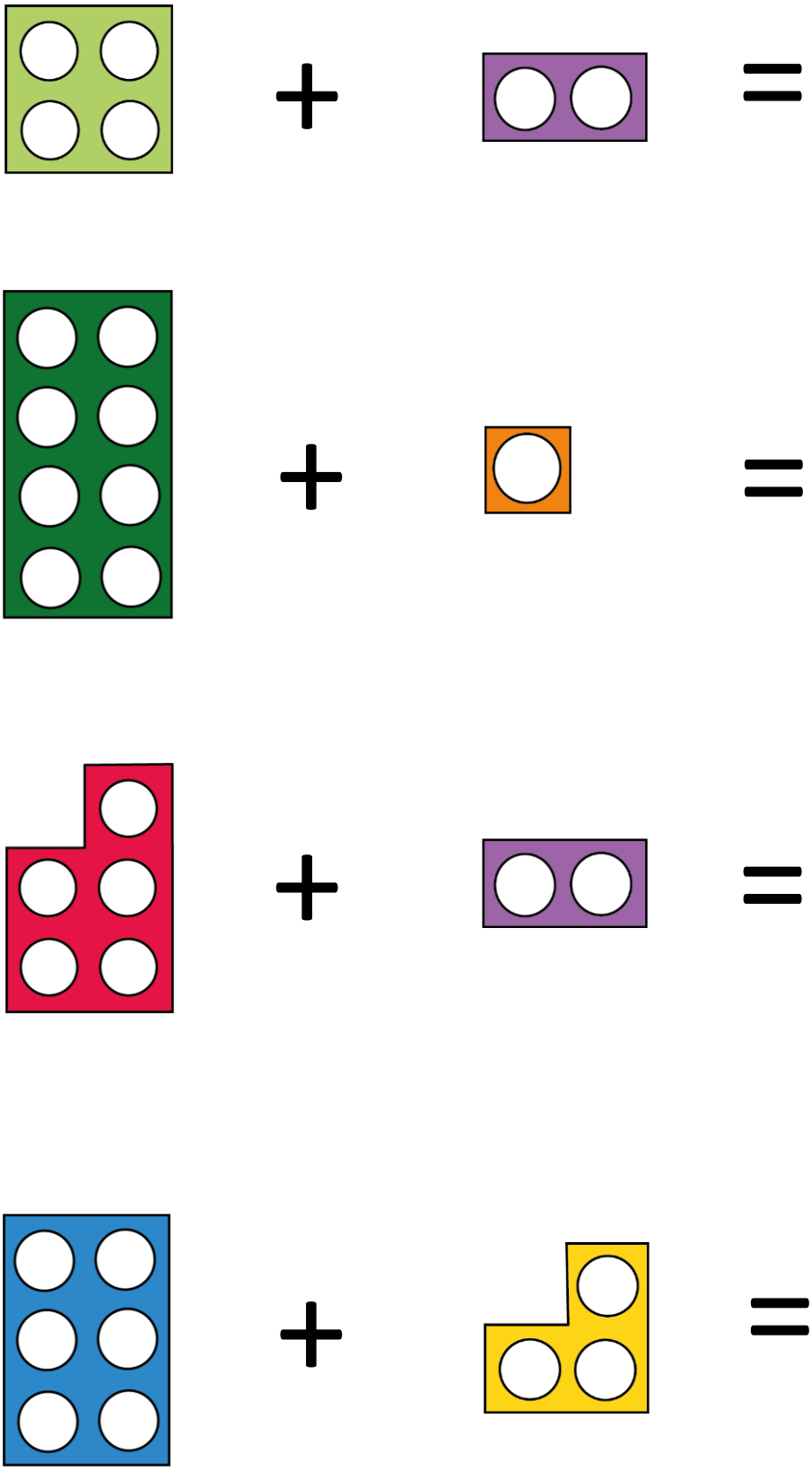

5 A

Numicon Subtraction

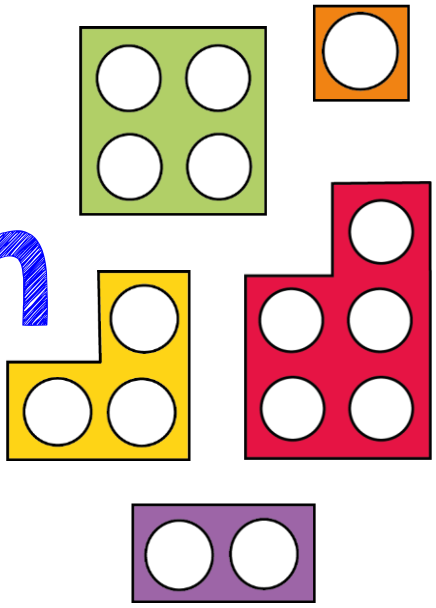

If you don't have your own numicon set cut out the numicon shapes (page 15)

Example

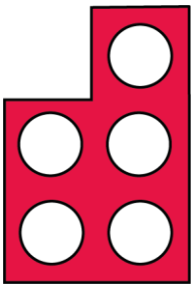

-

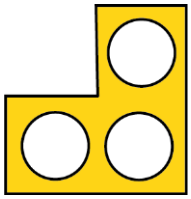

=

Place the yellow '3' numicon on top of the red '5'.

Count the remaining red circles

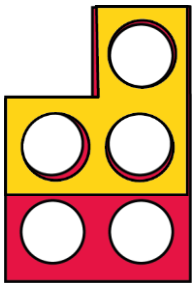

=

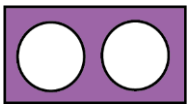

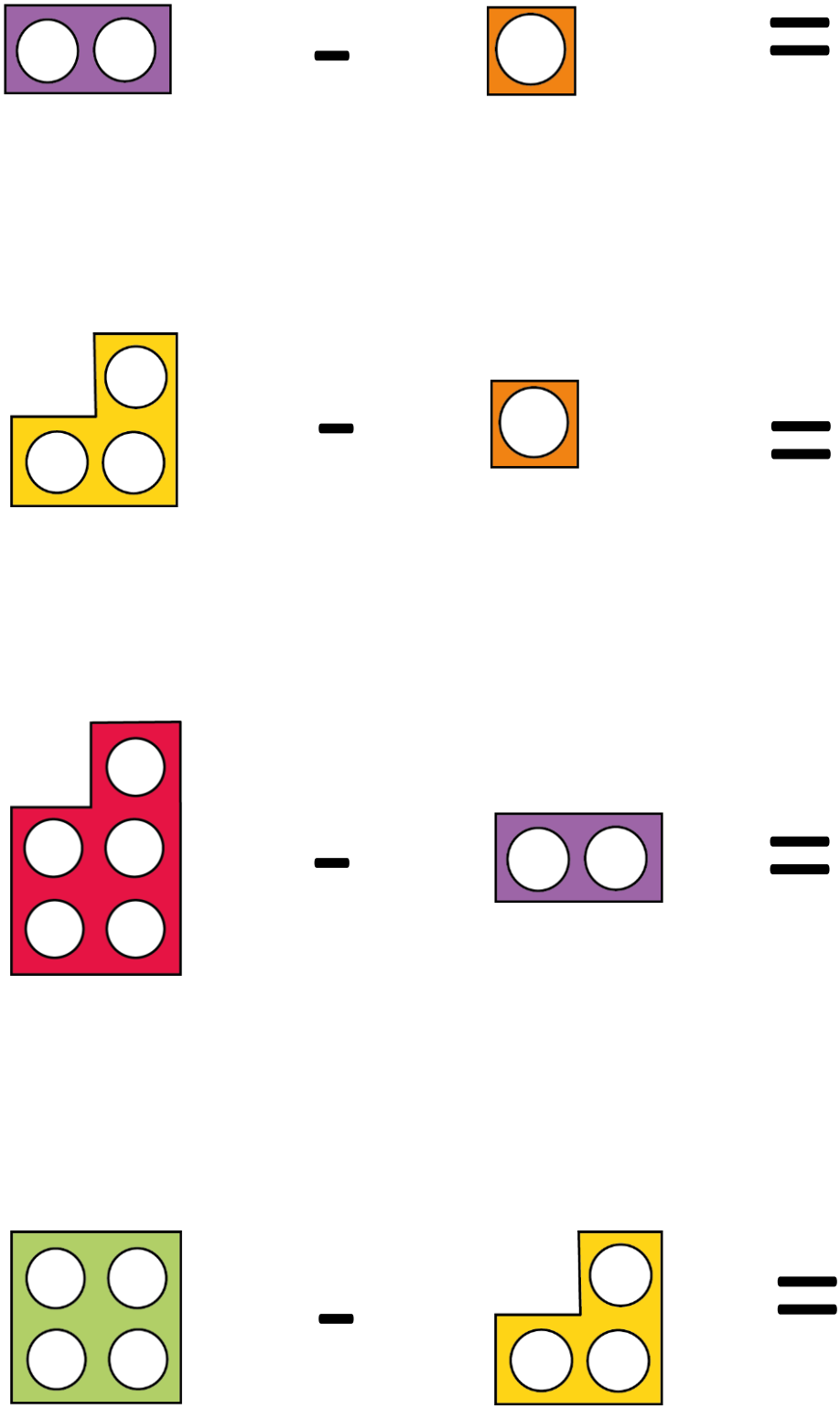

6 A

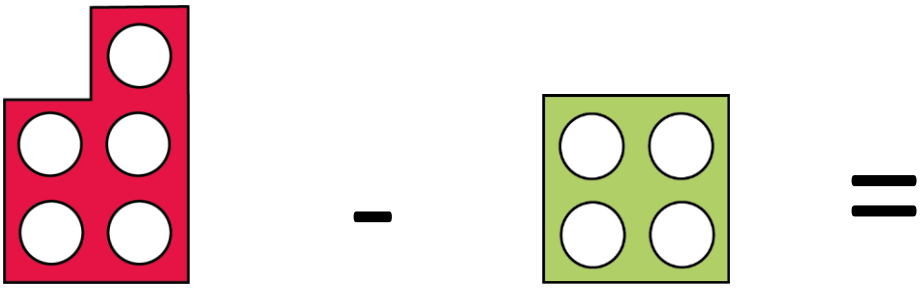

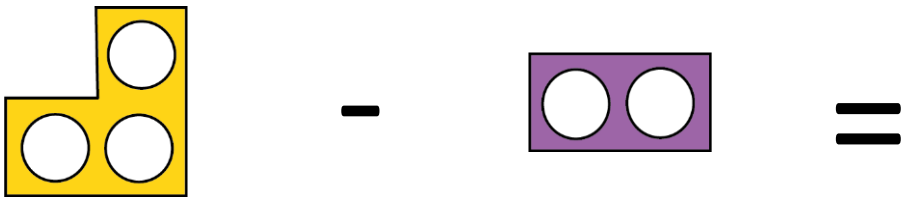

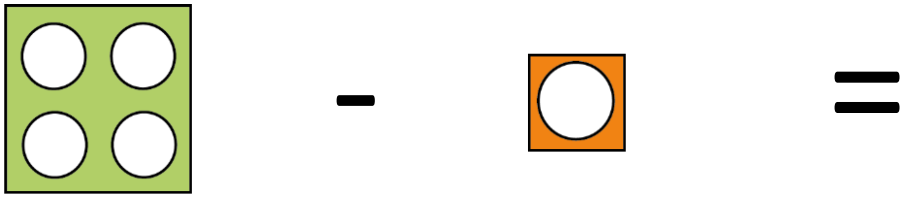

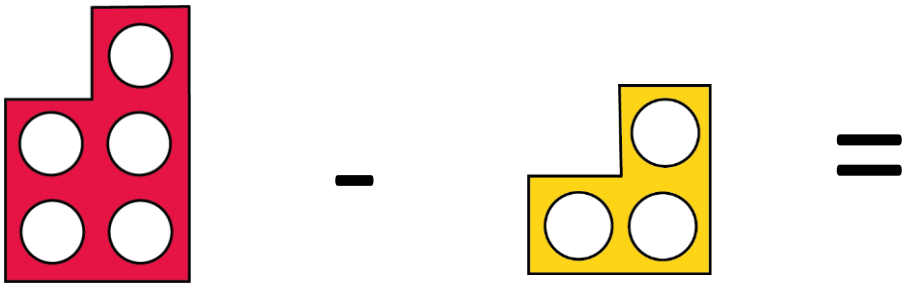

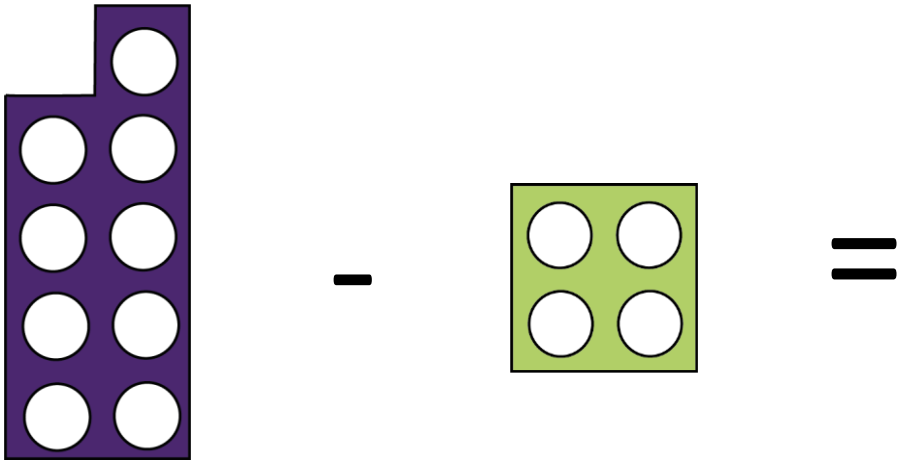

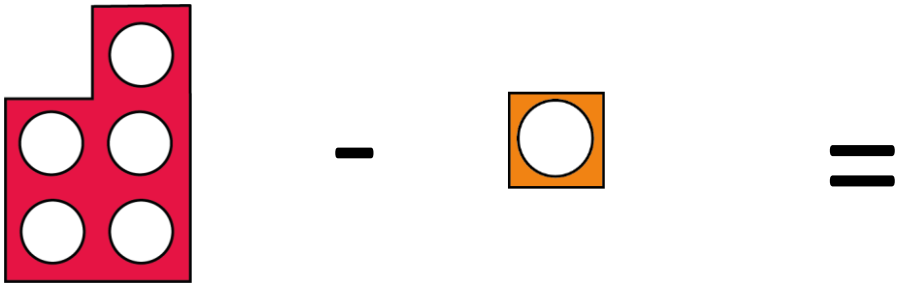

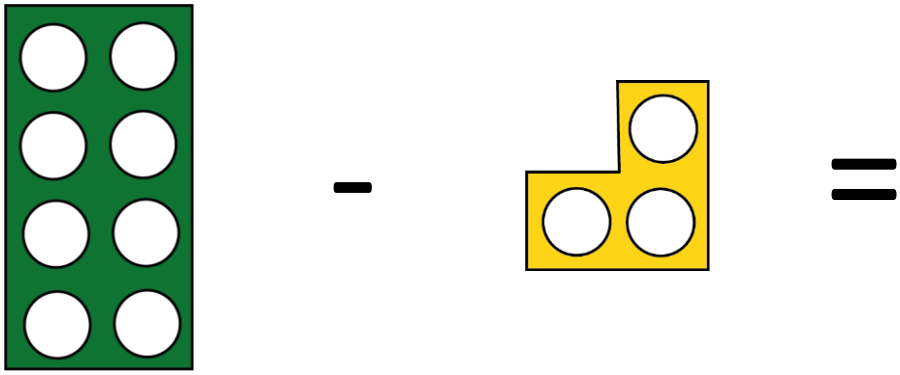

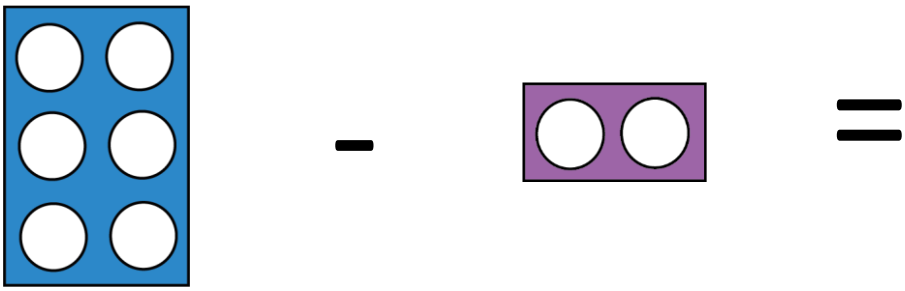

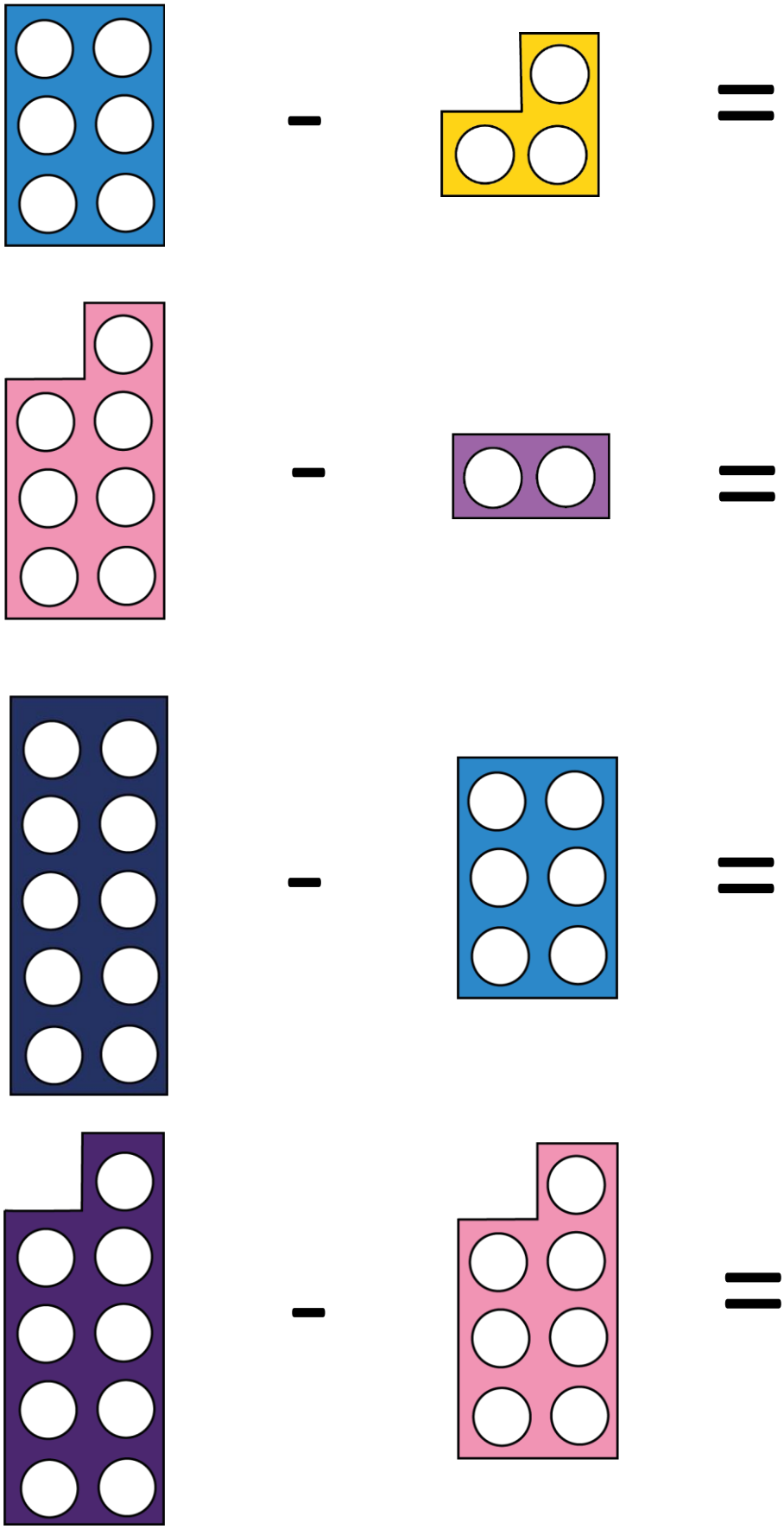

6 A

One more spot

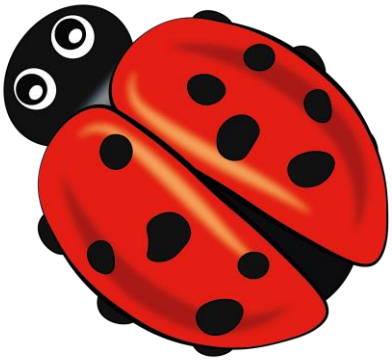

Activity 1

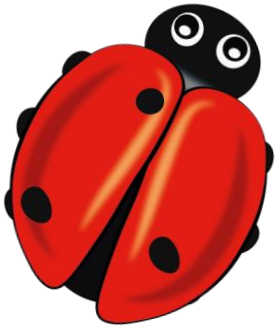

How many spots does the ladybird have?

_____ spots

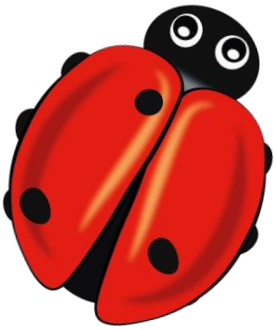

Add one more spot to the ladybird.
How many spots does the ladybird have now?

_____ spots

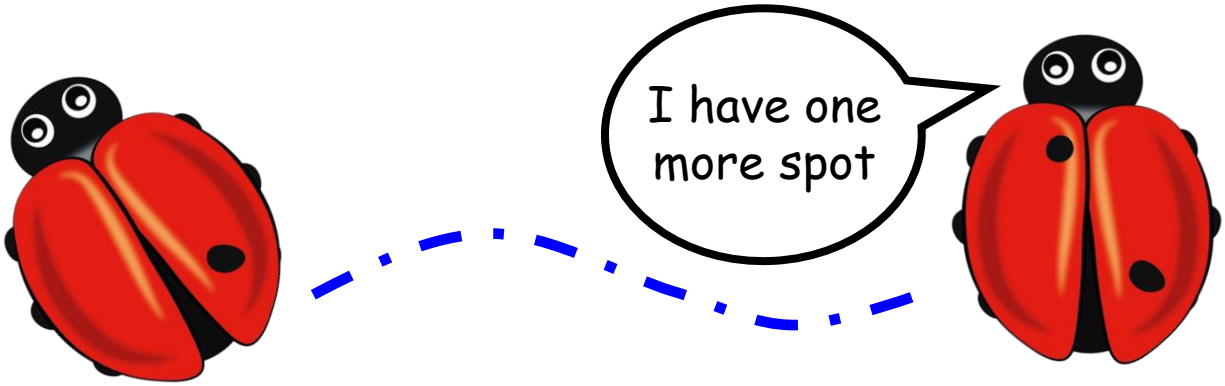

Draw a line to connect the ladybirds

One more spot

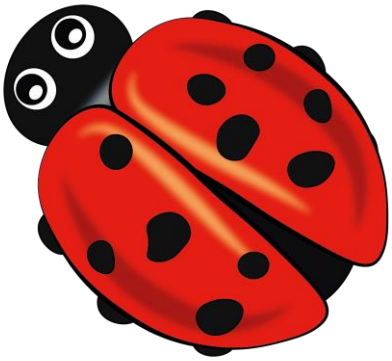

Activity 2

How many spots?

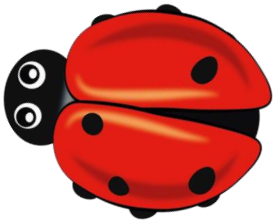

Add one more

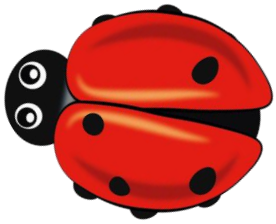

How many spots?

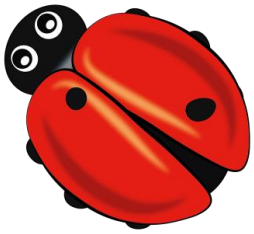

Add one more

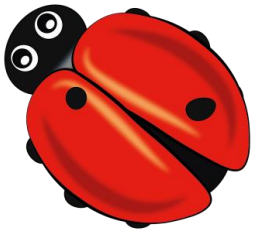

How many spots?

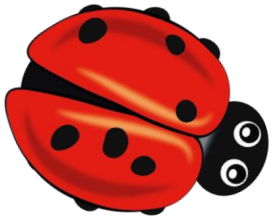

Add one more

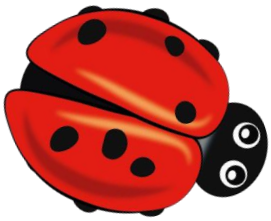

6	2	4	3	5	7

How many spots?

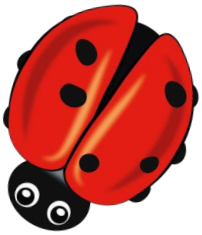

Add one more

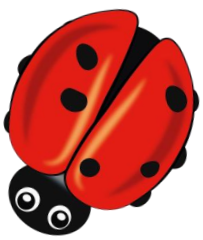

How many spots?

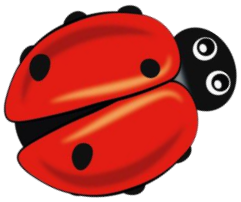

Add one more

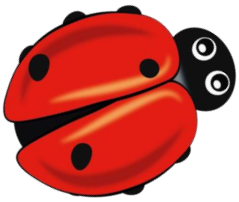

How many spots?

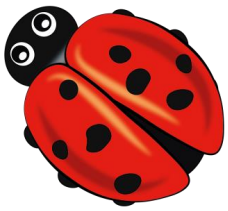

Add one more

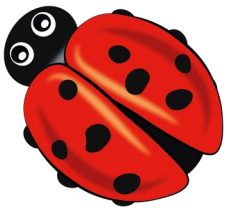

How many spots?

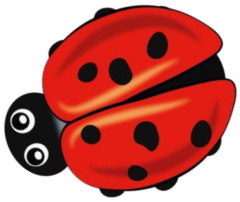

Add one more

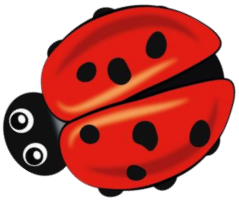

3	5	8	9
7	8	4	6

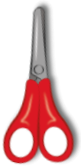

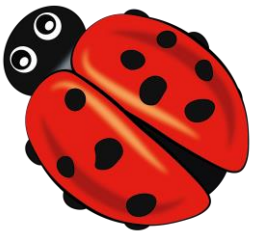

How many spots?

_____ spots

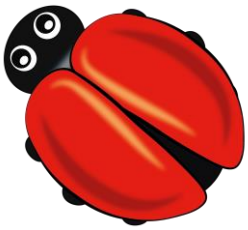

Can you draw my spots?

I have one more

_____ spots

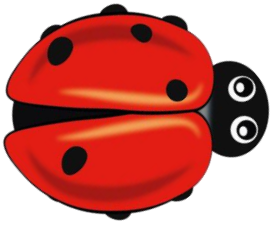

How many spots?

_____ spots

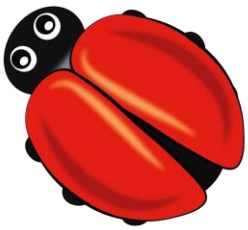

Can you draw my spots?

I have one more

_____ spots

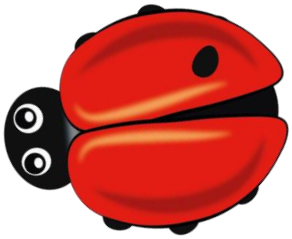

How many spots?

_____ spots

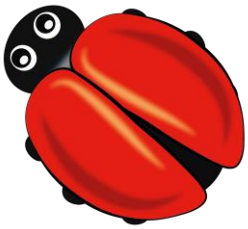

Can you draw my spots?

I have one more

_____ spots

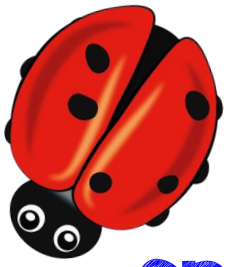

How many spots?

_____ spots

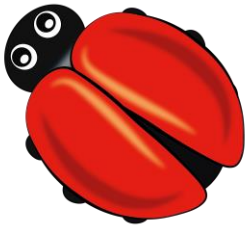

Can you draw my spots?

I have one more

_____ spots

One more spot

Activity 2

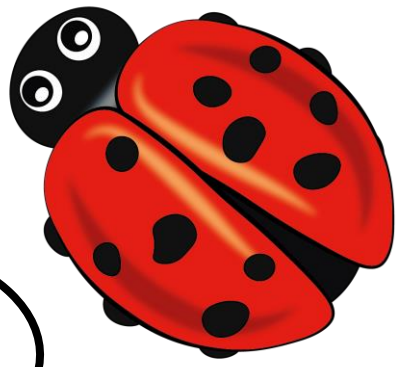

We have one more spot

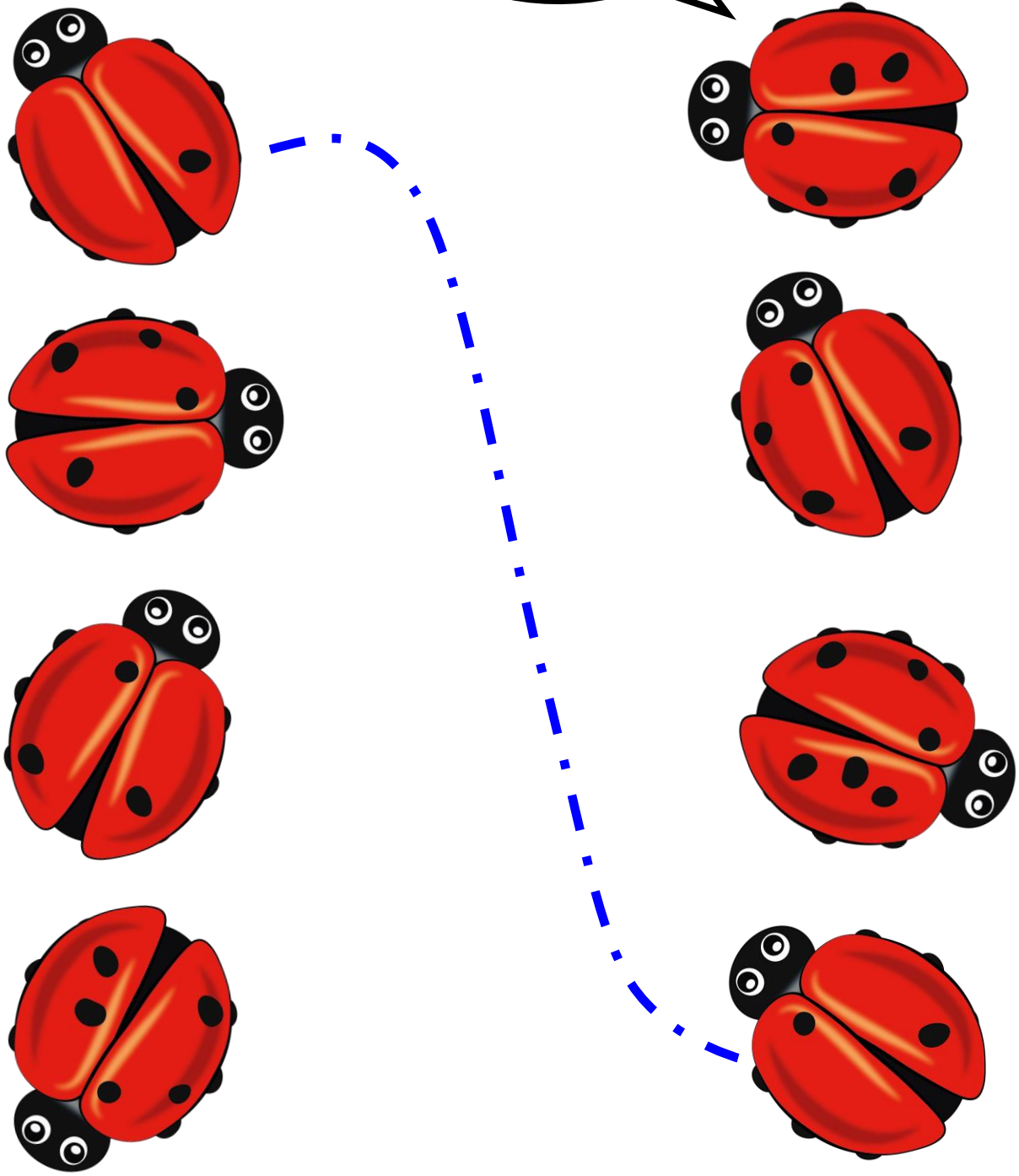

Draw a line to connect the ladybirds

One more spot

Activity 3

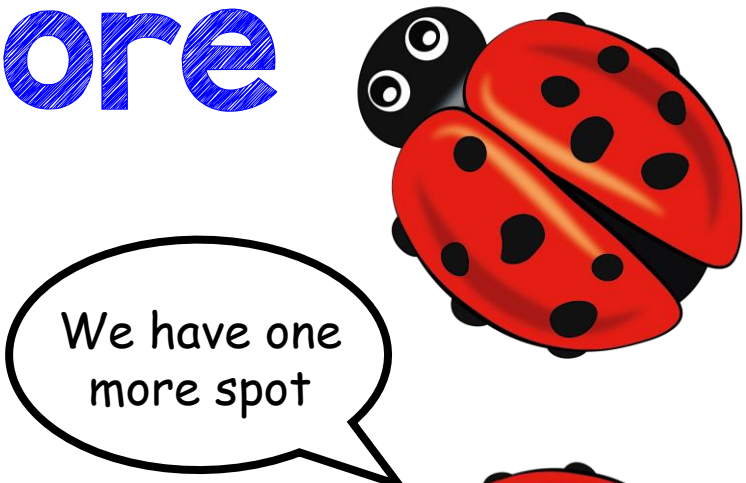

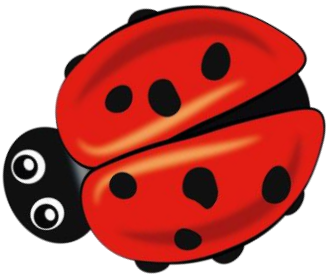

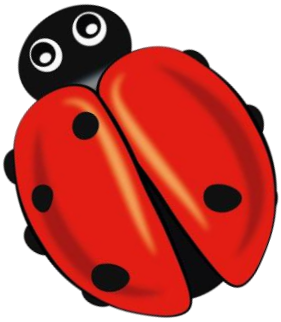

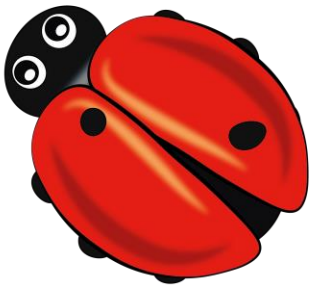

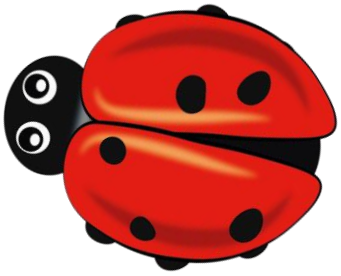

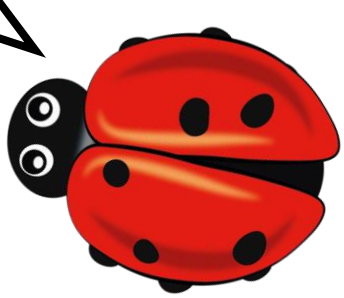

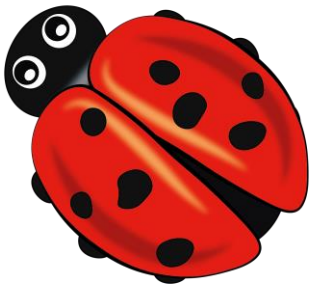

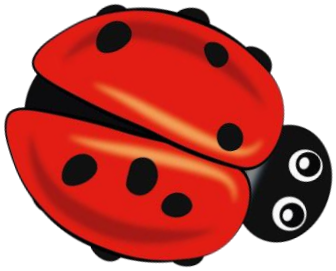

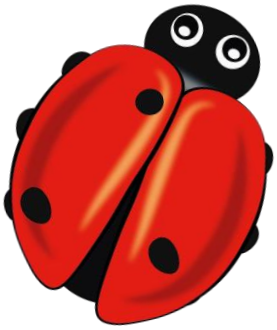

Draw a line to connect the ladybirds

One more
One less

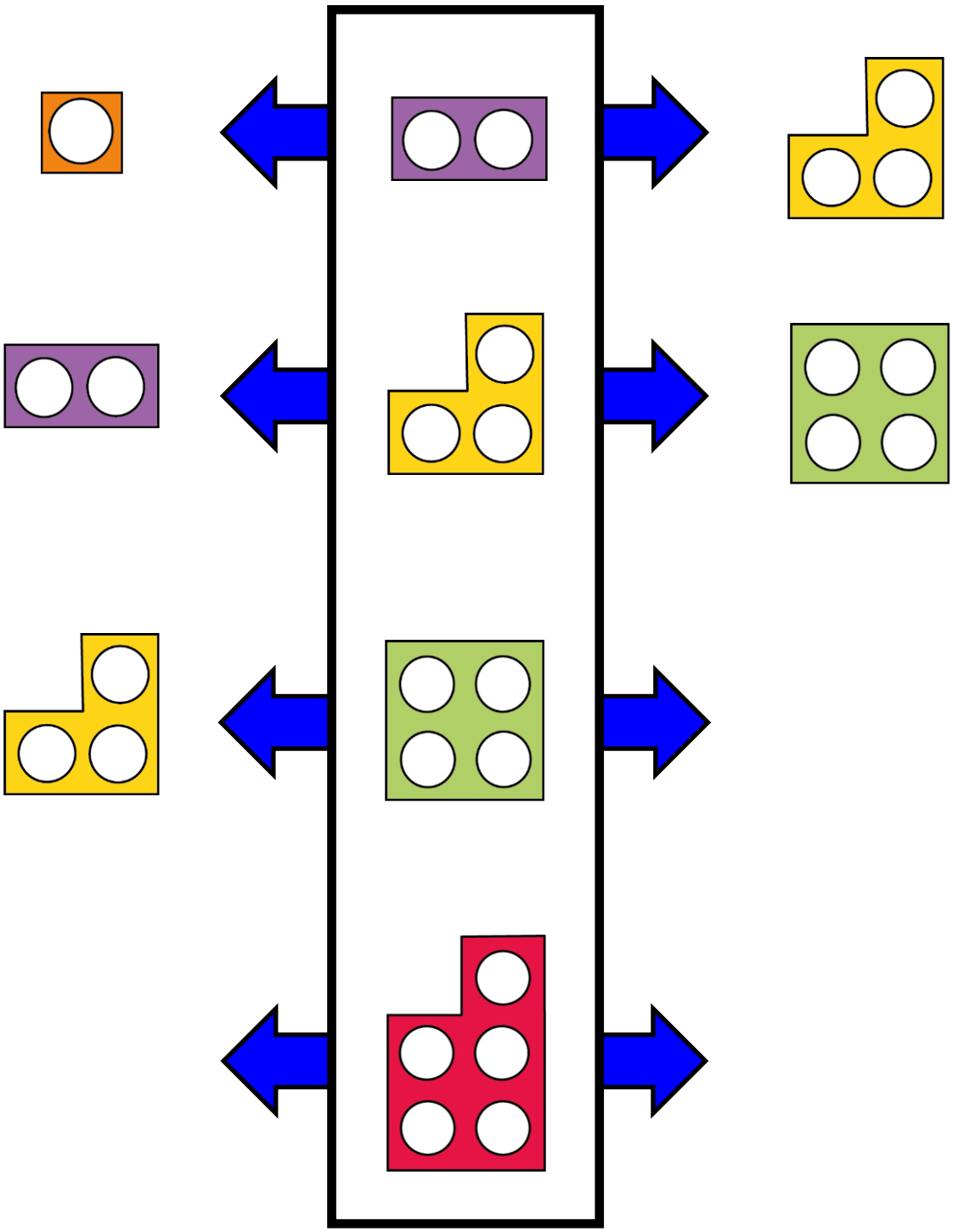

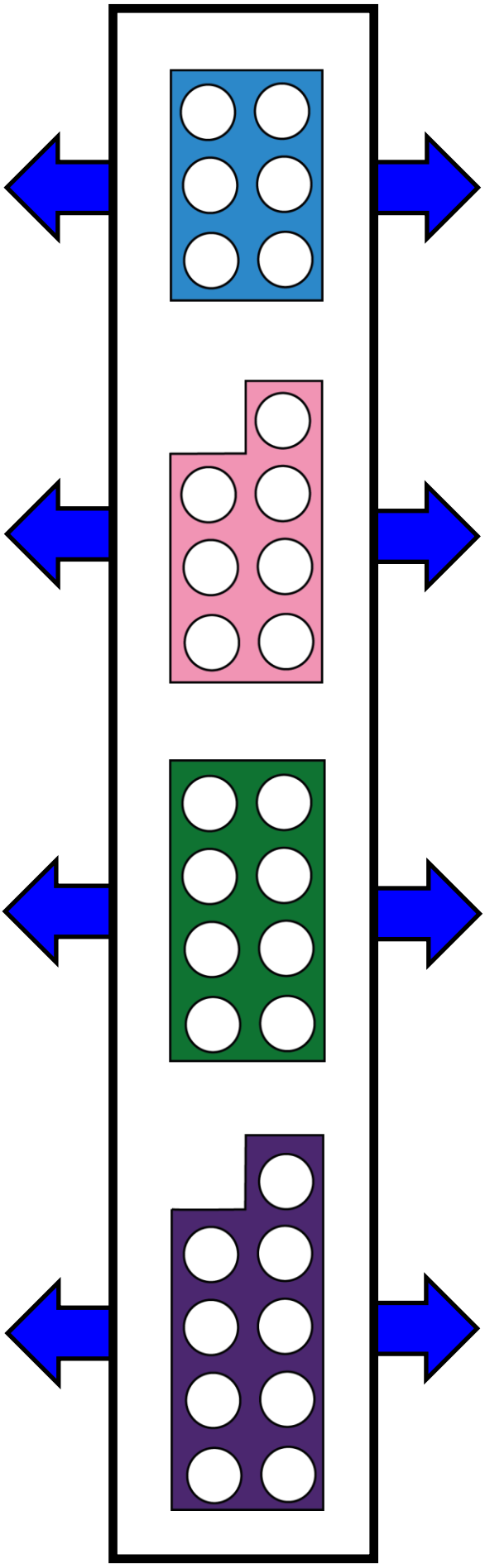

One less **One more**

One less

One more

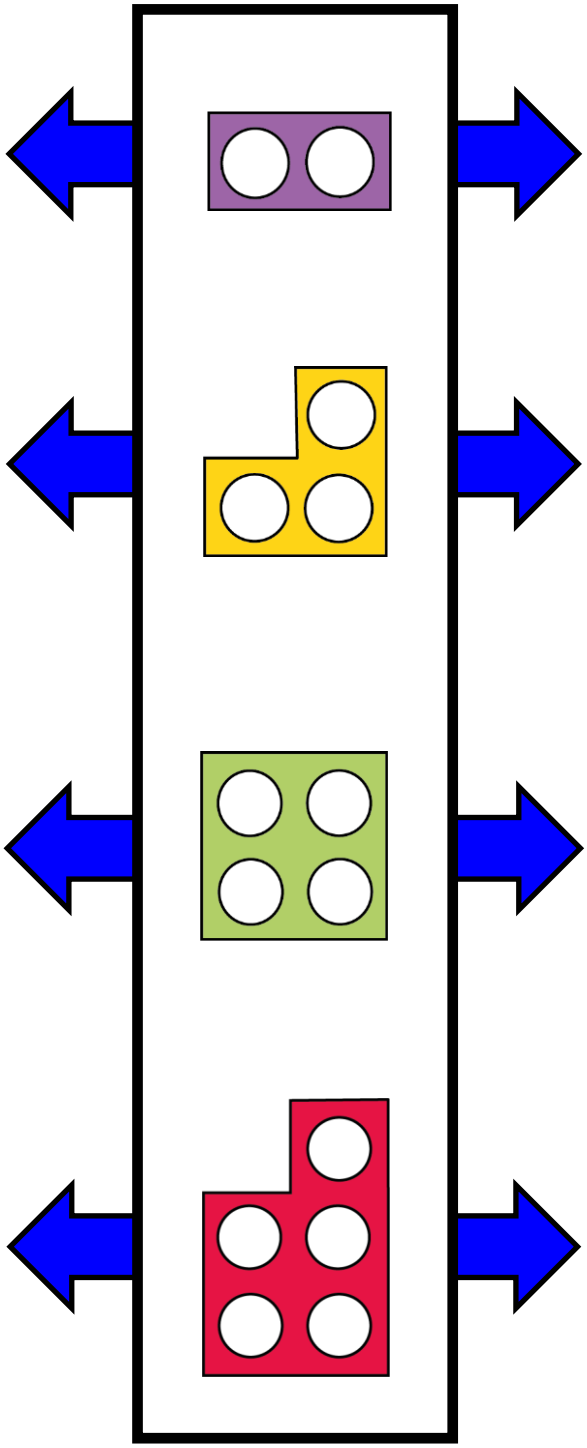

8 A

One more
One less

One less | **One more**

1 | 2

2

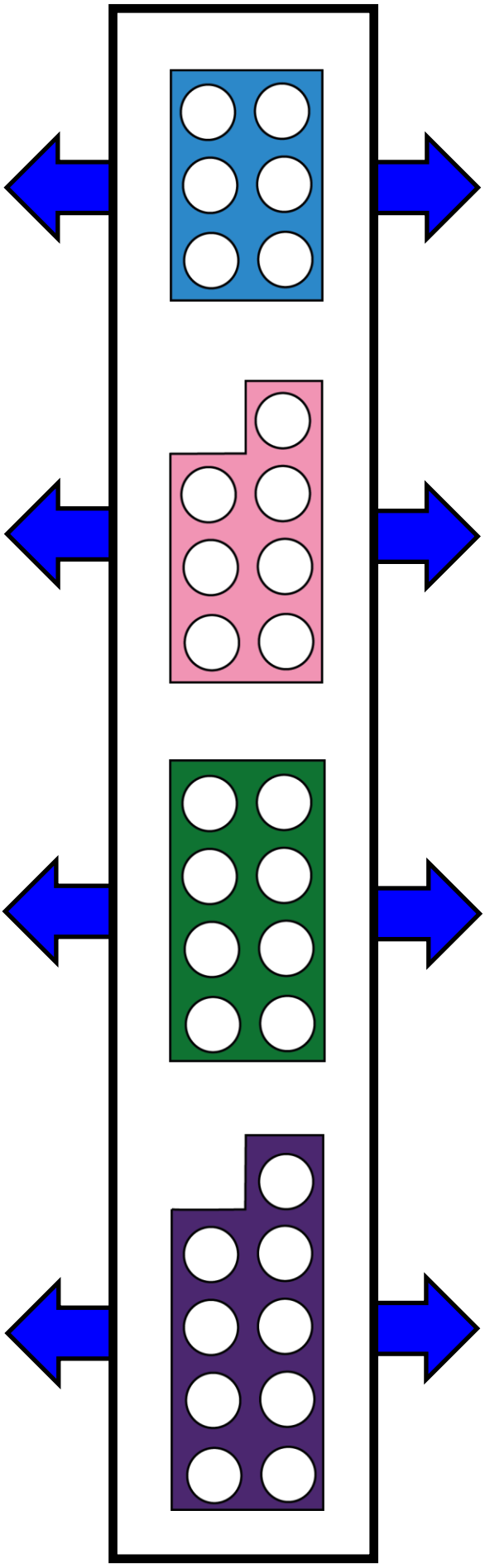

8 B

One less

One more

8 B

1	2	3	4
5	6	7	8
9	10		

One more
One less

One less | One more

1

2

3

4

5

8 C

One less

One more

6

7

8

9

10

1	2	3	4
5	6	7	8
9	10	11	

Less or More?

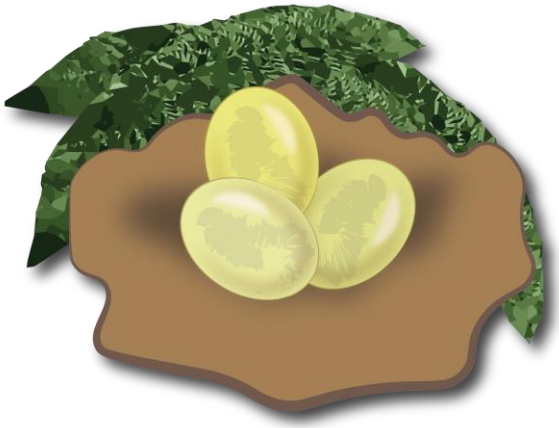

Activity 1

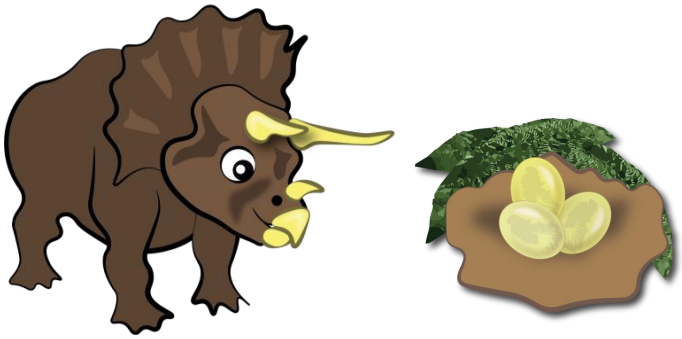

How many dinosaurs can you see?
How many eggs are in the nest?

_____ eggs

_____ dino

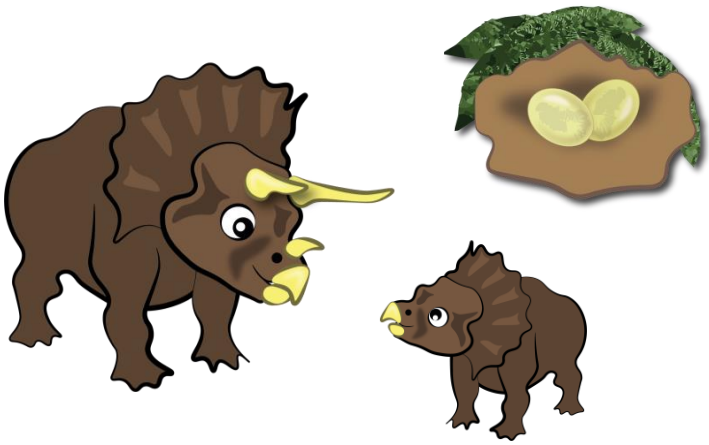

One egg has hatched. How many are there now?

_____ eggs

_____ dinos

Complete the sentences below

one more | one less

There is _____ egg in the nest.

There is _____ dinosaur.

one more | one less

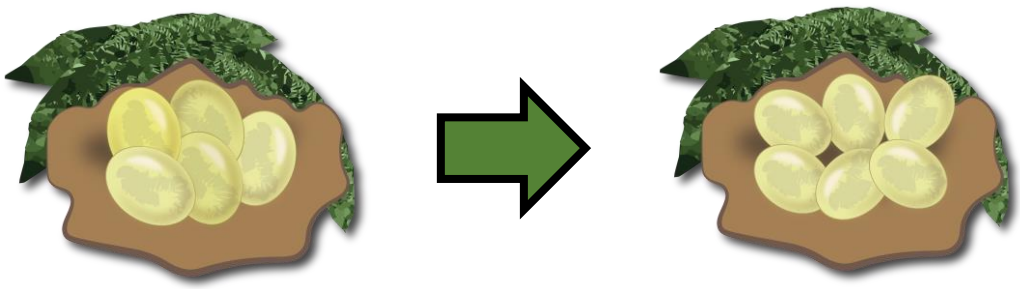

Complete the sentence below

one more | one less

There is _____ egg in the nest.

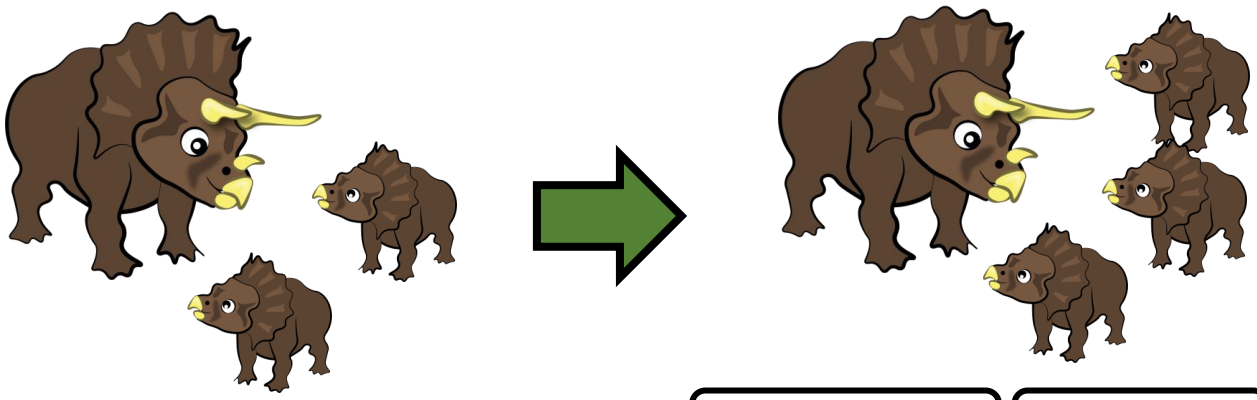

Complete the sentence below

one more | one less

There is _____ dinosaur.

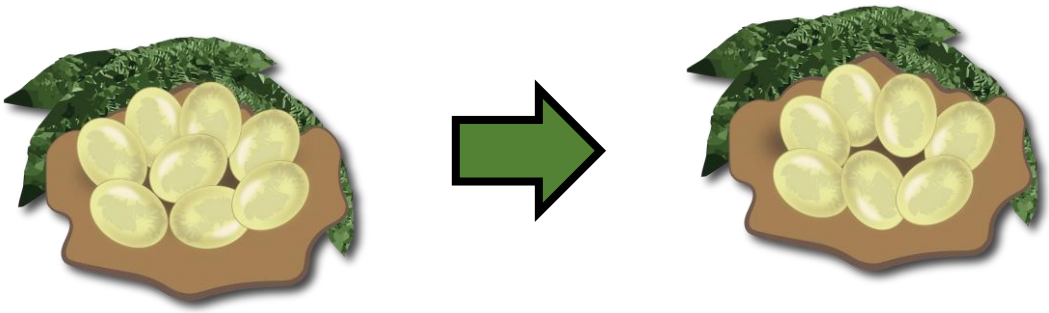

Complete the sentence below

one more | one less

There is _____ egg in the nest.

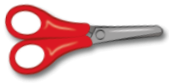

9A

one more | one less | one more

Make 5

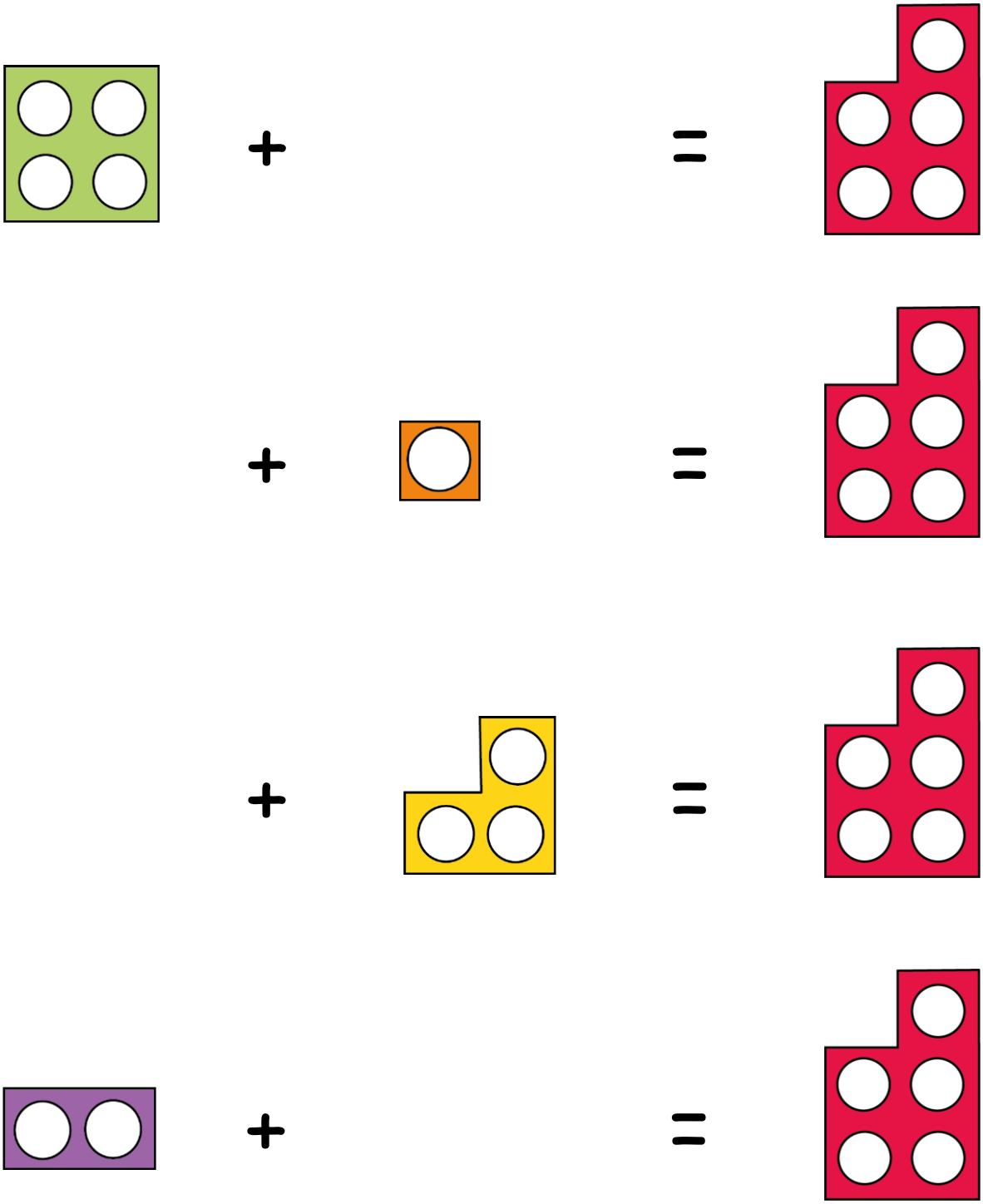

NUMBER BONDS

IOA

Make 10

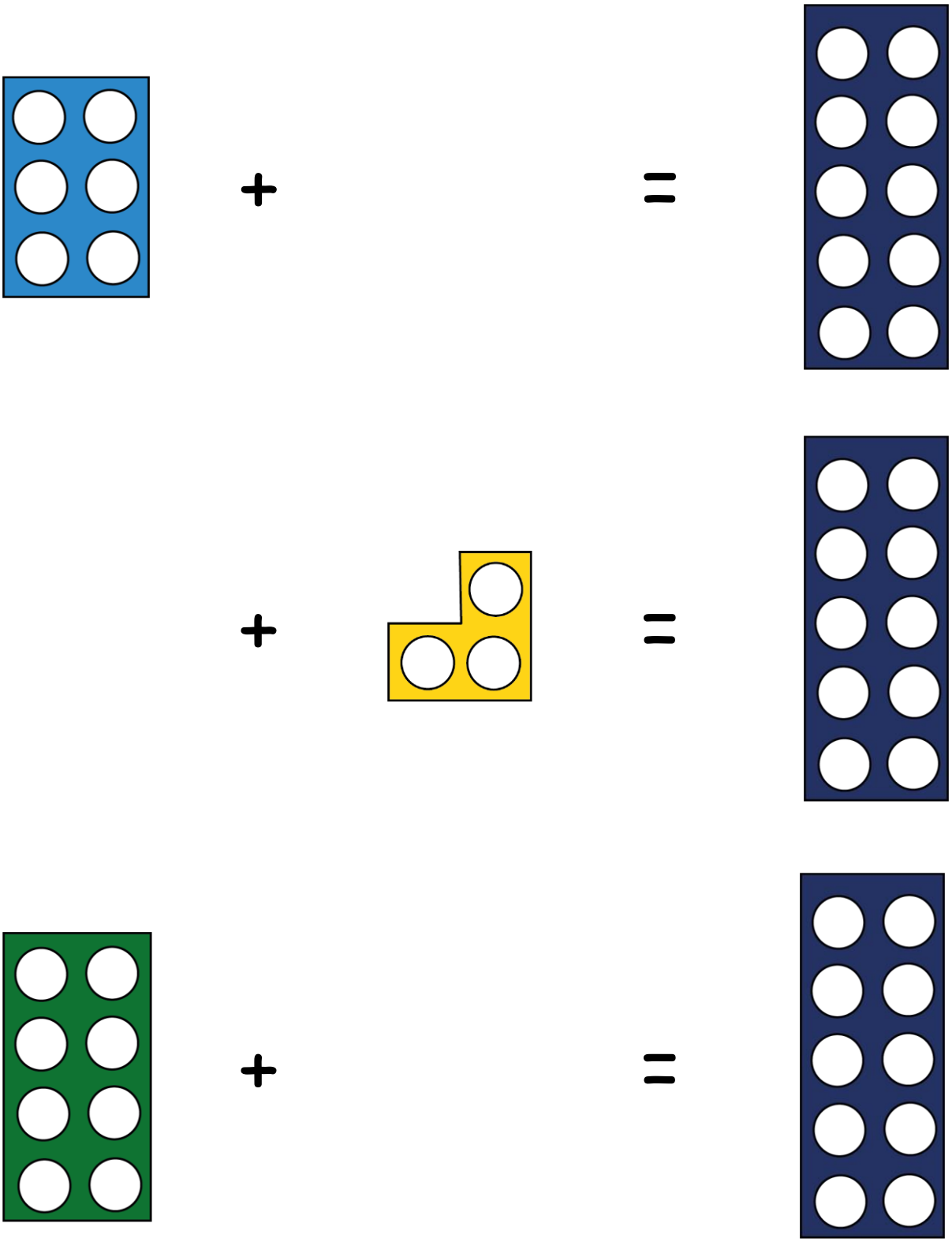

NUMBER BONDS

10A

Rex the Robot is stuck. Can you help him? He can only cross a numicon bridge that is made of 10.

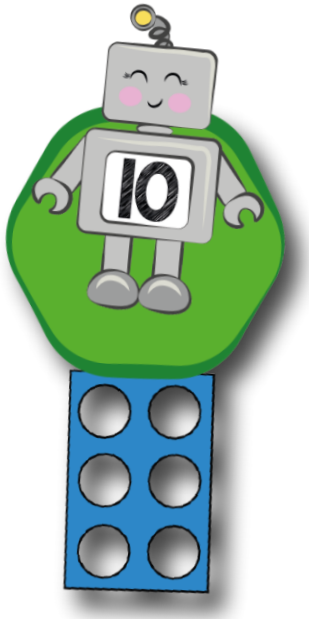

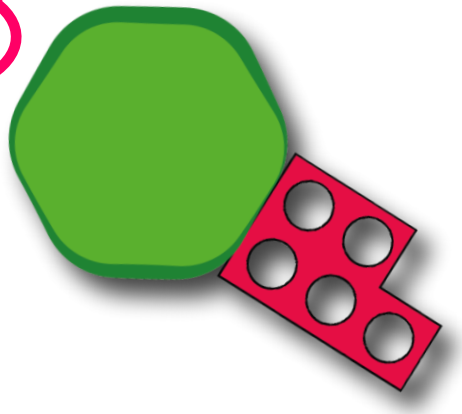

END

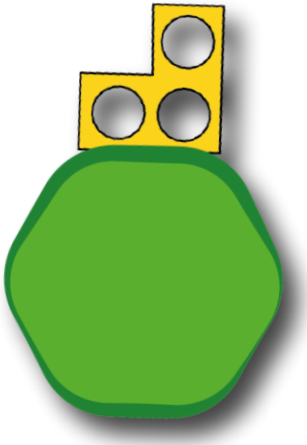

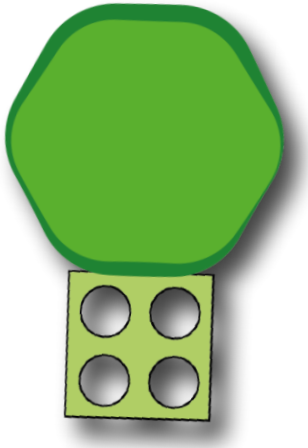

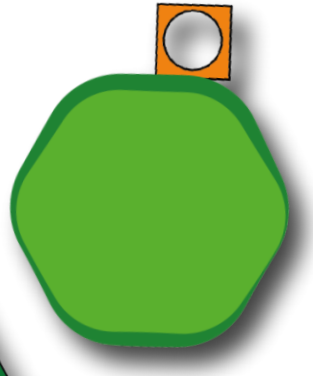

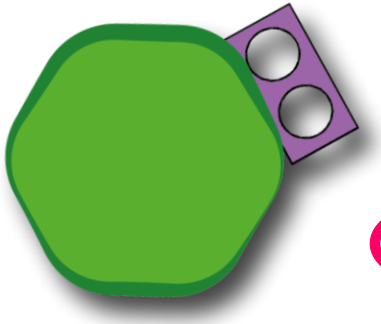

Paste the numicon pieces into the correct location. Each bridge should add to 10.

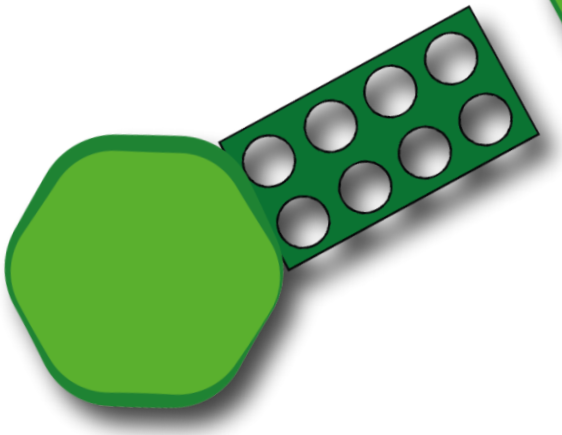

Cut out the numicon shapes.

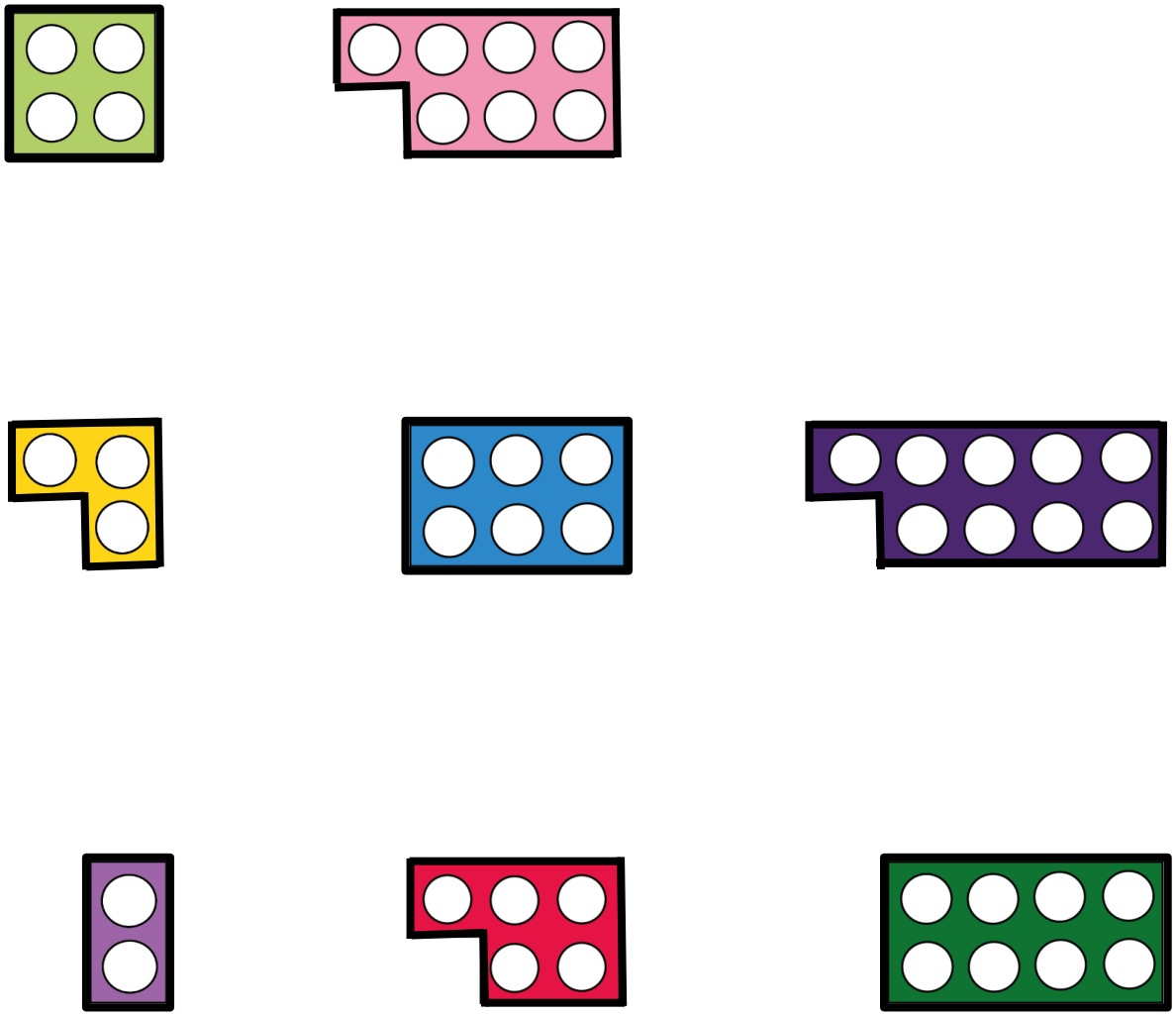

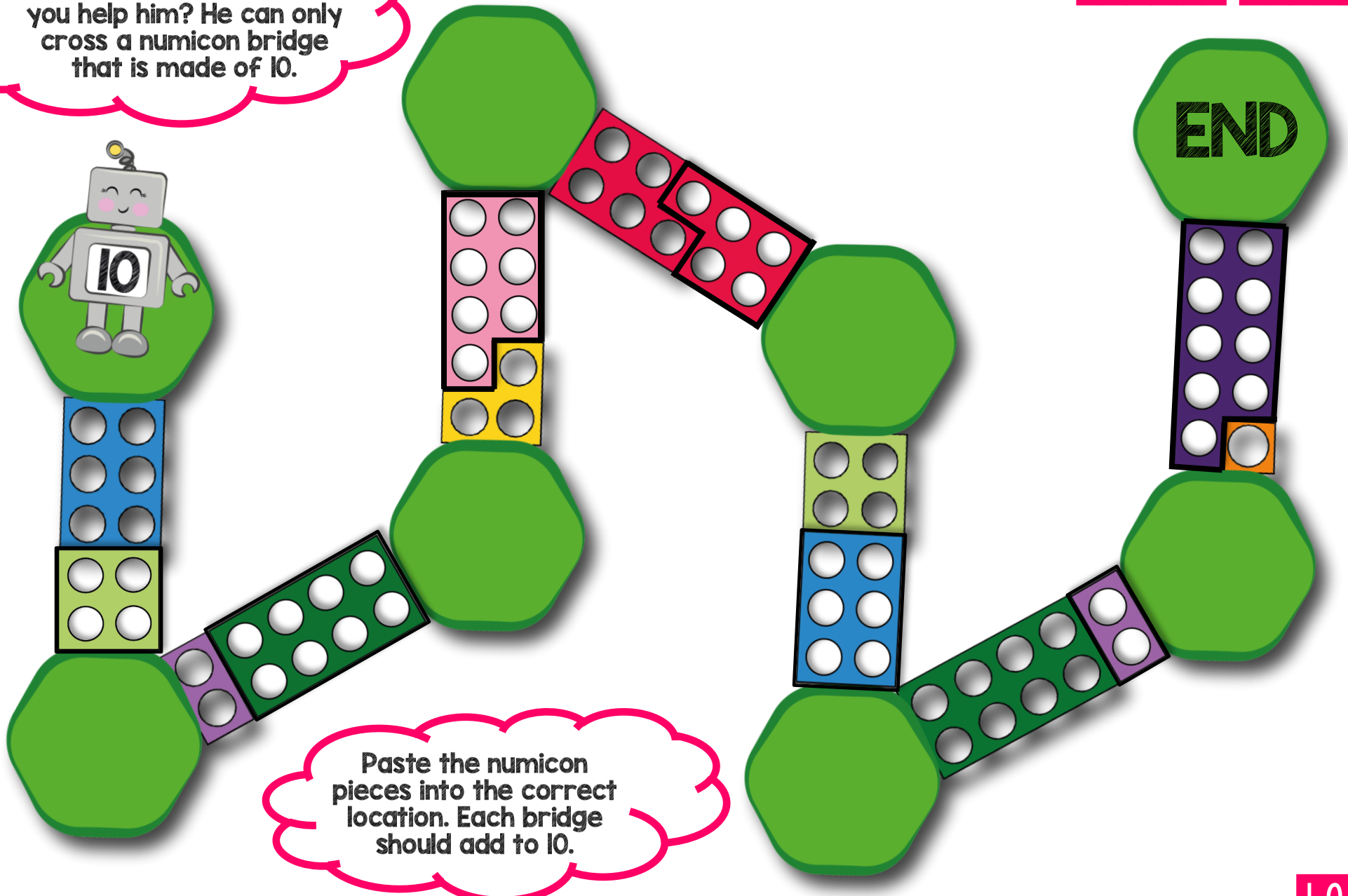

Rex the Robot is stuck. Can you help him? He can only cross a numicon bridge that is made of 10.

Paste the numicon pieces into the correct location. Each bridge should add to 10.

Make 5

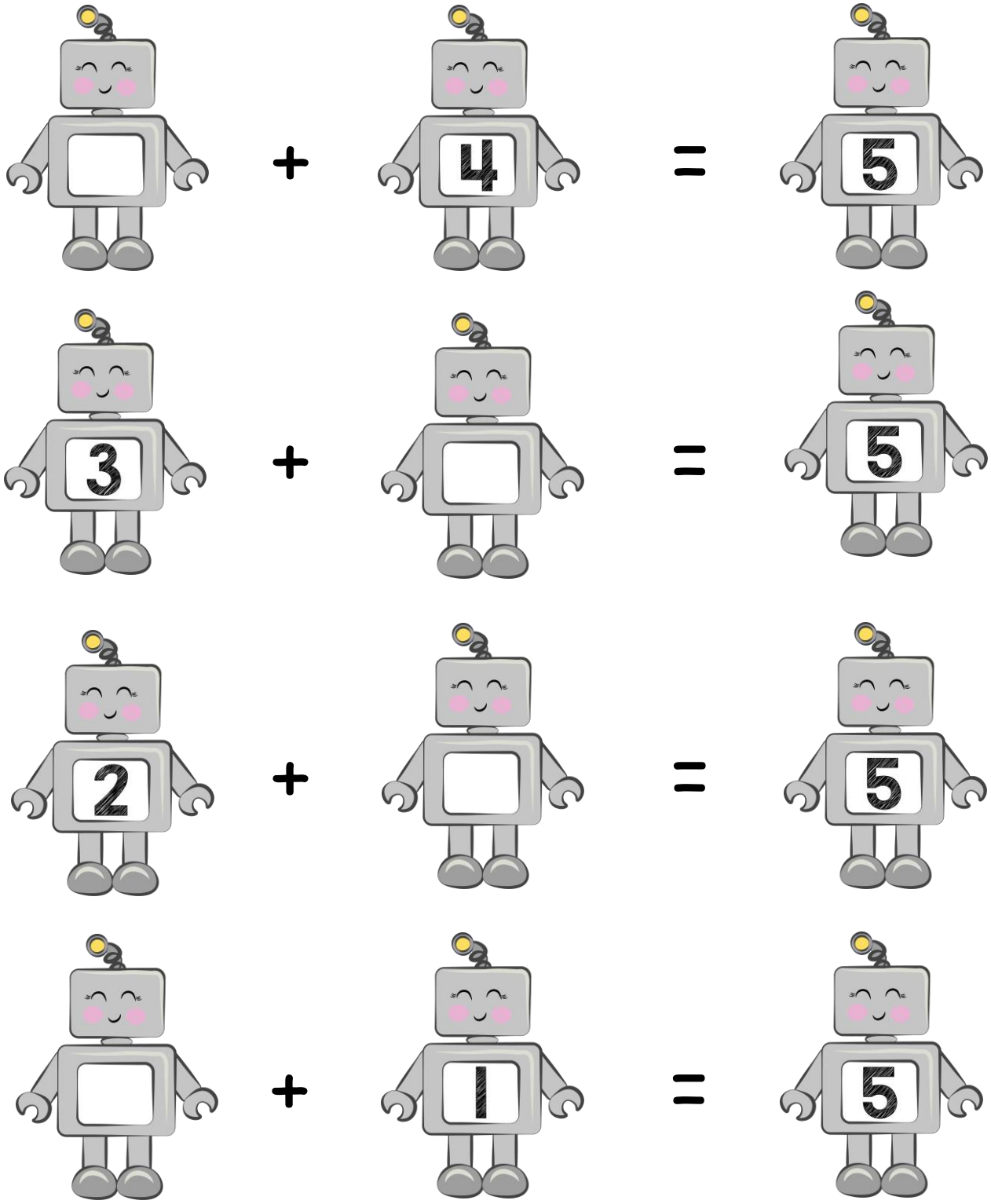

NUMBER BONDS

Make 10

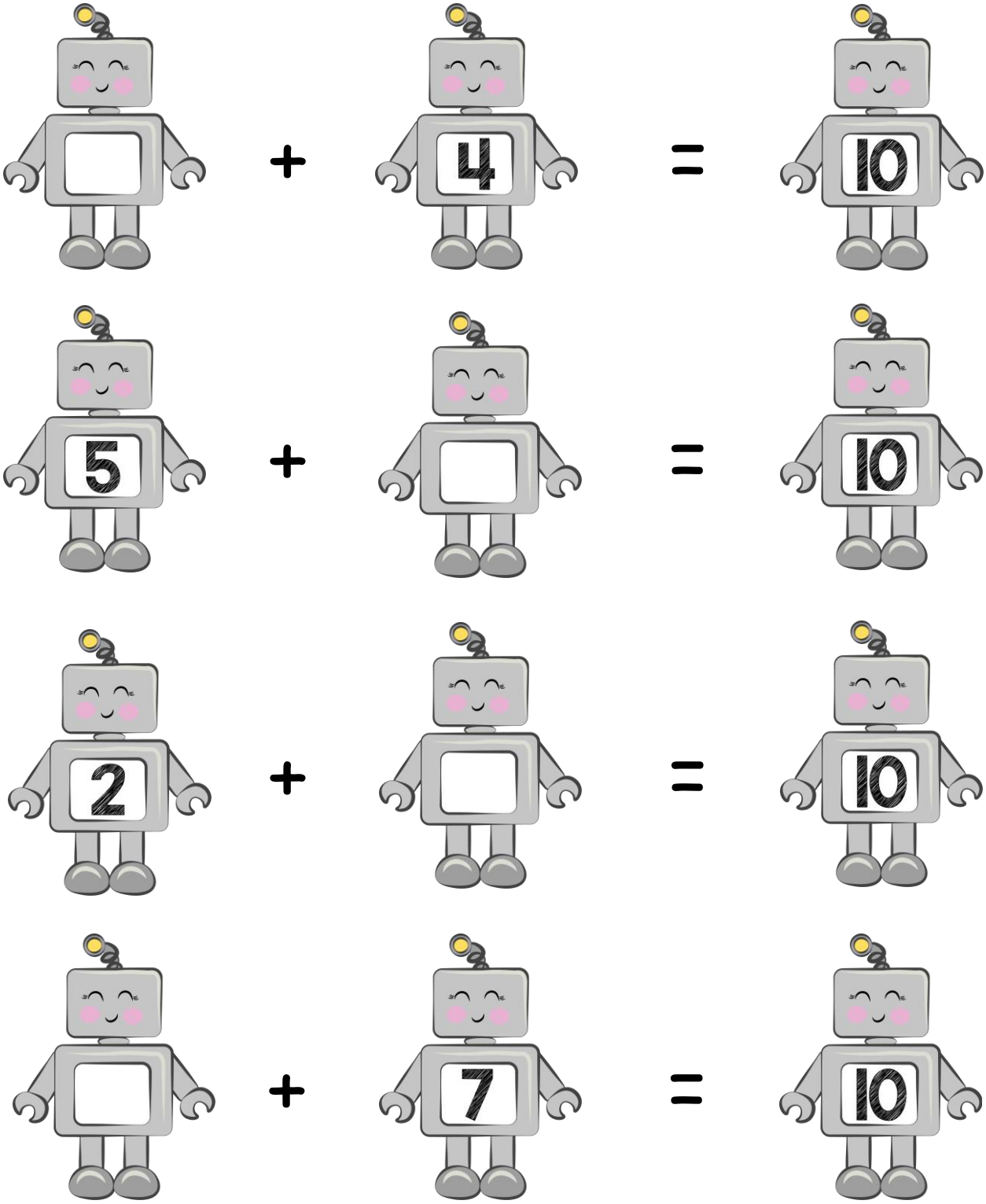

NUMBER BONDS

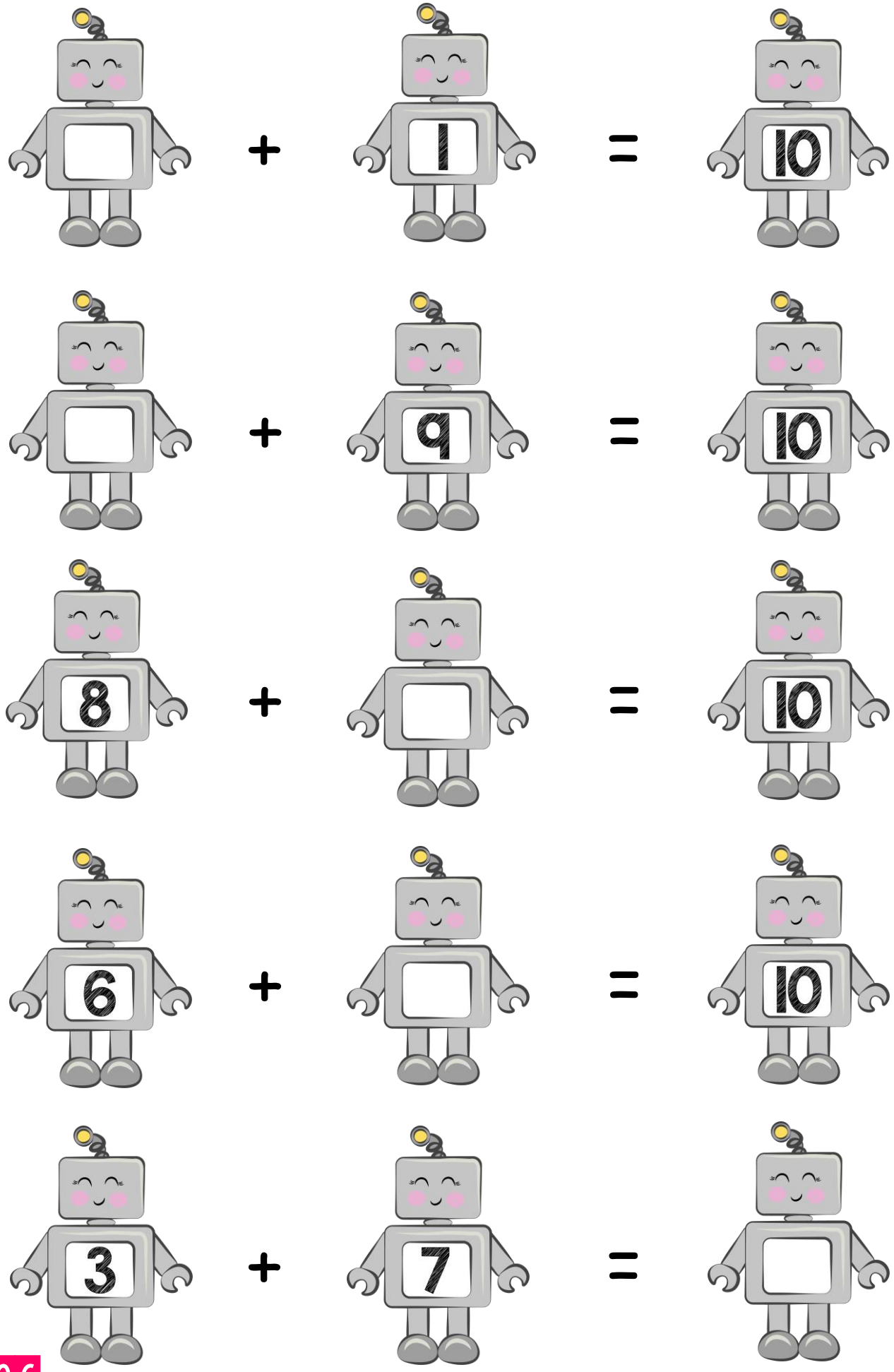
+ 1 = 10
+ 9 = 10
8 + = 10
6 + = 10
3 + 7 =

Catching Flies

TEN-FRAMES

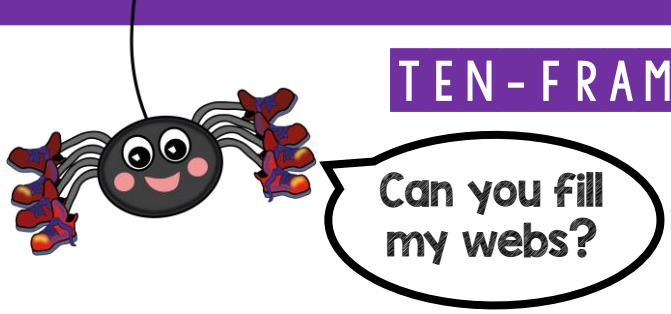

3

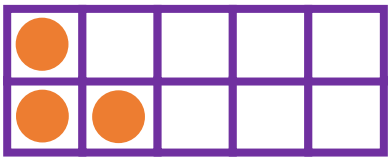

1

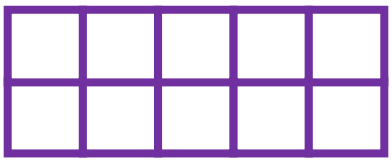

4

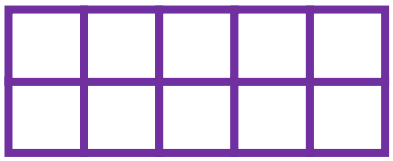

7

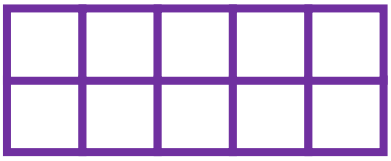

5

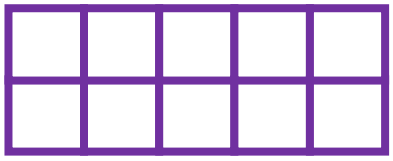

2

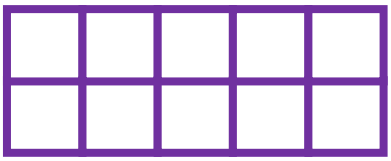

9

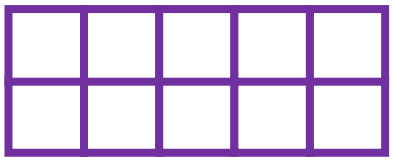

6

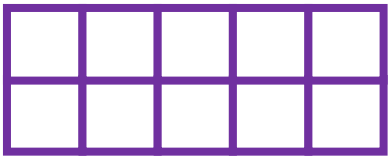

7

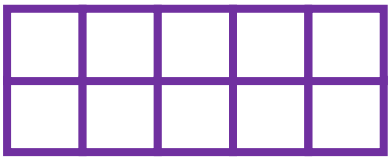

3

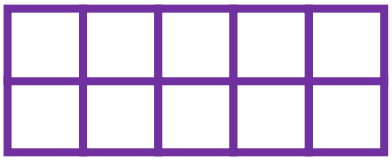

8

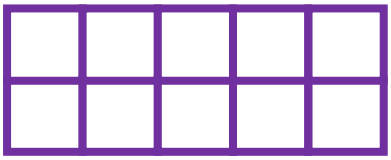

5

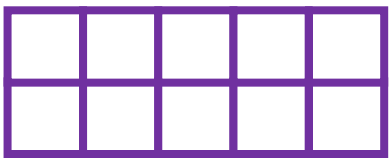

TEN-FRAMES

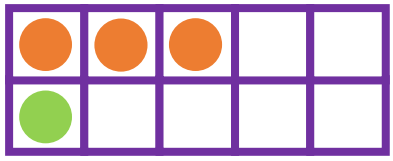

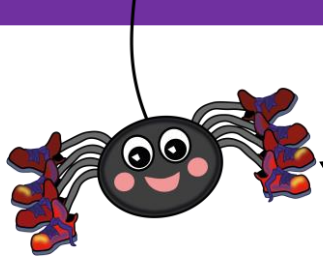

How many flies do I have?

3 + 1 = 4

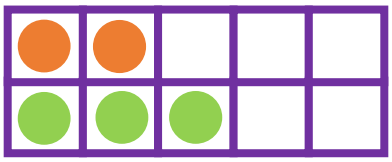

2 + 3 = ☐

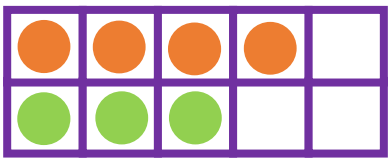

4 + 3 = ☐

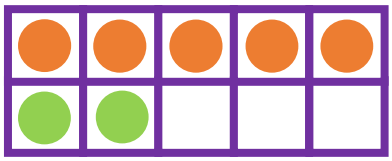

5 + 2 = ☐

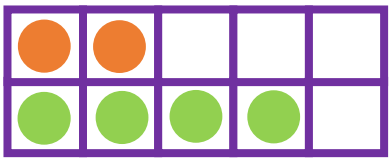

2 + 4 = ☐

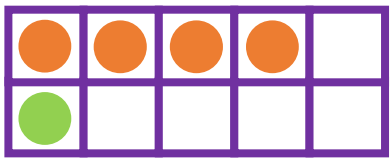

4 + 1 = ☐

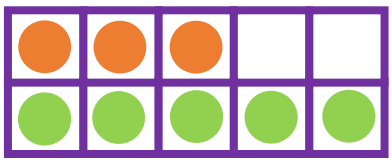

3 + 5 = ☐

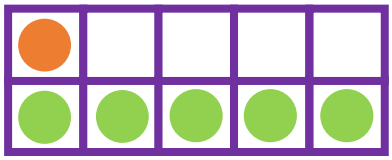

1 + 5 = ☐

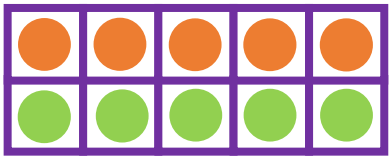

5 + 5 = ☐

TEN-FRAMES

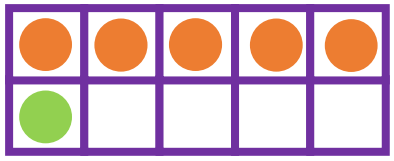

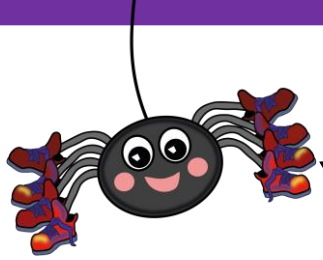

How many flies do I have?

5 + 1 = ☐

4 + 2 = ☐

5 + 2 = ☐

1 + 3 = ☐

4 + 5 = ☐

3 + 5 = ☐

3 + 3 = ☐

2 + 2 = ☐

5 + 3 = ☐

ADDITION

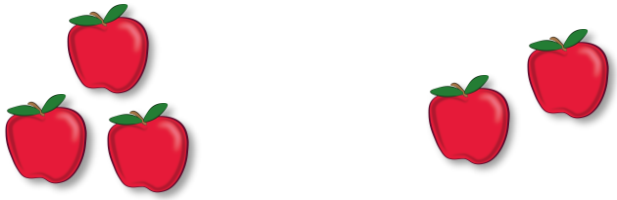

☐ + ☐ = ☐

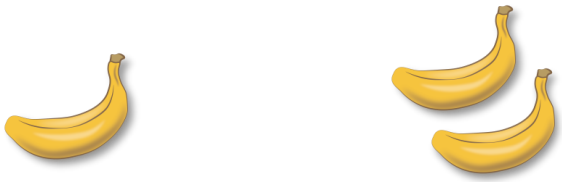

☐ + ☐ = ☐

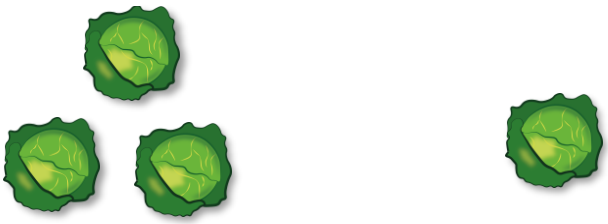

☐ + ☐ = ☐

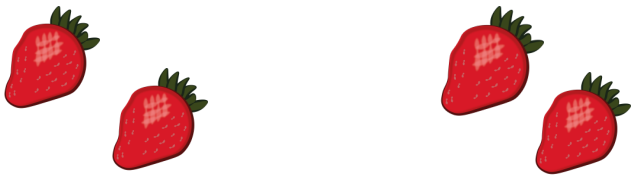

☐ + ☐ = ☐

ADDITION

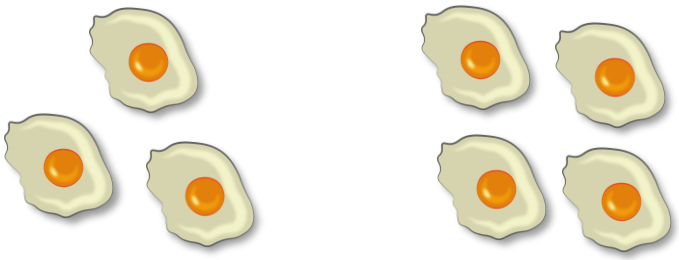

□ + □ = □

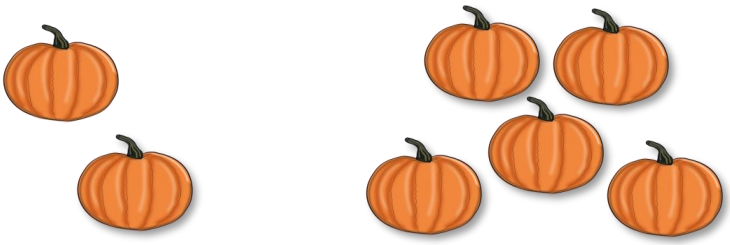

□ + □ = □

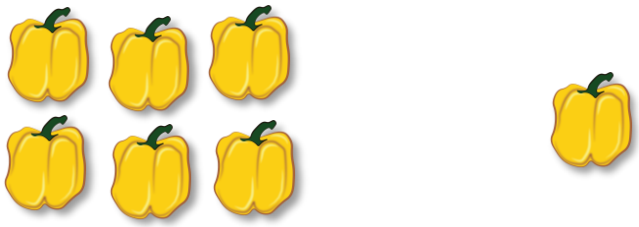

□ + □ = □

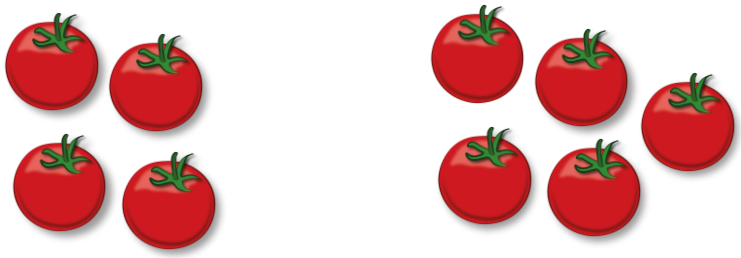

□ + □ = □

Ordering eggs

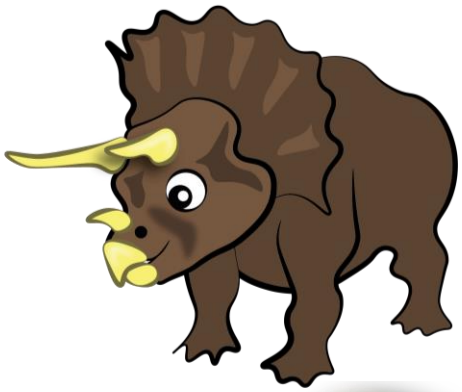

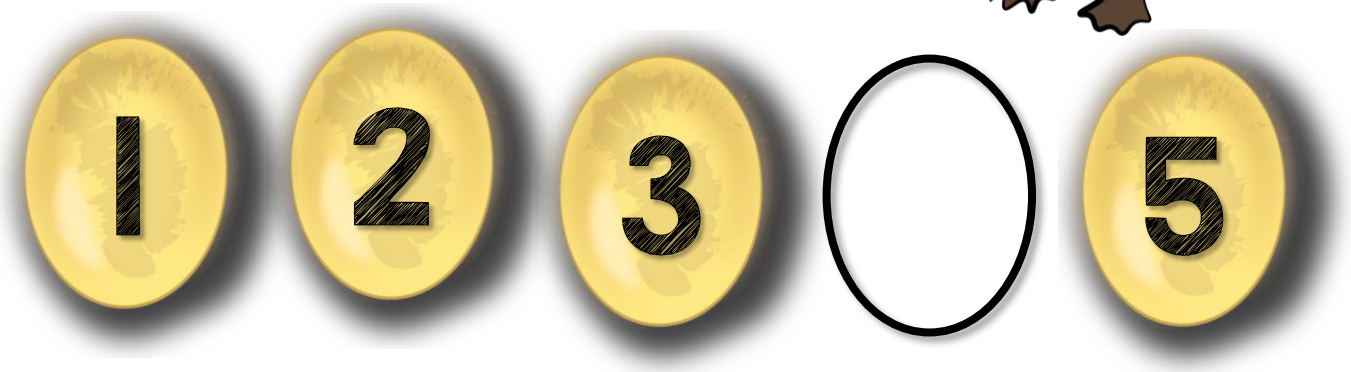

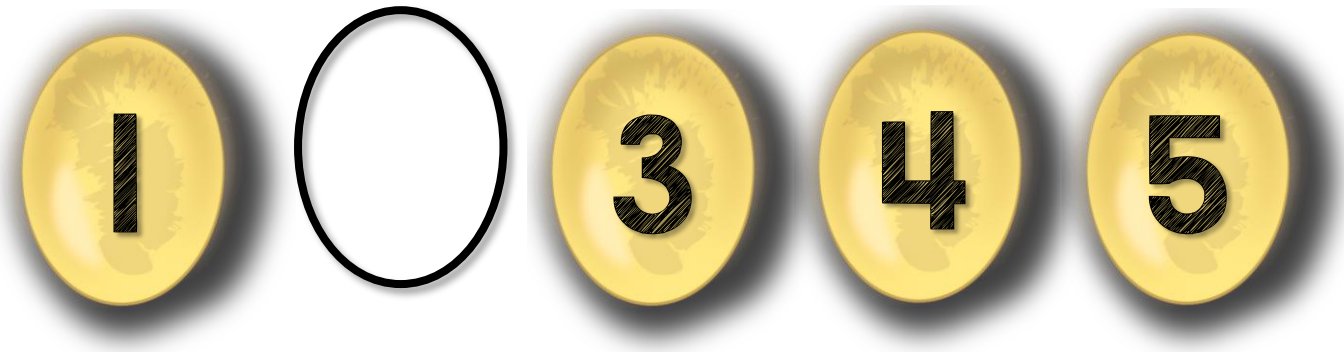

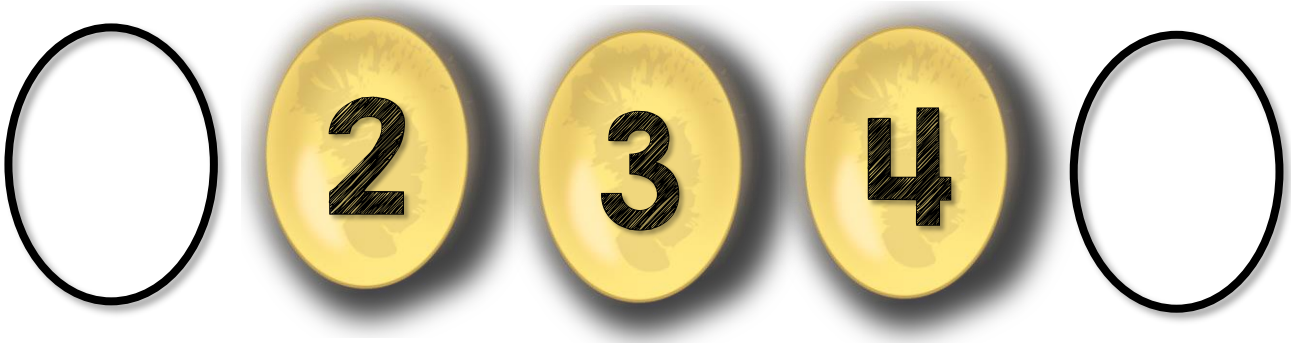

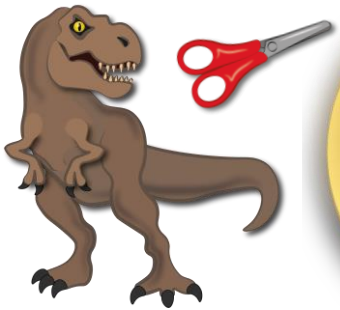

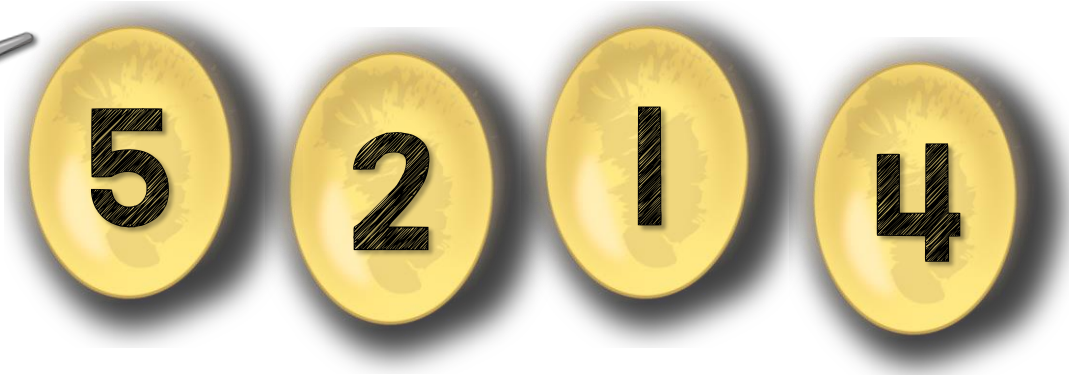

2 ◯ 4 5 ◯ 7 8

◯ 5 6 7 8 ◯ 10

1 2 3 ◯ 5 ◯ 7

◯ 3 ◯ 5 ◯ 7 ◯

4 5 6 ◯ 8 ◯ ◯

6 2 7 4 10 8 6

4 9 6 9 4 3

12A

Continue the pattern

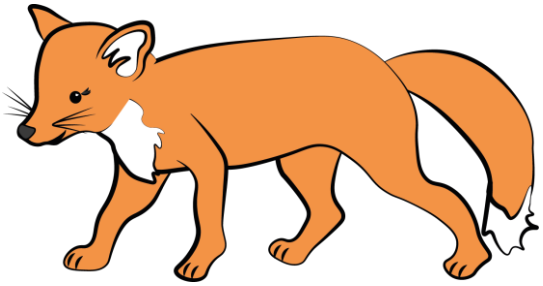

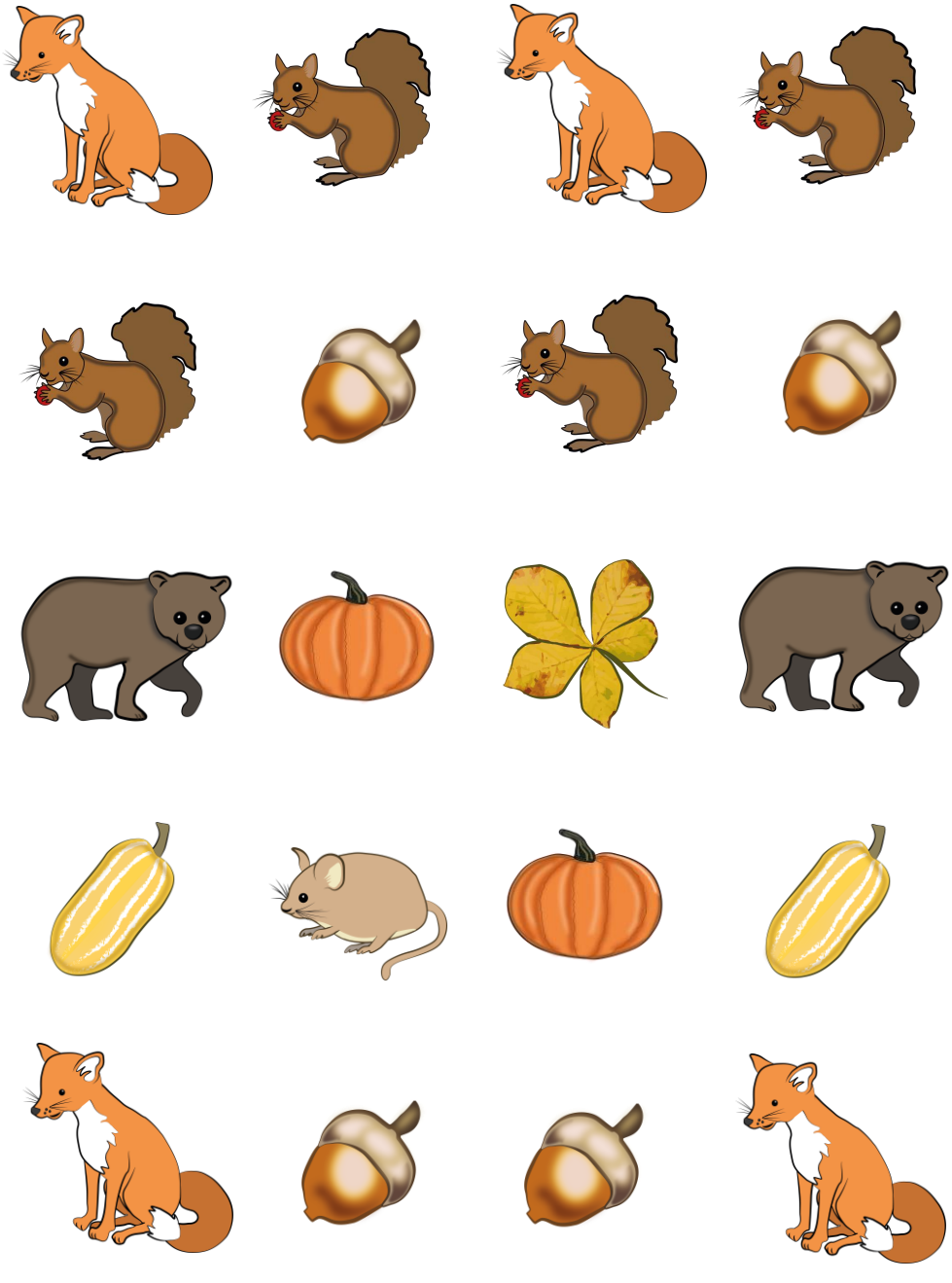

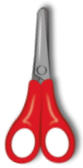

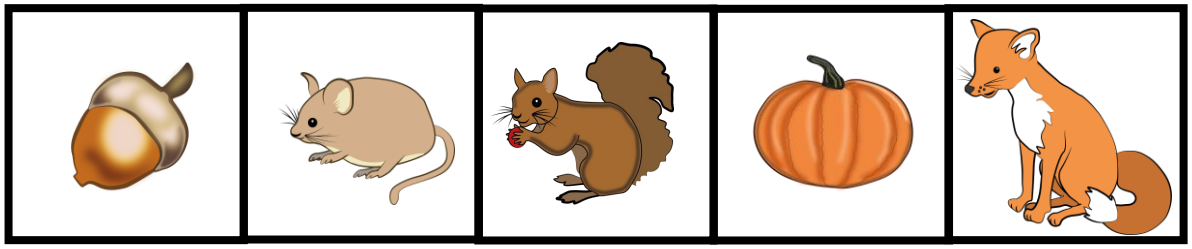

13A

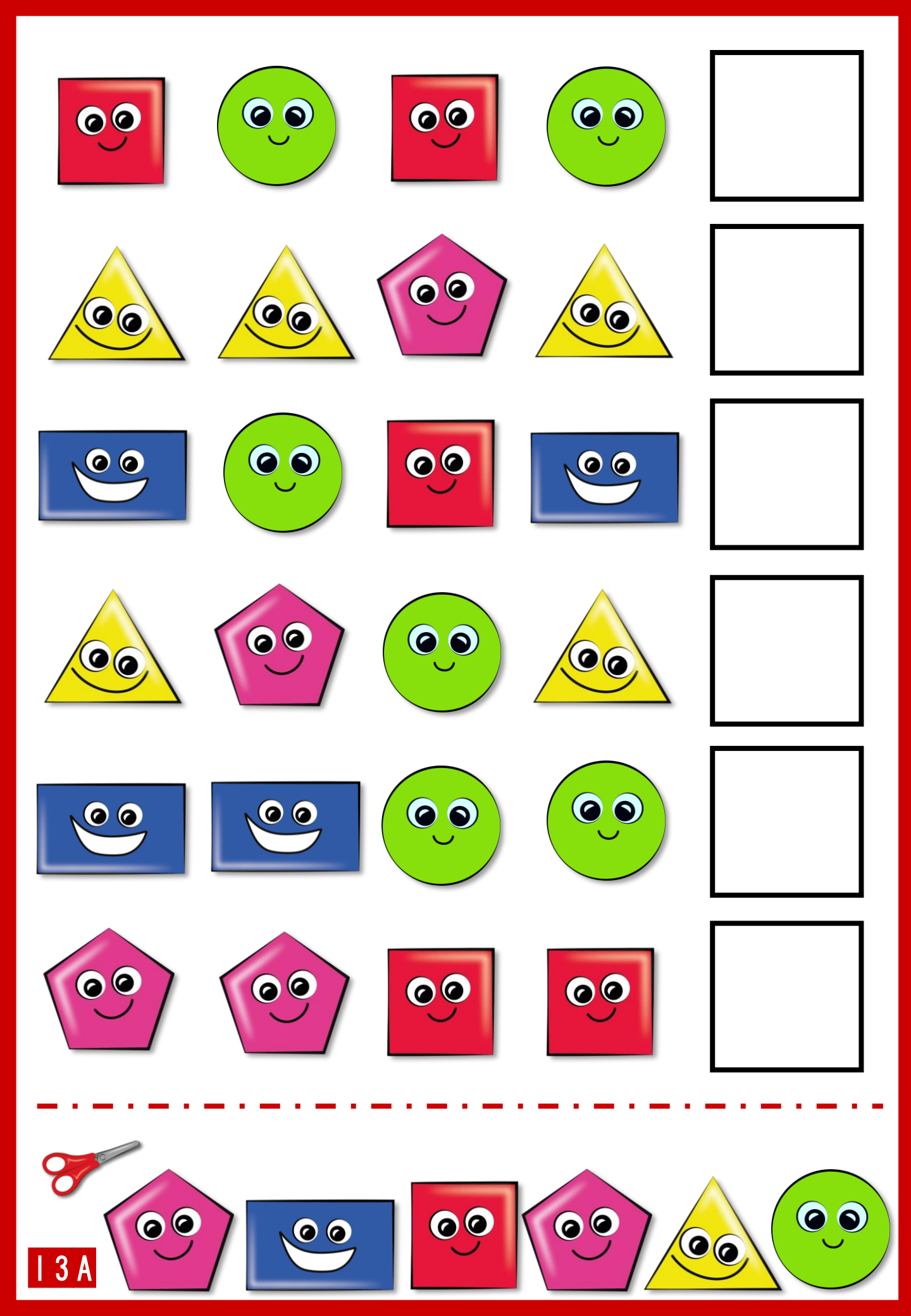

13A

Sort the shapes

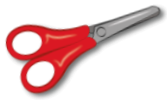

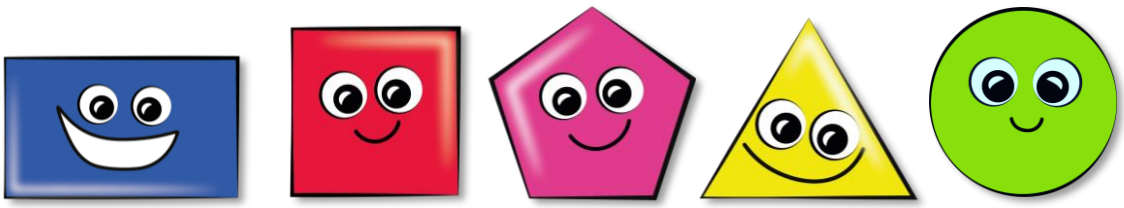

Rectangle	
Square	Circle
Triangle	Pentagon

13B

Sort the shapes

I have 6 sides.
I'm a hexagon

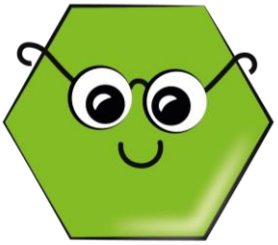

Less than 3 sides	3 sides
4 sides	5 sides

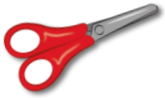

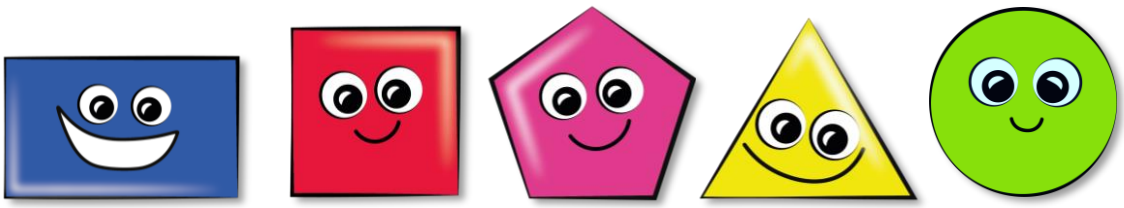

Sort the shapes

I have 3 vertices (corners).

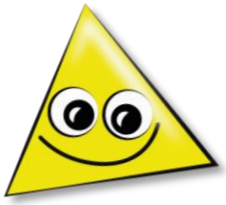

None	4 vertices
5 vertices	6 vertices

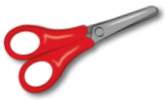

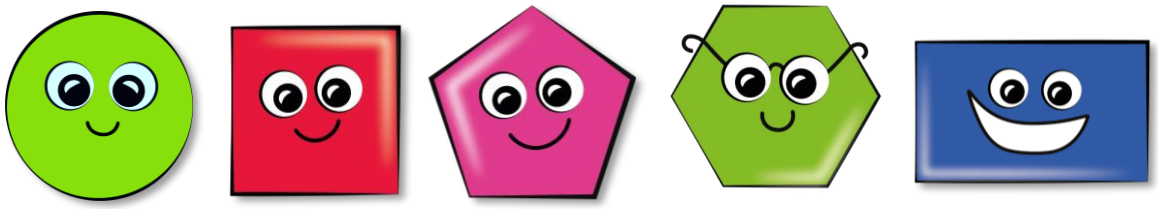

I spy

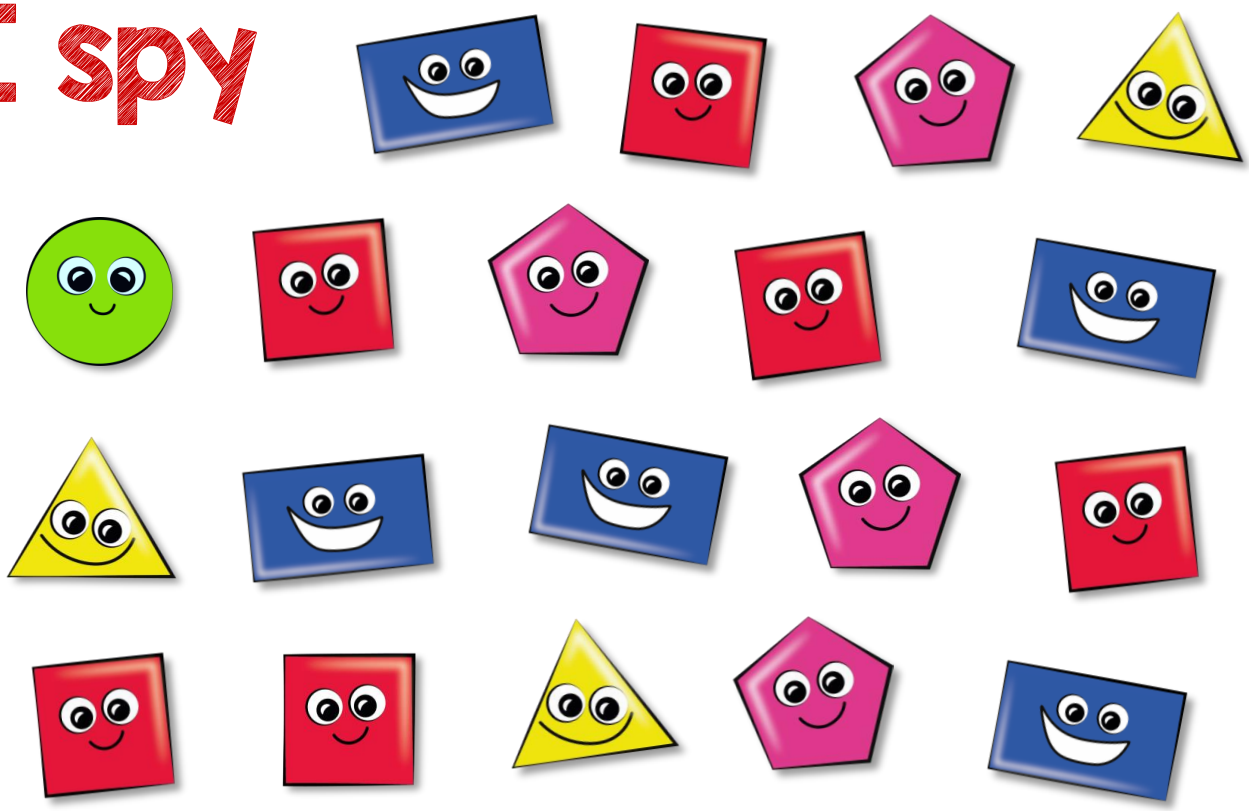

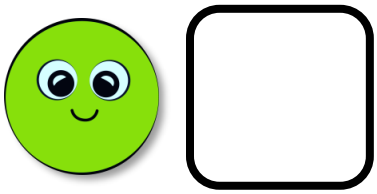

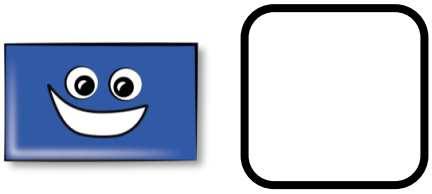

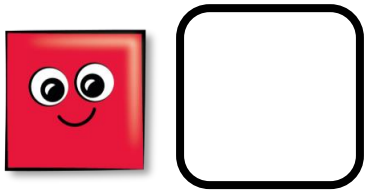

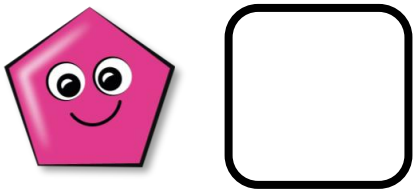

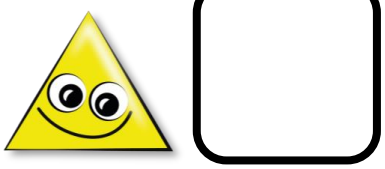

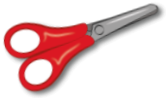

What shapes can you see?

Count the shapes.

3 6 1 4 5

Pictograph

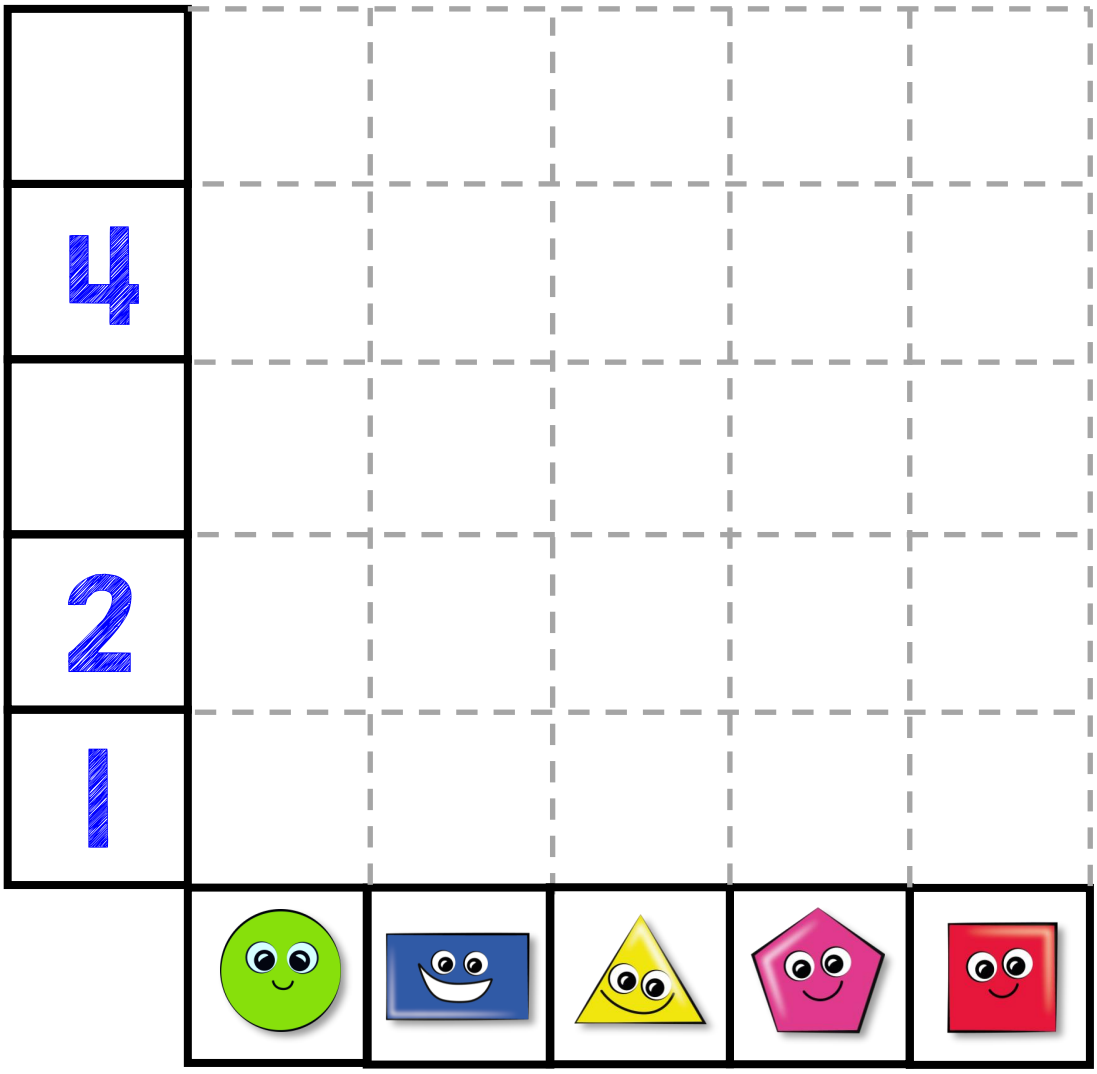

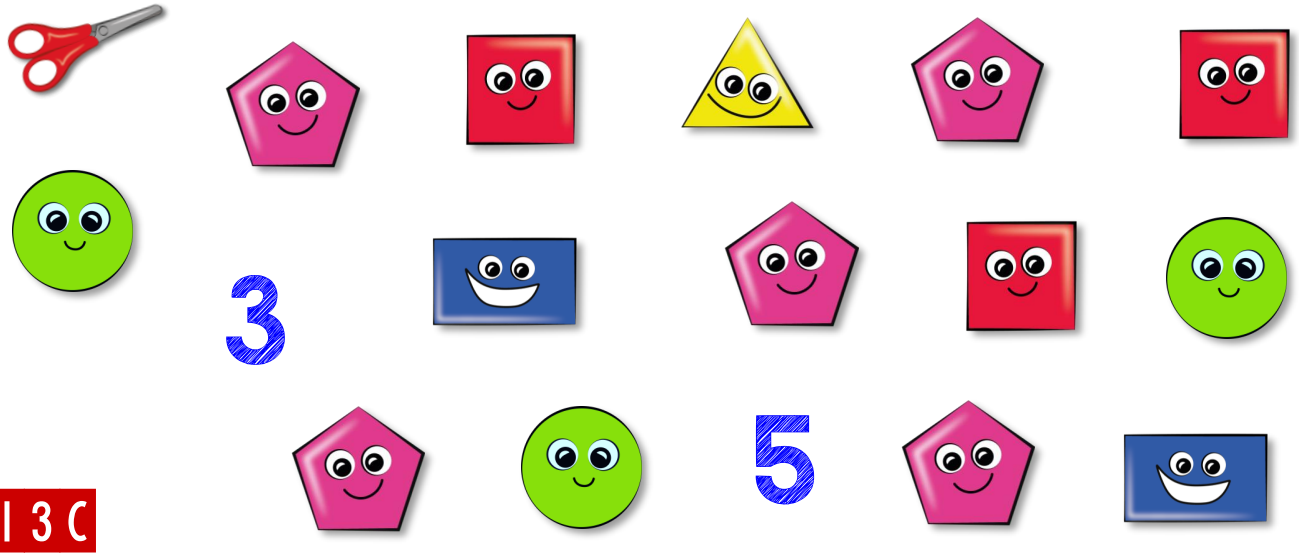

Colour by number

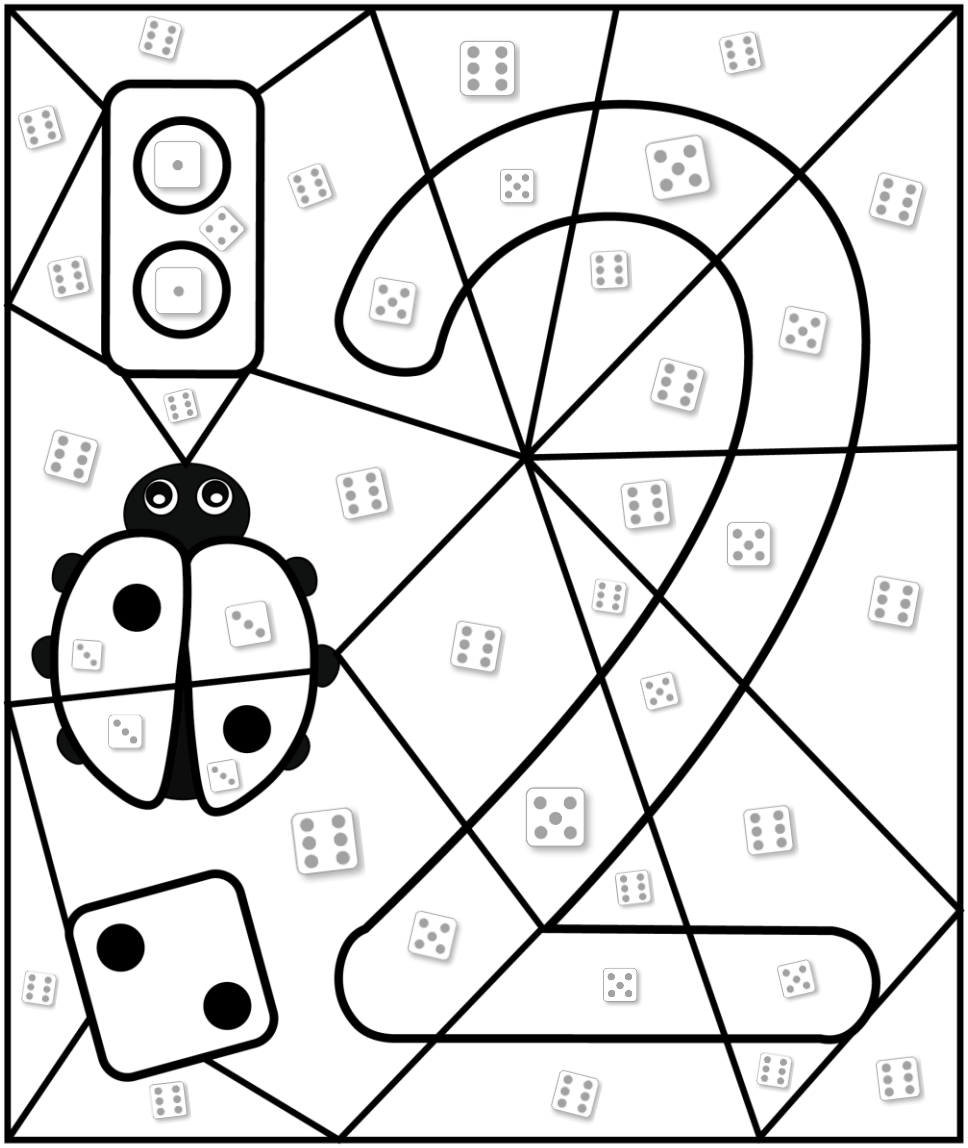

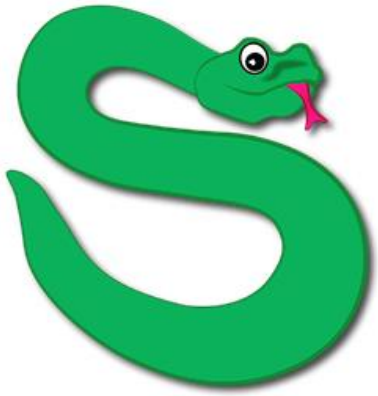

1	black	2	yellow	3	red
4	purple	5	blue	6	green

EYFS / KS1
Home learning activity pack

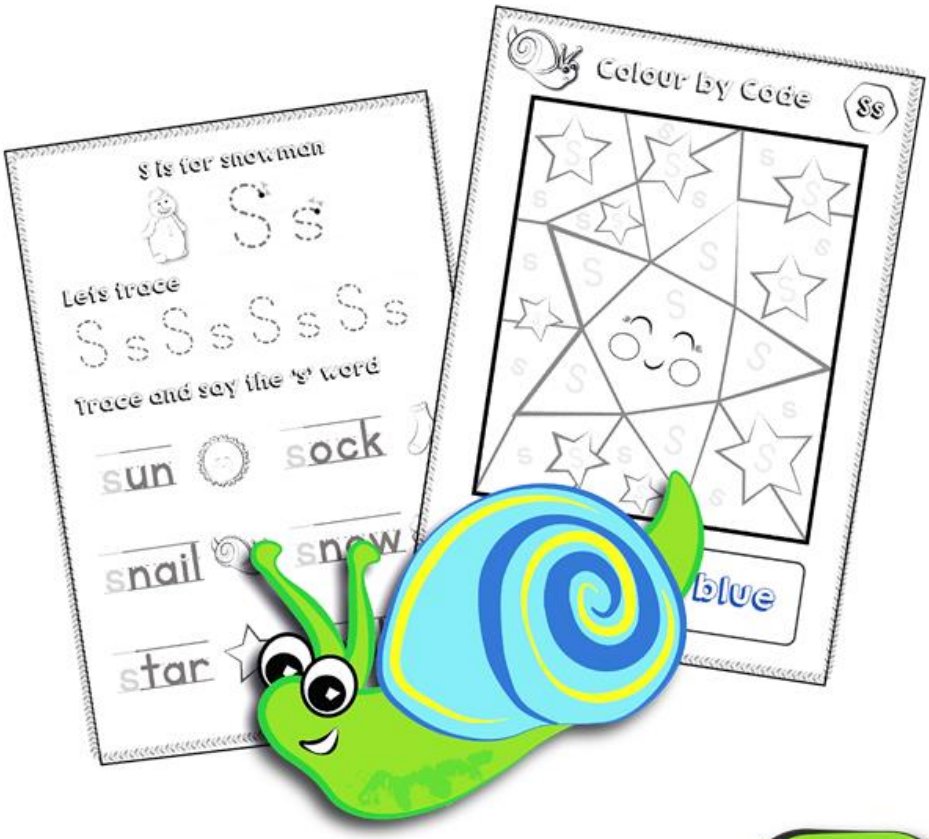

Forming letters & beginning sounds

Ss

OUR NEW LETTER 'S'
HOME LEARNING EARLY LITERACY PACK
CLICK HERE TO VIEW

PSHE 2020

Email:
info@ecpublishing.co.uk

Website:
www.ecpublishing.co.uk

TOP TES PSHE + CITIZENSHIP PROVIDER, WITH 2 MILLION FREE DOWNLOADS SO FAR.

Check out our website, for free resources

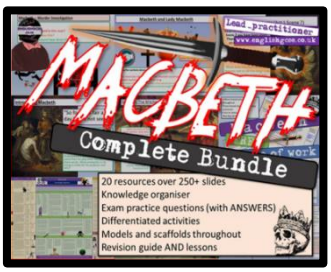

English

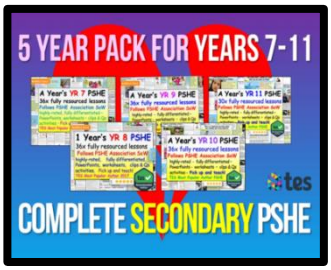

Secondary PSHE

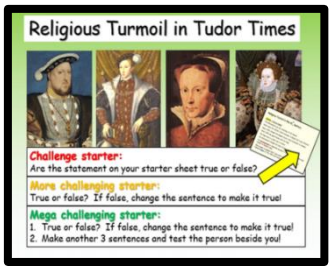

History

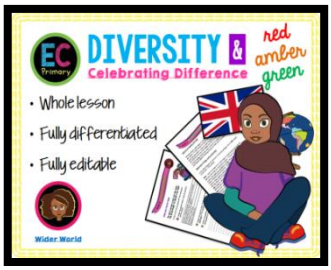

Primary PSHE

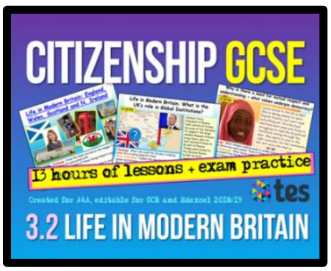

Citizenship

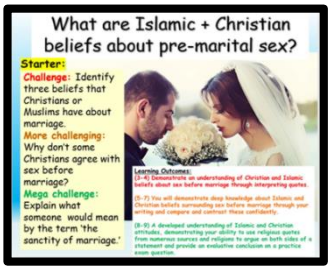

RE

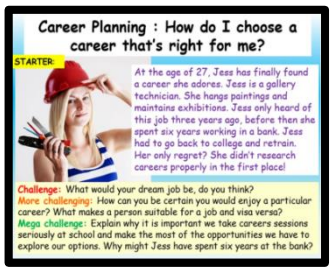

Careers

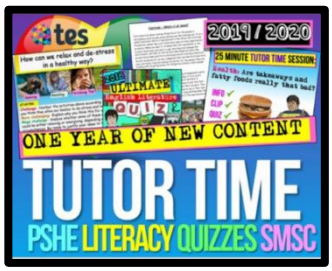

Tutor time

Follow us on twitter: @ec_publishing or facebook

Thanks for choosing EC Resources

©EC Publishing Ltd 2019
©Lead Practitioner English 2019