Name : _____ Score : _____

Teacher : _____ Date : _____

Filling In Time On Clocks

Fill out each missing clock based off the time of its pair.

1) 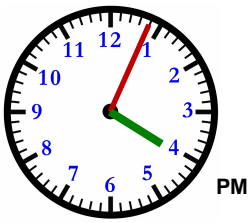

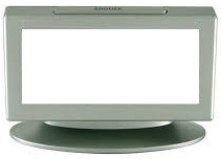

2) 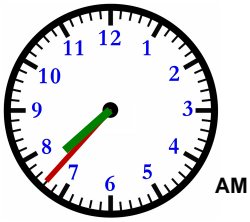

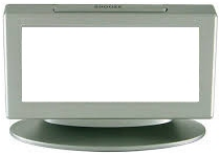

3) 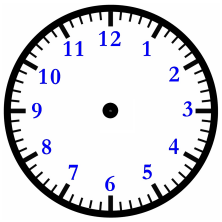

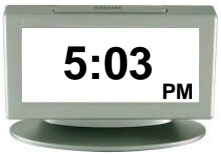

4) 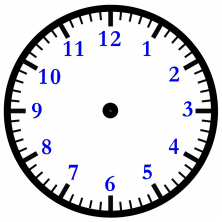

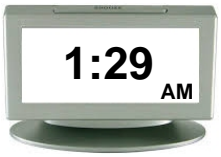

5) 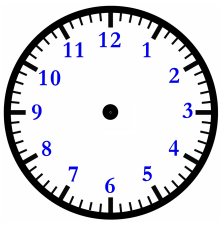

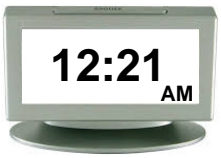

6) 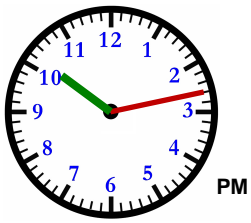

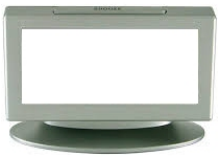

7) 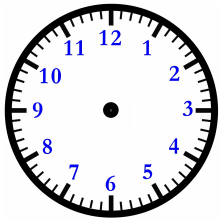

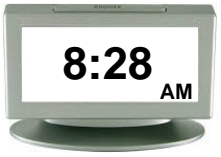

8) 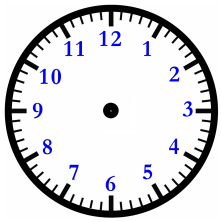

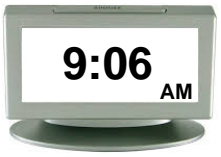

9) 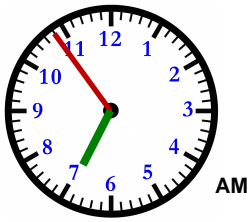

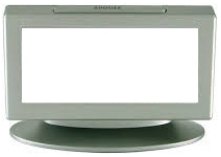

10) 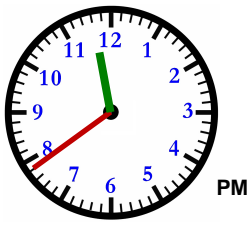

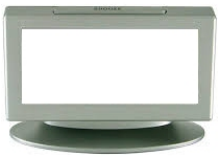

Name : _____ Score : _____

Teacher : _____ Date : _____

Filling In Time On Clocks

Fill out each missing clock based off the time of its pair.

1) 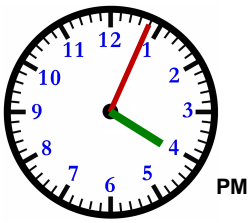

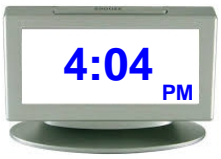

2) 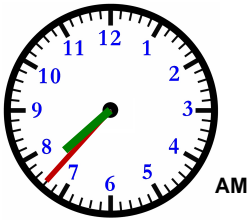

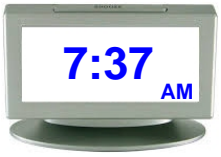

3) 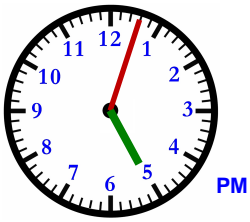

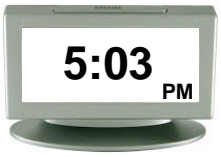

4) 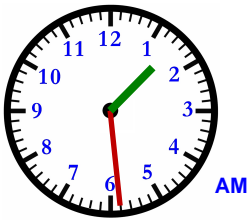

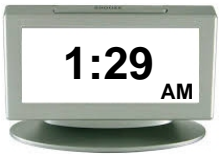

5) 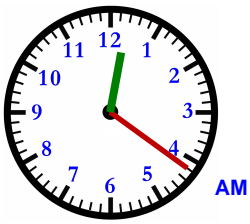

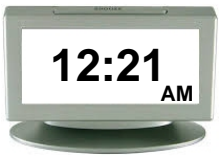

6) 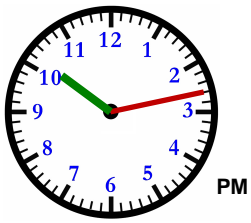

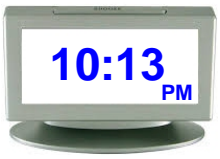

7) 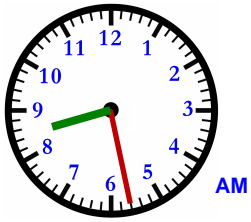

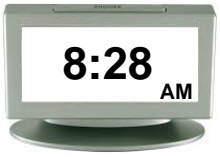

8) 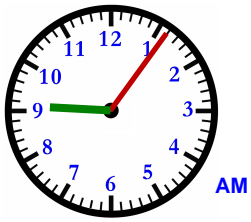

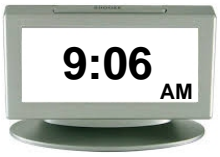

9) 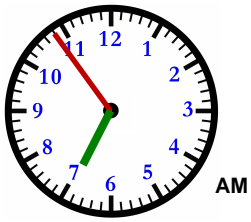

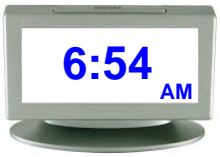

10) 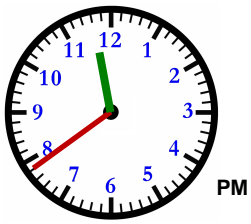

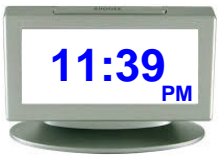

Math-Aids.Com

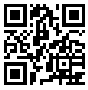