# Year 2 Maths Activity Mat

②

## Section 1

Use the correct sign **< or >** to make these true:

15 ☐ 20  13 ☐ 8

## Section 2

What are the missing numbers?

| | | | | | | | |
|---|---|---|---|---|---|---|---|
| 0 | 5 | 10 | | | 25 | 30 | |

## Section 3

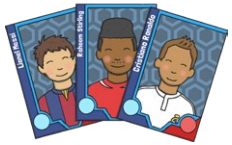

Billy has 34 football cards. Max has 22 more. How many cards has Max got?

☐

## Section 4

Which number is the odd one out? Explain how you know.

**18**  **26**  **15**  **82**  **74**

.....

.....

## Section 6

Dance class starts at half past 9. It takes half an hour to get there. What time does Kim need to set off, to get there on time?

☐

## Section 5

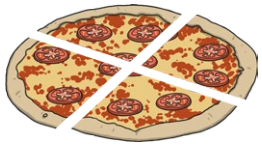

Kate eats $\frac{1}{4}$ of a pizza. What fraction of the pizza is left?

☐

## Section 7

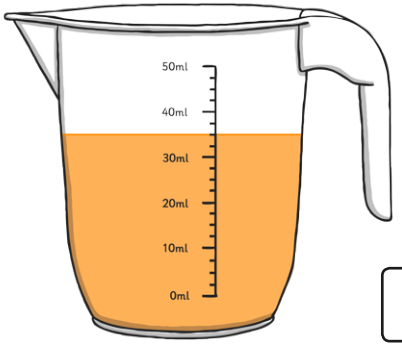

How much juice is in the jug?

☐

## Section 8

Are these correct? If not, can you make them right?

12 + 52 = 74

106 – 13 = 91

48 – 15 = 33

**Year 2 Maths Activity Mat:** 2

Answers

## Section 1

Use the correct sign **< or >** to make these true:

15 **<** 20 13 **>** 8

## Section 2

What are the missing numbers?

| | | | | | | | |
|---|---|---|---|---|---|---|---|
| 0 | 5 | 10 | **15** | **20** | 25 | 30 | **35** |

## Section 3

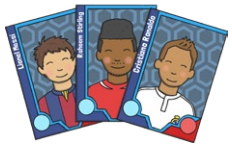

Billy has 34 football cards. Max has 22 more. How many cards has Max got?

**56**

## Section 4

Which number is the odd one out? Explain how you know.

**18** **26**

**15**

**82** **74**

**15 because it is an odd number.**

## Section 6

Dance class starts at half past 9. It takes half an hour to get there. What time does Kim need to set off, to get there on time?

**9 o'clock**

## Section 5

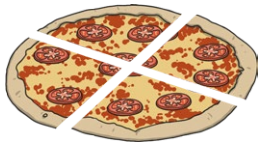

Kate eats $\frac{1}{4}$ of a pizza. What fraction of the pizza is left?

$\frac{3}{4}$

## Section 7

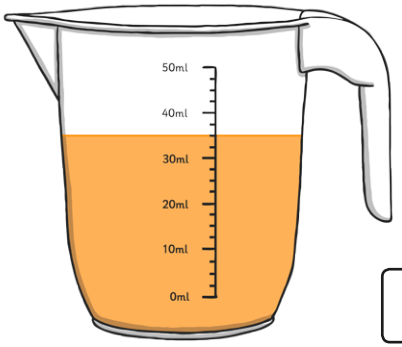

How much juice is in the jug?

**35ml**

## Section 8

Are these correct? If not, can you make them right?

12 + 52 = 74

**No, 12 + 52 = 64**

106 – 13 = 91

**No, 106 - 13 = 93**

48 – 15 = 33

**Yes**