Ordering numbers

1 Who has the greatest number of marbles?

Mo	Tommy	Dora
100, 10, 10, 10	100, 100	100, 10

_____ has the greatest number of marbles.

2

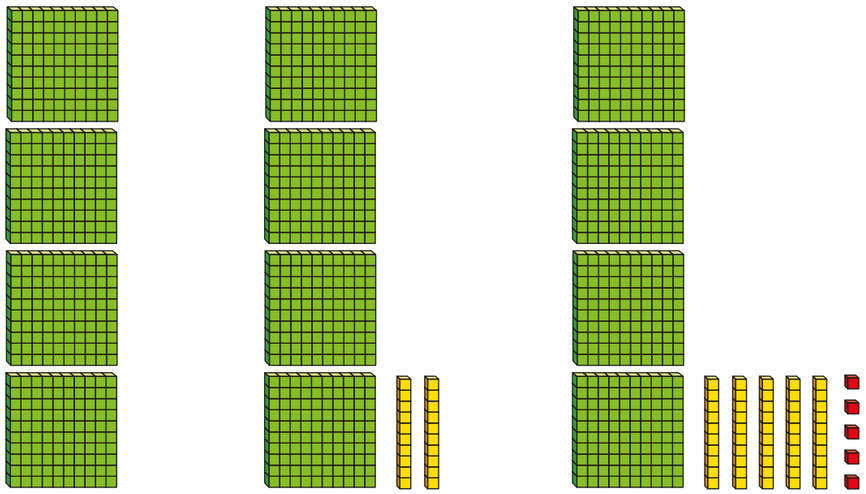

Which is the smallest number: A, B or C? Circle your answer.

A B C

3 Circle the greatest number in each list.

a) 250 400 130 290

b) 315 390 326 305

c) 718 712 710 719 716

d) 435 348 438 84

4 Write each list of numbers in order.
Start with the smallest number.

a) 412 718 429 405

_____

b) 73 99 200 620

_____

c) 1,000 595 509 95

_____

5

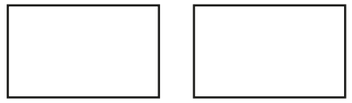

Write two numbers that are greater than 644 and less than 652

© White Rose Maths 2019

6

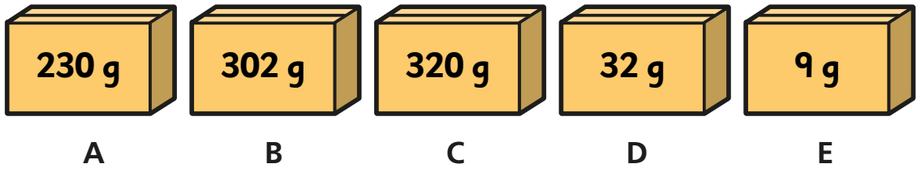

a) Write the weights of the boxes in order.
Start with the lightest box.

_____

b) These are the heights of the people in one family.

John	Gemma	Brett	Kim	Dani
185 cm	126 cm	175 cm	53 cm	170 cm

Who is the 3rd tallest person?

The 3rd tallest person is _____.

7

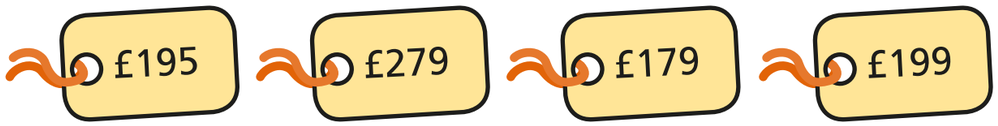

Here are the prices of 4 bikes.

Write the prices in order. Start with the most expensive.

_____

8 **a)** These numbers are in order. One digit is missing.

4 _ 5 46 _ _ 58

smallest greatest

What could the missing digits be?

_____

_____

b) These numbers are in order. One digit is missing.

4 _ 5 46 _ _ 58

greatest smallest

What could the missing digits be?

_____

_____

9 Each number has the same digit missing.

_ 56 < 7 _ 3 < 75 _

How many different numbers could replace the missing digits?

_____

_____

© White Rose Maths 2019