Year 3 Summer-Themed

Maths Activity Booklet

Answers

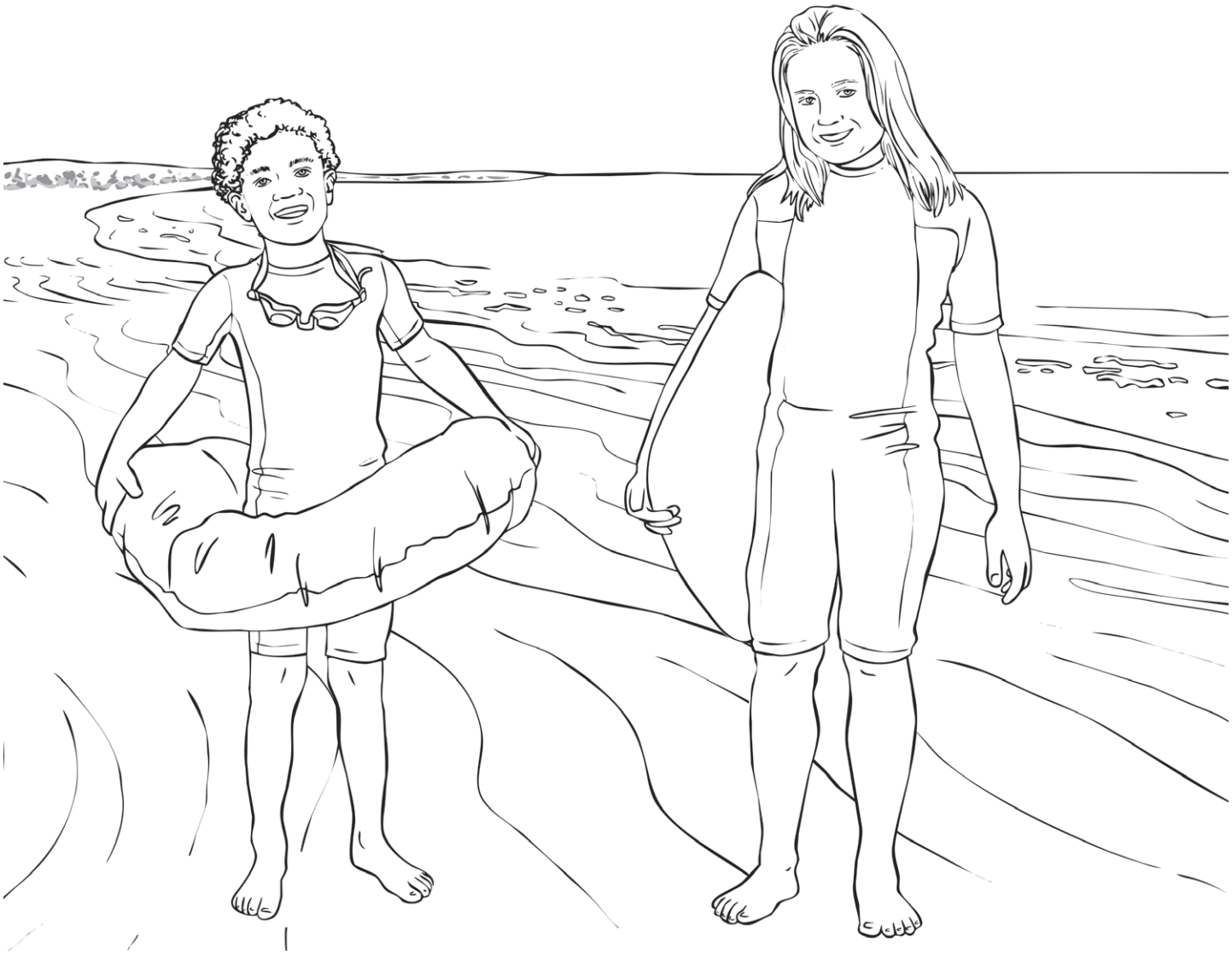

visit twinkl.com

Summertime Colour by Calculations

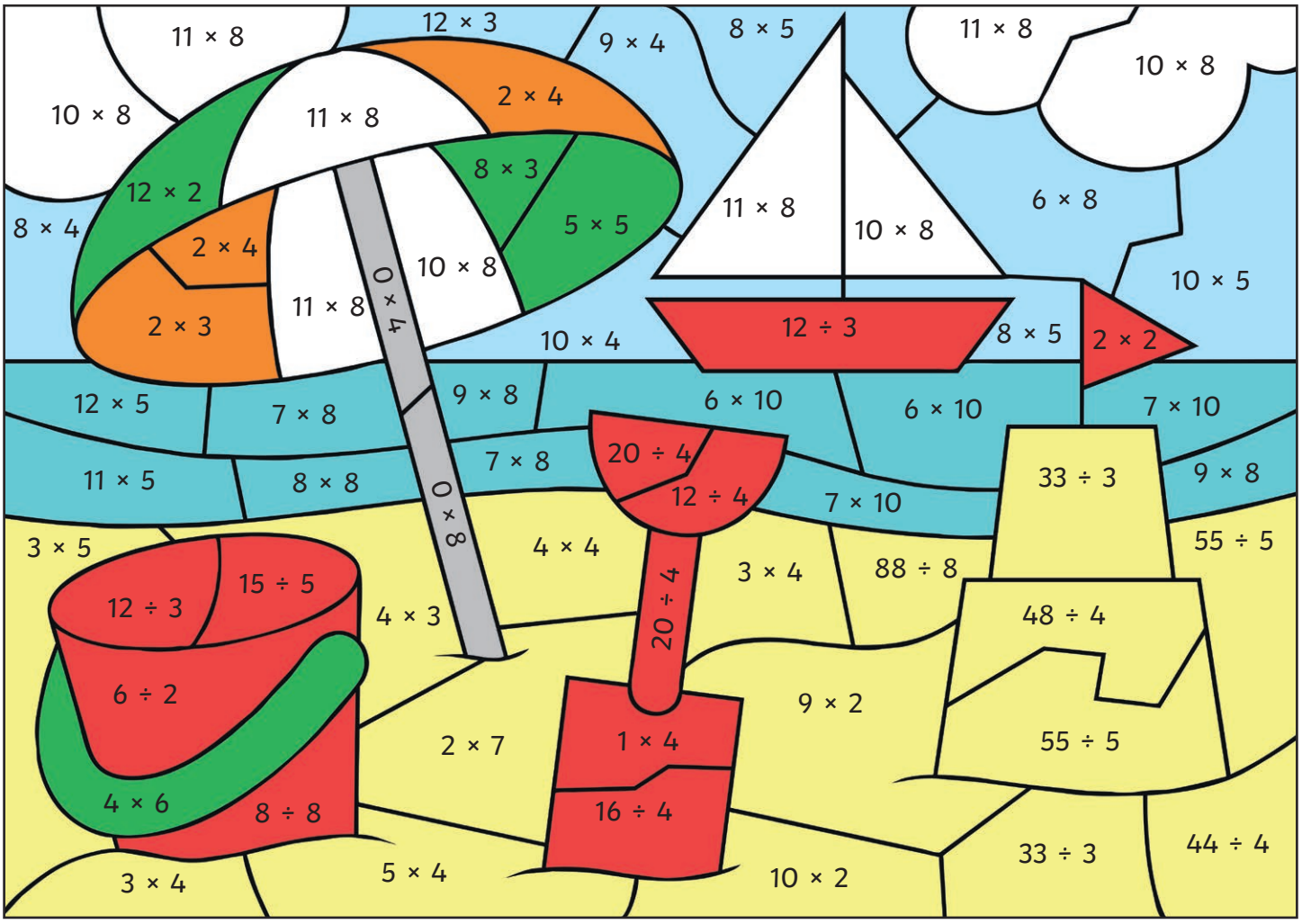

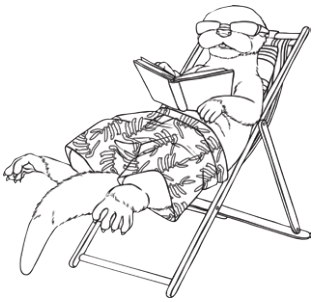

Use the key to colour the summer-themed picture.

Grey:	Red:	Orange:	Yellow:	Green:	Light Blue:	Dark Blue:	White:
0	1 - 5	6 - 10	11 - 20	21 - 30	31 - 50	51 - 79	80 - 100

visit twinkl.com

At the Beach Café

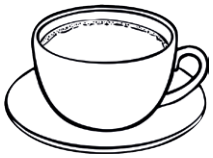

Use the Beach Café menu to work out how much each customer has spent.

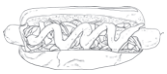

Menu

Cola	65p	Small chips	£1.50
Lemonade	60p	Large chips	£2.10
Tea	80p	Ice cream	£1.20
Coffee	£1	Pizza	£3.00
Ham sandwich	£2.20		

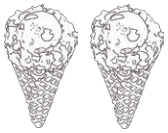

Table 1

Cola **65p**

Ice cream **£1.20**

Total **£1.85**

Table 2

Tea **80p**

Coffee **£1.00**

Pizza..... **£3.00**

Ham sandwich **£2.20**

Total **£7.00**

Table 3

2 × Tea £1.60

Large chips £2.10

Total £3.70

Table 4

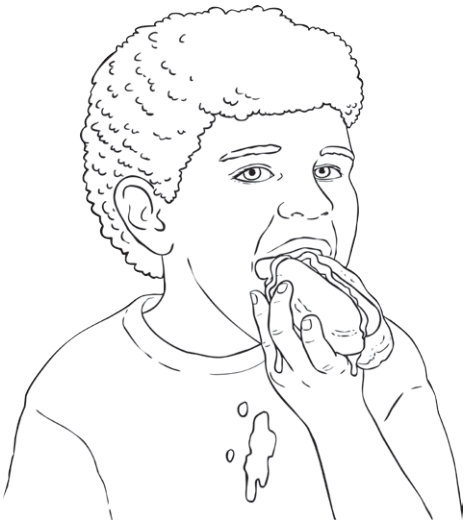

2 × Lemonade **£1.20**

Coffee **£1.00**

2 × Ice cream **£2.40**

Small chips..... **£1.50**

Total **£6.10**

visit twinkl.com

Counting in 3s Summer Maze

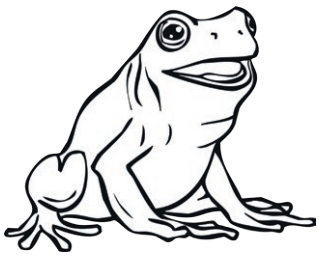

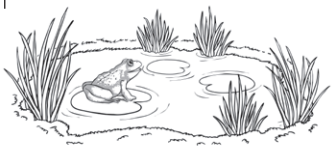

Help the frog find the path through the lily pad maze by counting on in threes from zero.

		0	**3**	**6**	**9**	**12**	24	33
		6		8		**15**		36
		9	12	**24**	**21**	**18**	24	27
		15		**27**		16		30
15	18	24	27	**30**	**33**	**36**	33	36
21		27		49		**39**		33
24	58	**54**	**51**	**48**	**45**	**42**	39	36
30		**57**		45		39		
21	64	**60**	66	69	72	75		
24		**63**		73		**81**		
51	54	**66**	**69**	**72**	**75**	**78**		

visit twinkl.com

Multiplication and Division Facts Summer Mosaic

Solve the calculations to reveal the hidden picture. Each answer has a special colour.

yellow = **1 – 6** | blue = **7 – 18** | red = **19 – 39** | green = **40 – 65** | black = **66 – 96**

72 ÷ 8	33 ÷ 3	27 ÷ 3	80 ÷ 8	4 × 3	36 ÷ 3	80 ÷ 8	21 ÷ 3	36 ÷ 4	24 ÷ 3	1 × 8
30 ÷ 3	36 ÷ 3	10 × 8	12 × 8	24 ÷ 3	21 ÷ 3	8 × 8	11 × 4	12 × 4	6 × 8	10 × 4
44 ÷ 4	9 × 8	1 × 8	36 ÷ 4	10 × 8	33 ÷ 3	6 × 8	32 ÷ 4	3 × 4	72 ÷ 8	10 × 4
11 × 8	27 ÷ 3	72 ÷ 8	24 ÷ 3	21 ÷ 3	11 × 8	11 × 4	5 × 8	6 × 8	8 × 8	7 × 8
12 × 8	3 × 3	21 ÷ 3	36 ÷ 3	4 × 3	9 × 8	36 ÷ 4	64 ÷ 8	12 × 4	30 ÷ 3	56 ÷ 8
7 × 4	4 × 8	8 × 3	4 × 4	3 × 8	9 × 3	33 ÷ 3	28 ÷ 4	5 × 8	72 ÷ 8	44 ÷ 4
2 × 8	7 × 3	11 × 3	9 × 3	12 × 3	36 ÷ 4	27 ÷ 3	8 ÷ 1	11 × 4	21 ÷ 3	1 × 8
12 ÷ 3	12 × 3	8 × 4	11 × 3	6 × 4	40 ÷ 8	12 × 4	8 × 1	5 × 8	7 × 8	11 × 4
4 ÷ 4	4 × 8	8 × 3	3 × 8	3 × 8	24 ÷ 8	5 × 8	10 × 4	6 × 8	12 × 4	5 × 8
1 × 4	7 × 3	9 × 4	12 × 3	10 × 3	8 ÷ 8	12 ÷ 4	11 × 4	7 × 8	8 × 8	48 ÷ 8
2 × 3	48 ÷ 8	20 ÷ 4	3 ÷ 3	16 ÷ 8	16 ÷ 4	15 ÷ 3	20 ÷ 4	32 ÷ 8	1 × 4	20 ÷ 4

visit twinkl.com

Summertime I Spy and Calculations

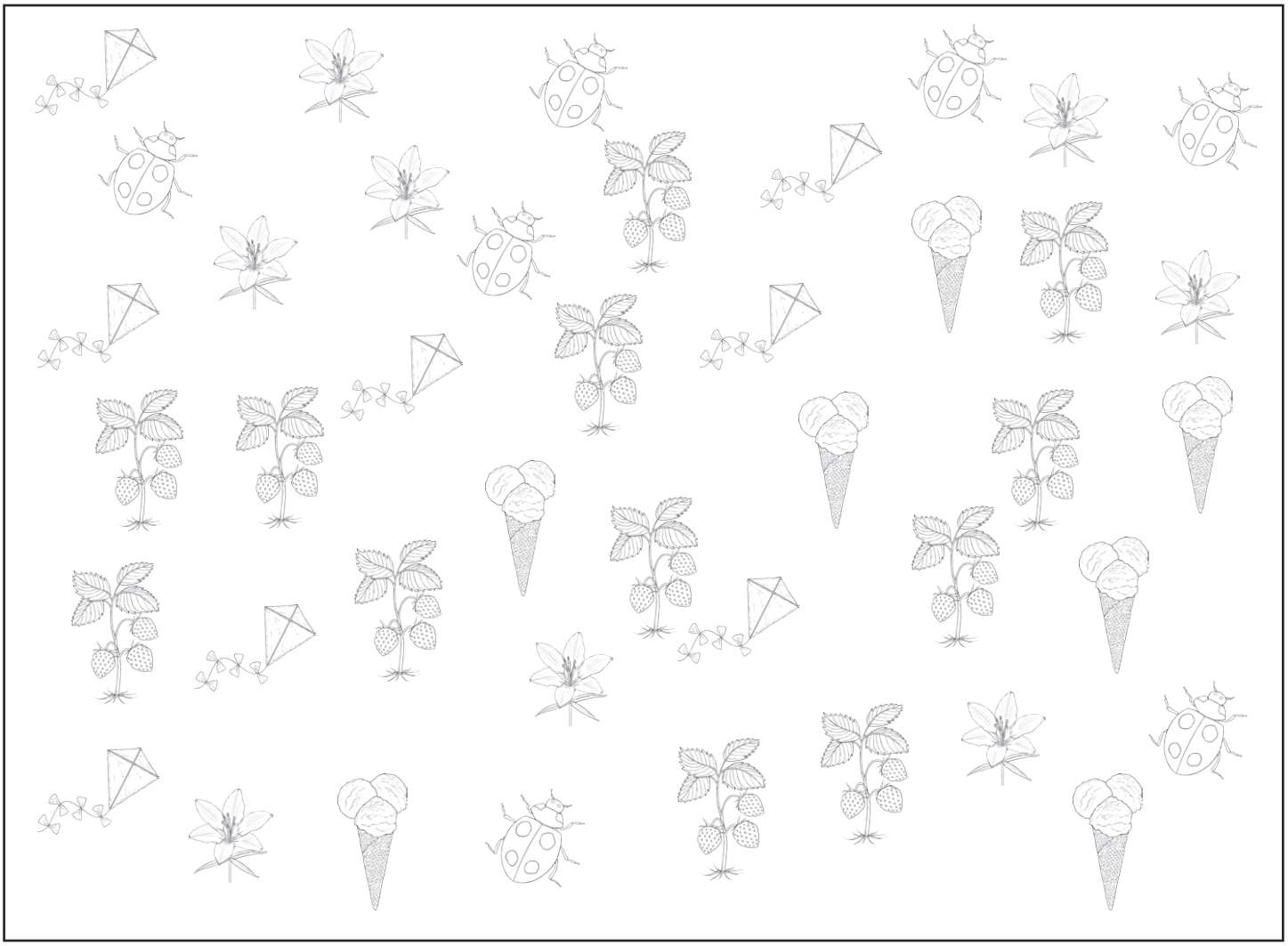

Count the summer-themed objects and then solve the calculations.

	Number of flowers: **8**	Number of petals on each flower: **6**	Number of petals in total: **48**
	Number of ladybirds: **7**	Number of spots on each ladybird: **4**	Number of spots in total: **28**
	Number of strawberry plants: **12**	Number of strawberries on each plant: **3**	Number of strawberries in total: **36**
	Number of kites: **8**	Number of bows on each kite: **4**	Number of bows in total: **32**
	Number of ice creams: **7**	Number of scoops in each ice cream: **3**	Number of scoops in total: **21**

visit twinkl.com

Holiday Time!

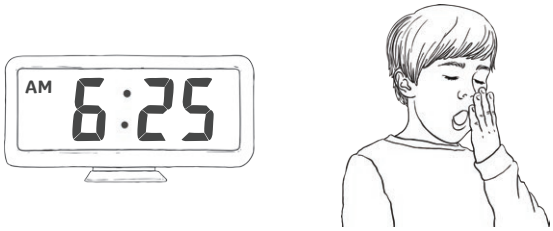

What time did the children get up?

6:25 a.m. or 06:25

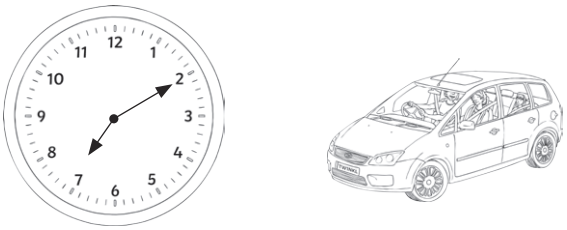

What time did the children set off for the beach?

7:10 a.m. or 07:10

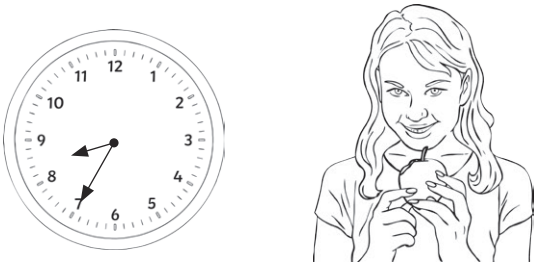

What time did the children stop at the service station for breakfast?

8:35 a.m. or 08:35

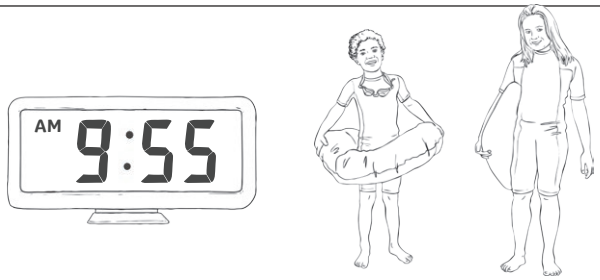

What time did the children arrive at the seaside?

9:55 a.m. or 09:55

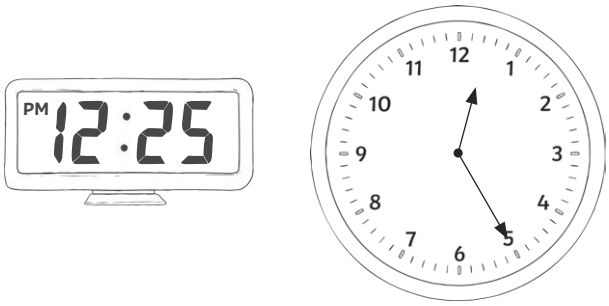

Draw the hands on the clock to show when the children had fish and chips.

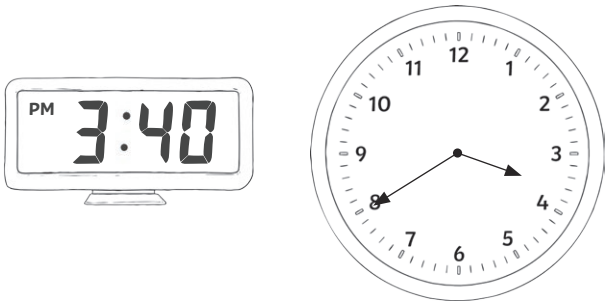

Draw the hands on the clock to show when the children built a sandcastle.

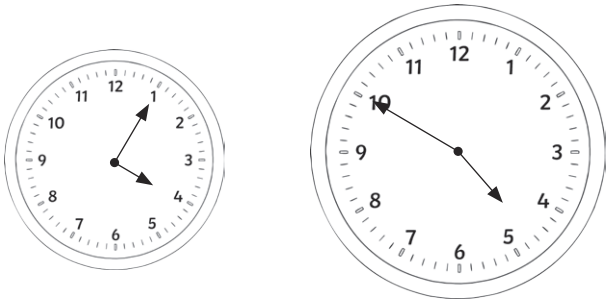

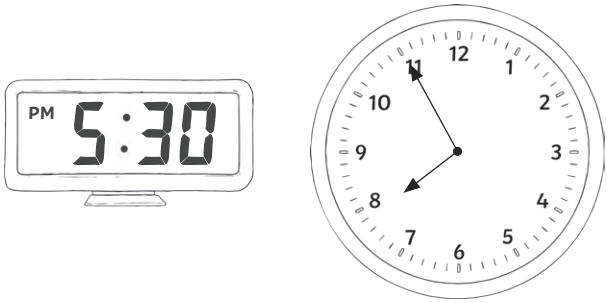

The clock shows the time the children went paddling in the sea. They came out of the sea after $\frac{3}{4}$ of an hour. Draw the hands on the clock to show when they finished paddling.

The clock shows the time the children began their journey home. It took 2 hours and 25 minutes. Draw the hands on the clock to show when they got home.

visit twinkl.com

Summer Holiday Code Breaker

Solve the calculations and use the code breaker to spell out the summer-themed words.

A	B	C	D	E	F	G	H	I	J	K	L	M
26	25	24	23	22	21	20	19	18	17	16	15	14

N	O	P	Q	R	S	T	U	V	W	X	Y	Z
13	12	11	10	9	8	7	6	5	4	3	2	1

	Answer	Letter
5 × 5	**25**	**B**
24 ÷ 4	**6**	**U**
6 × 4	**24**	**C**
Double 8	**16**	**K**
11 × 2	**22**	**E**
$\frac{1}{2}$ of 14	**7**	**T**

	Answer	Letter
52 - 44	**8**	**S**
200 - 196	**4**	**W**
50 - 32	**18**	**I**
6 + 8	**14**	**M**
32 ÷ 4	**8**	**S**
84 - 78	**6**	**U**
3 + 15	**18**	**I**
28 ÷ 4	**7**	**T**

	Answer	Letter
35 ÷ 5	**7**	**T**
99 - 87	**12**	**O**
50 - 46	**4**	**W**
$\frac{1}{2}$ of 44	**22**	**E**
9 + 6	**15**	**L**

	Answer	Letter
30 - 11	**19**	**H**
Double 13	**26**	**A**
$\frac{1}{4}$ of 28	**7**	**T**

	Answer	Letter
64 ÷ 8	**8**	**S**
48 ÷ 8	**6**	**U**
$\frac{1}{4}$ of 52	**13**	**N**
8 × 3	**24**	**C**
45 ÷ 5	**9**	**R**
$\frac{1}{4}$ of 88	**22**	**E**
$\frac{1}{2}$ of 52	**26**	**A**
30 - 16	**14**	**M**

	Answer	Letter
40 - 22	**18**	**I**
12 × 2	**24**	**C**
11 × 2	**22**	**E**
23 - 8	**15**	**L**
6 × 2	**12**	**O**
$\frac{1}{2}$ of 30	**15**	**L**
65 - 50	**15**	**L**
16 ÷ 8	**2**	**Y**

visit twinkl.com

Summer Fractions

Write a fraction sentence for each picture. The first one has been done for you.

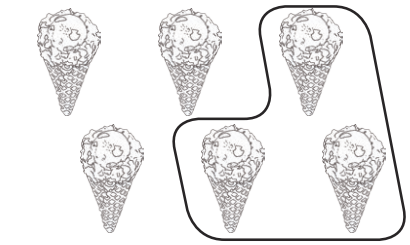 $\frac{1}{2}$ of 6 = 3	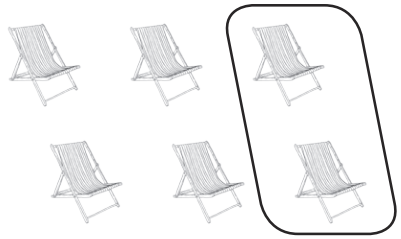 $\frac{1}{3}$ of 6 = 2	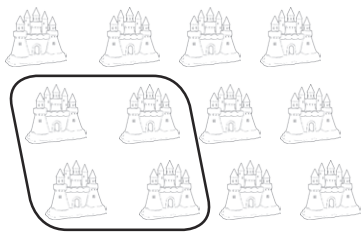 $\frac{1}{3}$ of 12 = 4
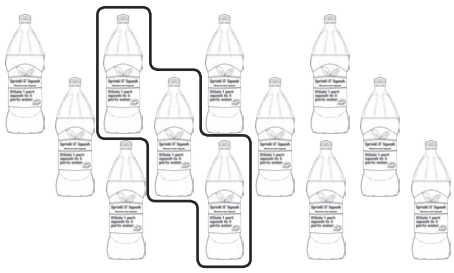 $\frac{1}{4}$ of 12 = 3	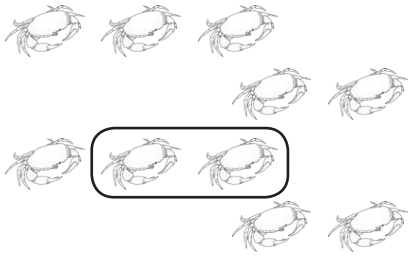 $\frac{1}{5}$ of 10 = 2	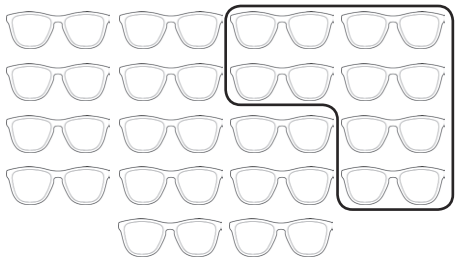 $\frac{1}{3}$ of 18 = 6

Can you draw some summer-themed pictures to go with each fraction sentence?

$\frac{1}{4}$ of 8 = 2 **Pupil's own answer showing 8 items, 2 of which are contained within a circle.**	$\frac{1}{2}$ of 4 = 2 **Pupil's own answer showing 4 items, 2 of which are contained within a circle.**
$\frac{1}{3}$ of 9 = 3 **Pupil's own answer showing 9 items, 3 of which are contained within a circle.**	$\frac{1}{4}$ of 20 = 5 **Pupil's own answer showing 20 items, 5 of which are contained within a circle.**

visit twinkl.com

Coordinates Mystery Picture

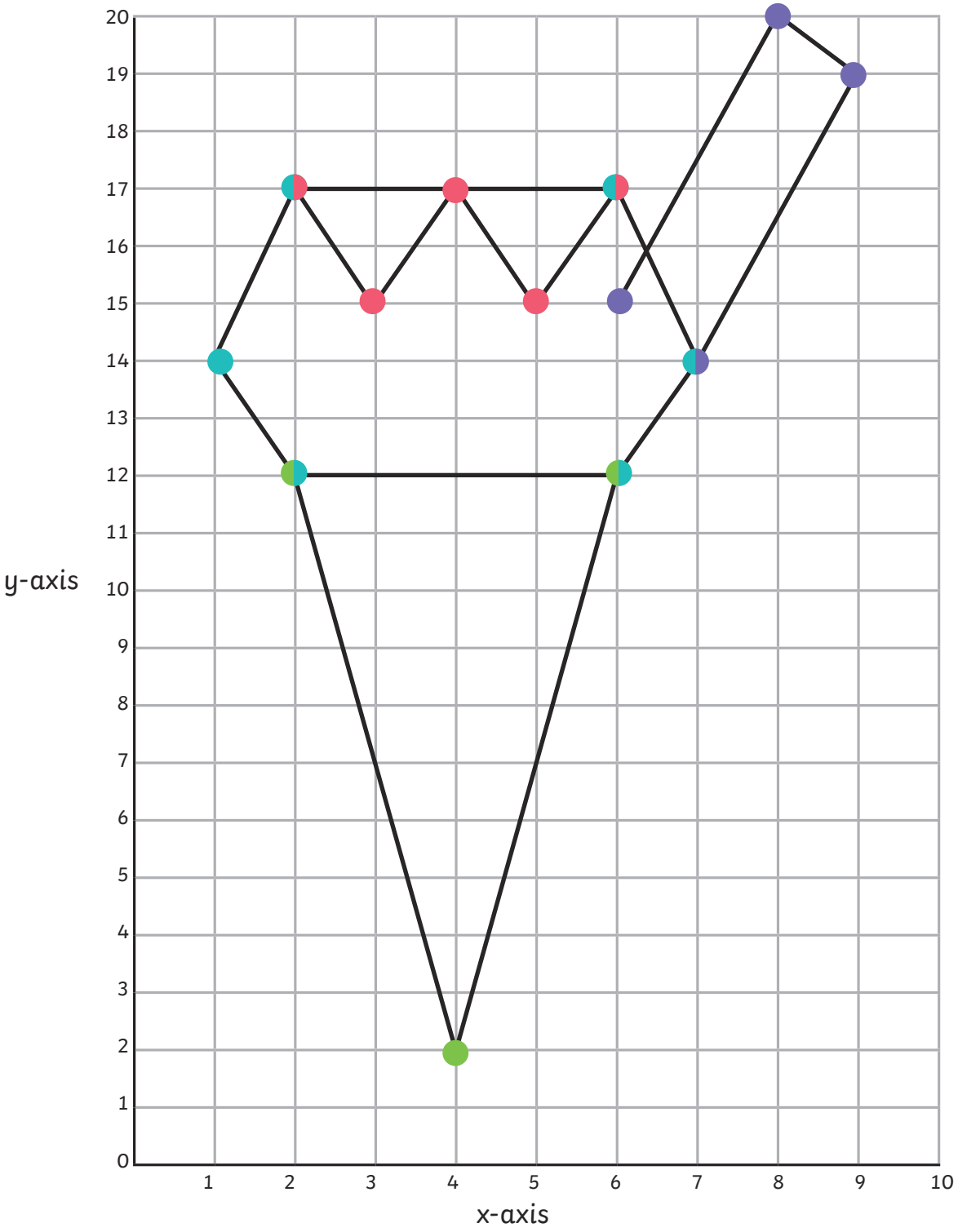

Plot these coordinates on to the grid and join them together to draw a summertime treat.

Line 1	(2, 12)	(4, 2)	(6, 12)	(2, 12)		
Line 2	(2, 12)	(1, 14)	(2, 17)	(6, 17)	(7, 14)	(6, 12)
line 3	(2, 17)	(3, 15)	(4, 17)	(5, 15)	(6, 17)	
Line 4	(7, 14)	(9, 19)	(8, 20)	(6, 15)		

visit twinkl.com

Time Zone Text Messages

Read the holiday text messages and calculate what time is it in the United Kingdom?

Hello from Greece. It is 1:05 p.m. The time is 2 hours ahead of the UK.

11:05 a.m.

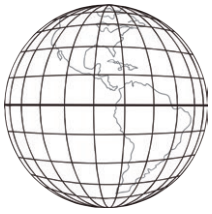

Greetings from Austin, Texas, USA. It is 5:45 p.m. The time is 6 hours behind the UK.

11:45 p.m.

Happy holidays from Moscow, Russia. It is 7:20 a.m. The time is 2 hours ahead of the UK.

5:20 a.m.

Good afternoon from Canada. It is 5:15 p.m. The time is 5 hours behind the UK.

10:15 p.m.

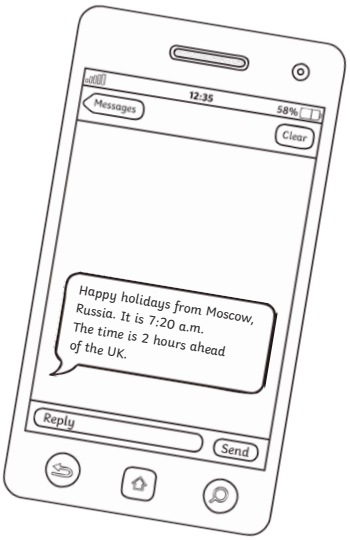

G'day from Sydney, Australia. It is 7:30 a.m. The time is 10 hours ahead of the UK.

9:30 p.m.

visit twinkl.com