Tuesday 26.1.21

Last lesson:

Which one is closest to 0.7?

$\frac{31}{50}$ 74% 0.63

Last week:

Convert to a decimal

$\frac{8}{10}$

Last topic:

Round to nearest tenth

21.154

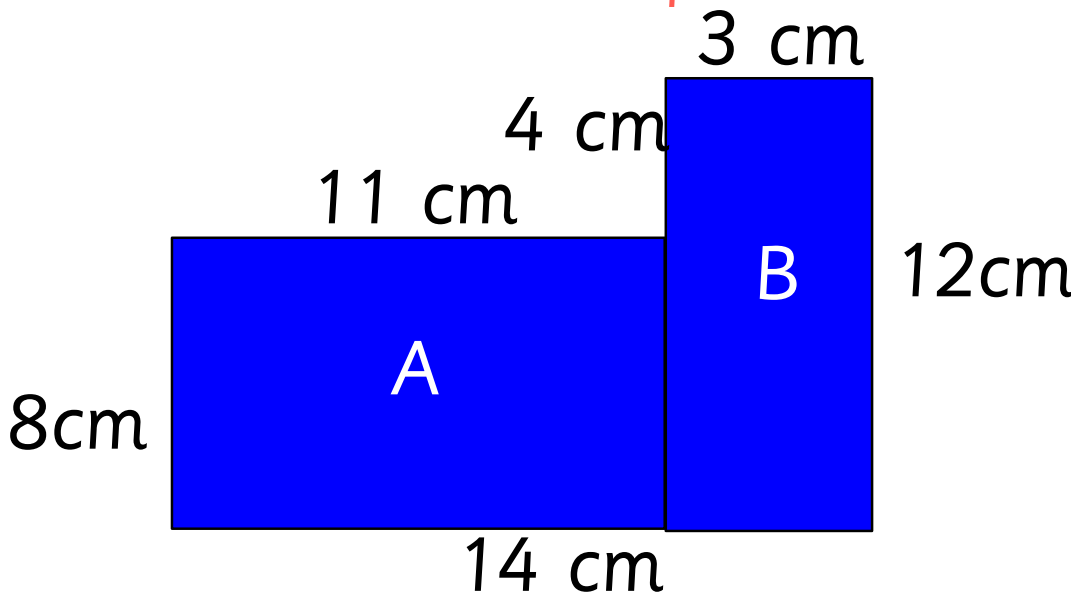

Last half term: Calculate perimeter

Wednesday 27.1.21

Last lesson:

Which one is closest to 0.4?

$\frac{82}{200}$ 44% 0.33

Last week:

Convert to a decimal

$\frac{2}{10}$

Last topic:

Round to nearest tenth

19.154

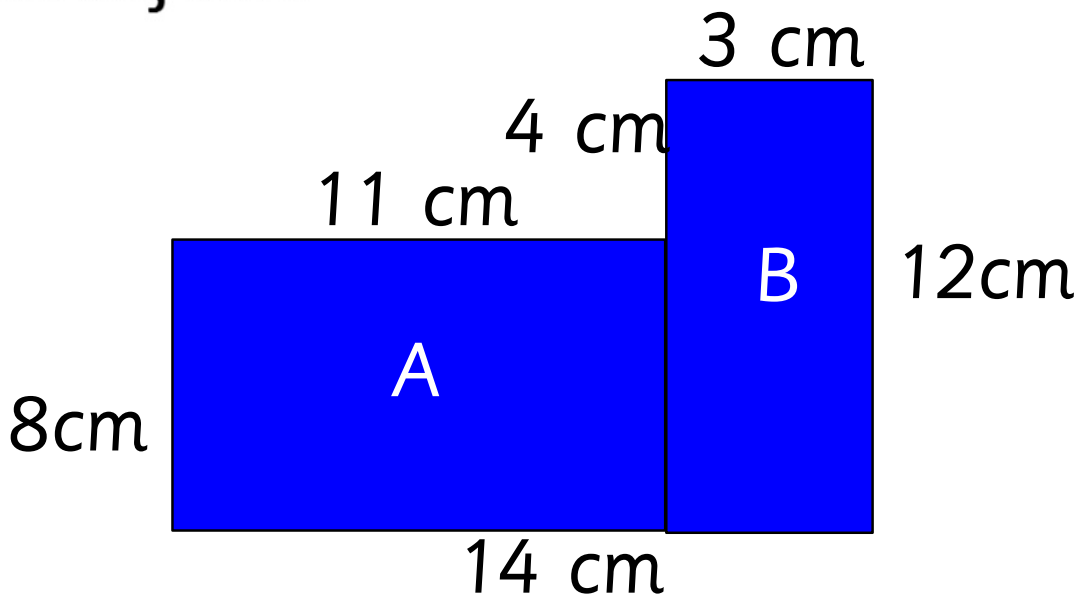

Last half term: Calculate area

Thursday 28.1.21

Last lesson:

Which one is closest to 0.6?

$\frac{12}{20}$ 62% 0.63

Last week:

Convert to a decimal

$\frac{5}{8}$

Last topic:

List the common factors

24 32

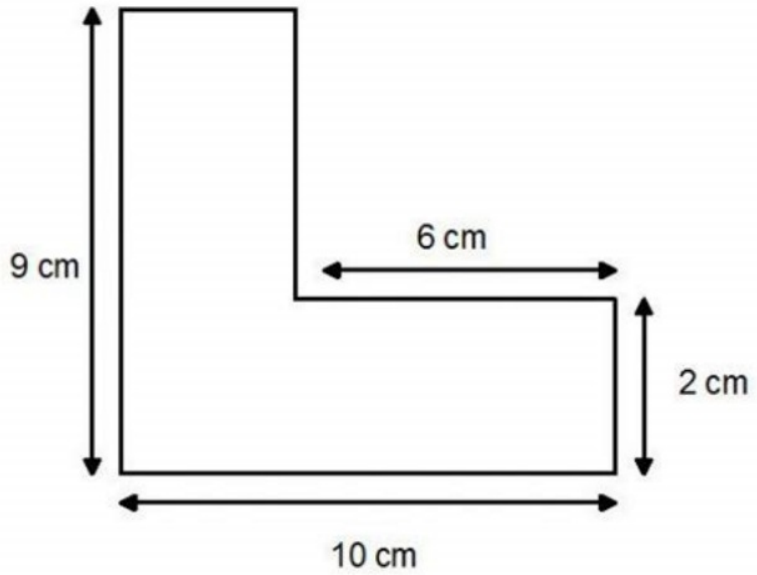

Last half term:

Calculate area

Friday 29.1.21

Last lesson:

Which one is closest to 0.5?

$\frac{12}{20}$ 56% 0.43

Last week:

Convert to a decimal

$\frac{6}{8}$

Last topic:

List the common factors

36 42

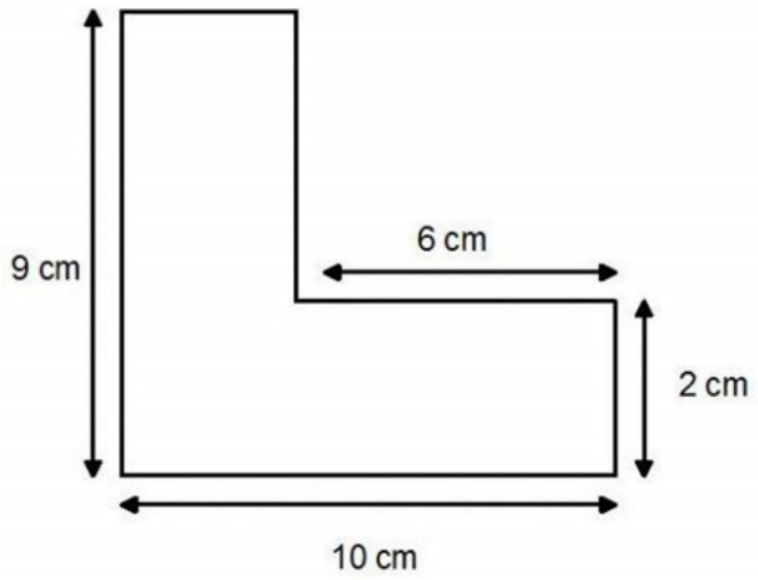

Last half term:

Calculate perimeter

5 minutes maximum!

50%

25%

2500

10%

30%

Write down the method you've used. If mental, write down the question.

5 minutes maximum!

40%

75%

5250

3%

12.5%

Show your working out!

What percentage matches the answers given?

850

85

850

34

Make one of your own. How tricky can you make it?