One More or One Less

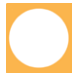

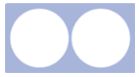

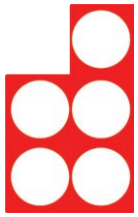

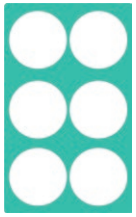

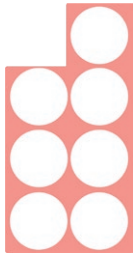

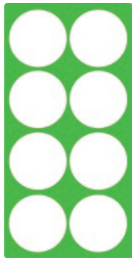

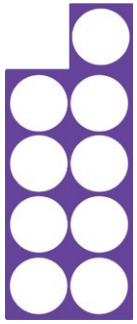

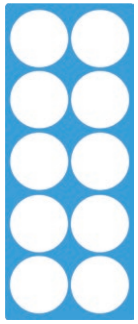

Can you write one more and one less than the number shapes?

One More or One Less **Answers**

Can you write one more and one less than the number shapes?

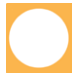

0	2

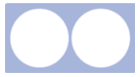

1	3

2	4

3	5

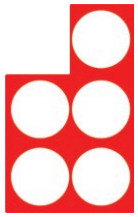

4	6

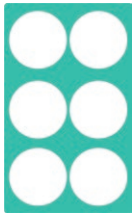

5	7

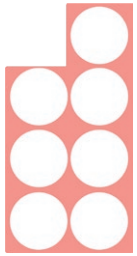

6	8

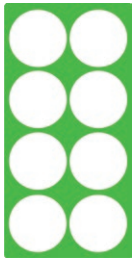

7	9

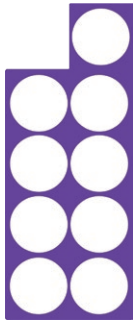

8	10

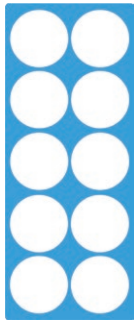

9	11