Fish doubles

Sheet 1

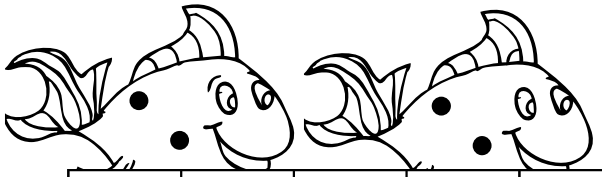

2	+	2	=	

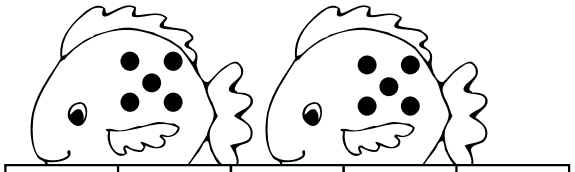

	+		=	

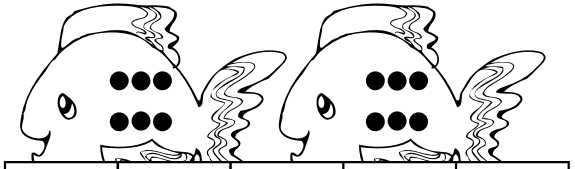

	+		=	

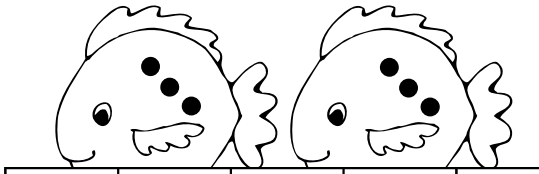

	+		=	

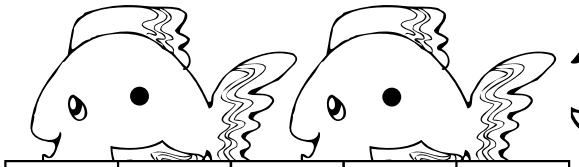

	+		=	

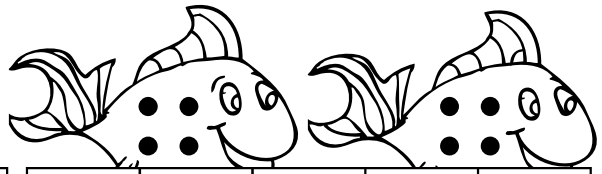

	+		=	

Challenge

Draw two more different fish doubles.
Write a number sentence for each.

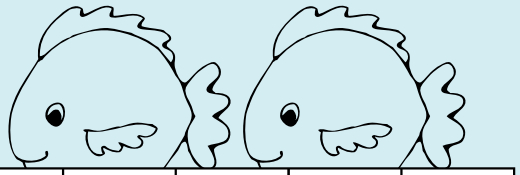

	+		=	

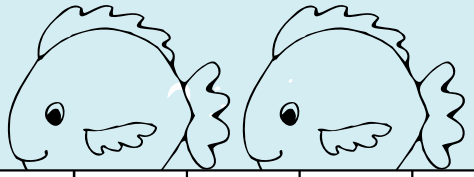

	+		=	

© Hamilton Trust