Adding 3 dice

Day 2 Sheet 1

Can you re-arrange the dice into the order you might add them together? Remember to look for doubles and number bonds to help you, e.g. 6 + 4 + 2 = 12

1. 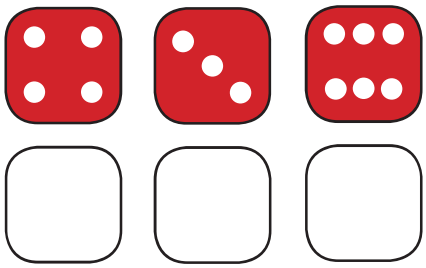

☐ + ☐ + ☐ = ☐

2. 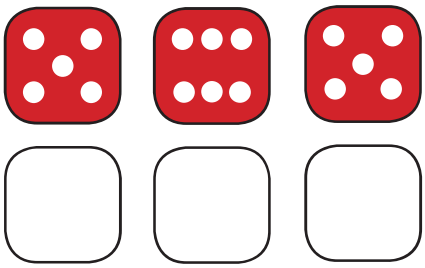

☐ + ☐ + ☐ = ☐

3. 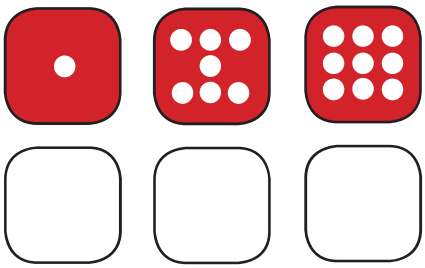

☐ + ☐ + ☐ = ☐

4. 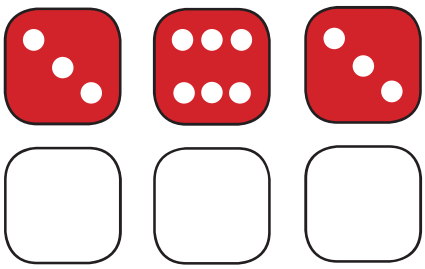

☐ + ☐ + ☐ = ☐

5. 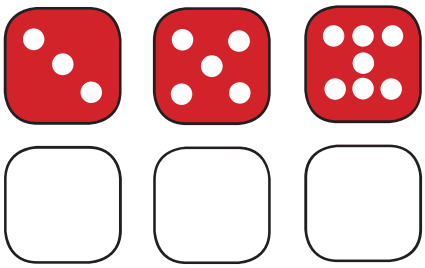

☐ + ☐ + ☐ = ☐

© Hamilton Trust

Adding 3 numbers

Day 2 Sheet 2

Draw a ☺ or ☹ to show if you think these groups of 3 numbers are easy to add. Tick ☑ to say why... one has been done for you.

numbers	☺ or ☹	pair to 10	double	other
7 + 6 + 3	☺	7 + 3 ✓		
8 + 1 + 9				
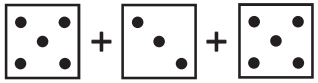				
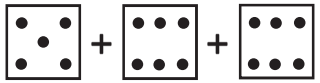				
3 + 8 + 6				
4 + 7 + 9				

© Hamilton Trust