Trigonometry (H & F)

A collection of 9-1 Maths GCSE Sample and Specimen questions from AQA, OCR, Pearson-Edexcel and WJEC Eduqas.

Name:	
Total Marks:	

1.

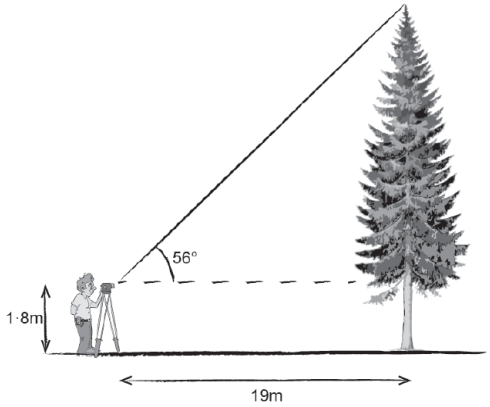

Diagram not drawn to scale

A man is working out the height of a vertical tree.

   The man is able to measure the angle of elevation of the top of the tree from his measuring instrument.

   The measuring instrument is 1·8m above ground level.

   When the man is standing 19m from the base of the tree, the angle he measures is 56°.

   A sketch of this situation is shown below.

   Calculate the full height of the tree.

[4]

2.

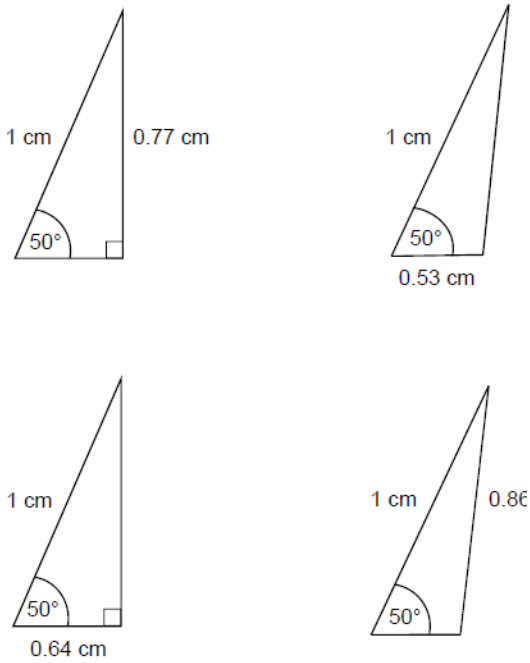

Here are sketches of four triangles.

   In each triangle

   the longest side is exactly 1 cm

   the other length is given to 2 decimal places.

(a) Circle the value of cos 50° to 2 decimal places.

0.77	0.53
0.64	0.86

[1]

(b)

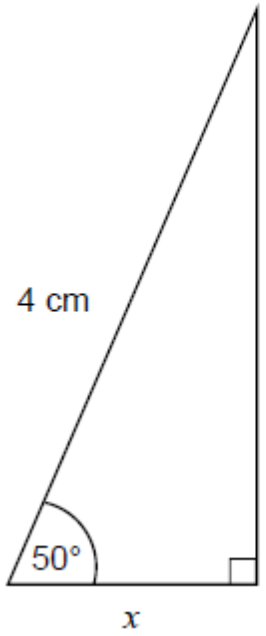

Work out the value of x.

Give your answer to 1 decimal place.

Not drawn accurately

[2]

3.

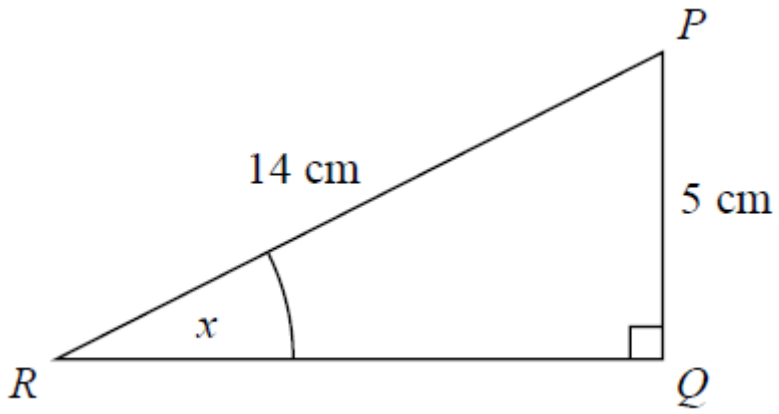

PQR is a right-angled triangle.

Work out the size of the angle marked x.

Give your answer correct to 1 decimal place.

.....° [2]

4.

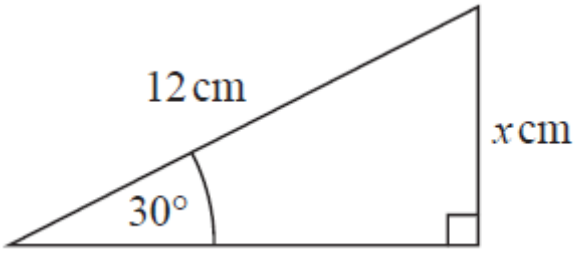

Given that sin30° = 0.5,

work out the value of x. (NON CALCULATOR PAPER)

..... [2]

5.

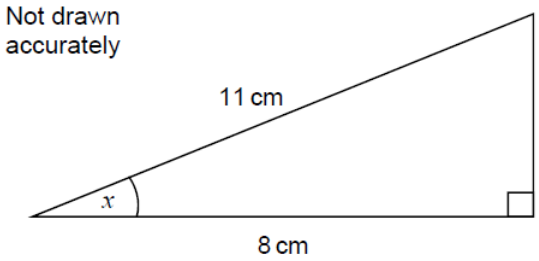

(a) Work out the size of angle x.

[2]

(b)

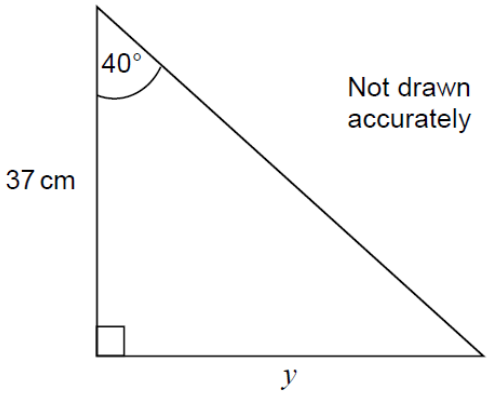

Work out length y.

[2]

6.

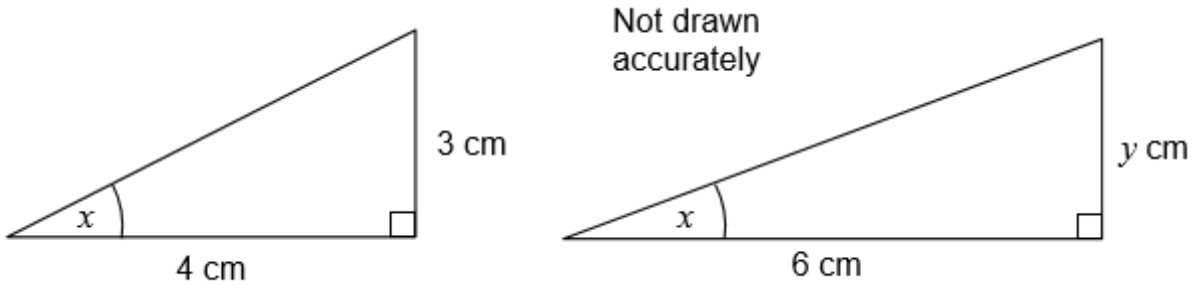

These two right-angled triangles are similar.

a) Write down the value of tan x. Give your answer as a fraction.

[1]

b) Work out the value of y.

[2]

7.

CREDITS AND NOTES

Question	Awarding Body
1	WJEC Eduqas
2	AQA
3	Pearson Edexcel
4	Pearson Edexcel
5	AQA
6	AQA

Notes:

These questions have been retyped from the original sample/specimen assessment materials and whilst every effort has been made to ensure there are no errors, any that do appear are mine and not the exam board s (similarly any errors I have corrected from the originals are also my corrections and not theirs!).

Please also note that the layout in terms of fonts, answer lines and space given to each question does not reflect the actual papers to save space.

These questions have been collated by me as the basis for a GCSE working party set up by the GLOW maths hub - if you want to get involved please get in touch. The objective is to provide support to fellow teachers and to give you a flavour of how different topics "could" be examined. They should not be used to form a decision as to which board to use. There is no guarantee that a topic will or won't appear in the "live" papers from a specific exam board or that examination of a topic will be as shown in these questions.

Links:

AQA http://www.aqa.org.uk/subjects/mathematics/gcse/mathematics-8300

OCR http://ocr.org.uk/gcsemaths

Pearson Edexcel http://qualifications.pearson.com/en/qualifications/edexcel-gcses/mathematics-2015.html

WJEC Eduqas http://www.eduqas.co.uk/qualifications/mathematics/gcse/

Contents:

This version contains questions from:

AQA – Sample Assessment Material, Practice set 1 and Practice set 2

OCR – Sample Assessment Material and Practice set 1

Pearson Edexcel – Sample Assessment Material, Specimen set 1 and Specimen set 2

WJEC Eduqas – Sample Assessment Material