Make doubles

1 Complete the sentences.

Use the pictures to help you.

a)

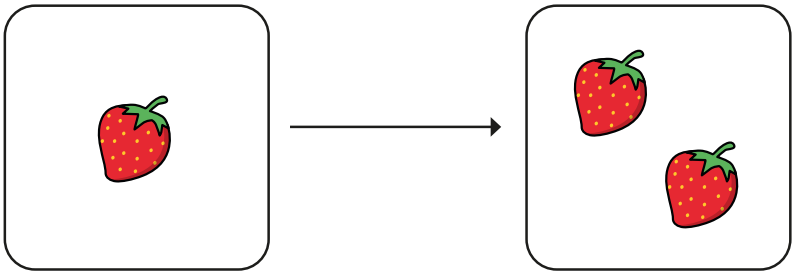

Double 1 is 2

b)

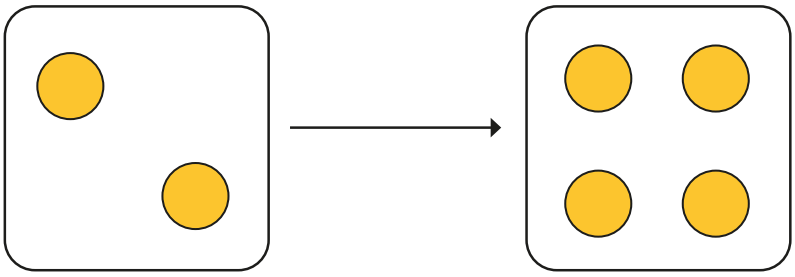

Double 2 is 4

c)

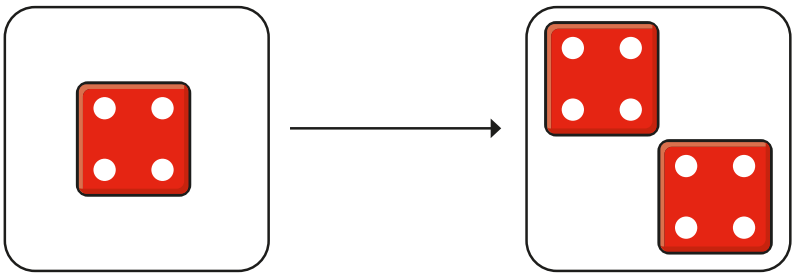

Double 4 is 8

d)

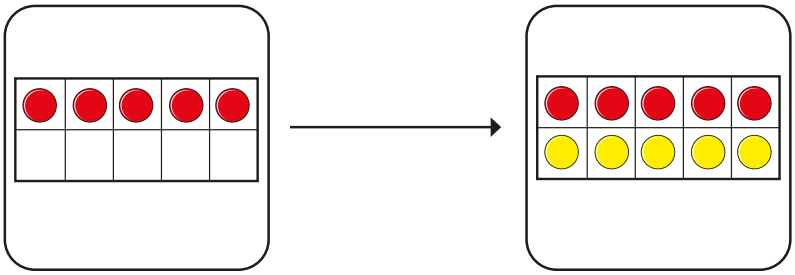

Double 5 is 10

2 Match the doubles to the additions.

Double 3	6 + 6
Double 6	7 + 7
Double 10	3 + 3
Double 7	10 + 10

3 Fill in the gaps.

a)

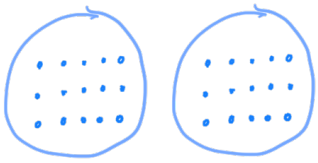

Double 15 is 30

b)

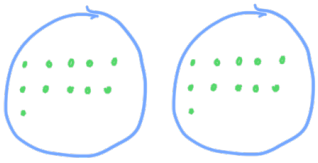

Double 11 is 22

c)

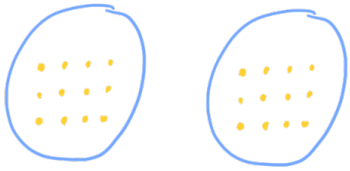

Double 12 is 24

d)

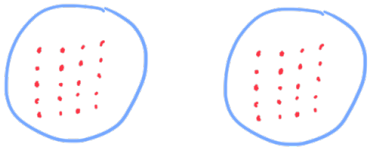

Double 20 is 40

e)

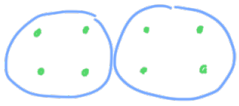

Double 4 is 8

f) Double 8 is 16

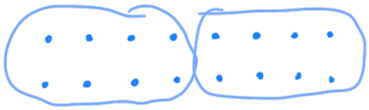

4

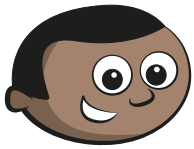

I have doubled the number of strawberries.

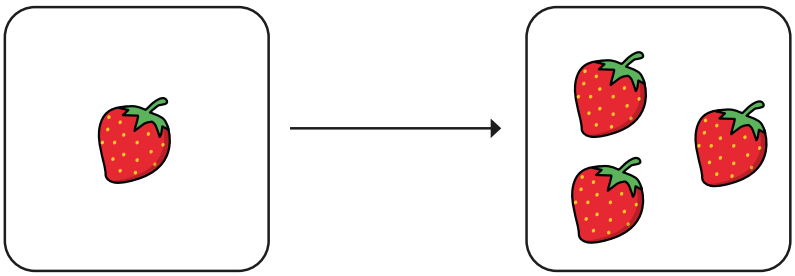

Do you agree with Mo? No

Talk about it with a partner.

© White Rose Maths 2020