Flashback 4

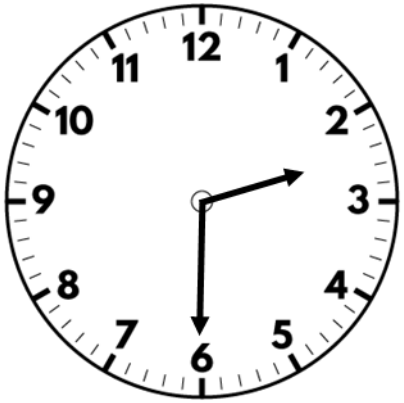

1) Write all the factors of 8

2) Work out 8 × 11

3) What is ten multiplied by 8?

4) 3,000 m = _____ km

White Rose Maths

Flashback 4

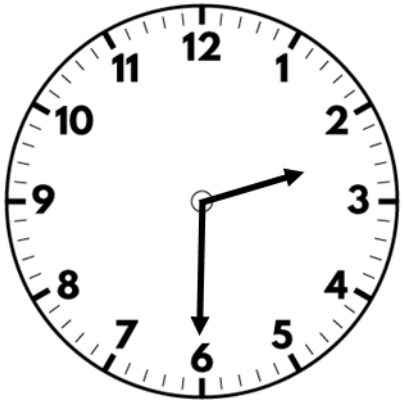

1) Write all the factors of 8

1, 2, 4, 8

2) Work out 8 × 11 88

3) What is ten multiplied by 8? 80

4) 3,000 m = 3 km

White Rose Maths

Flashback 4

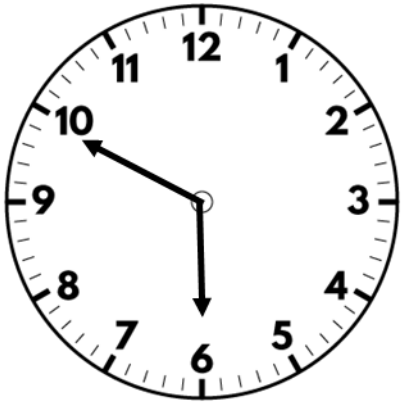

1) What is 25 multiplied by 6?

2) What is 12 divided by 2?

3) Work out 6×100

4) Add together 800 and 120

White Rose Maths

Flashback 4

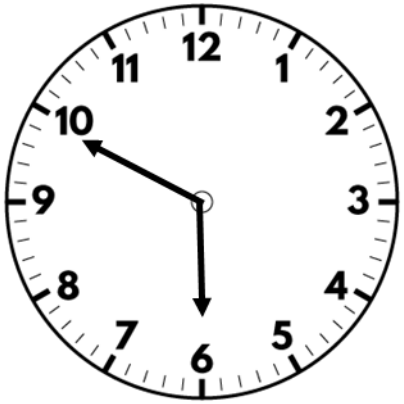

1) What is 25 multiplied by 6? 150

2) What is 12 divided by 2? 6

3) Work out 6 × 100 600

4) Add together 800 and 120 920

White Rose Maths

Flashback 4

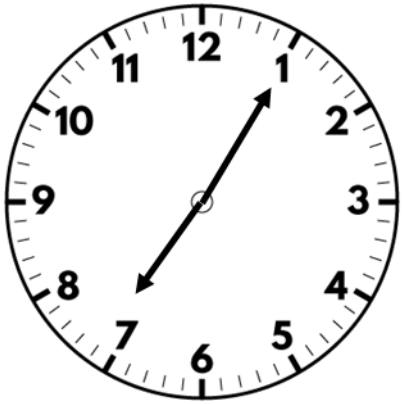

1) Work out 26×5

2) Find the product of 12 and 10

3) Find 13×10

4) What is $8{,}000 + 120$?

White Rose Maths

Flashback 4

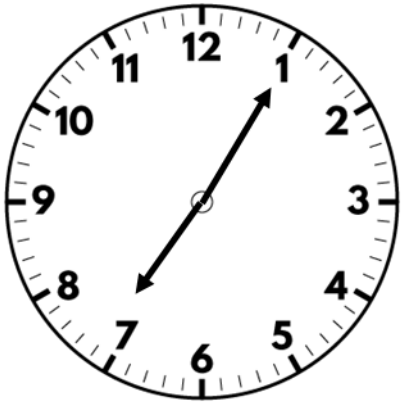

1) Work out 26×5 130

2) Find the product of 12 and 10 120

3) Find 13×10 130

4) What is $8{,}000 + 120$? 8,120

White Rose Maths

Flashback 4

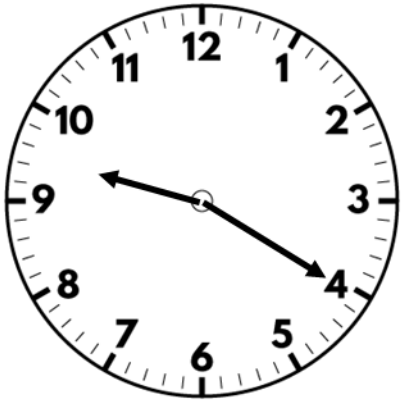

1) Find 16 × 5

2) What is 8 × 5 × 2?

3) 10 lots of 8 is equal to?

4) What is 800 subtract 120?

White Rose Maths

Flashback 4

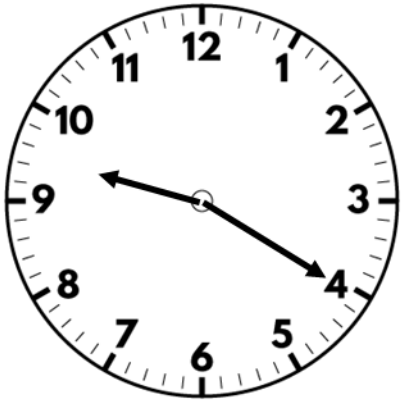

1) Find 16 × 5 80

2) What is 8 × 5 × 2? 80

3) 10 lots of 8 is equal to? 80

4) What is 800 subtract 120? 680

White Rose Maths

Flashback 4

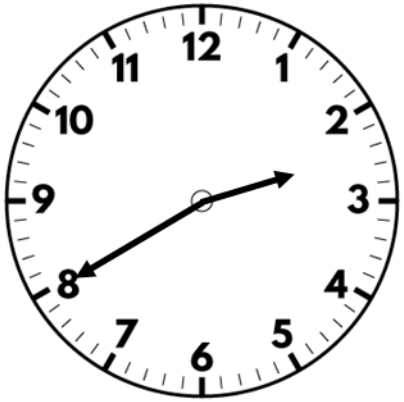

1) Work out 218×3

2) Find fifty multiplied by seven

3) What is the value of $1 \times 8 \times 7$?

4) What is 120 less than 8,000?

White Rose Maths

Flashback 4

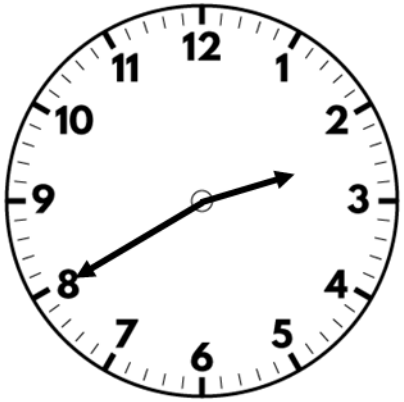

1) Work out 218×3 654

2) Find fifty multiplied by seven 350

3) What is the value of $1 \times 8 \times 7$? 56

4) What is 120 less than 8,000? 7,880

White Rose Maths