Making Groups of Two

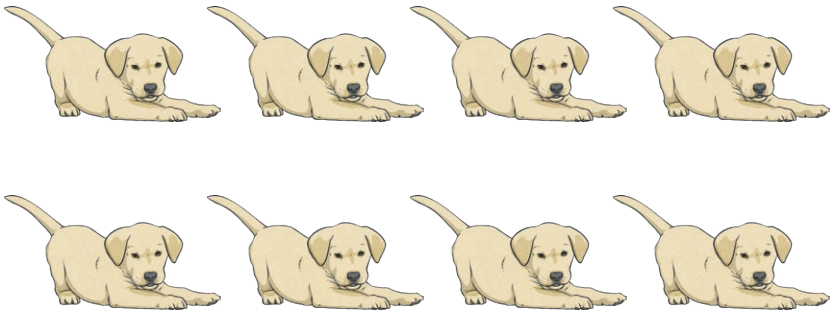

Circle groups of two.

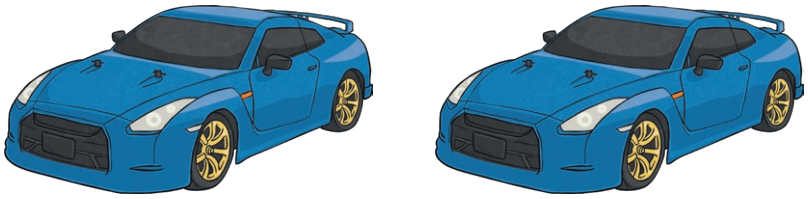

How many dogs?

How many groups?

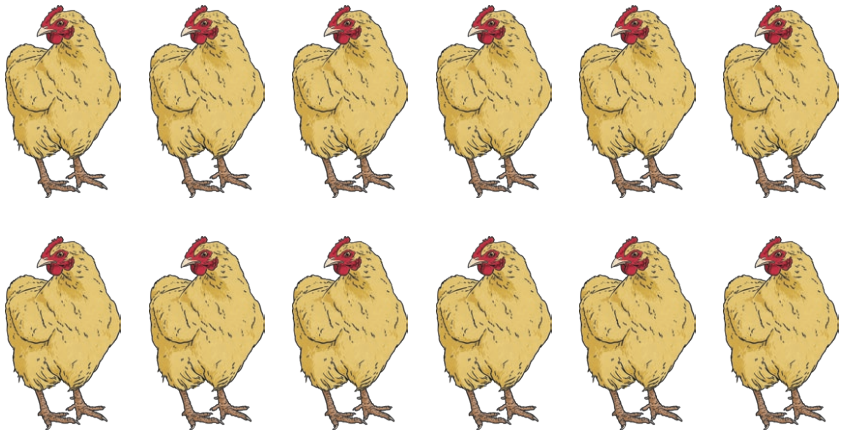

How many cars?

How many groups?

How many chickens?

How many groups?

visit twinkl.com

Making Groups of Two

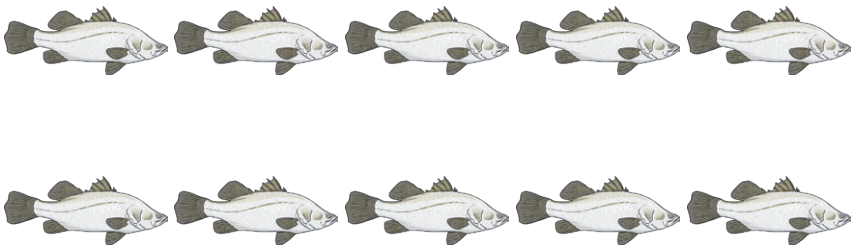

How many fish?

How many groups?

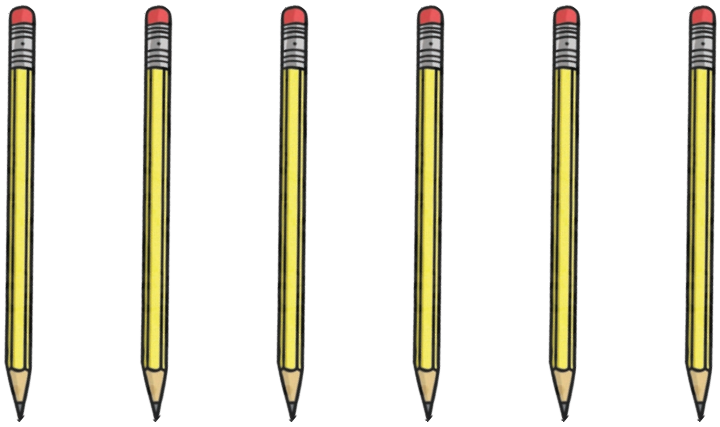

How many pencils?

How many groups?

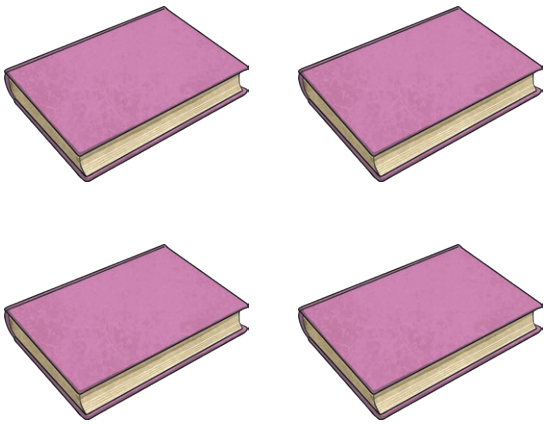

How many books?

How many groups?

visit twinkl.com

Making Groups of Two

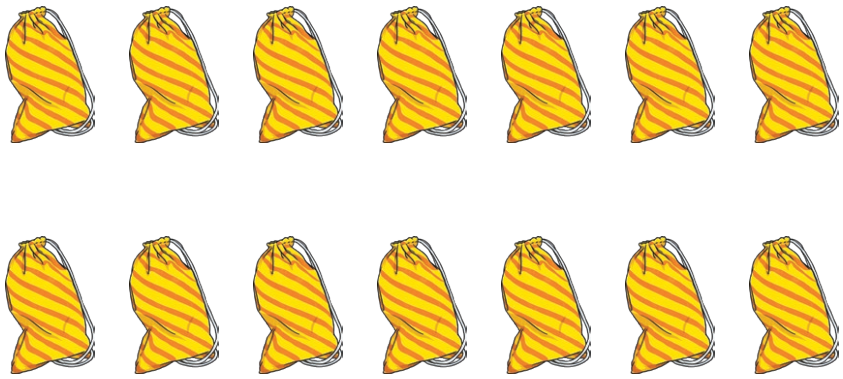

How many bags? ☐

How many groups? ☐

visit twinkl.com

Making Groups of Two
Answers

How many dogs? **8**

How many groups? **4**

How many pencils? **6**

How many groups? **3**

How many cars? **2**

How many groups? **1**

How many books? **4**

How many groups? **2**

How many chickens? **12**

How many groups? **6**

How many bags? **14**

How many groups? **7**

How many fish? **10**

How many groups? **5**

Making Groups of Two

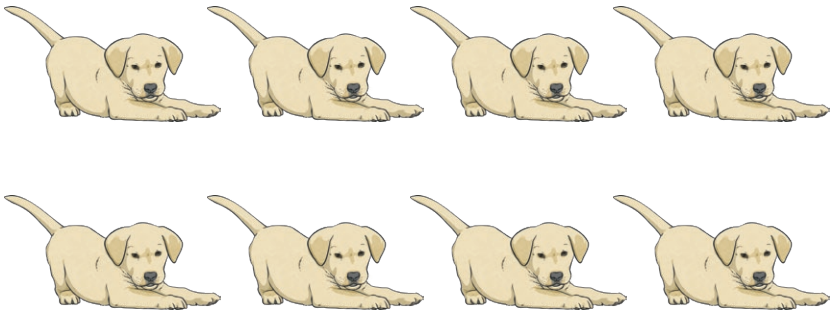

Circle groups of two.

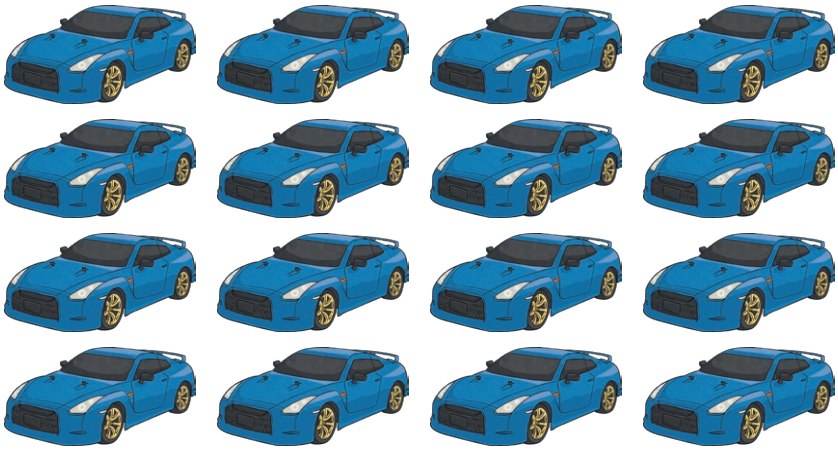

How many dogs? ☐

How many groups? ☐

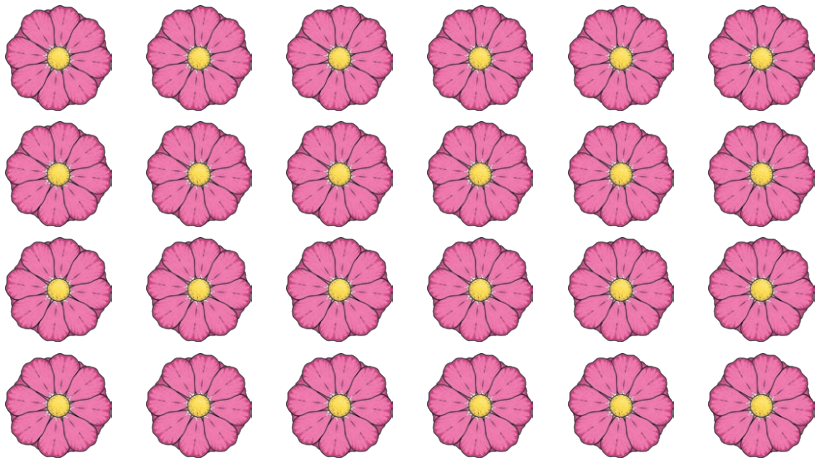

How many cars? ☐

How many groups? ☐

How many flowers? ☐

How many groups? ☐

visit twinkl.com

Making Groups of Two

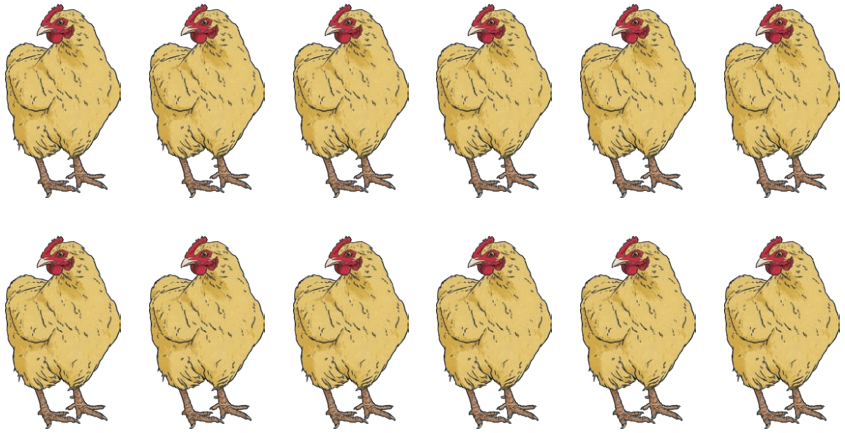

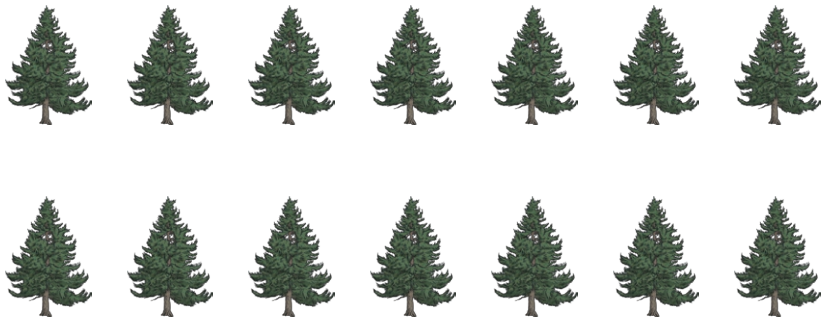

How many chickens? ☐

How many groups? ☐

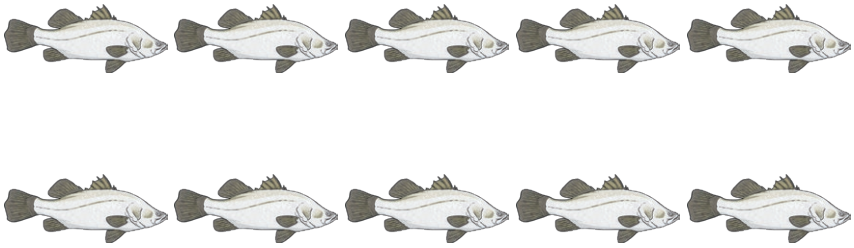

How many trees? ☐

How many groups? ☐

How many fish? ☐

How many groups? ☐

visit twinkl.com

Making Groups of Two

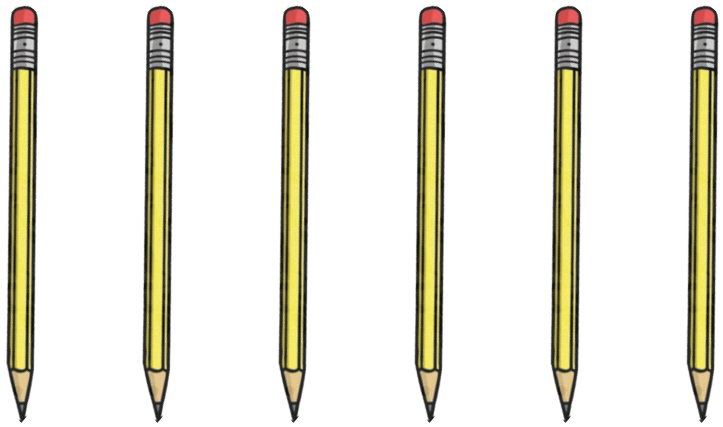

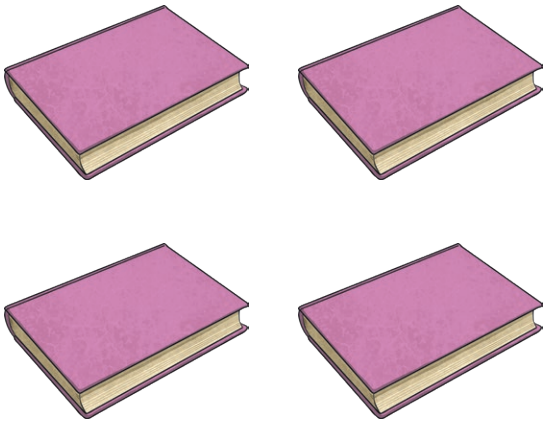

How many pencils? ☐

How many groups? ☐

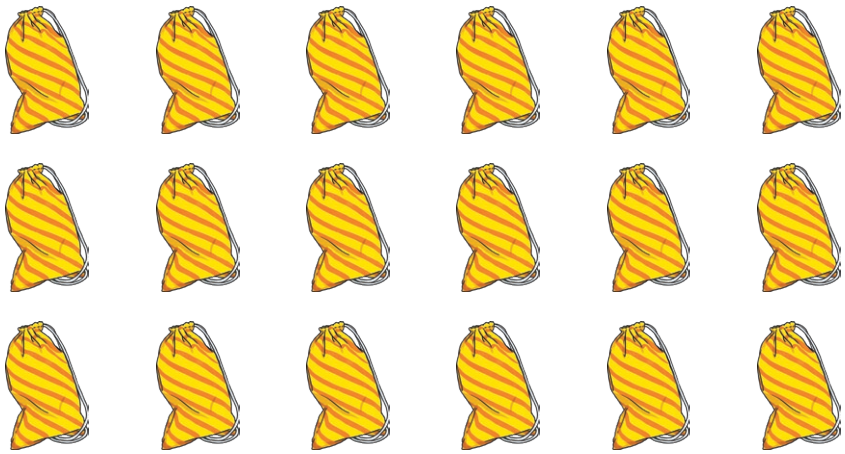

How many books? ☐

How many groups? ☐

How many bags? ☐

How many groups? ☐

visit twinkl.com

Making Groups of Two

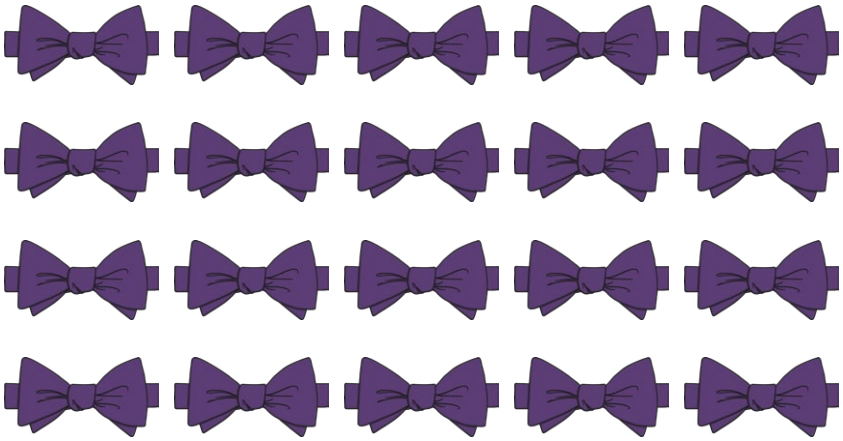

How many bows?	
How many groups?	

visit twinkl.com

Making Groups of Two
Answers

How many dogs? **8**

How many groups? **4**

How many fish? **10**

How many groups? **5**

How many cars? **16**

How many groups? **8**

How many pencils? **6**

How many groups? **3**

How many flowers? **24**

How many groups? **12**

How many books? **4**

How many groups? **2**

How many chickens? **12**

How many groups? **6**

How many bags? **18**

How many groups? **9**

How many trees? **14**

How many groups? **7**

How many bows? **20**

How many groups? **10**

Making Groups of Two

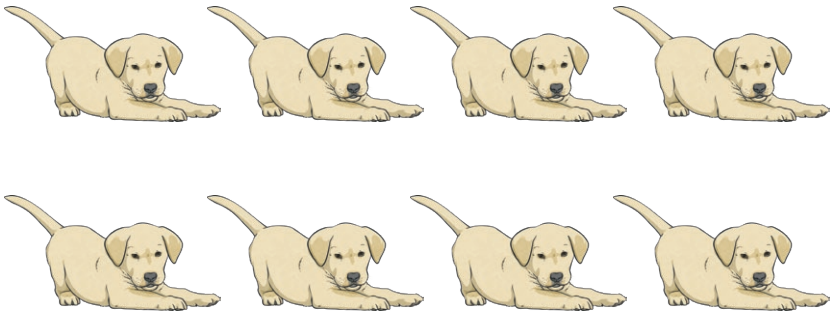

Circle groups of two.

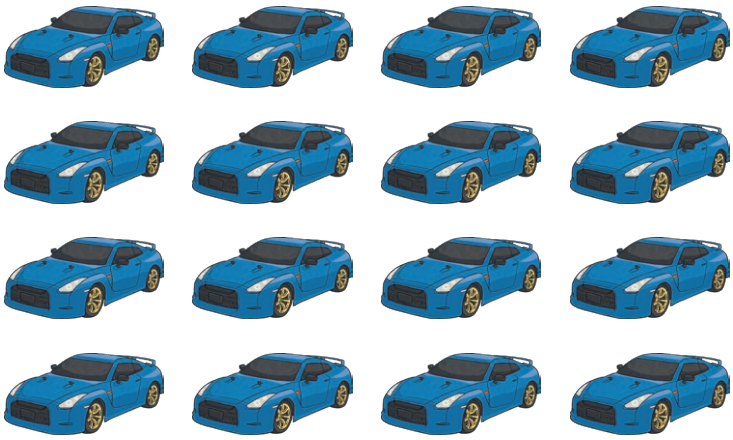

How many dogs? ☐

How many groups? ☐

Write a number sentence showing multiplication by 2:

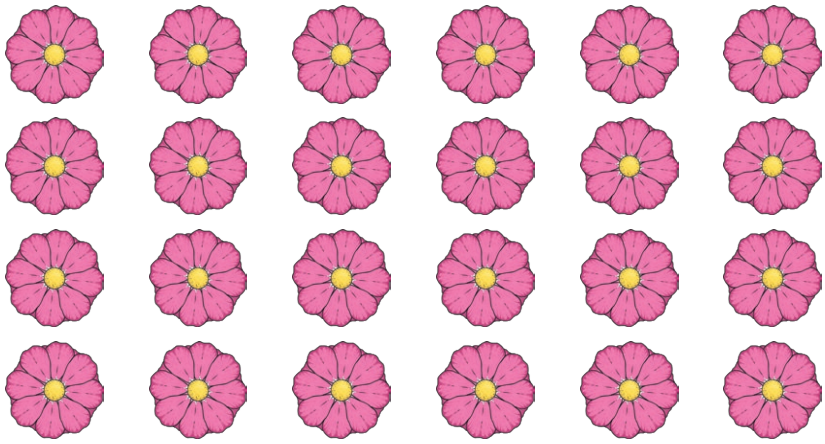

How many cars? ☐

How many groups? ☐

Write a number sentence showing multiplication by 2:

How many flowers? ☐

How many groups? ☐

Write a number sentence showing multiplication by 2:

visit twinkl.com

Making Groups of Two

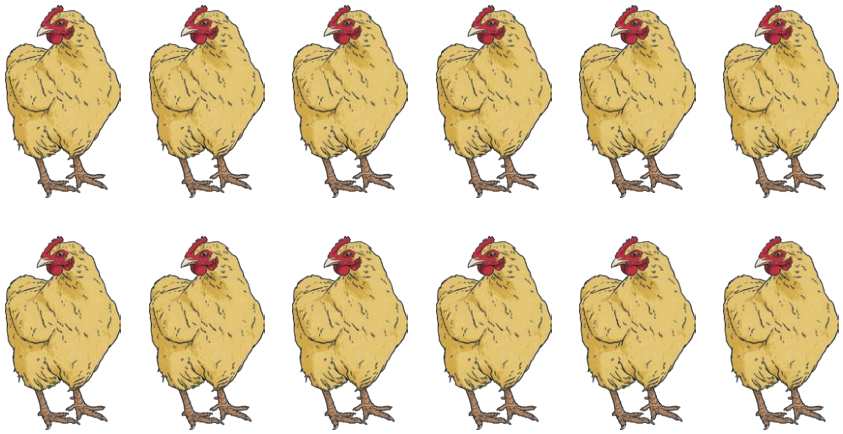

How many chickens?

How many groups?

Write a number sentence showing multiplication by 2:

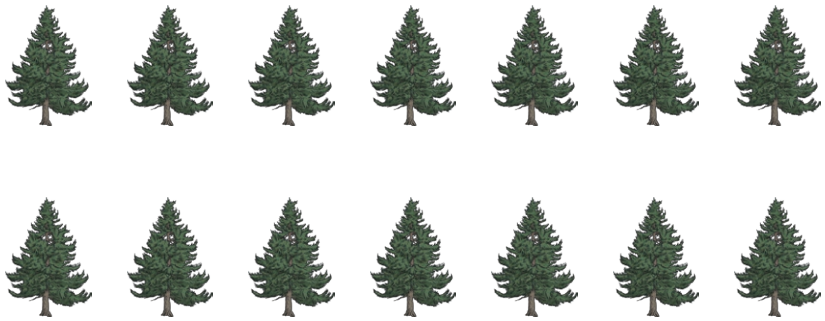

How many trees?

How many groups?

Write a number sentence showing multiplication by 2:

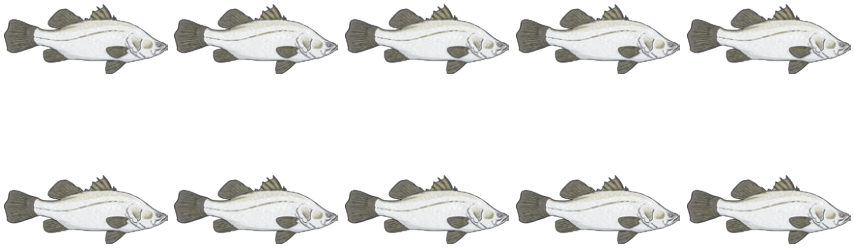

How many fish?

How many groups?

Write a number sentence showing multiplication by 2:

visit twinkl.com

Making Groups of Two

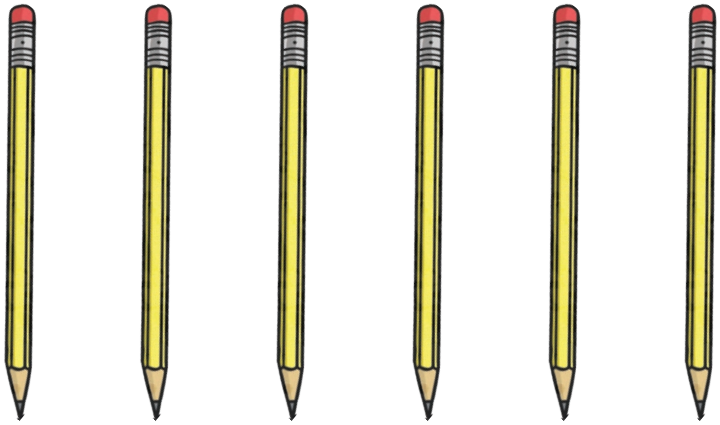

How many pencils? ☐

How many groups? ☐

Write a number sentence showing multiplication by 2:

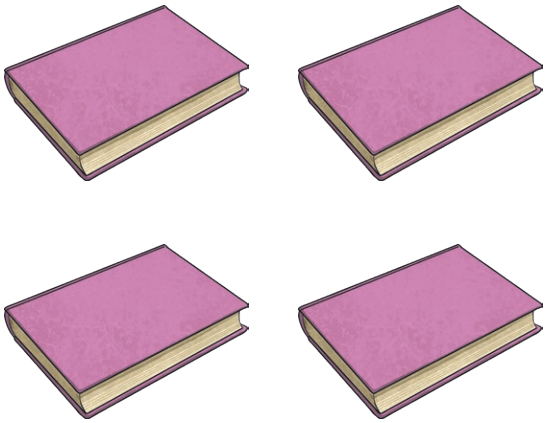

How many books? ☐

How many groups? ☐

Write a number sentence showing multiplication by 2:

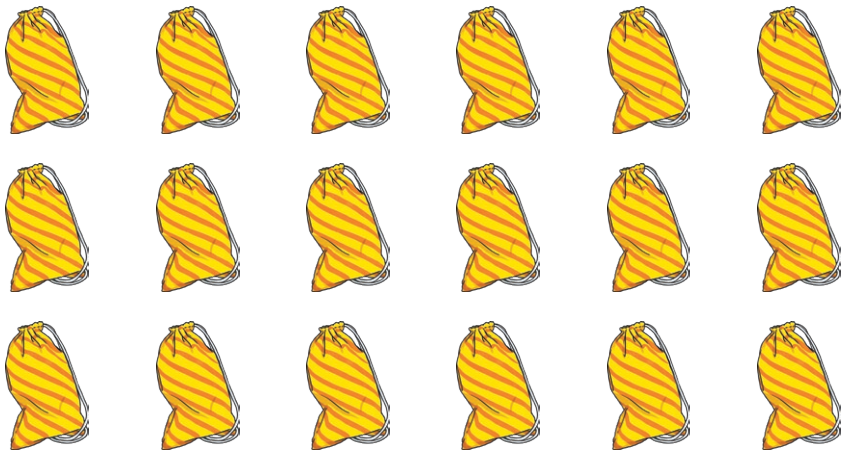

How many bags? ☐

How many groups? ☐

Write a number sentence showing multiplication by 2:

visit twinkl.com

Making Groups of Two

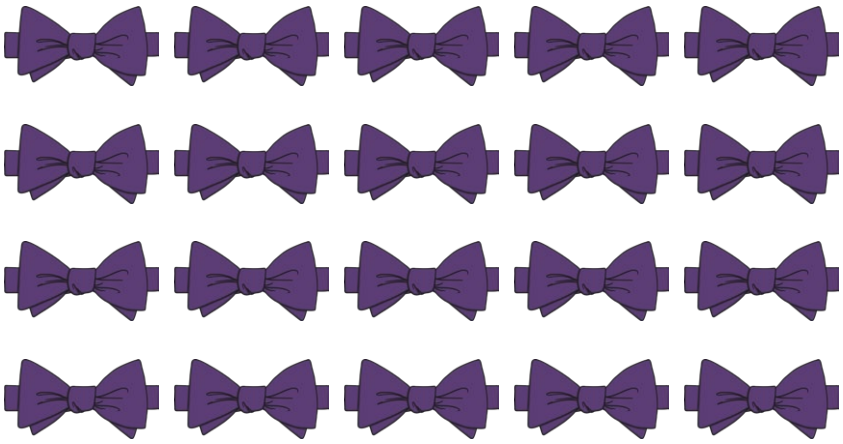	How many bows? ☐
	How many groups? ☐
Write a number sentence showing multiplication by 2:	

visit twinkl.com

Making Groups of Two
Answers

How many dogs? **8**

How many groups? **4**

Write a number sentence showing multiplication by 2: **4 × 2 = 8**

How many cars? **16**

How many groups? **8**

Write a number sentence showing multiplication by 2: **8 × 2 = 16**

How many flowers? **24**

How many groups? **12**

Write a number sentence showing multiplication by 2: **12 × 2 = 24**

How many chickens? **12**

How many groups? **6**

Write a number sentence showing multiplication by 2: **6 × 2 = 12**

How many trees? **14**

How many groups? **7**

Write a number sentence showing multiplication by 2: **7 × 2 = 14**

How many fish? **10**

How many groups? **5**

Write a number sentence showing multiplication by 2: **5 × 2 = 10**

visit twinkl.com

Making Groups of Two
Answers

How many pencils? **6**

How many groups? **3**

Write a number sentence showing multiplication by 2: **3 × 2 = 6**

How many books? **4**

How many groups? **2**

Write a number sentence showing multiplication by 2: **2 × 2 = 4**

How many bags? **18**

How many groups? **9**

Write a number sentence showing multiplication by 2: **9 × 2 = 18**

How many bows? **20**

How many groups? **10**

Write a number sentence showing multiplication by 2: **10 × 2 = 20**

visit twinkl.com