How many dragons are shown?

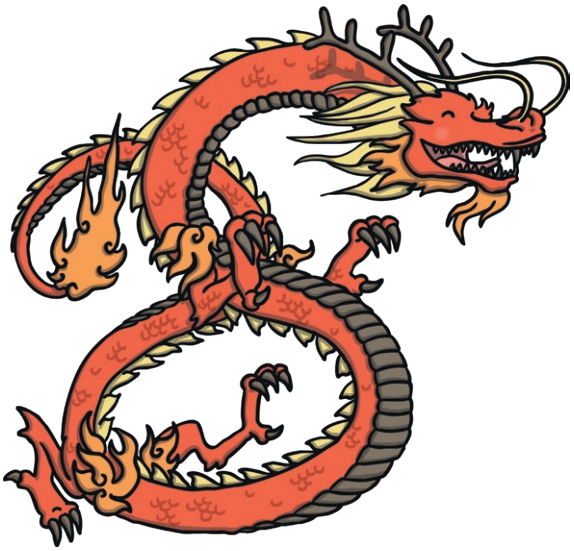

1 1 1 1 1 1

1

1

twinkl.com

How many dragon masks are shown?

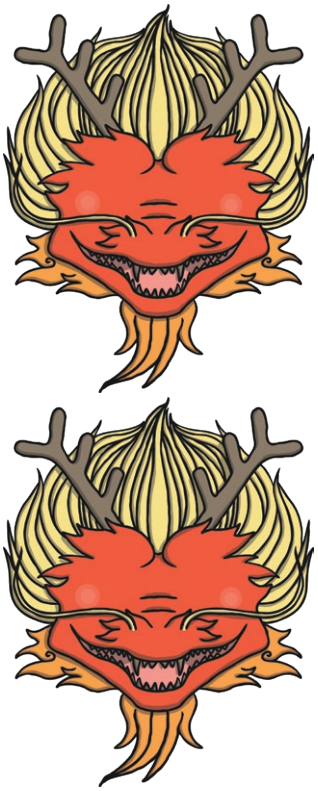

2 2 2 2 2 2

2

2

twinkl.com

How many sweets are shown?

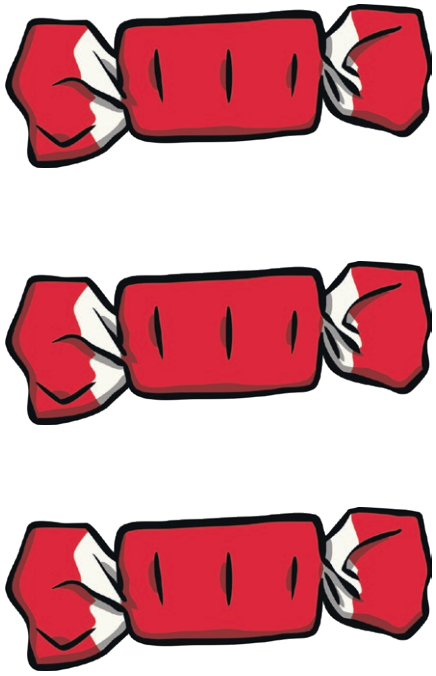

3 3 3 3 3 3

3

3

twinkl.com

How many paper dragons are shown?

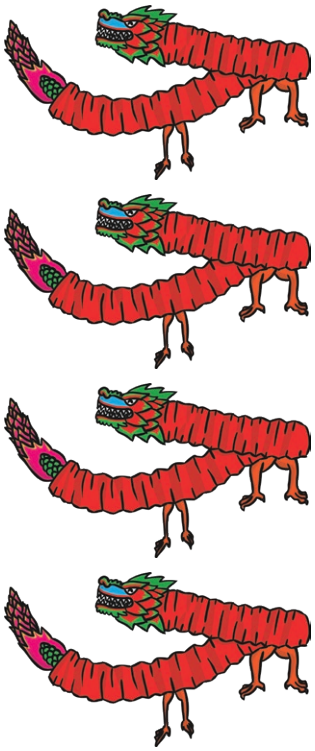

4 4 4 4 4 4

4

4

twinkl.com

How many bowls of noodles are shown?

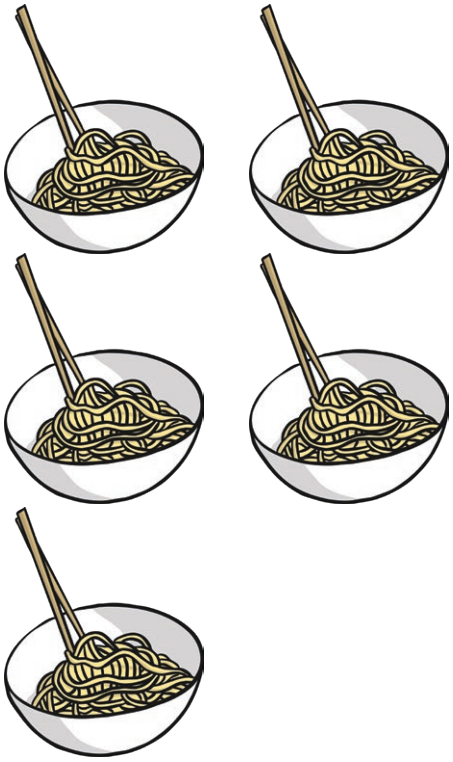

5 5 5 5 5 5

5

5

twinkl.com

How many fireworks are shown?

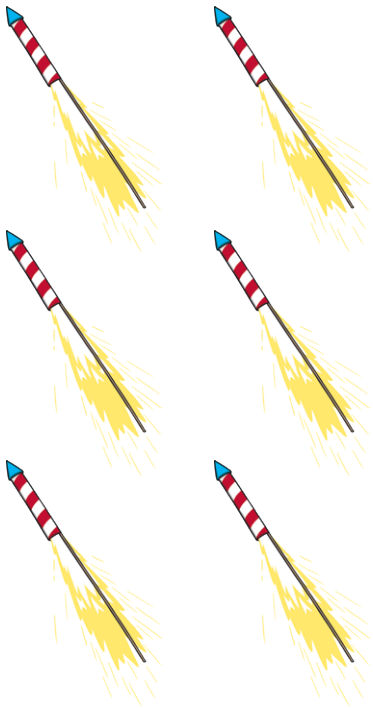

6 6 6 6 6 6

6

6

twinkl.com

How many fortune cookies are shown?

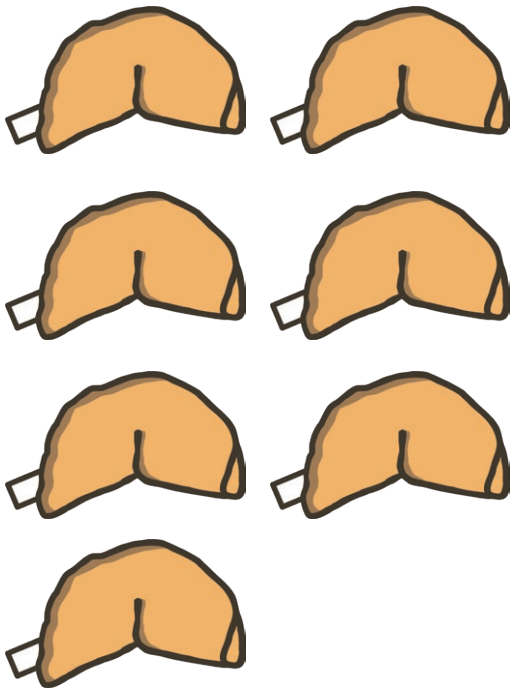

7 7 7 7 7 7

7

7

twinkl.com

How many red envelopes are shown?

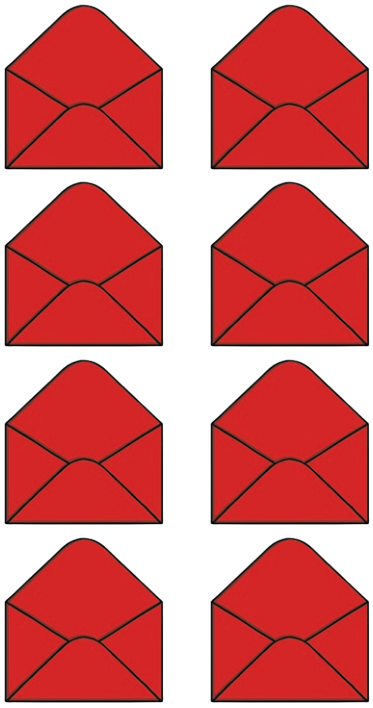

8 8 8 8 8 8

8

8

twinkl.com

How many tangerines are shown?

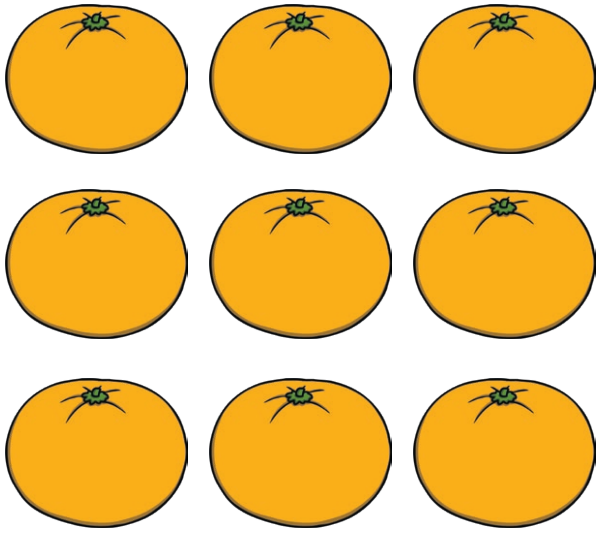

9 9 9 9 9 9

9

9

twinkl.com

How many lanterns are shown?

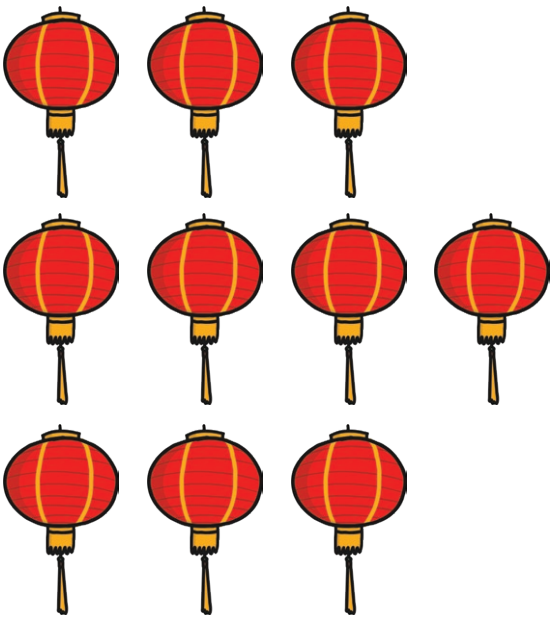

10 10 10 10

10

10

twinkl.com