Compare angles

1 Here are some angles.

a) Circle the angle that is greater than a right angle.

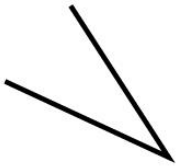

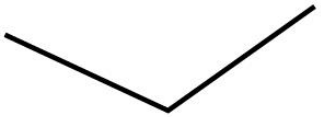

b) Circle the angle that is less than 90 degrees.

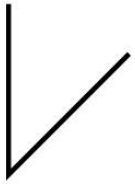

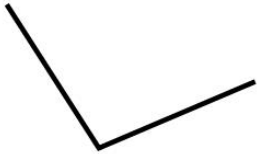

© White Rose Maths 2020

2 Draw three different angles that are less than a right angle.

Compare answers with a partner.

Complete the sentence.

These are all examples of _____ angles.

© White Rose Maths 2020

3 Draw two different obtuse angles.

Compare answers with a partner.

Complete the sentence.

Obtuse angles are greater than ☐ degrees

but less than ☐ degrees.

© White Rose Maths 2020

4 Is the angle between the hands of the clock acute or obtuse?

a)

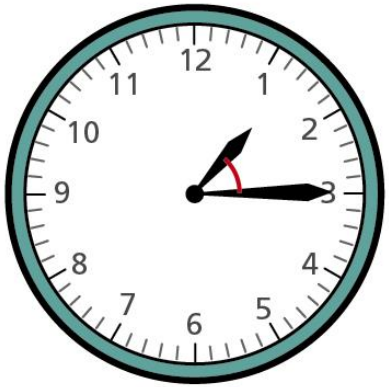

_____

b)

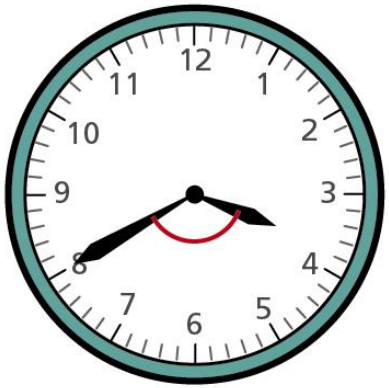

_____

© White Rose Maths 2020

5

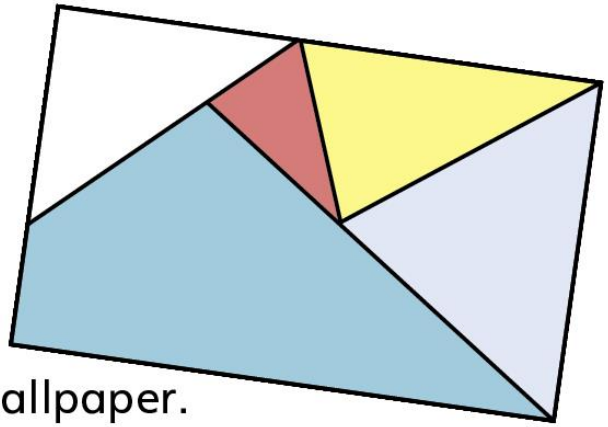

Here is a piece of wallpaper.

a)

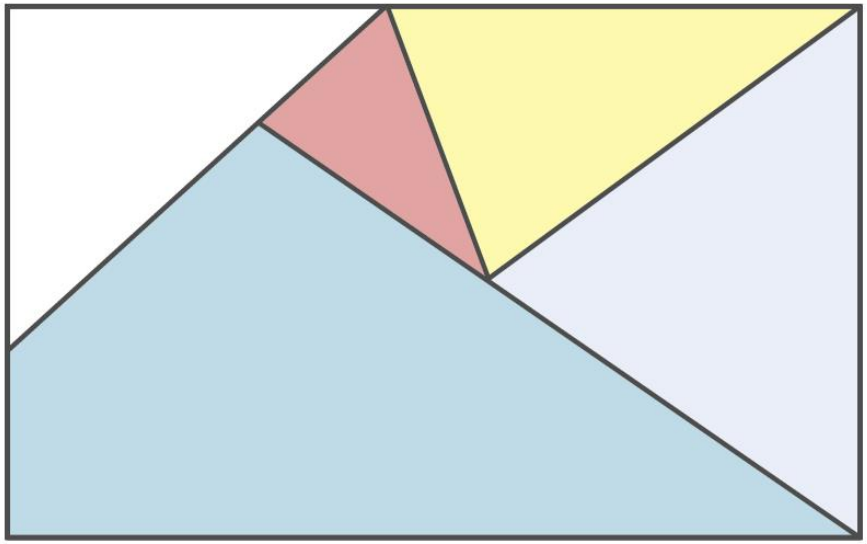

Mark two right angles on the wallpaper.

© White Rose Maths 2020

5

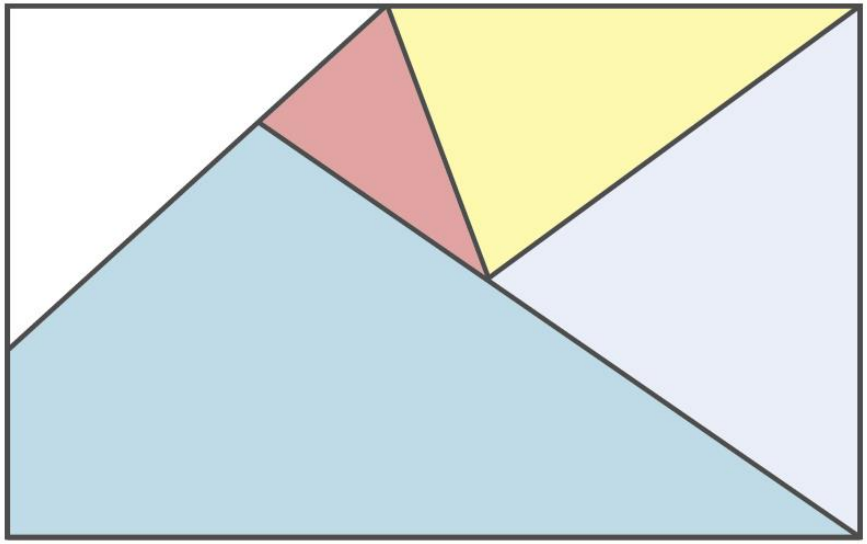

b) Mark four acute angles on the wallpaper.

© White Rose Maths 2020

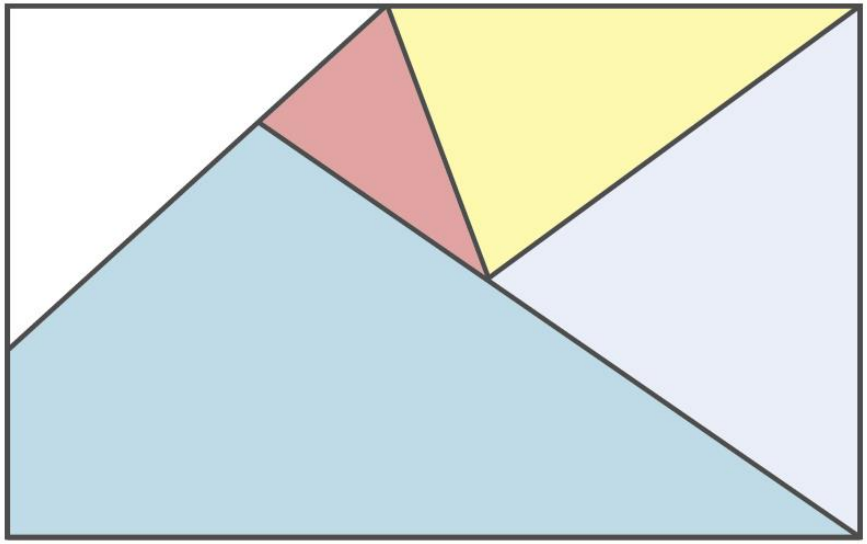

5 **c)** Mark two obtuse angles on the wallpaper

© White Rose Maths 2020

6 Write <, > or = to compare the sizes of the angles.

a)

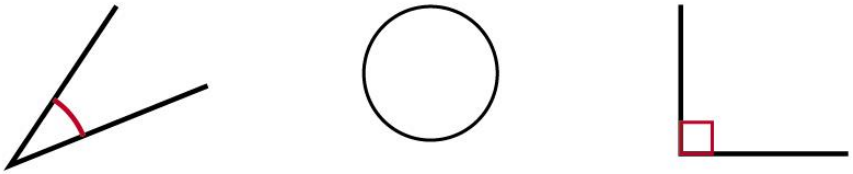

b)

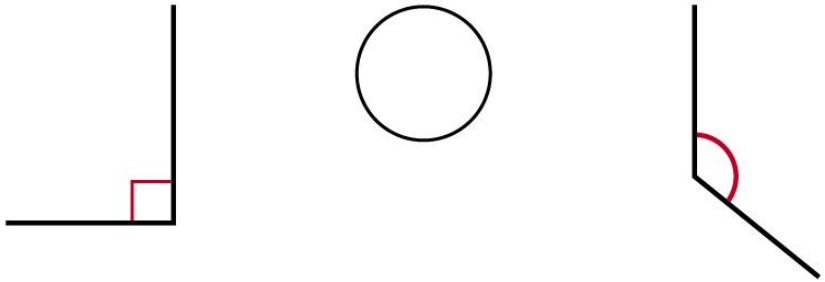

c)

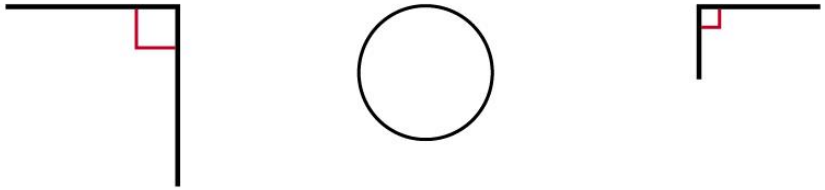

© White Rose Maths 2020

7 Draw a shape that has one right angle, two acute angles and one obtuse angle.

Compare answers with a partner.

What is the same and what is different about your shapes?

© White Rose Maths 2020