Horizontal and vertical

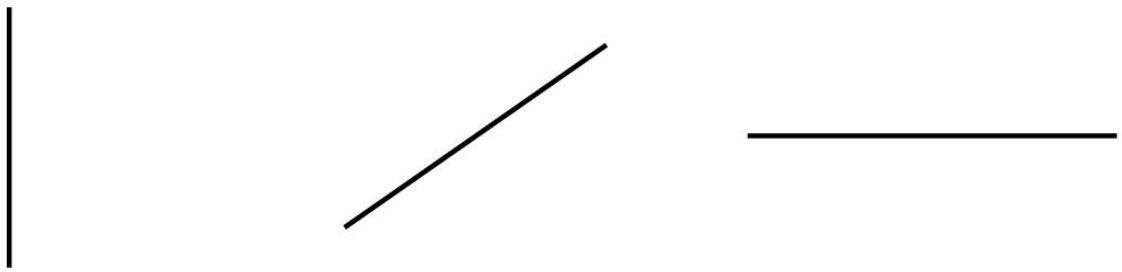

1 Circle the line that is horizontal.

© White Rose Maths 2020

2

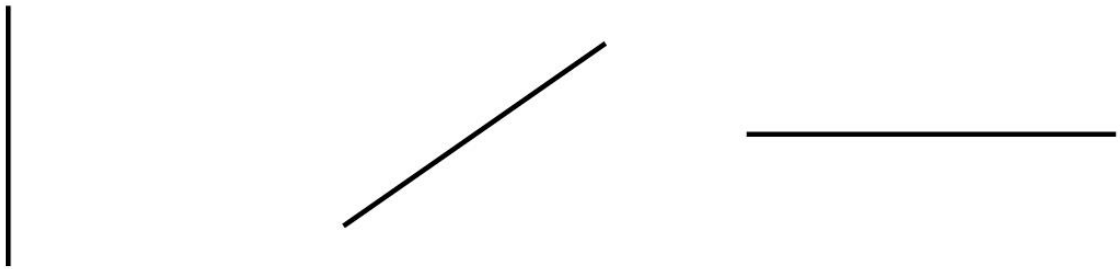

Circle the line that is vertical.

© White Rose Maths 2020

3 Use a ruler to draw the lines.

a) Draw a horizontal line 5 cm long.

b) Draw a line that is not horizontal or vertical.

© White Rose Maths 2020

3 **c)** Draw a vertical line 5 cm long.

© White Rose Maths 2020

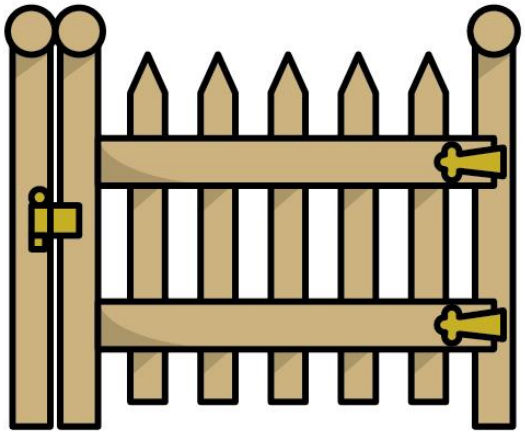

4 Tick two horizontal lines on the gate.

© White Rose Maths 2020

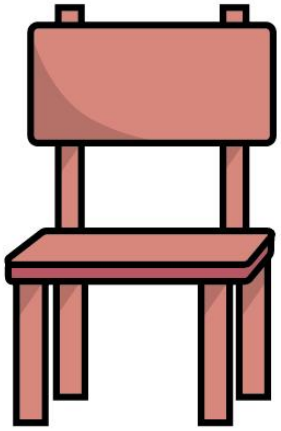

5 Tick three vertical lines on the chair.

© White Rose Maths 2020

6 Here are some flags.

a)

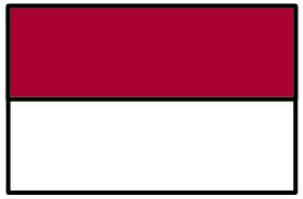

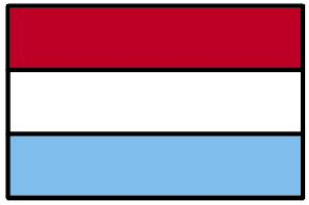

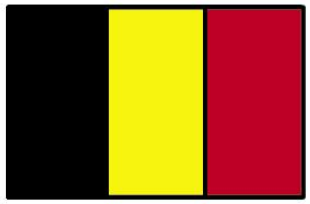

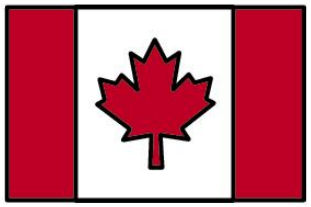

Circle the flags that have horizontal stripes.

© White Rose Maths 2020

6

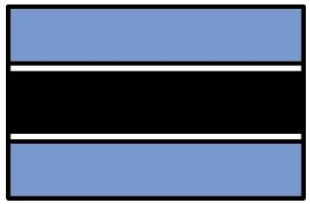

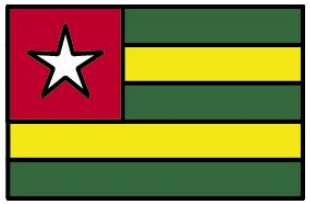

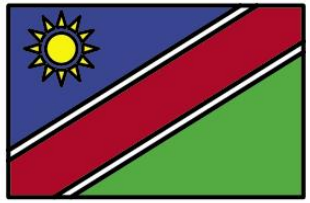

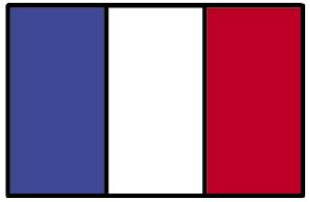

b) Circle the flags that have vertical stripes.

© White Rose Maths 2020

6

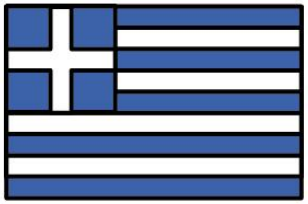

c) Is the statement true or false?

This flag has vertical and horizontal stripes.

_____

© White Rose Maths 2020

7

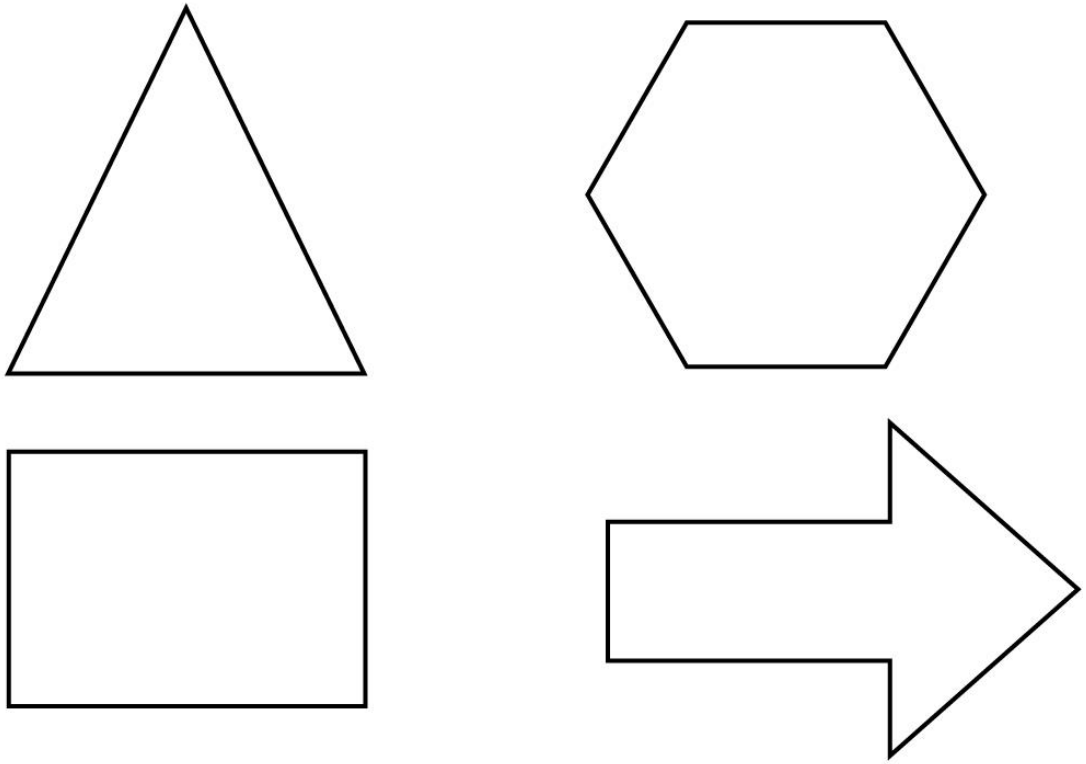

Tick the shapes that have a vertical line of symmetry.

Draw on the shapes to show the line of symmetry.

© White Rose Maths 2020

8

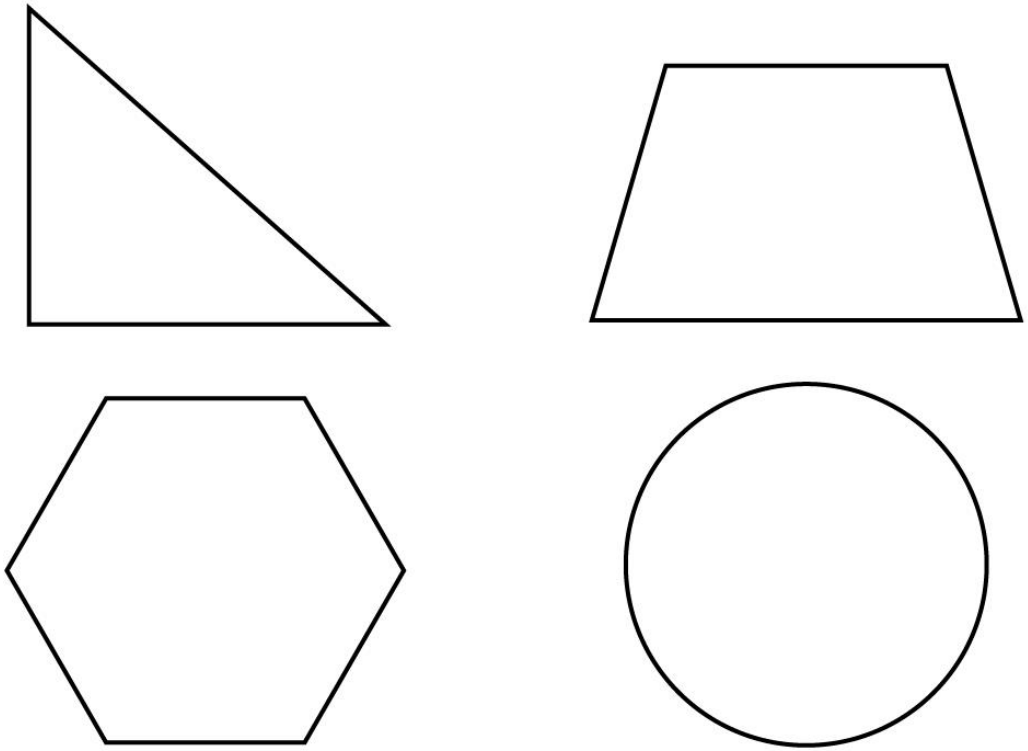

Tick the shapes that have a horizontal line of symmetry.

Draw on the shapes to show the line of symmetry.

© White Rose Maths 2020