Name:	Class:	Date given:
		Date due in:

Nutrition

1.

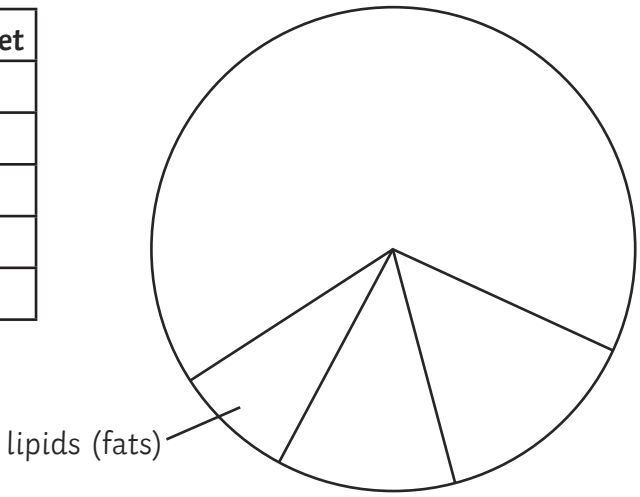

Use the information in the table to complete the pie chart. [4]

Nutrient group	Recommended % of diet
Carbohydrates	33
Lipids (fats)	8
Protein	12
Fruit and vegetables	33
Dairy	14

2. Match the foods to their main nutrient content . [3]

potato	carbohydrates
butter	calcium (minerals)
yoghurt	fats
fish	protein

Have a look at the nutrition label below, taken from a yoghurt.

Nutrition information		
Typical values	Per Serving	% based on GDA for women
Energy	320kJ 76 kcal	 3.8%
Protein	6.1g	13.6%
Carbohydrates of which sugars	8.6g 8.6g	3.7% 9.6%
Fat of which saturates	1.9g 1.1g	2.7% 5.5%

twinkl.co.uk

3a. Peter is an athlete. He requires 15,500 kJ / day. What percentage of his recommended daily energy intake is the yoghurt? [2]

_____ %

3b. Paula is an average woman. What percentage of her recommended daily energy intake is the yoghurt? [2]

_____

4. What might happen to Paula is she regularly exceeds her GDA? [1]

_____

Learning Outcomes (tick if achieved)

Q1,2	Content of a healthy diet.	
Q3	Calculations of energy requirements in daily diet.	
Q4	Describe affects of dietary imbalances.	

twinkl.co.uk

Nutrition **Answers**

1.

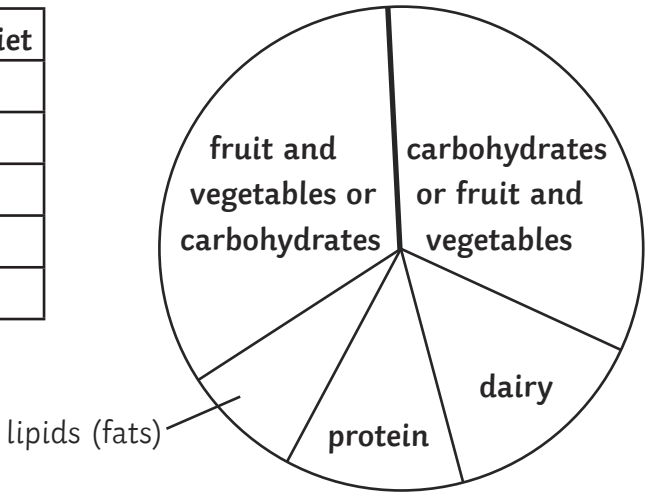

Use the information in the table to complete the pie chart. [4]

Nutrient group	Recommended % of diet
Carbohydrates	33
Lipids (fats)	8
Protein	12
Fruit and vegetables	33
Dairy	14

2.

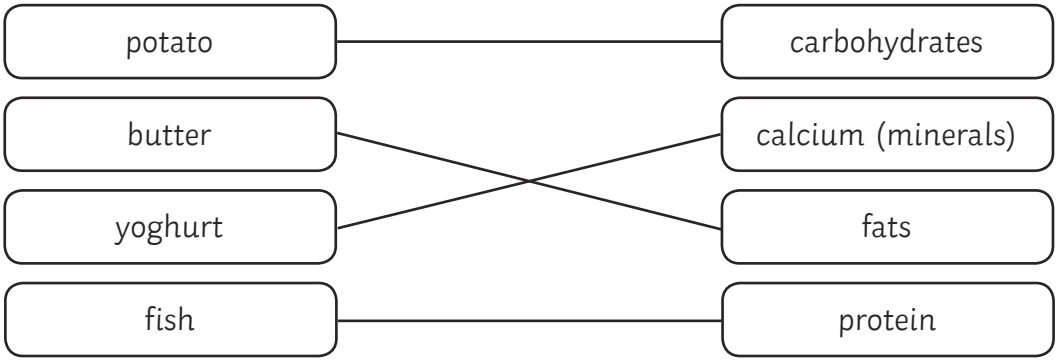

Match the foods to their main nutrient content . [3]

3a. Peter is an athlete. He requires 15,500 kJ / day. What percentage of his recommended daily energy intake is the yoghurt? [2]

320 ÷ 15500 = 0.02064

0.02064 × 100 = 2.064

2.1 %

3b. Paula is an average woman. What percentage of her recommended daily energy intake is the yoghurt? [2]

3.8% (taken directly from the table)

4. What might happen to Paula is she regularly exceeds her GDA? [1]

Become obese (overweight)