Regular and irregular polygons

1 Measure and label the sides and angles of each shape.

a)

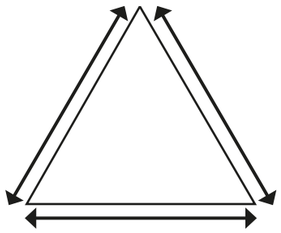

b)

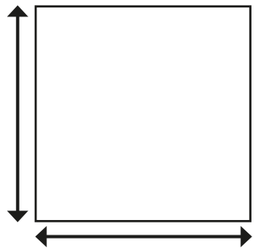

c)

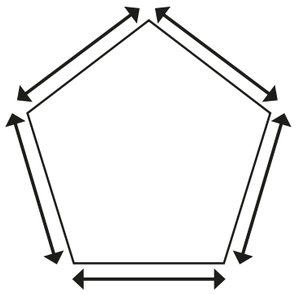

What do you notice about your answers?

These are all examples of regular polygons.

Explain in your own words what a regular polygon is.

2 Measure and label the sides and angles of each shape.

a)

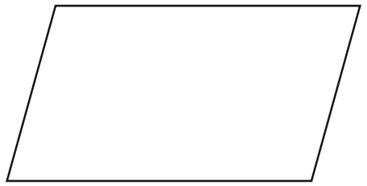

b)

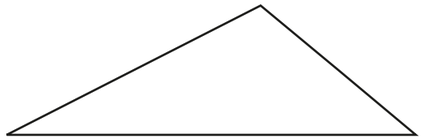

c)

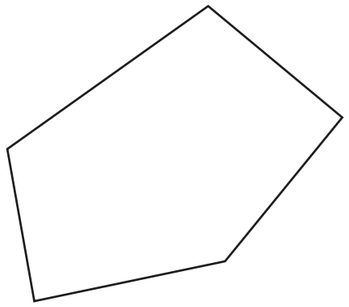

What do you notice about your answers?

These are all examples of irregular polygons.

Explain in your own words what an irregular polygon is.

© White Rose Maths 2020

3 One polygon in each set is regular. Tick the regular polygon.

a)

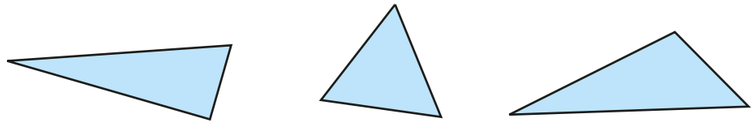

b)

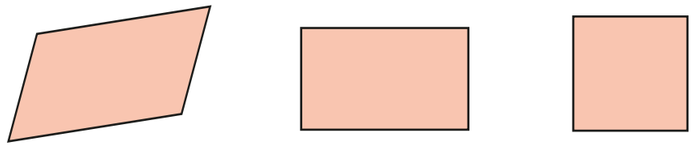

c)

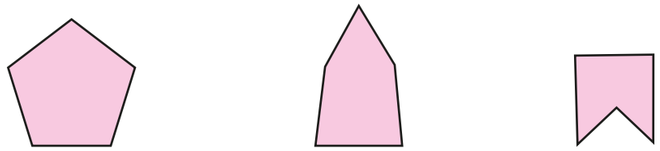

d)

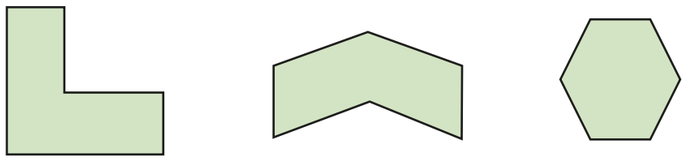

How did you know which one was regular without measuring?

4

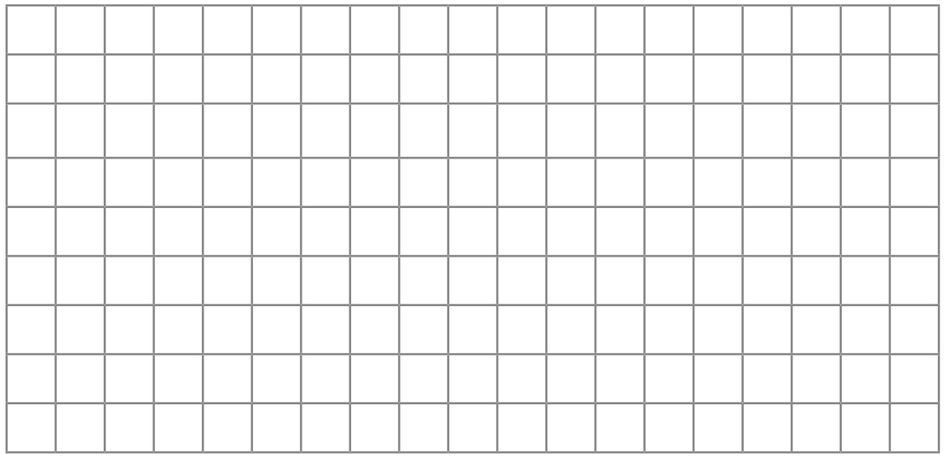

Draw two regular and two irregular polygons on the grid.

Compare your polygons with a partner.

What is the same and what is different?

5

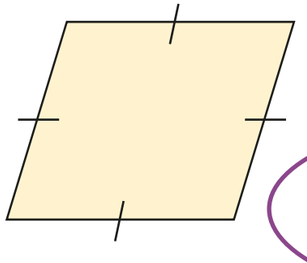

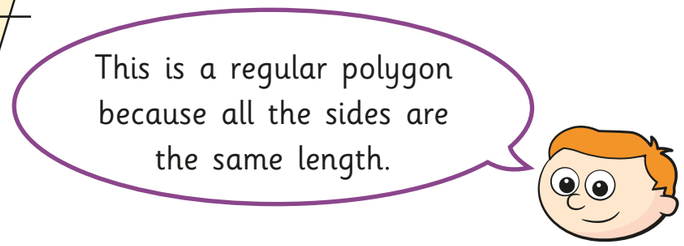

Here is a rhombus.

Do you agree with Ron? _____

Explain your answer.

_____

_____

6

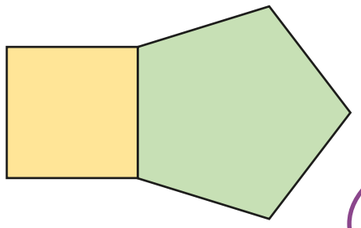

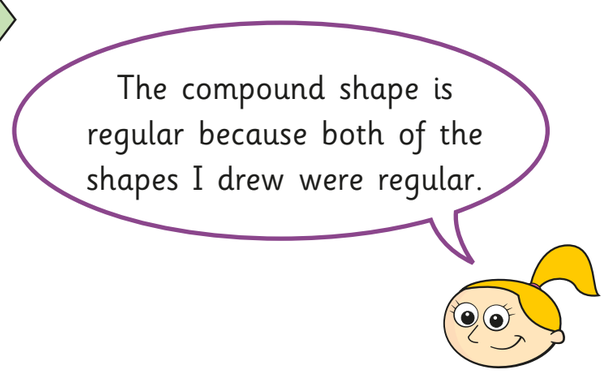

Eva has drawn a square and a regular pentagon.

Do you agree with Eva? _____

Explain your answer.

© White Rose Maths 2020