Life in the City Worksheet 4A

Name: _____ Date: _____

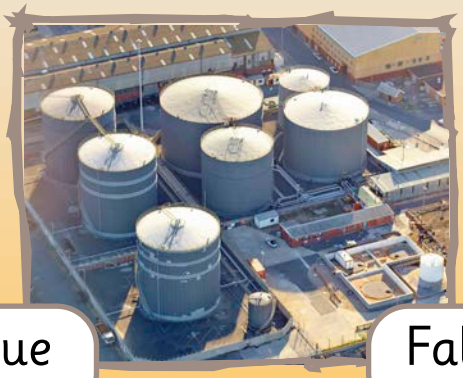

Colour the correct box.
This is a harbour.

True False

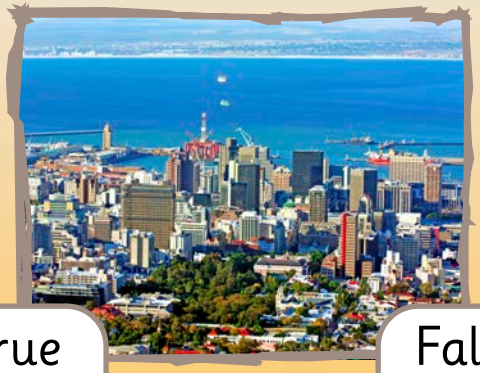

Colour the correct box.
These are buildings.

True False

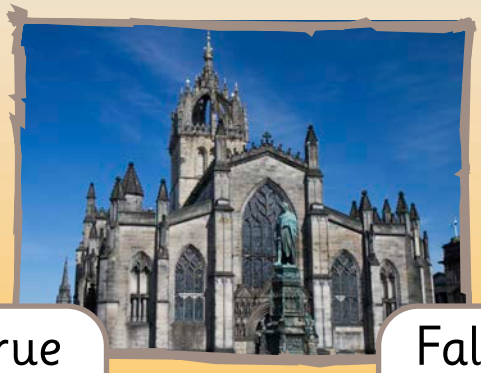

Colour the correct box.
This is a shop.

True False

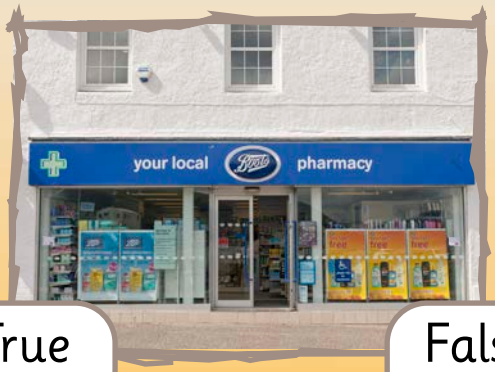

Colour the correct box.
This is an office.

True False

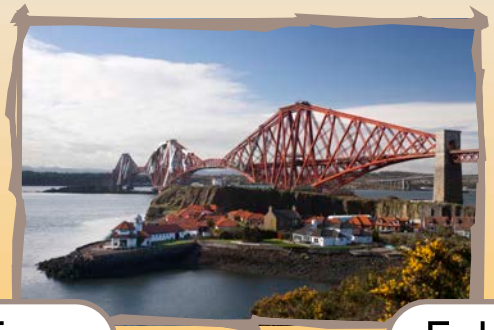

Colour the correct box.
This is a bridge.

True False

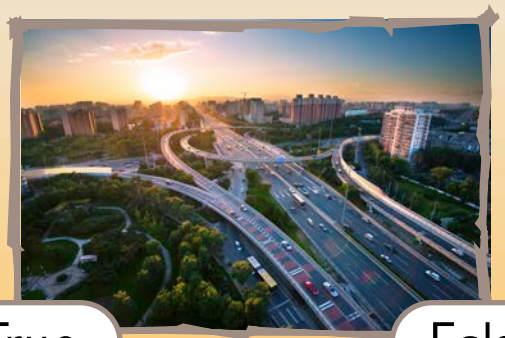

Colour the correct box.
This is a road.

True False

Copyright © PlanBee Resources Ltd 2015

Life in the City Worksheet 4B

Name: _____ Date: _____

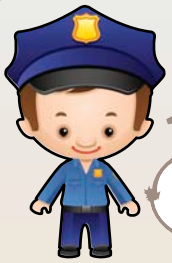

Read these statements. Choose a word from the bottom table to make the statement true or false. Remember to check which column the box is in.

TRUE

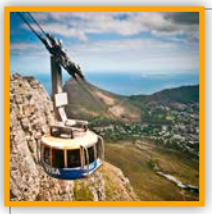

People built a ..... on Cape Town's mountain.

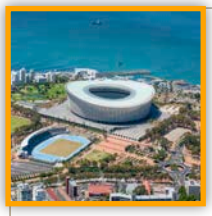

This is a ..... It holds sports events.

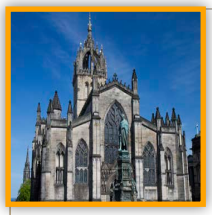

This is a ..... Edinburgh has many of these.

FALSE

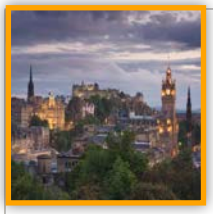

Edinburgh ..... is not on a large hill.

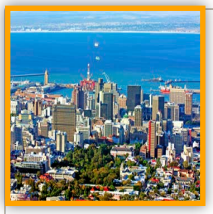

These ..... are found in Cape Town's forest.

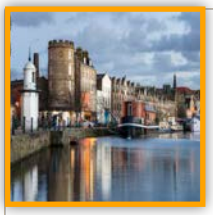

Edinburgh's ..... is not used by boats.

Harbour	Church
Castle	Stadium
Buildings	Cable car

Copyright © PlanBee Resources Ltd 2015

Life in the City Worksheet 4C

Name: _____ Date: _____

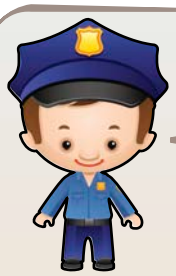

Can you write a true fact card about Edinburgh and a false fact card about Cape Town. Your facts must be about the human features in each city. You can use the words at the bottom of the page to help you. Make sure you draw a picture.

T Edinburgh

_____

_____

_____

_____

F Cape Town

_____

_____

_____

_____

Harbour	Church	Office	Government House
Castle	Stadium	House	Bridge
Buildings	Cable car	Road	Factory

Copyright © PlanBee Resources Ltd 2015

Mercer Edinburgh

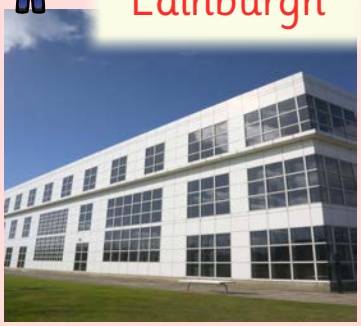

Edinburgh Castle

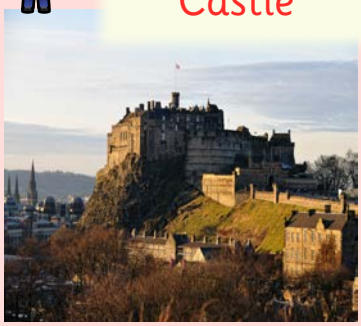

St Giles Cathedral

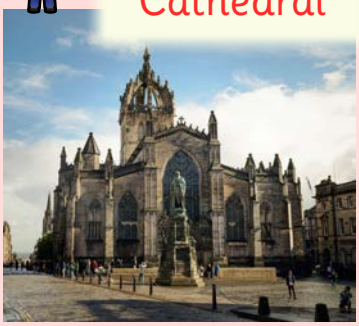

City Chambers

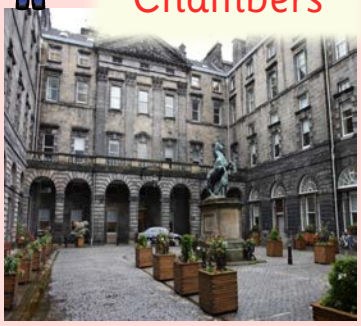

Forth Rail Bridge

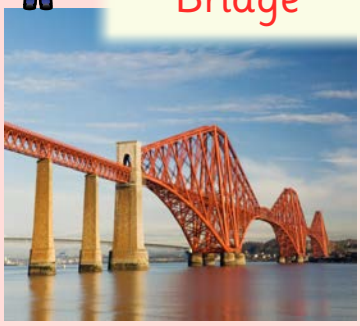

Newhaven Harbour

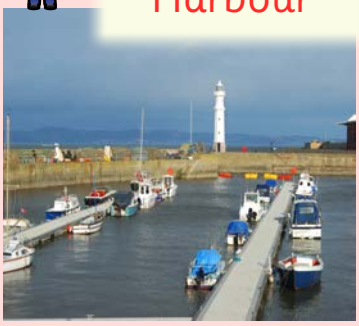

Green Point Stadium

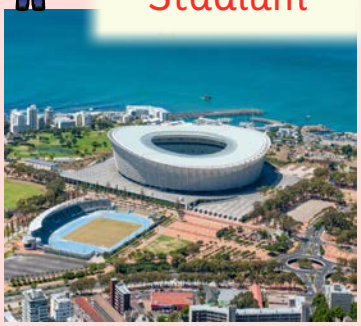

Cape Town City Hall

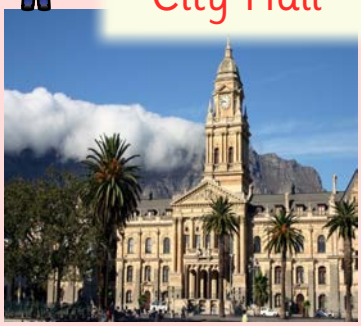

The N1

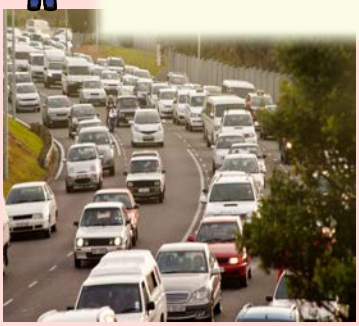

Koeberg Power Station

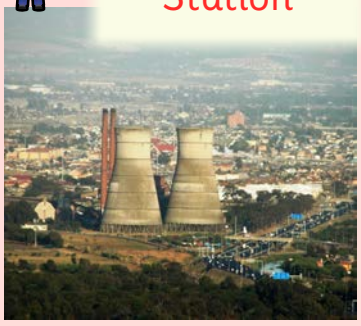

Victoria and Albert Waterfront

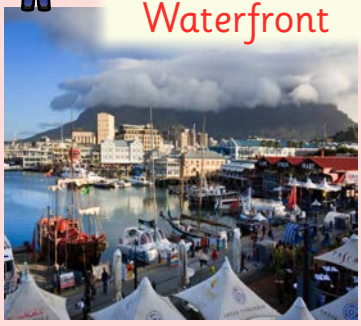

Table Mountain Aerial Car

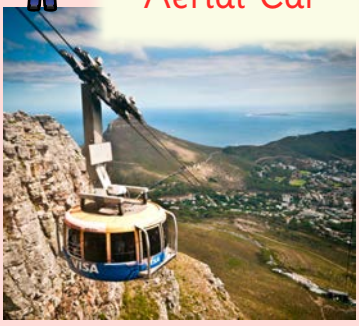

Copyright © PlanBee Resources Ltd 2015

Office

Building

Church

Government building

Bridge

Harbour

Sports building

Government building

Road

Factory

Harbour

Cable car

Copyright © PlanBee Resources Ltd 2015

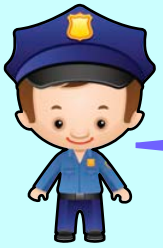

Can you draw your own symbols for these human features?

Office	Harbour
Bridge	Road
Church	Building
Factory	Cable car
Castle	Sports building

Copyright © PlanBee Resources Ltd 2015