# Maths Revision
# **Answers**

# Number and Place Value

**1a)** Continue the sequence by increasing each number by 25:
**150, 175, 200, 225, 250, 275, 300**

**b)** Continue the sequence by decreasing each number by 100:
**930, 830, 730, 630, 530, 430, 330**

**c)** Continue the sequence by increasing each number in powers of 1000:
**11 345, 12 345, 13 345, 14 345, 15 345, 16 345**

**2a)** What is 100 less than 1902? **1802**

**b)** What is 1000 more than 3249? **4249**

**c)** Count forwards and backwards through zero:
**3, 2, 1, 0, -1, -2, -3, -4**

**3)** The temperature inside is 19°C and outside is -4°C. What is the difference in temperature between inside and outside? **23°C**

**4a)** Underline the hundreds digit in the following numbers:
7<u>**8**</u>45 <u>**6**</u>89 2<u>**0**</u>38

**b)** Underline the tens digit in the following numbers:
7<u>**7**</u>6 38<u>**9**</u>0 14<u>**2**</u>8

**Compare using <, > or =**

**5a)** 141 141 **<** 144 114
501 243 **>** 501 234

**b)** **Organise the following from smallest to largest:**

**11 112 , 11 211, 121 211, 122 121, 122 211**

**Use models and representations of numbers.**

**6)**

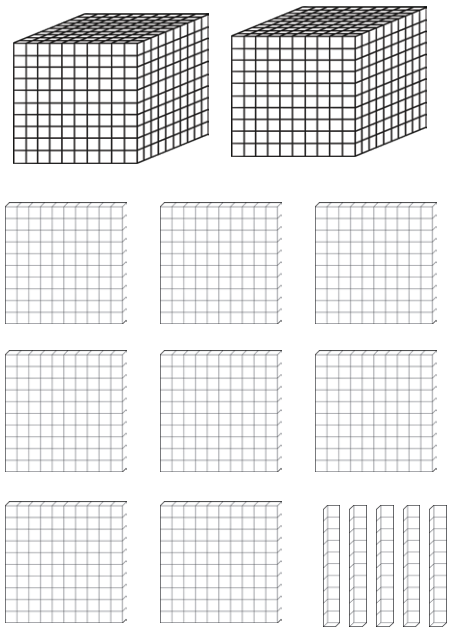

Represent 2850 by colouring in the correct number of dienes:

**Round numbers to the nearest 10, 100, 1000, 10 000 or 100 000 and any whole number.**
(Remember 5 rounds up!)

**8a)** 4500 rounded to the nearest **thousand** is 5000 (the **hundreds** rounds up).

**b)** 253 450 to the nearest 10 000 is **250 000** (the **ten-thousand** rounds down).

**c)** 374 rounded to the nearest 50 is **350** (74 is nearer to **50** than **100**).

## Read and Write Numbers in Numerals and Words

**9)** 344 285 in words is **three hundred and forty-four thousand, two hundred and eighty-five**.



visit twinkl.com

### Roman Numerals

**10a)** Fill in the table to show what each Roman numeral represents:

| Roman | Numeral |
|---|---|
| **I** | **1** |
| **V** | **5** |
| **X** | **10** |
| **L** | **50** |
| **C** | **100** |
| **D** | **500** |
| **M** | **1000** |

**b)** CMXLVIII = **948**
CCXIX = **219**
626 = **DCXXVI**
MDCCCLXXI = **1871**

**c)** Here are 3 years written in Roman Numerals. Order the years from earliest to latest:
**MCMXCIX, MMIX, MMXV**
**1999 2009 2015**

# Addition and Subtraction

### Add and Subtract Mentally

**1a)** 376 + 3 = **379**

**b)** 376 + 40 = **416**

**c)** 376 + 200 = **576**

### Mental Methods

**2)** 15 672 – 3200 = **12 472**

### Estimate, Round, Levels of Accuracy and Inverse

**Estimate by rounding to check accuracy:**

**3a)** 54318 + 21298 ≈ **54 300** + **21 300** ≈ 75600

b) Inverse: check 7932 – 3457 = 4475, by
**4475 + 3457 = 7932**
**OR**
**3457 + 4475 = 7932**

### Multiplication Tables

Multiplication and division facts to 12 × 12.

**4)** Fill in the missing numbers:

| **×** | **1** | **2** | **3** | **4** | **5** | **6** | **7** | **8** | **9** | **10** | **11** | **12** |
|---|---|---|---|---|---|---|---|---|---|---|---|---|
| **1** | 1 | 2 | **3** | 4 | 5 | 6 | **7** | 8 | 9 | 10 | 11 | 12 |
| **2** | 2 | 4 | 6 | **8** | 10 | 12 | **14** | 16 | 18 | **20** | 22 | 24 |
| **3** | **3** | 6 | 9 | 12 | 15 | **18** | 21 | 24 | 27 | **30** | **33** | 36 |
| **4** | 4 | 8 | 12 | 16 | 20 | 24 | **28** | 32 | 36 | 40 | 44 | 48 |
| **5** | 5 | **10** | 15 | 20 | **25** | 30 | 35 | 40 | 45 | 50 | 55 | 65 |
| **6** | 6 | 12 | **18** | 24 | 30 | 36 | **42** | 48 | 54 | 60 | **66** | 72 |
| **7** | **7** | **14** | 21 | **28** | **35** | 42 | **49** | 56 | **63** | 70 | 77 | 84 |
| **8** | 8 | 16 | 24 | **32** | 40 | **48** | 56 | 64 | 72 | **80** | **88** | 96 |
| **9** | 9 | **18** | 27 | 36 | 45 | 54 | **63** | 72 | 81 | 90 | **99** | 108 |
| **10** | 10 | 20 | **30** | 40 | **50** | 60 | 70 | **80** | **90** | 100 | 110 | 120 |
| **11** | **11** | 22 | 33 | 44 | 55 | 66 | **77** | 88 | 99 | **110** | **121** | **132** |
| **12** | 12 | 24 | 36 | 48 | 60 | 72 | 84 | 96 | 108 | 120 | 132 | 144 |

### Multiplying and Dividing

**5a)** Use place value and known facts:
400 × 5 = **2000**, 630 ÷ 7 = **90**

Multiply by 0 and 1 and divide by 1:
285 × 1 = **285**, 285 × 0 = **0**,
285 ÷ 1 = **285**.

**b)** When multiplying the number gets **greater** and when dividing the number gets **smaller**.

**c)** The numbers will move in place value by the number of 0s.

45 × 10 = **450**

6.7 × 100 = **670**

902 × 1000 = **902 000**

59 ÷ 10 = **5.9**

4506 ÷ 100 = **45.06**

382 ÷ 1000 = **0.382**


visit twinkl.com

## Common Multiples, Factor Pairs, Common Factors and Commutativity

**6a)** 12 is a common multiple of **6** and **2**, because 12 is a multiple of **6** and a multiple of **2** .
All the factor pairs of 56 are **1** and **56**, **2**, and **28**, **4** and **14**, **7** and **8**.

**b)** 56 pencils are shared between 4 tables. How many pencils does each table receive? **14**.

**c)** The common factors of 32 and 56 are **1**, **2**, **4** and **8** because they are factors of both 32 and 56.

**d)** Commutativity means changing the order of the numbers in a calculation but the answer does not change. What other two ways can this calculation be written so that it gives the same answer?
5 × 9 × 2 = **9** × **5** × **2** = **5** × **2** × **9** = **90**

## Prime Numbers

**7a)** Prime numbers only have 1 and ***itself*** as factors.

**b)** Prime factors are factors of a number that are **prime numbers**:

**c)** The prime factors of 21 are **3** and **7**.

**d)** The prime factors of 24 are **2** and **3**.

**e)** Recall the prime numbers to 19:
**2, 3, 5, 7, 11, 13, 17, 19**.

## Square and Cube Numbers

**8a)** The square numbers are

1,**4, 9, 16, 25, 36, 49, 64, 81, 100, 121, 144, 169, 196**,225...

e.g. $\mathbf{3}^2$ = **3** × **3** = 9

$\mathbf{7}^2$ = **7** × **7** = 49

**b)** The cube numbers are
1, **8**, **27**, **64**, 125,...

e.g. $\mathbf{2}^3$ = **2** × **2** × **2** = 8

$\mathbf{5}^3$ = **5** × **5** × **5** = 125

## Order of Operations

**BODMAS** is a way of remembering the order in which operations are carried out.

**9a)** Brackets first: 3 × (4 + 5) = **3** × **9** = **27**

**b)** Order - square or cube:
4 + $3^2$ = **4** + **9** = **13**

**c)** Division and Multiplication:
4 + 3 × 2 = **4** + **6** = **10**

## Formal Methods

Use a written method to solve the following addition and subtraction calculations:

**10a)** 72 698 + 61 562 = **134 260**

**b)** 84 935 + 12 423 = **97 358**

**c)** 64 812 – 29 364 = **35 448**

Use a written method to multiply up to 4-digit numbers by 1-digit numbers.

**d)** 27 × 4 = 108

**e)** 382 × 7 = 2674

**f)** 2471 × 6 = 14 826



visit twinkl.com

Use a written method to multiply 2-digit numbers by 2-digit numbers.

**g)** 27 × 14 = **378**

**h)** 14 × 23 = **322**

Use short division for up to 4-digit numbers divided by one-digit numbers

**i)** 76 ÷ 4 = **19**

**j)** 487 ÷ 5 = **97r2**

Use long division for up to 4-digit numbers divided by 2-digit numbers. Express remainders as whole numbers, fractions or decimals.

**k)** 516 ÷ 15 = **34 r 6**
516 ÷ 15 = **34** $\frac{2}{5}$
516 ÷ 15 = **34.4**

## Solve Problems

### Multi-step problems

**11a)** 3549 + 1263 = **4812** adults

**b)** 8451 – 4812 = **3639** children

**c)** 3639 – 946 = **2693** children see the animation

**d)** 2693 – 946 = **1747** more children see the animation than the adventure film

**12a)**

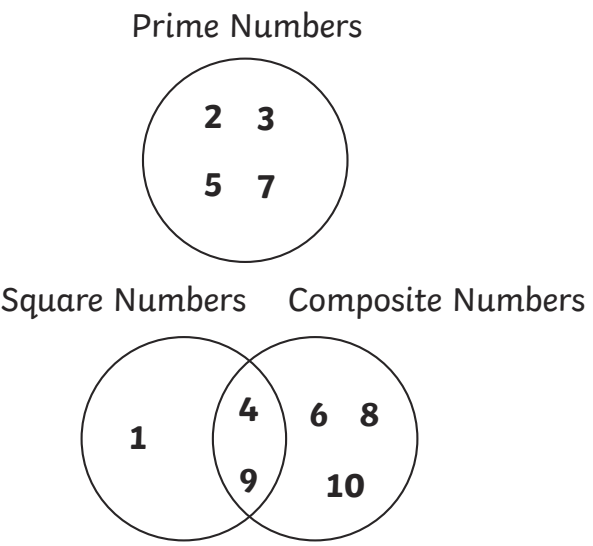


**b)** Explain why a prime number will never be a square number.
**A prime number will never be a square number because a prime number can only be divided by 1 and itself whereas a square number can also be divided by its root.**

**c)** Fill in the missing numbers:
**15** × 3 = 45 or 56 ÷ **4** = 14

## Word Problems

A teacher has four new boxes of pencils, each with 12 pencils, and a tray with 37 pencils. The teacher shares equally all the pencils between 5 tables. How many pencils does each table receive?

**13a)** 12 × 4 = **48** new pencils

**b)** 48 + 37 = **85** pencils

**c)** 85 ÷ 5 = **17** pencils per table

### Solving Problems with Simple Fractions

**14)** 12 pizzas are cut into quarters. How many quarters of pizza will there be altogether? **48**.

### Correspondence Problems

**15)** Jenna has 2 t-shirts and 4 pairs of shorts. How many possible combinations of t-shirts and shorts does Jenna have? **There are 8 possible combinations.**

### Using the Distributive Law

**16)** Multiplying a number by distributing it into a group of numbers added together. For example:

**39 × 7 = 30 × 7 + 9 × 7 = 210 + 63 = 273**


visit twinkl.com

# Fractions

## Tenths

**1)**

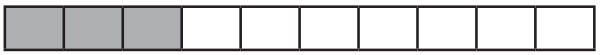

Colour in the bar to show what fraction comes next in the sequence:

$\frac{7}{10}$, $\frac{6}{10}$, $\frac{5}{10}$, $\frac{4}{10}$, ...

## Hundredths

**2)**

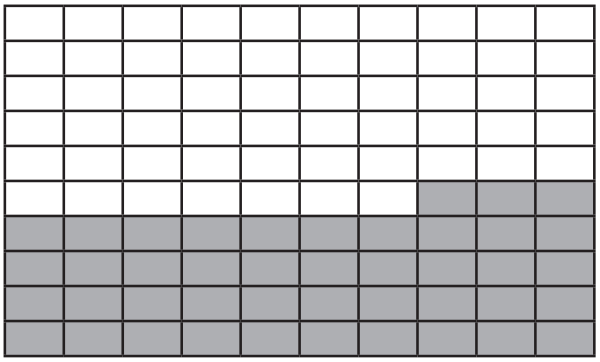

Colour in the grid to show what fraction comes next in the sequence:

$\frac{47}{100}$, $\frac{46}{100}$, $\frac{45}{100}$, $\frac{44}{100}$, ...

## Fraction of a Set of Marbles

**3)**

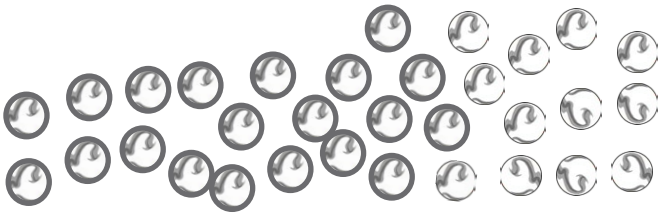

Colour in $\frac{5}{8}$ of these marbles:

32 ÷ 8 = **4** 4 × 5 = **20**

## Equivalent Fractions

**4a)**

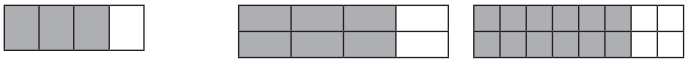

Colour in the bars to represent the equivalent fractions:

$\frac{3}{4}$ = $\frac{6}{8}$ = $\frac{12}{16}$

**b)** Write 4 fractions that are equivalent to $\frac{3}{4}$ = $\frac{6}{9}$ $\frac{9}{12}$ $\frac{12}{16}$ $\frac{15}{20}$

**c)** Use common factors to simplify fractions:

$\frac{9}{15} = \frac{3}{5}$ 9 and 15 have **3** as a common factor.

## Expressing Fractions with the Same Denominator

**5)** Use common multiples $\frac{4}{5}$ and $\frac{3}{8}$

**40** is the smallest common multiple of 5 and 8

$\frac{4}{5}$ becomes $\frac{32}{40}$ $\frac{3}{8}$ becomes $\frac{15}{40}$

## Mixed Numbers and Improper Fractions

**6a)** Change this mixed number into an improper fraction:

$1\frac{2}{3} = \frac{5}{3}$

**b)** Change this improper fraction into a mixed number:

$\frac{14}{3} = 4\frac{2}{3}$

## Add and Subtract Fractions with the Same Denominator and with Denominators that are Multiples, and with Different Denominators and Mixed Numbers

**7)** Fill in the missing numbers and colour in the bar to represent the fraction.

**a)**

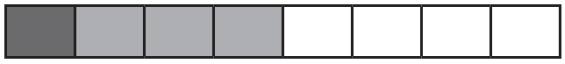

$\frac{1}{8} + \frac{3}{8} = \frac{4}{8} = \frac{1}{2}$

**b)**

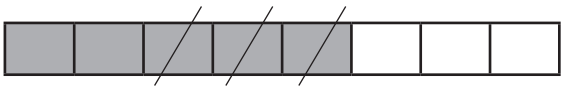

$\frac{5}{8} - \frac{3}{8} = \frac{2}{8} = \frac{1}{4}$

visit twinkl.com

**c)** $\frac{1}{4} + \frac{3}{8} = \mathbf{\frac{2}{8}} + \mathbf{\frac{3}{8}} = \mathbf{\frac{5}{8}}$

**d)** $\frac{4}{5} + \frac{3}{8} = \mathbf{\frac{32}{40}} + \mathbf{\frac{15}{40}} = \mathbf{\frac{47}{40}} = \mathbf{1\,\frac{7}{40}}$

**Compare and Order**

**8a)** Arrange these unit fractions from smallest to largest:

$\frac{1}{8}$ $\frac{1}{6}$ $\frac{1}{4}$ $\frac{1}{3}$

**b)** Use >, < or = to compare these fractions:

$\frac{1}{5}$ **<** $\frac{3}{5}$ $\frac{5}{8}$ **>** $\frac{1}{4}$

**Multiply Fractions**

**9a)** Proper fractions: multiply the numerator by the whole number:

$\frac{2}{3} \times 5 = \frac{10}{3} = 3\,\frac{1}{3}$

**b)** Mixed numbers: multiply the whole numbers and add the product of the fraction and whole number:

$2\,\frac{2}{3} \times 3 = 6 + \frac{6}{3} = 6 + 2 = 8$

**Divide Fractions**

**10)** Divide proper fractions by whole numbers – multiply the denominator by the whole number:

$\frac{1}{4} \div 2 = \mathbf{\frac{1}{8}}$

**Decimal Equivalents**

**11a)** Write the following fractions as decimals:

$\frac{7}{10} = 0.7$ $\frac{43}{100} = 0.43$

$\frac{1}{4} = 0.25$ $\frac{1}{2} = 0.5$ $\frac{3}{4} = 0.75$

**b)** Write decimals as a fraction:

$0.67 = \frac{67}{100}$

**c)** Calculate decimal fraction equivalents:

$\frac{3}{8} = 0.375$ because $3 \div 8 = 0.375$

**Decimal Place Value**

**12)** 0.492 = **zero ones + four tenths + nine hundredths + two thousandths**

**Multiplication and Division**

**13a)** 0.2 × 10 = **2**
2 ÷ 100 = **0.02**
0.25 × 100 = **25**
25 ÷ 1000 = **0.025**

**b)** Multiply decimal numbers by whole numbers.

0.04 × 7 = **0.28**

0.2 × 45 = **9**

**Rounding Decimals**

**14a)** 0.5 rounds to 1 because the 5 rounds up

**b)** 2.35 rounds to 2 because the 3 rounds down (ignoring the 5)

**When rounded to one-decimal place:**

**c)** 0.05 rounds to 0.1 because the 5 rounds up.

**d)** 2.42 rounds to **2.4**

**Read, Write, Order and Compare Decimals**

**15a)** 0.45 = zero ones, four tenths and five hundredths

**b)** Use >, < or = to compare these decimals
0.45 **<** 0.5 0.561 **>** 0.516



visit twinkl.com

## Percentages

**16a)** % means out of **100**.

**b)** 50% = $\frac{50}{100}$ = $\frac{1}{2}$ 41% = $\frac{41}{100}$

## Solve Problems

### Fractions

Adil wants to share his savings with his friends. He has £120. He gives $\frac{1}{4}$ to his friend Tommy and $\frac{3}{10}$ to Barney.

**17a)** How much money will they both receive? **Tommy - £30, Barney - £36**

**b)** How much money will Adil be left with? **£54**

### Measure and Money Problems

**18a)** Ellie buys a new shirt for £4.75 and a pair of trousers for £3.50 in a sale. She pays with a £10 note. What change will she receive? **£1.75**

**b)** A bag of potatoes weigh 2.45kg. How much will 4 bags weigh? **9.80kg**

### Decimal Problems to 3 Decimal Places

**19a)** A packet of sugar weighs 1.348kg. $\frac{3}{4}$ kg is used to bake some cakes.

How much will the packet weigh now?
**1.348kg – 0.75kg = 0.598kg**

### Knowing Percentage and Decimal Equivalents of $\frac{1}{2}$, $\frac{1}{4}$, $\frac{1}{5}$, $\frac{2}{5}$, $\frac{4}{5}$, $\frac{*}{10}$, $\frac{*}{25}$

**20)** Order the following from smallest to largest:

**25%, 0.3, $\frac{2}{5}$**

# Ratio and Proportion

## Use Multiplication and Division Facts

**1)** 4 children share 6 pizzas. If 2 more children join the group and each child is to have the same amount of pizza, how many more pizzas are needed? **3 more pizzas**

## Percentages

**2)** Circle which is greater:

15% of 2 litres or 50% of 500ml

## Scaled Shapes

**3)**

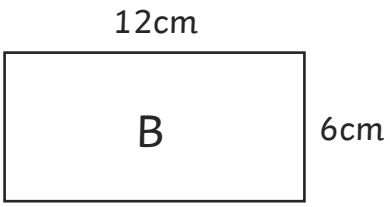

The length and width of rectangle A are increased by a scale factor of 3 to make rectangle B. What are the new dimensions of rectangle B?

## Use Fractions and Multiples

**4)** A child has read 50 pages of a book and has $\frac{3}{5}$ to read.
How many pages are there left to read?

**a)** $\frac{2}{5}$ of the book has been read which is **50** pages

**b)** $\frac{1}{5}$ of the book is **25** pages

**c)** $\frac{3}{5}$ of the book is **75** pages.
There are **75** pages left to read.



visit twinkl.com

# Algebra

## Formulae

**1a)** 2s + 4 = t, if s = 5, what is t?

**t = 5 × 2 + 4 = 14**

**b)**

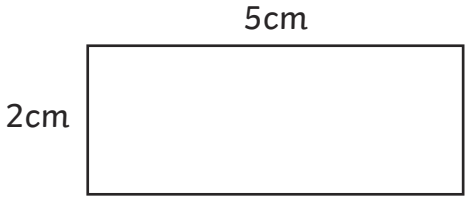

What is the area and perimeter of this rectangle?
**Perimeter = 14cm**
**Area = 10cm²**

**Express missing number problems algebraically:**

**2a)** If a number (g) is 12 more than a number (h): **g = h + 12 or h = g – 12**

**a)** A locksmith charges £15 callout and £20 per hour for any work. What formulae would calculate his charge for h number of hours? **20h + 15**

## Sequences

This linear sequence starts with 3 and each step is 4: 3, 7, 11, 15...

**3)** The 1st term is 4 × 1 – 1 = 3, the 2nd term is 4 × 2 – 1 = 7, the 3rd is 4 × 3 – 1 = 11...

therefore the nth term is **4n – 1**

## Equations

**4)** Find possible pairs of numbers for a and b in 3a + b = 12.
**Some possible answers: a = 1, b = 9; a = 2, b = 6; a = 3, b = 3**

## Variables

**5)** The total of two numbers is 15. Both numbers are between 5 and 10.
Find all the possible combinations.
**6 + 9 = 15, 7 + 8 = 15**

# Measurement

## Estimate, Measure, Compare, Add and Subtract

Measure and draw lines using a ruler in centimetres (cm) or millimetres (mm).

**Lengths (mm/cm/m)**

**1a)** Measure this line in cm. **9.5cm**

**b)** Draw a line that is 12.5mm long.

**Mass (g/kg)**

Measure the mass of objects using different scales.

**4a)** 3 apples weigh 435g. One is eaten, and the 2 remaining apples weigh 285g.

**b)** What is the mass of the eaten apple?
**435g – 285g = 150g**

**Capacity (ml/l)**

**5)**

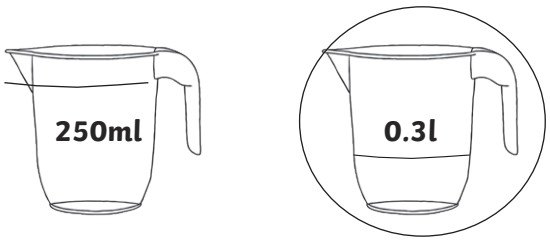

Circle which jug has more water.

visit twinkl.com

## Convert between units

**6a)** **Length:** Length: 1 km = **1000m**,
1m = **100cm** or **1000mm**.
1cm = **10mm**

**b)** **Mass:** 1kg =**1000g**

**c)** **Capacity/ Volume:** 1l = **1000ml**

**d)** **Time:** 1 year = **365** days
(leap year **366** days),
1 week = **7** days,
1 day = **24** hours,
1 hour = **60** minutes,
1 minute =**60** seconds.

**e)** **30** days hath September,
April, June and November.
All the rest have **31**
Excepting February alone
Which only has but **28** days clear
And **29** in each leap year.

## Convert between metric and imperial units

**7a)** 1 inch ≈ **2.5cm**

5 miles ≈ **8km**

1kg ≈ **2.2lb (pounds)**

1 litre = **1.75 pints**

**b)** A road sign says Sheffield 45 miles. How many kilometres is it to Sheffield? **72km**

## Perimeter, Area and Volume

The perimeter is the measurement around the edge of a shape.

**8a)** The sides of this rectangle are 8cm and 3cm, so the perimeter is **22cm**.

**b)** Measure and calculate the perimeter of rectilinear shapes (including squares). **Perimeter = 42cm**

## Area

**9a)** Find the area of rectilinear shapes by counting squares. **Area = 66cm²**

**b)** Calculate the area of rectangles: multiply the length of two adjacent sides.

Area = 8cm × 3cm = **24cm²**

**c)** Estimate the area of irregular shapes by counting the whole squares and the squares with more than half included in the shape: **Whole squares and squares more than half included in the shape = 20cm².**

**d)** Find the area and perimeter of these rectangles. What do you notice?

**The area of both is 12cm², but the perimeter of A is 14cm and B is 16cm, so they are different.**

**e)** The area of a triangle is **half** of the base (b) × the height (h) or $\frac{1}{2}$bh

**f)** The area of a parallelogram is the **base** × the height (h) or **bh**.

## Money

Add and subtract giving change.

**10)** Jude buys a bag of apples for £1.25 and a bag of oranges for £2.15. He pays with a £5 note. How much change will he be given? **£1.60 change**



visit twinkl.com

## Time

**11a)**

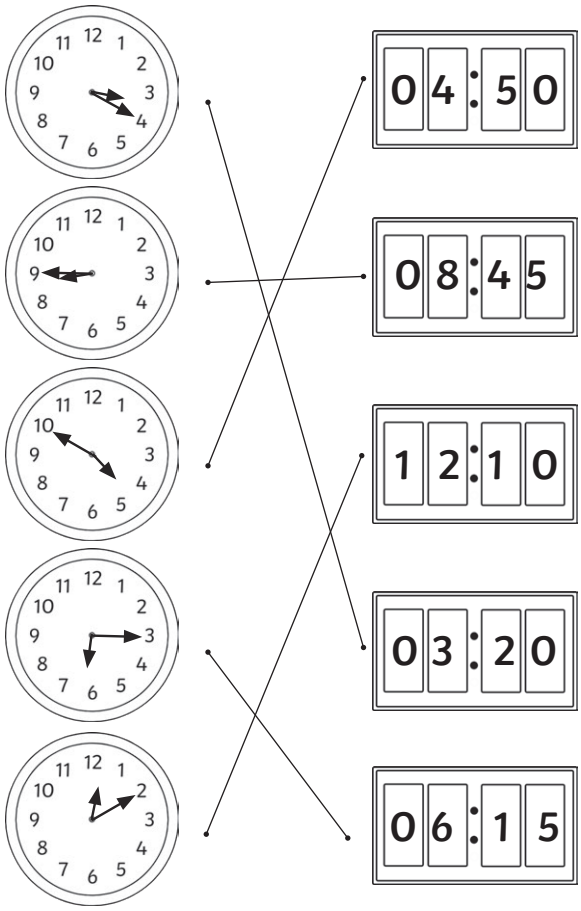

Match the analogue clock to the digital clock that is showing the same time:

**b)** A film lasts 136 minutes. How long is the film in hours and minutes?

**2 hours and 16 minutes**

**c)** Convert the following times from 12-hour to 24-hour clock and vice versa:

3.45 p.m. = 15:45

11.20 a.m. = 11:20

15:55 = 3.55 p.m.

6:10 = 6:10 a.m.

## Solve Problems

**12a)** 2 equal bottles of water contain 500ml of drink. How many litres will 7 bottles hold?

**2 bottles hold 500ml, 1 bottle will hold 250ml = 0.25l 7 bottles will hold 0.25l × 7 = 1.75l**

**b)** A 6.5kg bag of soil is divided into 20 pots equally. Each pot needs 0.5kg. How much more does each pot need?

**6.5 ÷ 20 = 0.325**

**0.5 – 0.325 = 0.175kg is needed by each pot**

# Geometry – Shape

## 2D Shapes

**1a)**

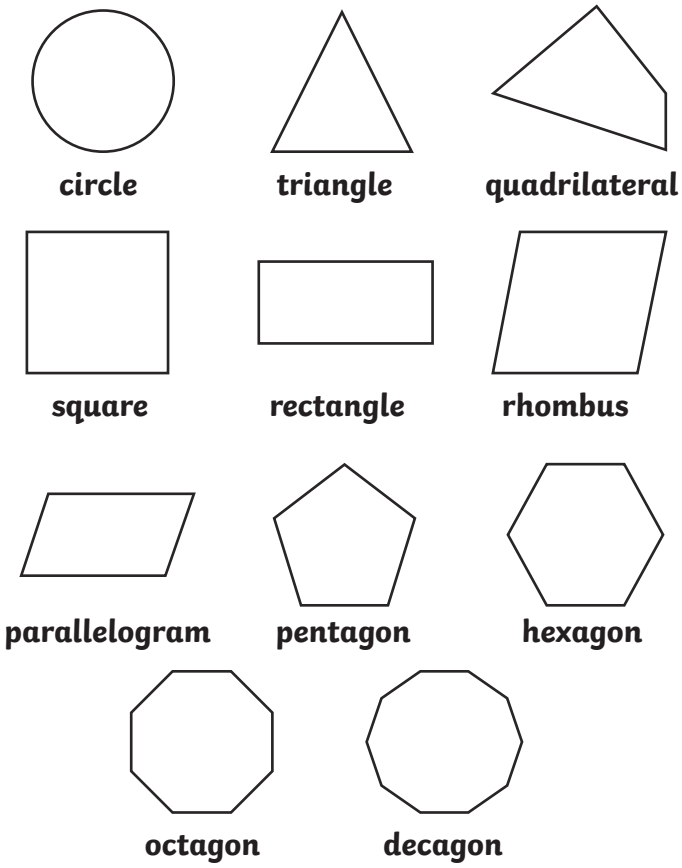

Main shapes: circle, triangle, quadrilateral, square, rectangle, rhombus, parallelogram, pentagon, hexagon, octagon, decagon. Identify each one:

visit twinkl.com

**Draw 2D shapes using given dimensionsand angles.**

**b)** Draw a square with sides 5cm.

**c)**

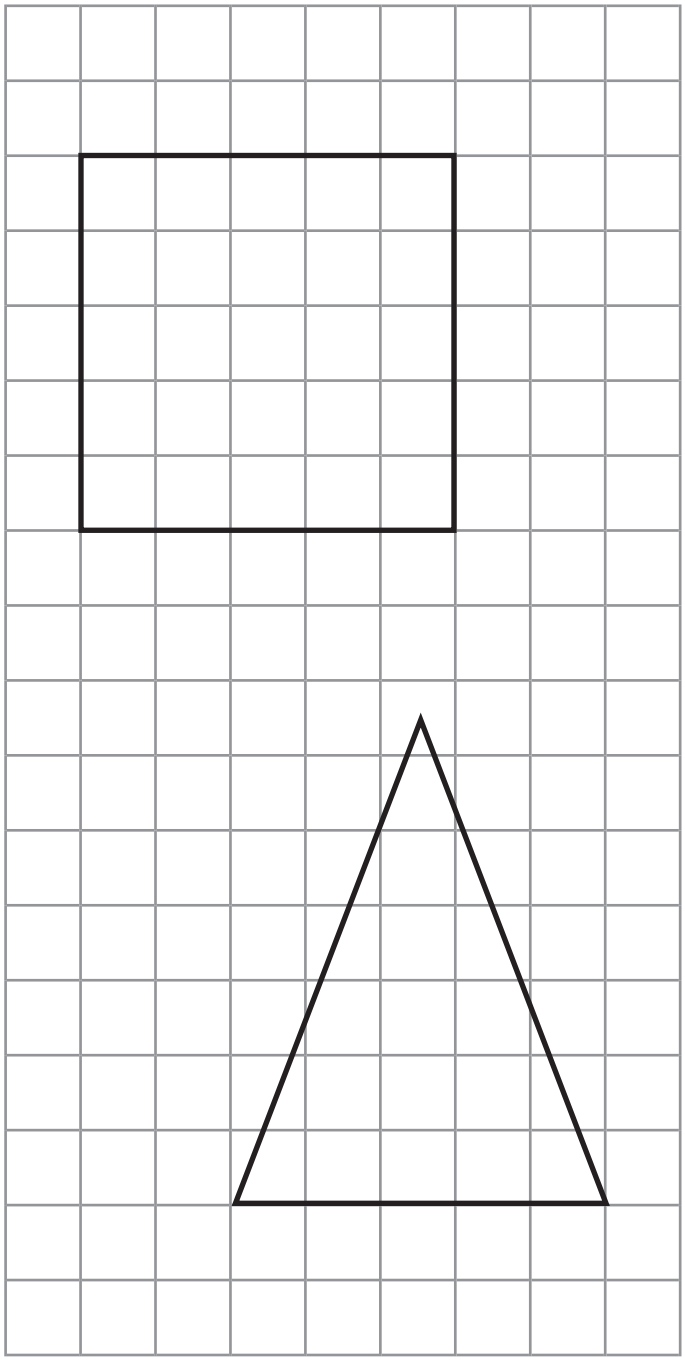

Draw an isosceles triangle with one side of 5cm and 2 sides of 7cm.

## Compare and classify shapes

**2a)**

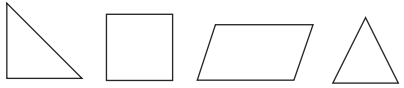

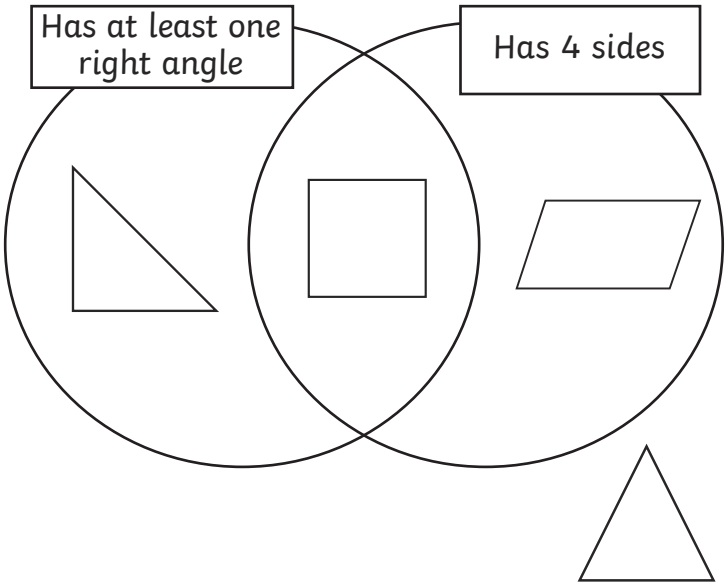

Draw the shapes that belong within the venn diagram:

## Triangles

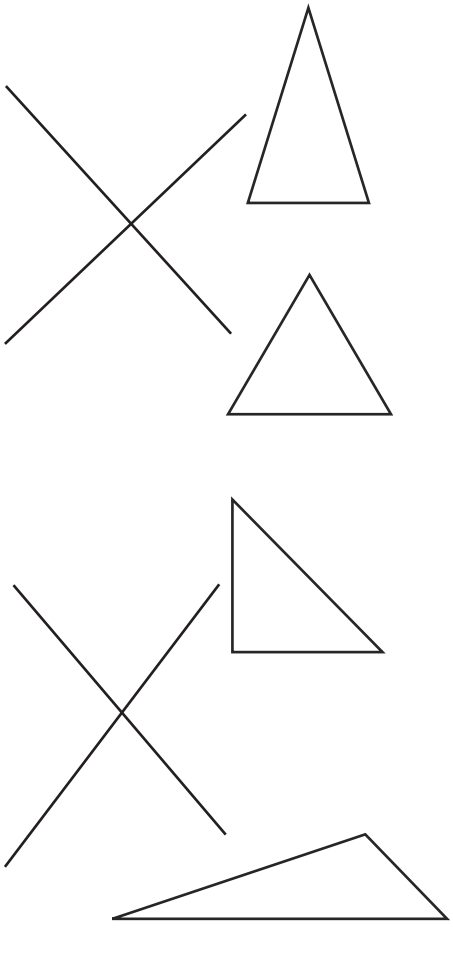

Draw a line to the triangle being described:

**b)** Equilateral (all sides and angles equal)

**c)** Isosceles (2 sides and angles equal)

**d)** Scalene (no sides and angles equal)

**e)** Right-angled triangle (one angle a right angle)

visit twinkl.com

## 3D Shapes

**3a)**

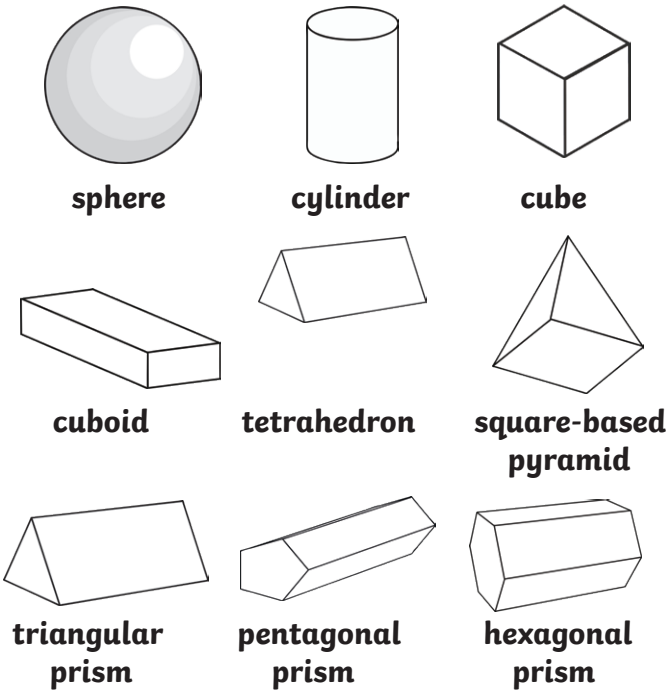

**Main shapes:** sphere, cylinder, cube, cuboid, tetrahedron, square-based pyramid, triangular prism, pentagonal prism, hexagonal prism. Identify each one:

Recognise, describe and build simple 3D shapes, including making nets.

**b)**

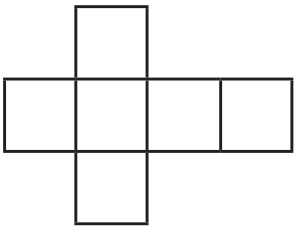

What shape is made from this net?

**Cube**

## Angles

**4a)**

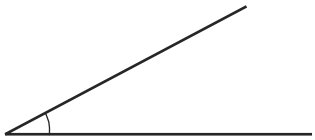

An angle measures a **turn**

**b)**

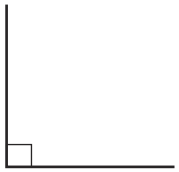

A **right** angle is the corner of a square.

**c)**

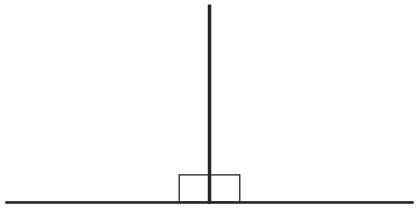

2 right angles make a **straight** line

**d)**

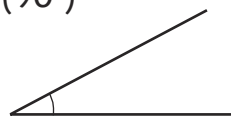

An **acute** angle is less than a right angle (90°)

**e)**

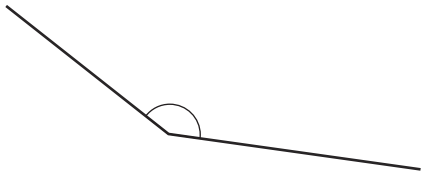

An **obtuse** angle is between a right angle and a straight line.

## Draw and Measure Angles

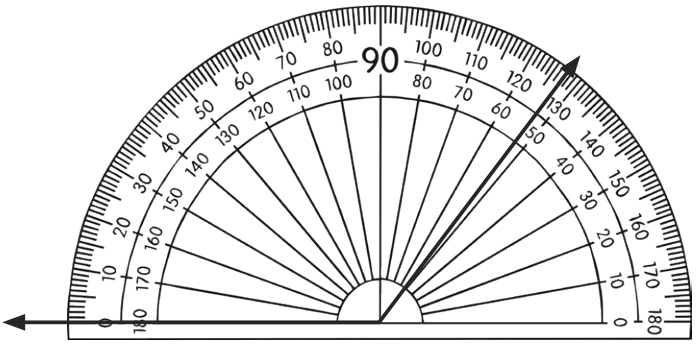

**5a)** The angle is: **127°**



visit twinkl.com

The angles at a point and whole turn total 360° (four right angles).

**b)**

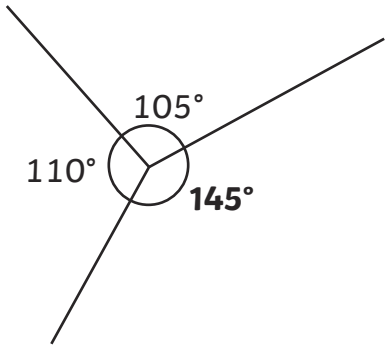

Fill in the missing numbers:

**c)**

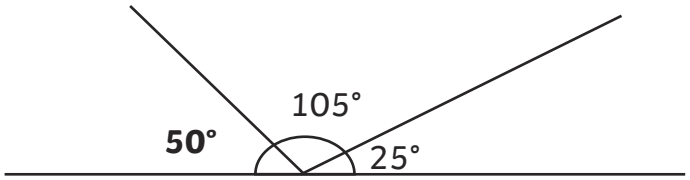

Angles at a point on a line total 180°.

**d)** One right angle = **90°**

**e)** Two right angles = **180°**

**f)** Three right angles = **270°**

**Angles in a triangle add up to 180°.**

**6a)**

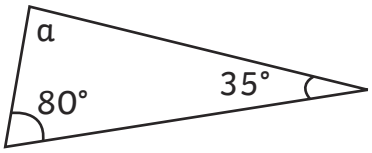

What is the size of angle a?

**65°**

**Angles in a quadrilateral add up to 360°.**

**b)**

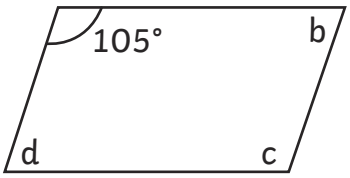

What is the size of angle b, c and d?

**b = 75°**

**c = 105°**

**d = 75°**

## Lines

**7)** Draw the following lines:

**a)** Horizontal



**b)** Vertical



**c)**

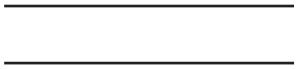

Parallel Lines

**d)**

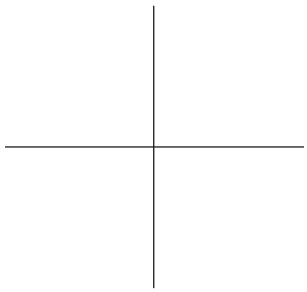

Perpendicular lines (at a right angle)

## Symmetry

**8)**

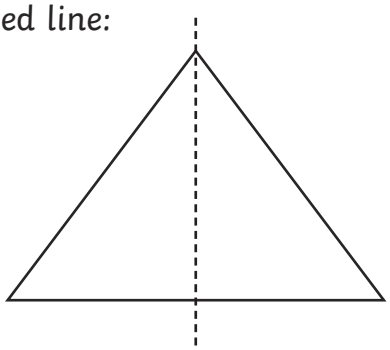

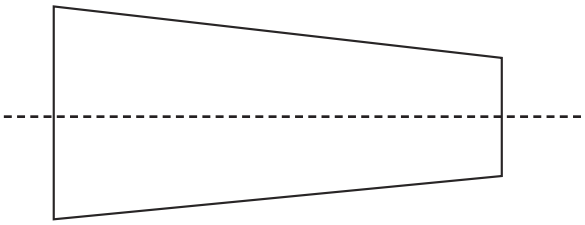

Identify the lines of symmetry with a dotted line:

visit twinkl.com

**9)** Complete two examples of a symmetrical figure:

**Answers will vary**

## Regular and Irregular Polygons

Regular polygons have equal sides and equal angles.

**10a)**

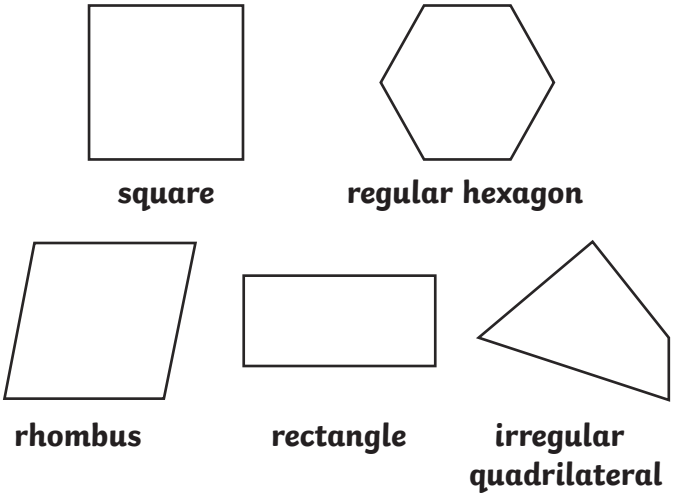

Identify the following:

**b)**

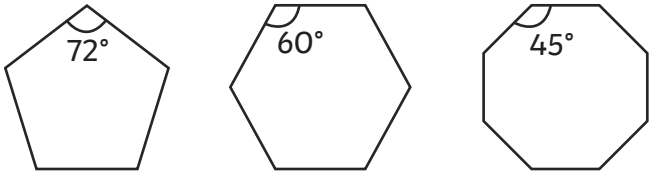

Explain why these shapes are regular polygons.

**These shapes are regular polygons because their angles and sides are all equal.**

## Circles

**11a)**

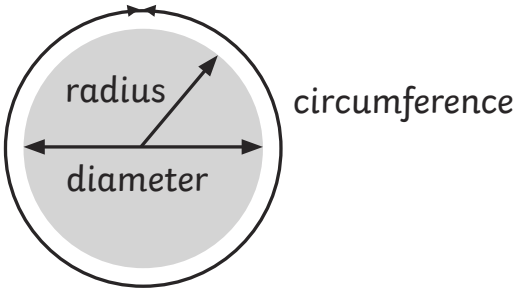

Identify the main parts of a circle:

b) The **circumference** is the distance around the perimeter of the circle.

c) The **radius** is the distance from the centre to the circumference.

d) The **diameter** is the distance from the circumference to the circumference on the other side through the centre of the circle.

e) The **diameter** is double the radius.

# Geometry – Position and Direction

## Coordinates

Coordinates in all four quadrants.

**1a)**

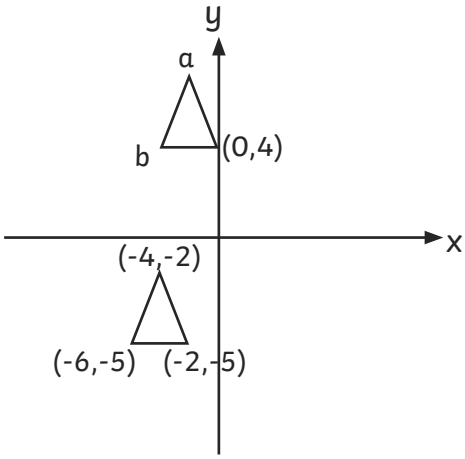

The coordinates are:

**A (4, 7),**

**B (-6, 2)**

**C (-3, -7)**

Some coordinates grids are drawn without squares.

**b)** Work out the coordinates of points a and b.

**c)** Compare the coordinates of the 2 triangles to find the answer.

**a = (-2, 7)**

**b = (-4, 4)**



visit twinkl.com

# Translation

Translate shapes on a coordinates grid.

**2)**

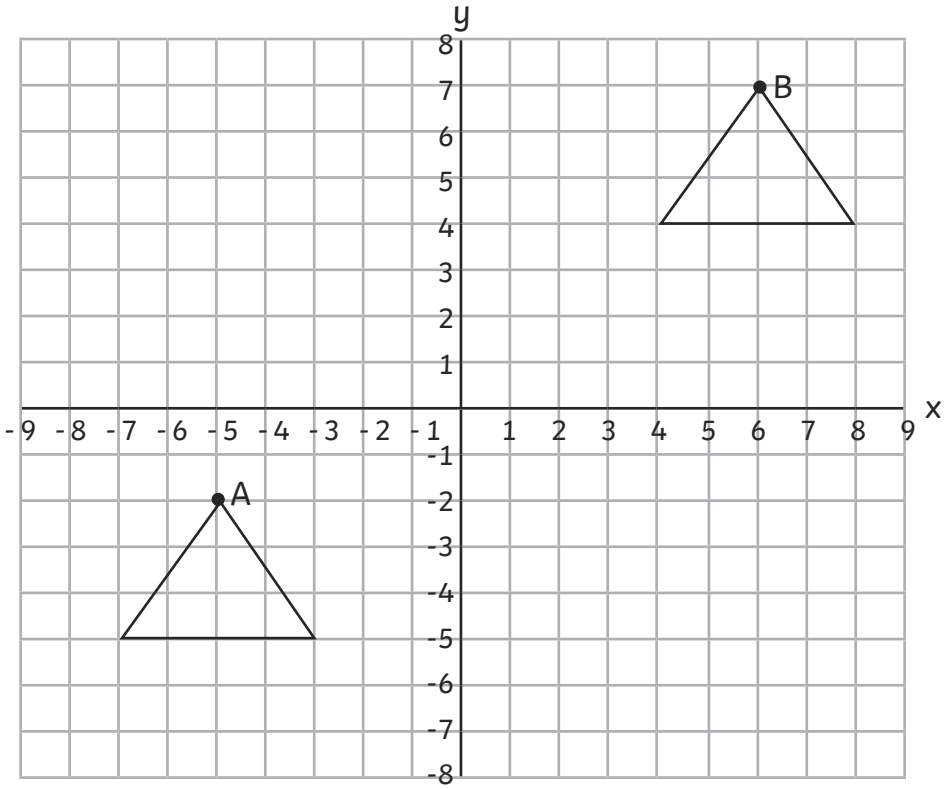

Translate this triangle so point A translates to point B.

Translations can also be on blank grids as in the coordinates section above.

# Reflection

Reflect shapes on a coordinates grid.

**3a)**

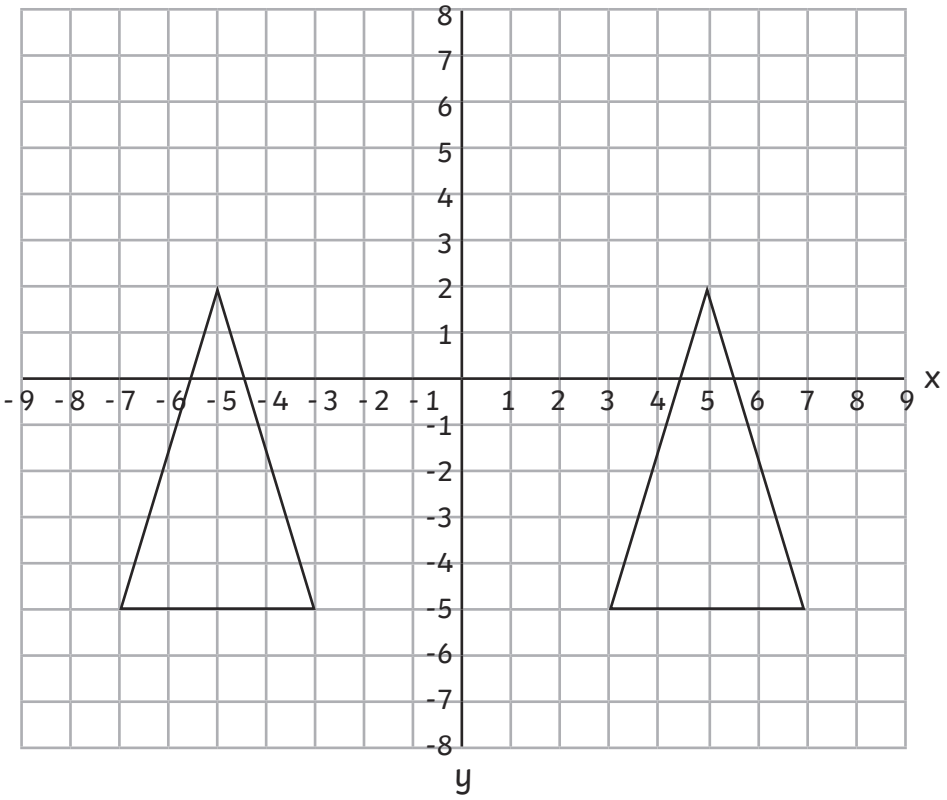

Reflect this triangle about the y-axis.

visit twinkl.com

# Statistics

## Pictograms

**1)** How many children were asked to vote for their favourite colour? **35**

## Bar Charts

**2a)** How many more children chose cheese and onion as their favourite crisps than ready salted? **10**

**b)** How many children are 1m or taller? **27**

## Tables

**3)** Which chocolate bar is the most popular?
**Tiger**

## Time Graphs

**4)** How many school meals were served during the week? **Accept answers between 122 and 127.**

## Line Graphs

**5a)** At which time of day was the shadow at its shortest? **12:00**

**b)** How long was the shadow at 15:00? **55 (accept 2cm either side)**

## Timetables

**6)** Which train takes the least time to get from London to Hull? **B**

## Pie Charts

**7)** Estimate how many children travelled by bus.
**25% of the children travelled by bus and bicycle, which is 5 children. Estimate that bicycle represents 1 child and bus represents 4.**

## Mean

**8a)** The mean of a set of data is equivalent to sharing the data out **equally.**

**b)** If 4 test scores are 3, 5, 6, 8, the mean is found by adding the data
(3 + 5 + 6 + 8 = **24**)
and then sharing between the 4 scores by dividing by 4 (**24** ÷ 4 = **6**).
Mean = **6**

**c)** What is the mean of 15, 17, 20, 24, 24?
**20**



visit twinkl.com

# Important Vocabulary

Some vocabulary is also described within the booklet. Fill in the missing information:

| **Vocabulary** | **Meaning** |
|---|---|
| 2D shapes | Flat shapes with no thickness. In theory a 2D shape cannot be picked up, but in practice shapes made of paper are counted as 2D.<br>(A list of shapes is included in the section on shape.) |
| 3D shapes | A shape with 3 dimensions that can be picked up.<br>(A list of shapes is included in the section on shape.) |
| Algebra | **Letters or symbols used in the place of numbers.** |
| Analogue | **A clock face with hands.** |
| Area | The amount of space taken up by a shape. |
| **Calculation** | The working out of an answer using addition, subtraction, multiplication or division. |
| Capacity | **How much a container holds.** |
| Commutativity | The answer is the same no matter which way the calculation is completed: e.g. 2 + 4 = 4 + 2 or 2 × 4 = 4 × 2. |
| **Composite Number** | A number that has more than 2 factors.<br>(1 is not a composite number because it only has 1 factor.) |
| Cube number | The result of multiplying a whole number by itself twice: e.g. 2 × 2 × 2 = 8 |
| Denominator | **The bottom part of a fraction.** |
| **Digit** | A single symbol used to make a numeral: 7<br>(All numbers are made from the ten digits 0, 1, 2, 3, 4, 5, 6, 7, 8, 9, 0.) |
| Digital | A clock using digits to tell the time. |
| Discrete | **A whole number of a set of objects.** |
| **Equation** | A statement where the value of each mathematical expression is equal: e.g. 3 + 4 = 7 |
| Equivalent fraction | A fraction which has the same value but is divided into a different number of parts: e.g. $\frac{1}{2} = \frac{2}{4}$ |
| Factor | A factor of a number is a number into which the number can be divided with no remainders: e.g. the factors of 8 are 1, 2, 4, and 8. |
| **Factor pairs** | Factor pairs are 2 factors that are multiplied together to make the number: e.g. the factor pairs of 8 are 1 and 8, 2 and 4. |
| Fraction | A number expressed as the number of parts into which the whole has been divided: e.g $\frac{3}{4}$ represents 3 parts out of 4. |



visit twinkl.com

| | |
|---|---|
| **Improper fraction** | A fraction where the numerator is larger than the denominator: e.g $\frac{9}{2}$ |
| **Integer** | A whole number with no parts: e.g. 5, 18, 109.<br>A whole number with no fraction or decimal part: e.g. 6 or 57. |
| Inverse | An inverse operation is the opposite or reverse of an operation: e.g. the inverse of 6 – 4 = 2 is 2 + 4 = 6 or the inverse of 6 ÷ 3 = 2 is 2 × 3 = 6. |
| **Mass** | Often known as weight – how much matter is in an object. |
| Mixed number | A whole number and a proper fraction: e.g. $4\frac{1}{2}$ |
| Numeral | A symbol, symbols, word or words that stand for a number: 37 or thirty-seven. |
| Numerator | The top part of a fraction. |
| Perimeter | **The measurement around an object.** |
| Place value | The value of each digit in any number: In 27 the 2 represents 2 tens. |
| **Polygon** | A 2D shape with any number of sides. |
| Prime factor | A factor which is a prime number: e.g. 3 is a prime factor of 12. |
| Prime Number | **A number that only has 2 factors: 1 and itself. (1 is not a prime number because it only has 1 factor.)** |
| Proper fraction | A fraction where the numerator is smaller than the denominator: e.g $\frac{1}{2}$ |
| **Quadrant** | A quarter of the space represented by coordinates, bordered by the x and y axes. |
| Quadrilateral | Any four sided shape. |
| Rectilinear | A shape with all angles as right angles<br>(the right angle can be inside or outside the shape). 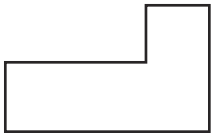 |
| Scale | The mathematical relationship between different measurements or number of objects. |
| Square number | The result of multiplying a whole number by itself: e.g. 2 × 2 = 4 |
| **The Distributive Law** | Multiplying 2 numbers by a number and adding, gives the same answer as multiplying the sum of the 2 numbers by the other number:<br>e.g. 4 × (3 + 2) = 4 × 3 + 4 × 2. |
| **Translation** | The movement of a shape without rotation or reflection. |
| Volume | **The amount of space taken up by an object.** |
| **Weight** | Mass is measured by how much something weighs, but this can change in different locations. |



visit twinkl.com