Describe turns

1

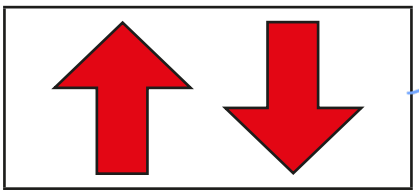

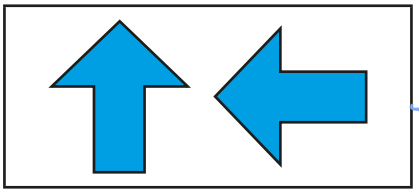

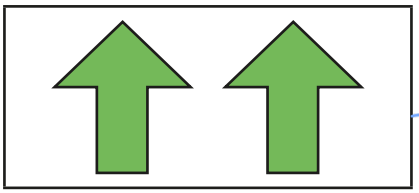

Match the shapes to the turns.

quarter turn

half turn

full turn

2 Draw what the shapes will look like after each turn.

a)

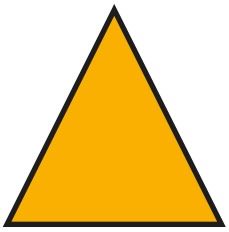

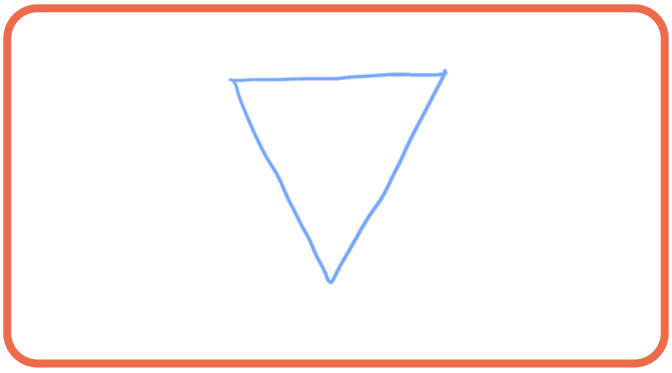

a half turn

b)

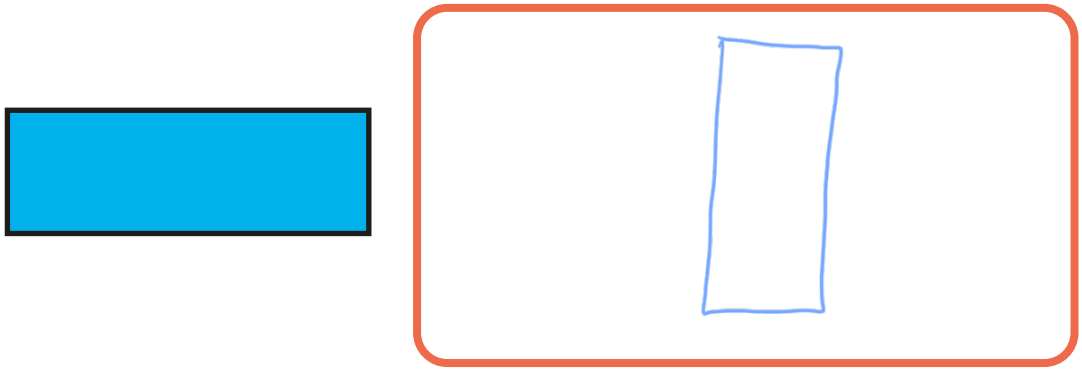

a quarter turn

c)

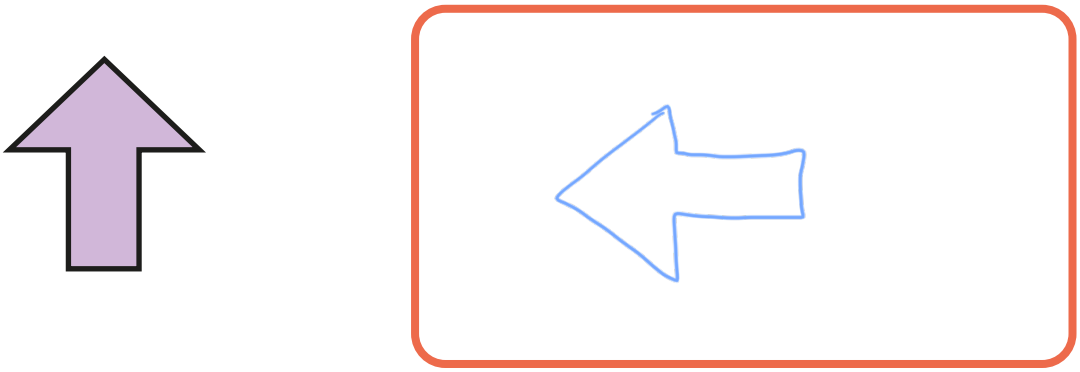

a three-quarter turn

3 Complete the sentences to describe the turns.

quarter | half | three-quarter | full

a)

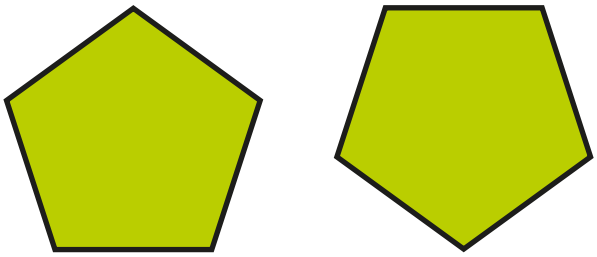

The pentagon has turned

a half turn

b)

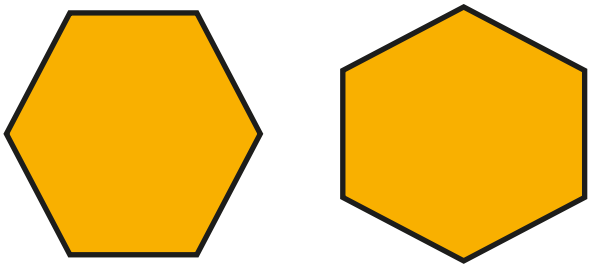

The hexagon has turned

a quarter turn

Is there more than one answer for each shape?

4

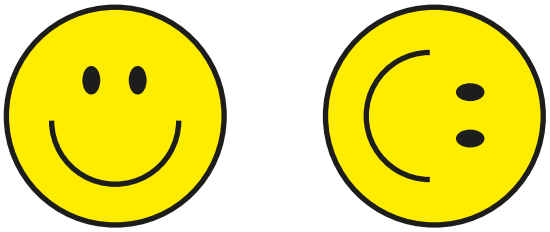

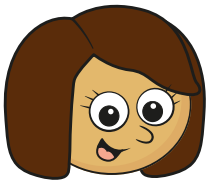

Kim and Mo are describing turns.

Kim

This is a quarter turn.

This is a three-quarter turn.

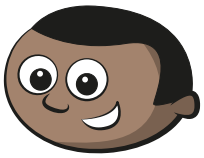

Mo

Who do you agree with? Both

Talk about it with a partner.

© White Rose Maths 2020