Dinosaur Addition

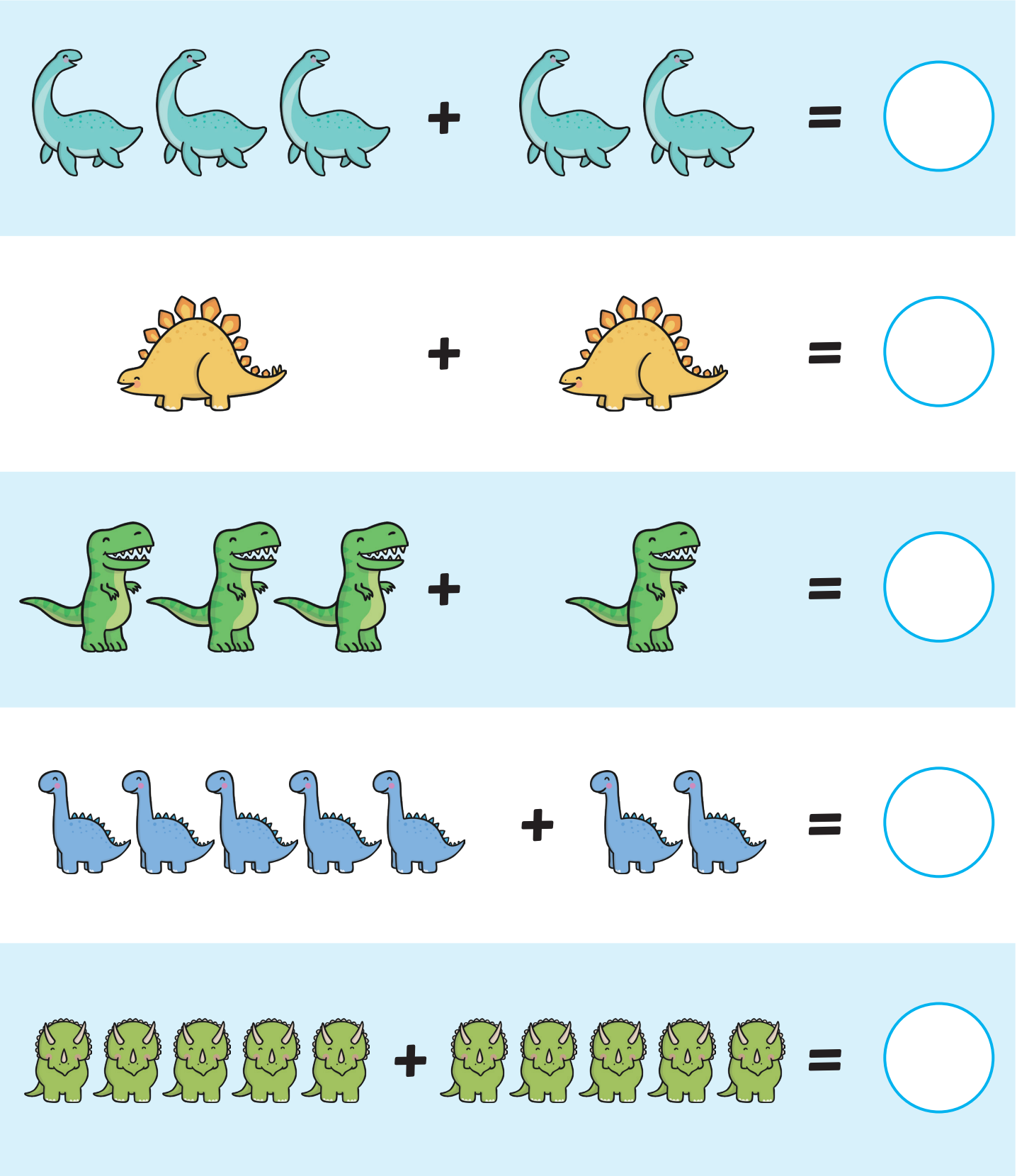

Write down the answers in the circles.

Dinosaur Addition

Write down the answers in the circles.

3 + 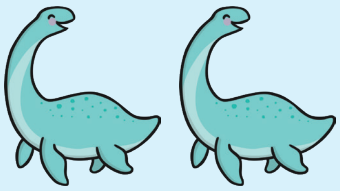 = ◯

1 + 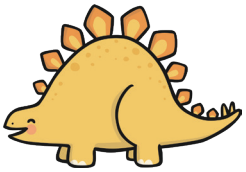 = ◯

3 + 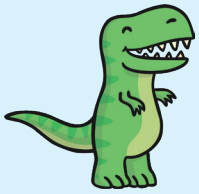 = ◯

5 + 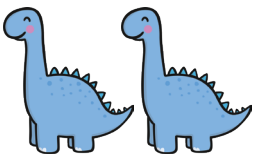 = ◯

5 + 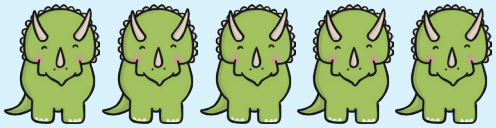 = ◯

Dinosaur Addition

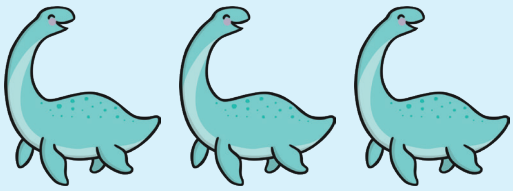

Write down the answers in the circles.

+ 2 = ◯

◯ + 2 + 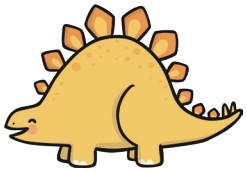 = 4

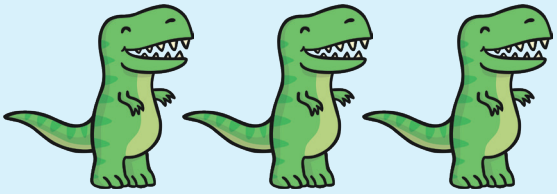

+ ◯ = 5

1 + 3 + 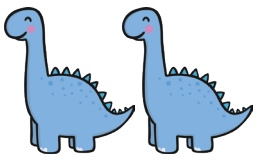 = ◯

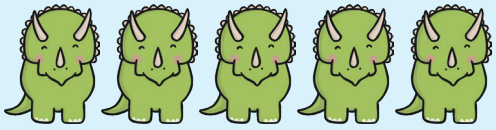

+ 5 = ◯