Sheet 12 - Multiply 2-digits by 2-digits

1 Complete the multiplications.

a) 6 × 6 = ☐

6 ×60= ☐

b) 12 × 8 = ☐

12 ×80= ☐

c) 32 × 3 = ☐

32 ×30= ☐

d) 7 × 9 = ☐

7 ×90= ☐

e) 21 × 4 = ☐

21 ×40= ☐

f) 48 × 3 = ☐

48 ×30= ☐

How did you work out your answers?

2 Fill in the missing numbers.

a)

			4	3	
	×		1	3	
		1	2	9	
		4	3	0	

(43 × 3)

(43 × 10)

c)

	×				
		1	0	5	
		4	2	0	

(21 × 5)

(21 × 20)

b)

			2	1	
	×		1	6	
		1 1	2	6	
		2	1	0	

(☐ × ☐)

(☐ × ☐)

3 Mo is calculating 34 × 23

Here is his working.

		3	4
×		2	3
	1	0	2
	1	6	8
	1	7	0

What mistake has Mo made?

What is the correct answer?

You may use the blank grid for your workings.

© White Rose Maths 2019

4 Work out the multiplications.

a) 52 × 34 =

c) 46 × 64 =

b) 22 × 56 =

d) 47 × 63 =

5 A machine prints 92 labels every minute.

How many labels will it print in three-quarters of an hour?

6

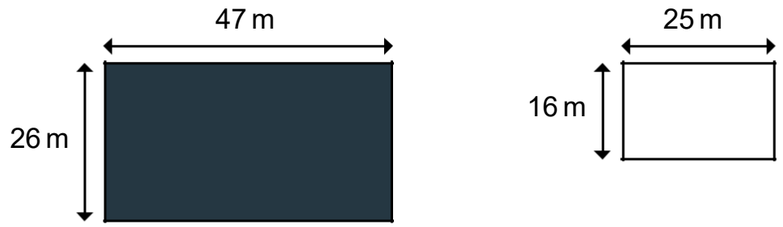

Here are two rectangles.

a)

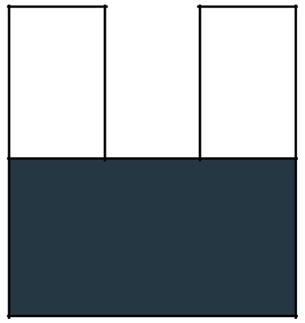

What is the area of this compound shape?

b)

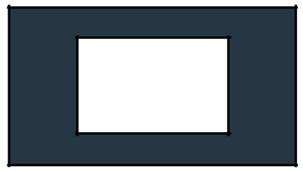

What is the area of the shaded part?

Compare methods and answers with a partner.
What is the same and what is different?

© White Rose Maths 2019