Multiply 4-digits by 2-digits – basic practice

1 Complete the calculations.

a)

			2	4	3	3	
	×				1	2	
			4	8	6	6	
	+	2	4	3	3	0	

(2,433 × ☐)

(2,433 × ☐)

b)

			2	4	3	3	
	×				1	7	
		1	7_3	0_2	3_2	1	
	+	2	4	3	3	0	

(2,433 × ☐)

(2,433 × ☐)

c)

			2	4	3	3	
	×				3	1	
			2	4	3	3	
	+	7_1	2	9	9	0	

(☐ × ☐)

(☐ × ☐)

2 Complete the multiplications.

a)

			1	3	4	5	
	×				2	5	

(☐ × ☐)

(☐ × ☐)

b)

			5	0	1	2	
	×				1	9	

(☐ × ☐)

(☐ × ☐)

c)

			2	7	0	8	
	×				3	4	

(☐ × ☐)

(☐ × ☐)

© White Rose Maths 2019

3 Work out the multiplications.

a) 4,511 × 23

b) 5,037 × 15

c) 74 × 1,156

d) 8,001 × 26

e) 9,261 × 11

f) 49 × 3,860

4 Find the product of 5,604 and 81

5 A shop buys football shirts for £39 each and sells them for £49 each.

a) The shop buys 2,700 football shirts.

How much does it cost?

b) The shop sells all the football shirts.

How much profit does it make?

Could you have worked it out a different way?

6 Calculate 9,999 × 99

Compare methods with a partner.

© White Rose Maths 2019