Multiplication

Draw spots in the circles, making equal groups to work out these multiplication calculations. The first one is an example:

5 x 3 = 15

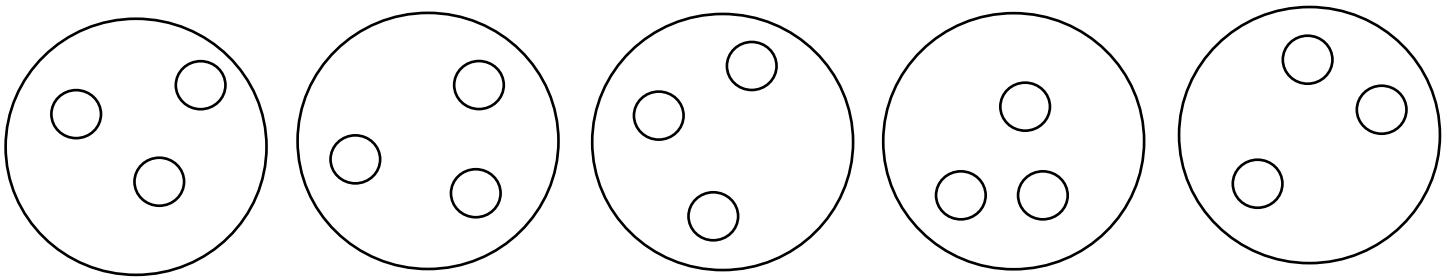

4 x 2 =

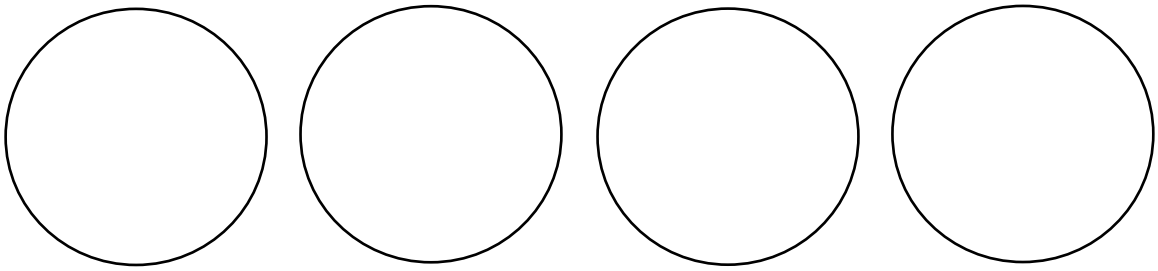

5 x 5 =

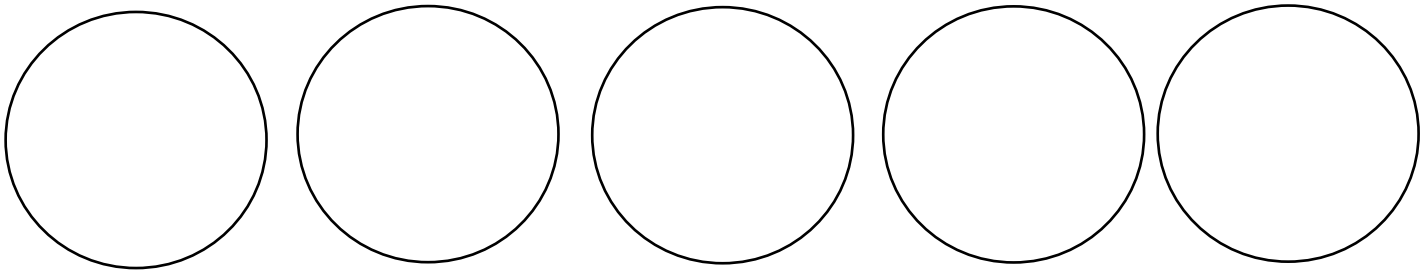

3 x 4 =

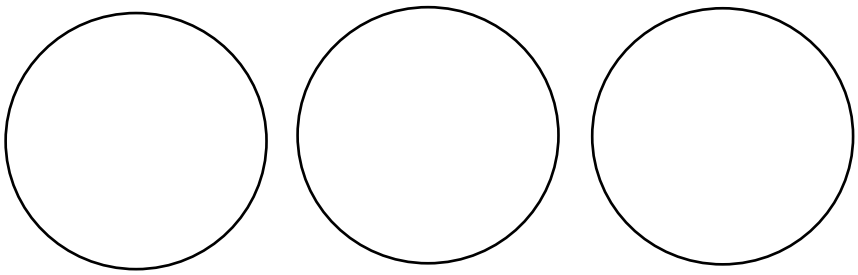

Now have a go at drawing your own circles and spots to work out these multiplication calculations:

2 x 2 =

3 x 3 =

2 x 4 =