Sheet 10: Ladybirds, Spiders, Butterflies.

Order groups of objects

1 Order the groups of objects from **smallest** to **greatest** by writing the amounts. Each jar or plate contains 10 objects.

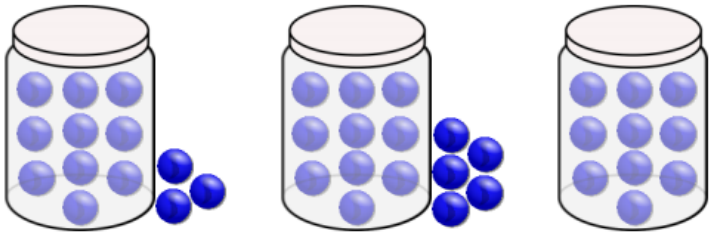

a

smallest ☐ ☐ ☐ greatest

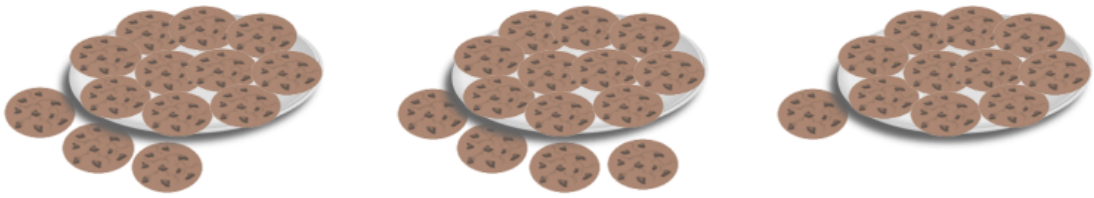

b

smallest ☐ ☐ ☐ greatest

2 Order the groups of objects from **greatest** to **smallest**. writing the amounts.

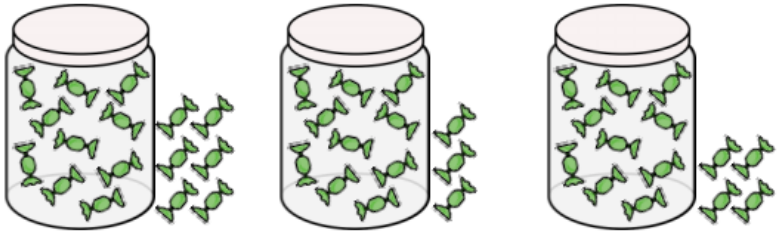

a

greatest ☐ ☐ ☐ smallest

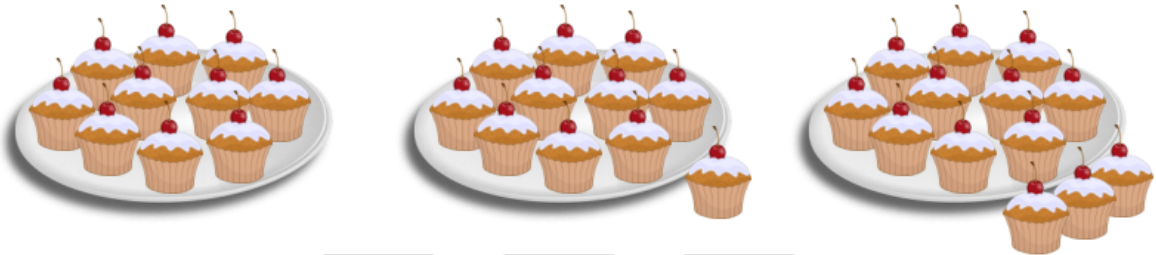

b

greatest ☐ ☐ ☐ smallest

Sheet 10: Ladybirds, Spiders, Butterflies.

Order groups of objects

1 Use equipment to build the numbers then order them using the instructions given.

a

12 5 11

smallest ☐ ☐ ☐ greatest

b

14 8 16

greatest ☐ ☐ ☐ smallest

2 Draw counters on the ten frames to make them true.

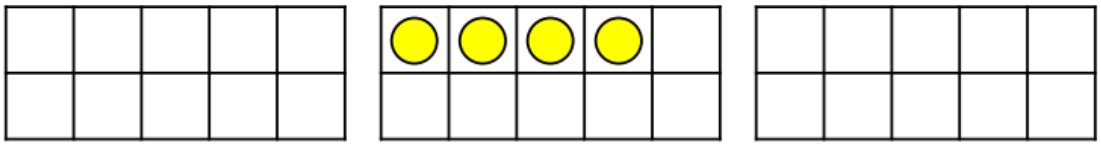

a

smallest greatest

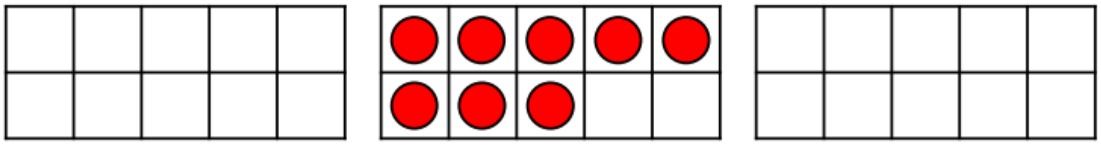

b

greatest smallest

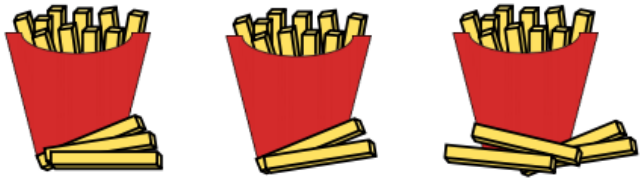

3 Dom has ordered from smallest to greatest.
Is Dom correct?

smallest greatest

Explain your answer.

_____

_____

_____

_____

Sheet 10: Ladybirds, Spiders, Butterflies.