Compare groups of objects ★☆☆

1 Tick (✓) the group with the **greatest** number of objects in each set.
Use cubes to help you.

a

A 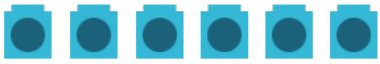

B 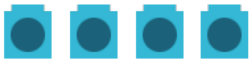

b

A 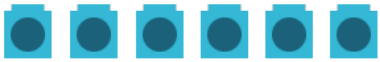

B 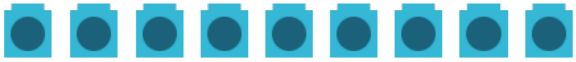

c

A 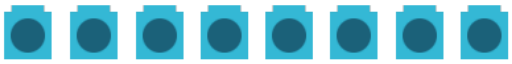

B 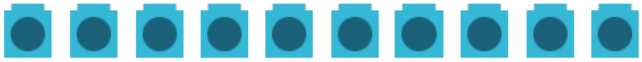

d

A 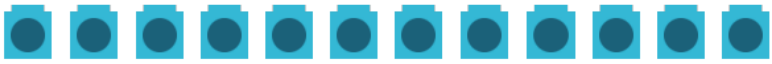

B 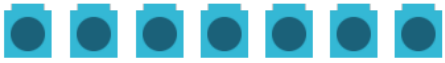

e

A 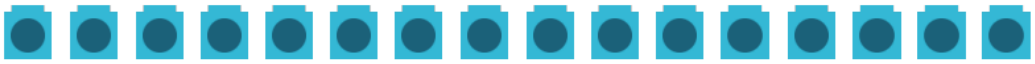

B 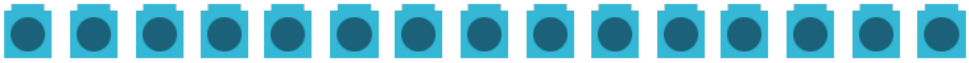

2 Tick (✓) the group with the **greatest** number of objects.
Cross (X) the group with the **fewest** number of objects.

A 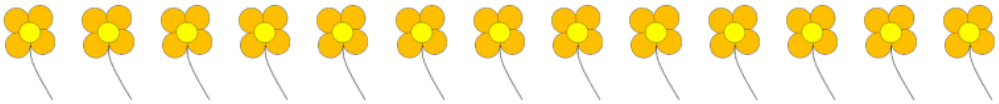

B 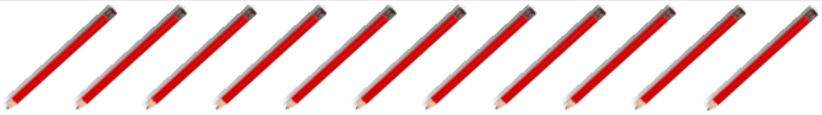

C 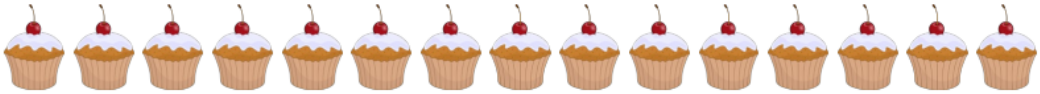

D 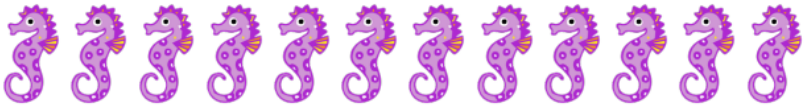