The 4 times-table

1 Complete the multiplication.

a)

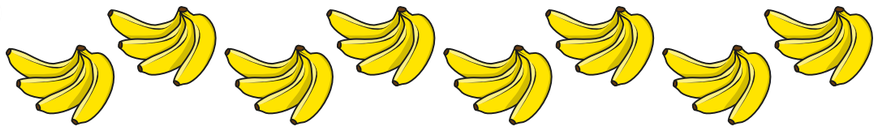

☐ × ☐ = ☐

b)

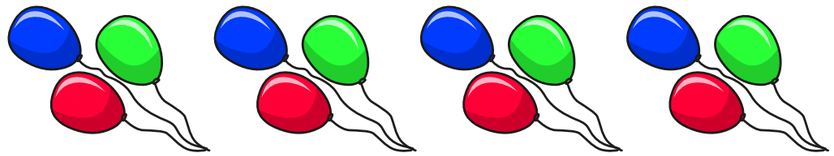

☐ × ☐ = ☐

2 Complete the number sentences.

a) 6 × 4 = ☐

b) 4 × 3 = ☐

c) ☐ = 7 × 4

d) 4 × ☐ = 48

e) 0 × 4 = ☐

f) 4 × 9 = ☐

g) 24 ÷ 4 = ☐

h) 8 ÷ 4 = ☐

i) 0 ÷ 4 = ☐

j) ☐ ÷ 11 = 4

k) ☐ ÷ 4 = 5

l) 1 × 4 = ☐

3

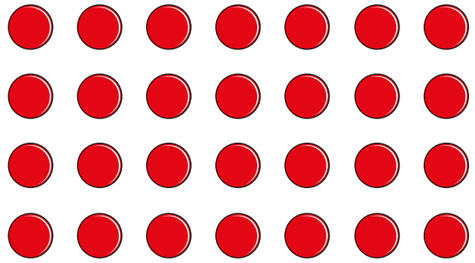

What multiplication and division statements does the array represent?

Complete the statements.

☐ × ☐ = ☐

☐ × ☐ = ☐

☐ ÷ ☐ = ☐

☐ ÷ ☐ = ☐

4 Complete the number sentences.

a) 2 × 4 = ☐

4 × 4 = ☐

8 × 4 = ☐

b) 8 = 4 × ☐

16 = 4 × ☐

32 = 4 × ☐

c) 3 × 4 = ☐

3 × 8 = ☐

3 × 12 = ☐

What patterns do you notice?

© White Rose Maths 2019

5 Write <, > or = to compare the statements.

a) 48 ÷ 12 ◯ 4

b) 36 ◯ 40 ÷ 4

c) 16 ÷ 4 ◯ 4 × 4

d) 4 ÷ 4 ◯ 4 × 4

e) 1 × 4 ◯ 4 × 1

f) 4 × 2 ◯ 32 ÷ 4

6

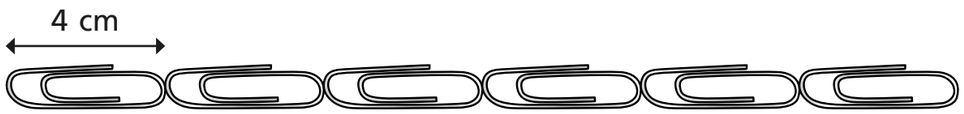

A paper clip is 4 cm long.

How long are 6 of these paper clips?

7

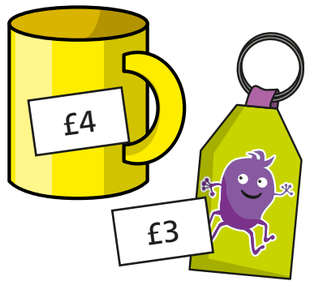

Dexter buys 10 mugs and 4 key rings.

How much money does he spend in total?

8 The pictogram shows the animals a group of children have as pets.

Complete the pictogram.

Animal	Pictogram	Number of animals
cat	● ● ● ●	
dog		28
bird	● ● ● ● ●	
mouse	●	

● = 4 animals

9

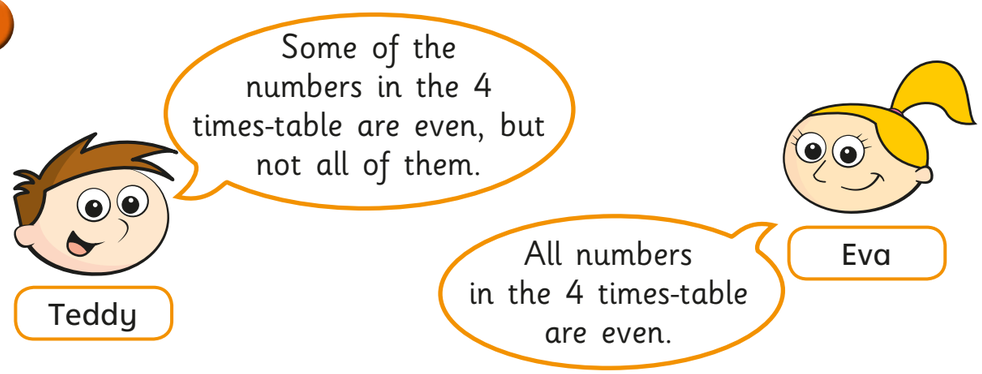

Who is correct? _____

How do you know? Talk about it with a partner.

© White Rose Maths 2019