Maths – Sheet 5 - Ladybirds, Spiders, Butterflies and Bees

Numbers from 11-20 ★☆☆

Complete the table.

Numeral	Representation
	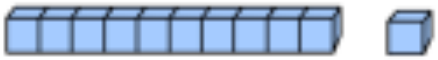
15	
	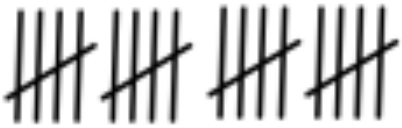
18	
	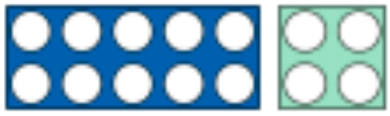
16	
	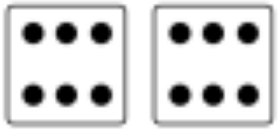
13	

Numbers from 11-20

1 Draw counters on the ten frames to show a number:

a More than 11, but less than 20.

b Less than 13, but more than 11.

c More than 14, but less than 20.

d Less than 16, but more than 11.

2

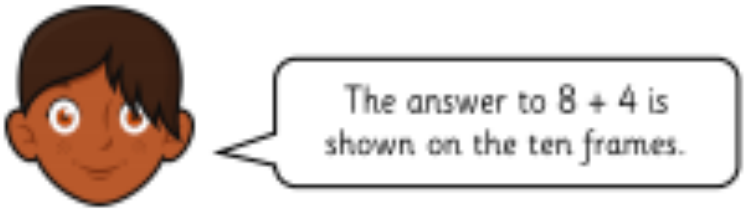

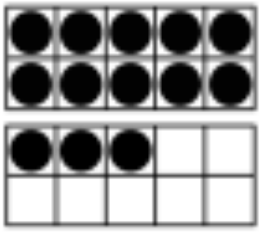

Is Gina correct?
Circle the correct answer. YES NO

3 Rob says that A represents a larger number than B.

A

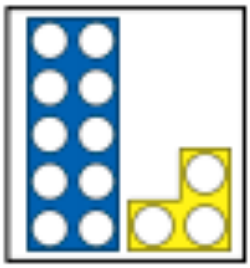

B

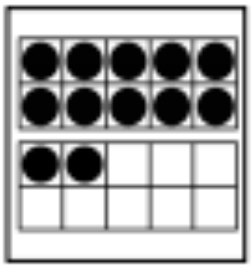

Is Rob correct?
Explain how you know.

Maths – Sheet 5 – Frog Group

Count objects

Cut out the numbers.
Count the objects and stick the number next to the matching picture.

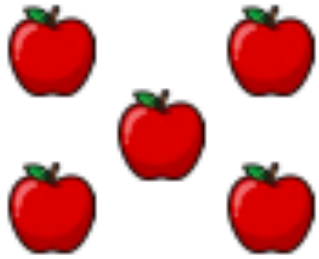		2
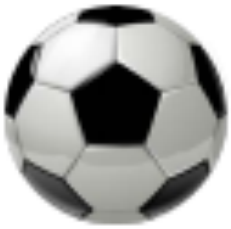		4
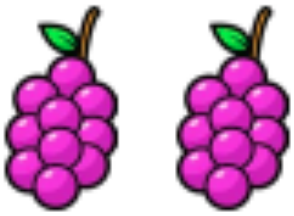		five
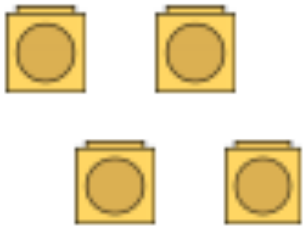		1
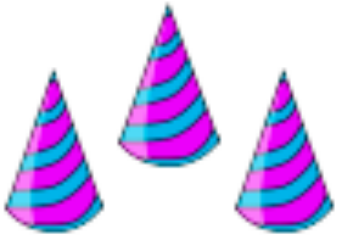		three

© Primary Stars Education

Count objects

Cut out the numbers.
Count the objects and stick the number next to the matching picture.

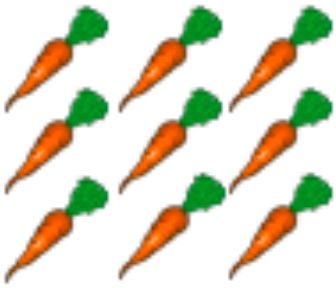		7
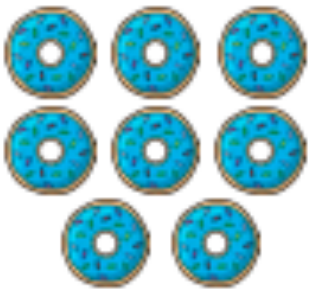		ten
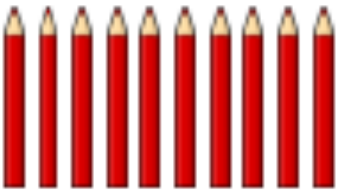		6
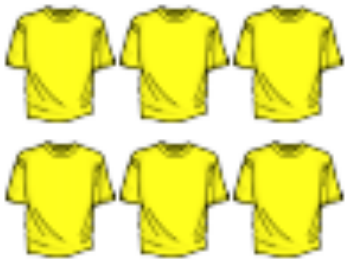		eight
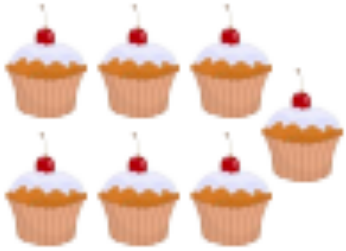		9

© Primary Stars Educati