Tuesday Fractions

Match the fraction to the diagram by drawing a line from the fraction to the diagram

$\frac{1}{10}$	$\frac{2}{10}$	$\frac{3}{10}$	$\frac{4}{10}$	$\frac{5}{10}$	$\frac{6}{10}$	$\frac{7}{10}$	$\frac{8}{10}$	$\frac{9}{10}$	$\frac{10}{10}$

1.
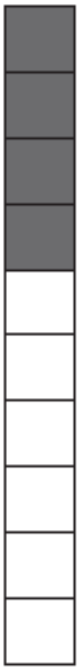

2.
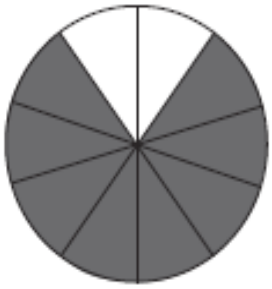

3.
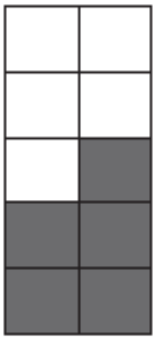

4.
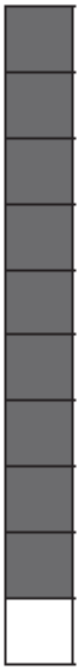

5.
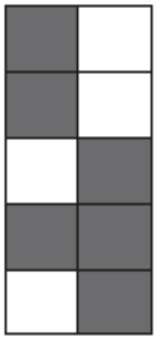

6.
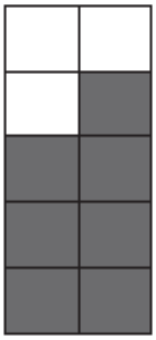

7.
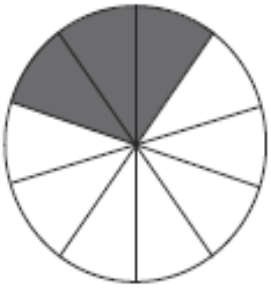

8.
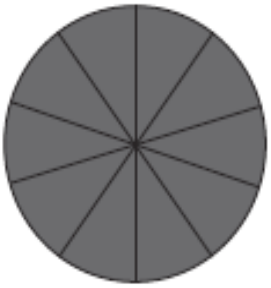

10.
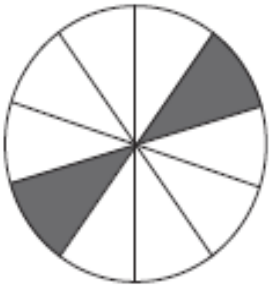

9.
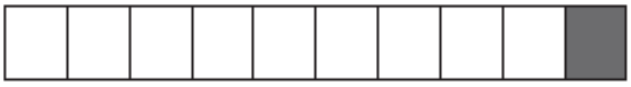

Colour in each shape to match one of the following fractions:

$\frac{1}{10}$	$\frac{2}{10}$	$\frac{3}{10}$	$\frac{4}{10}$	$\frac{5}{10}$	$\frac{6}{10}$	$\frac{7}{10}$	$\frac{8}{10}$	$\frac{9}{10}$	$\frac{10}{10}$

1.

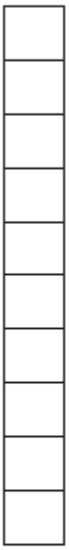

2.

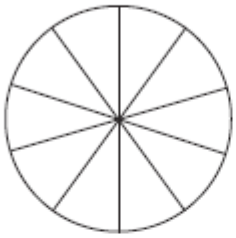

3.

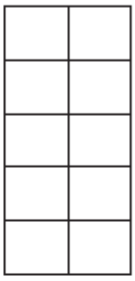

4.

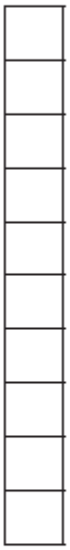

5.

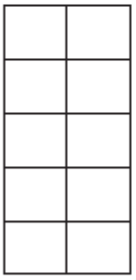

6.

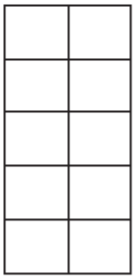

7.

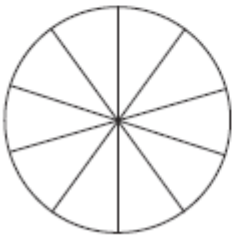

8.

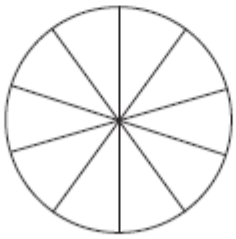

10.

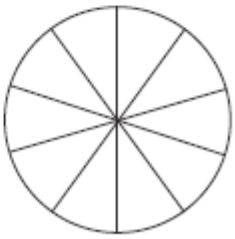

9.

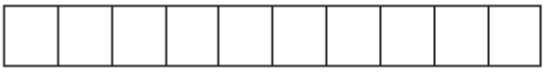