Colour the number of pennies for each pair of coins. Write the total at the side.

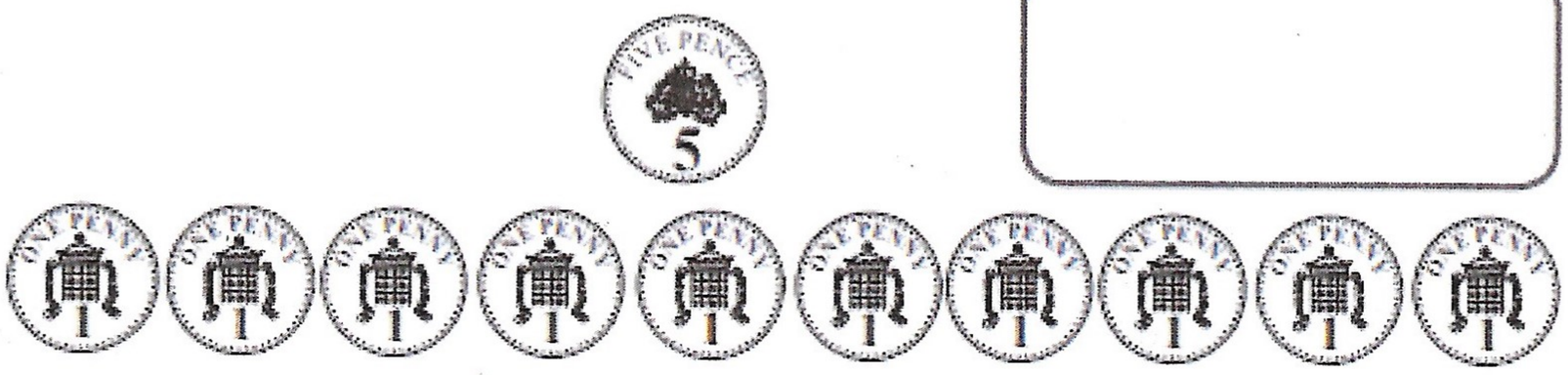

5

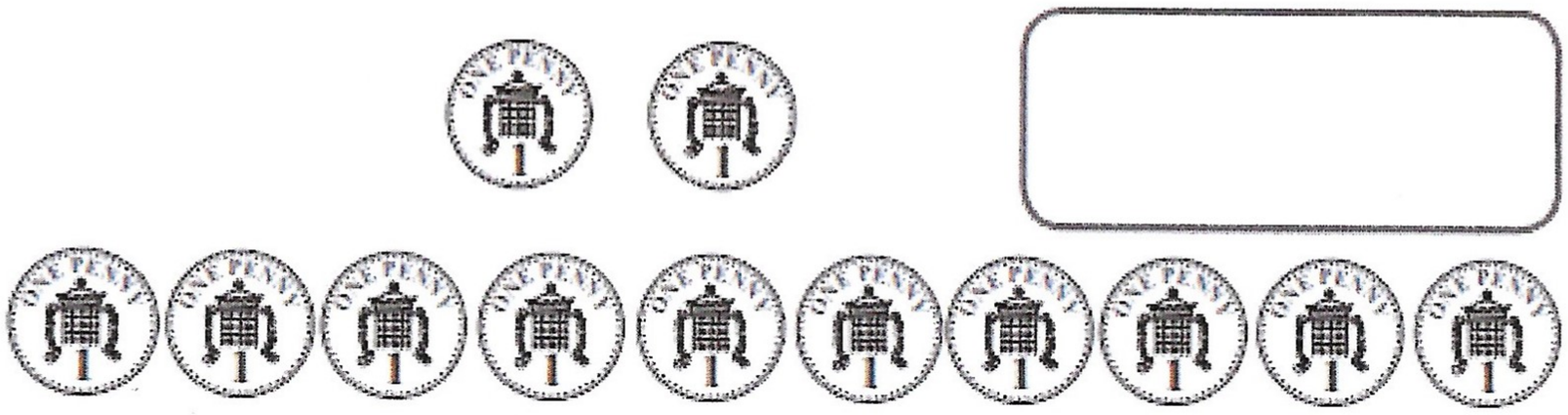

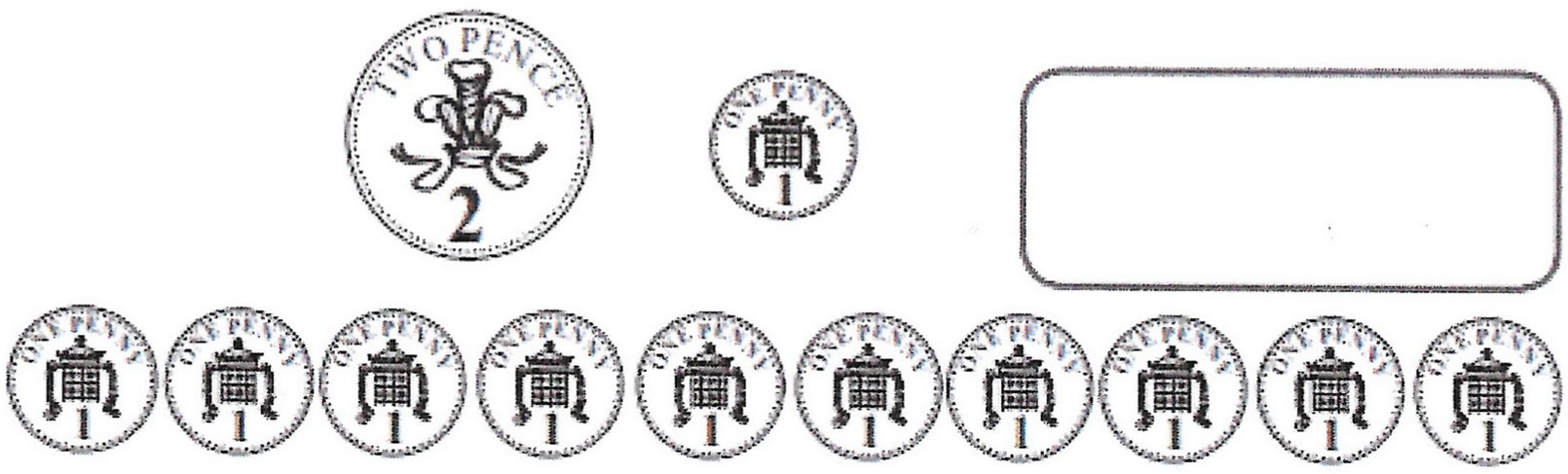

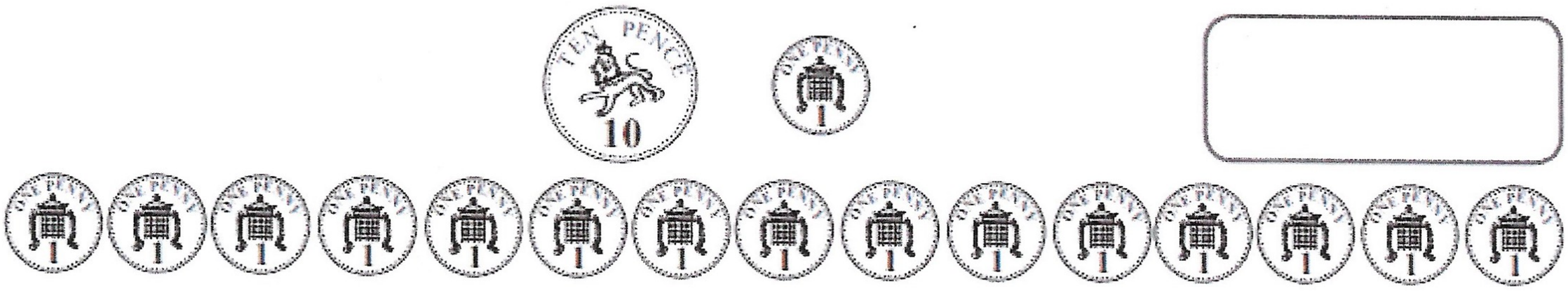

Match the coins to their values

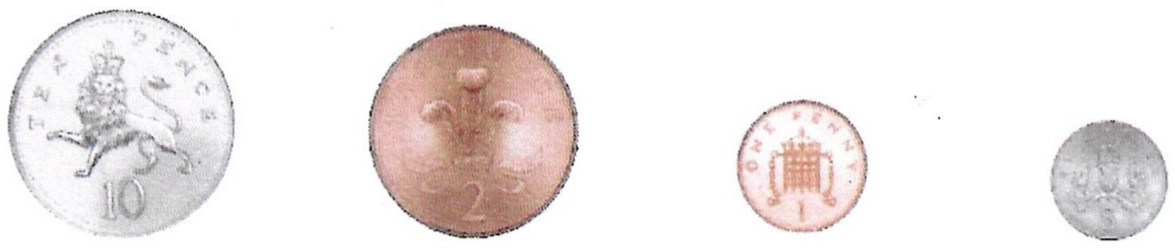

5p 1p 10p 2p

Draw the value of the coins using 1p's.
(The first one has been done for you)

2p	1p 1p
10p	
5p	
1p	
20p	

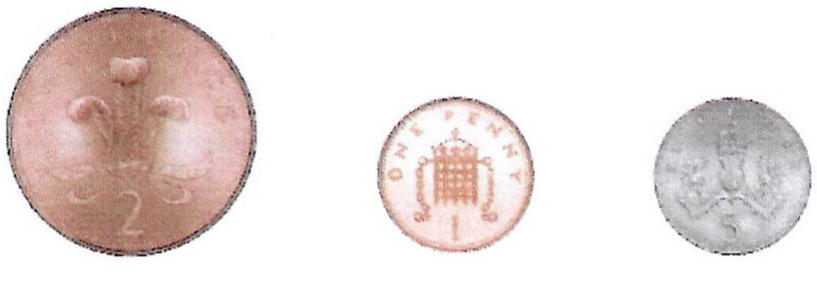

Which coin is worth the most?

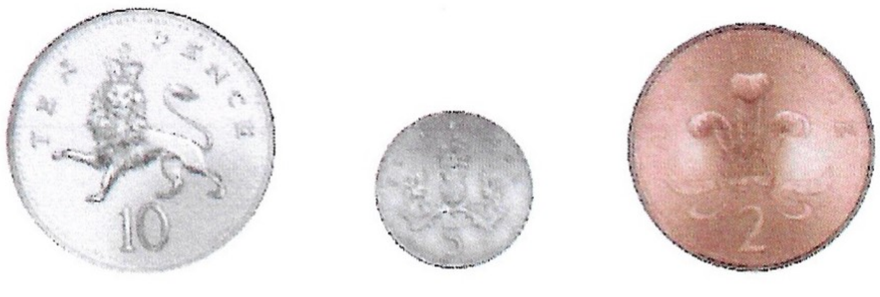

Which coin is worth the least?

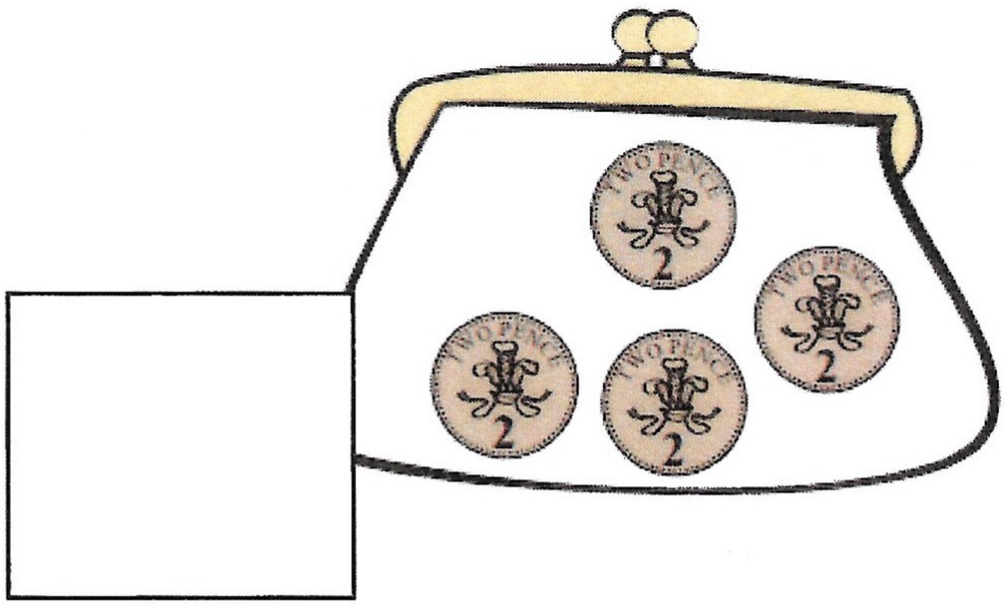

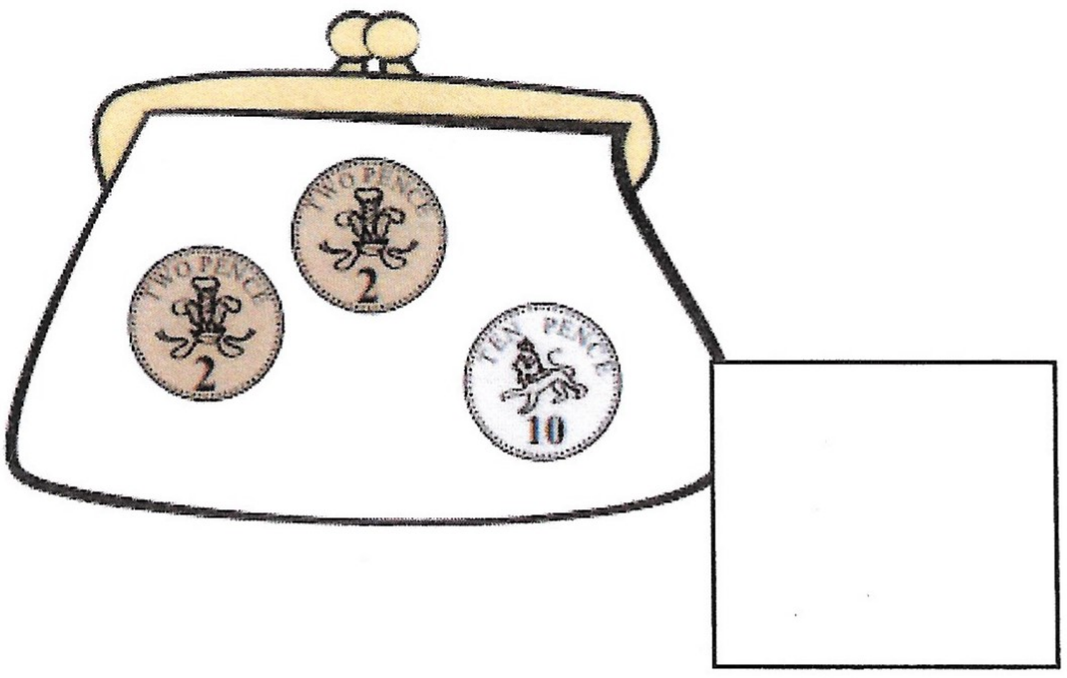

Can you count how much money is in each purse?