Measurement: Money

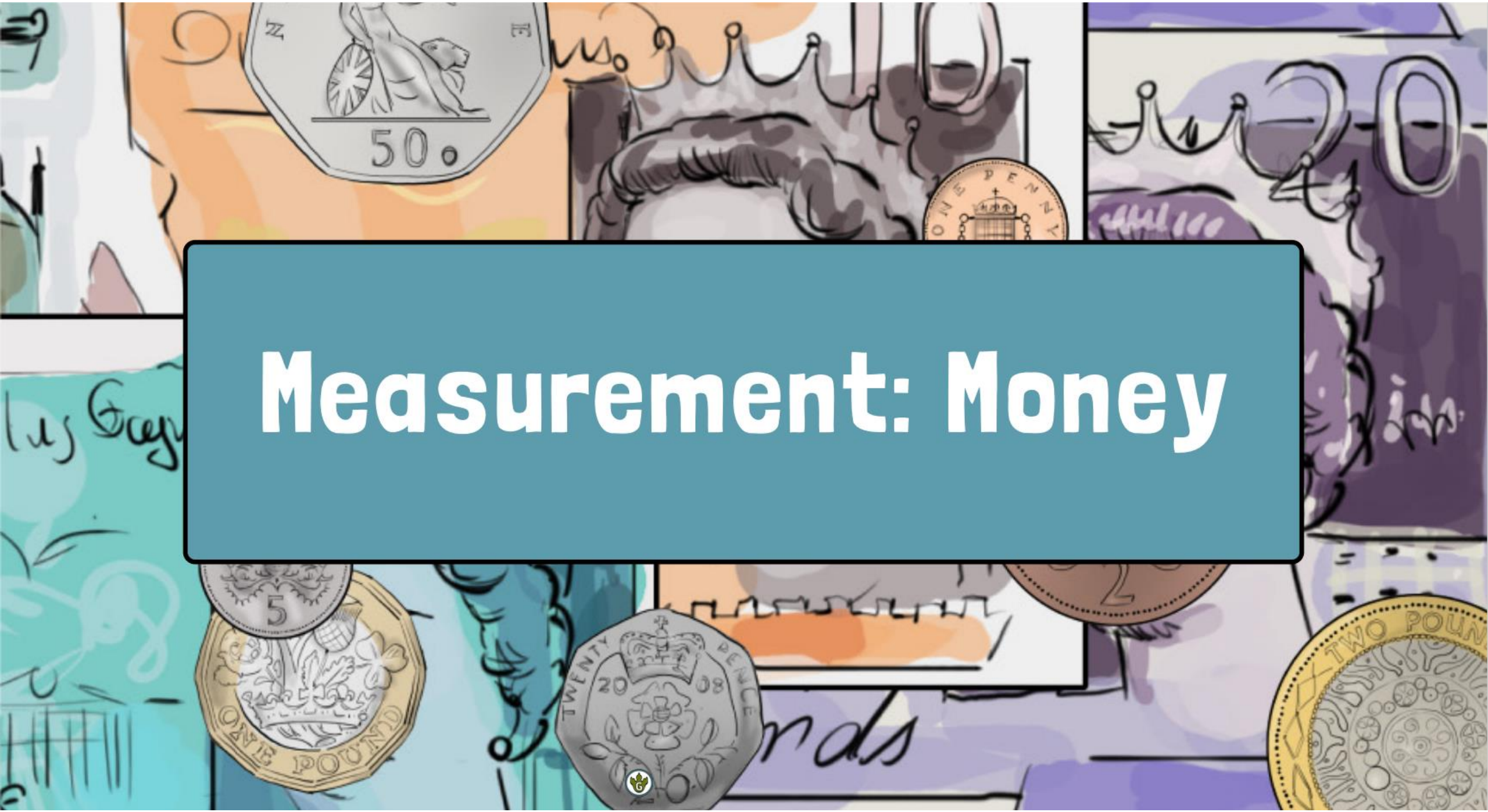

Monday

Recognising coins and their value

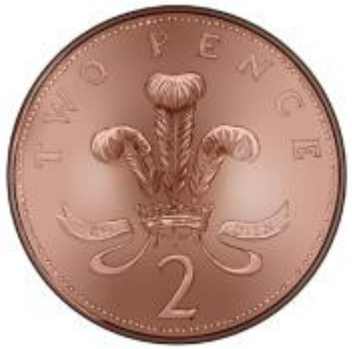

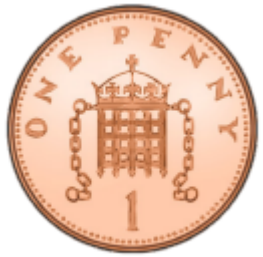

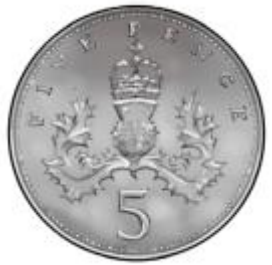

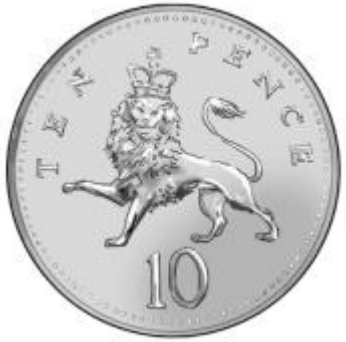

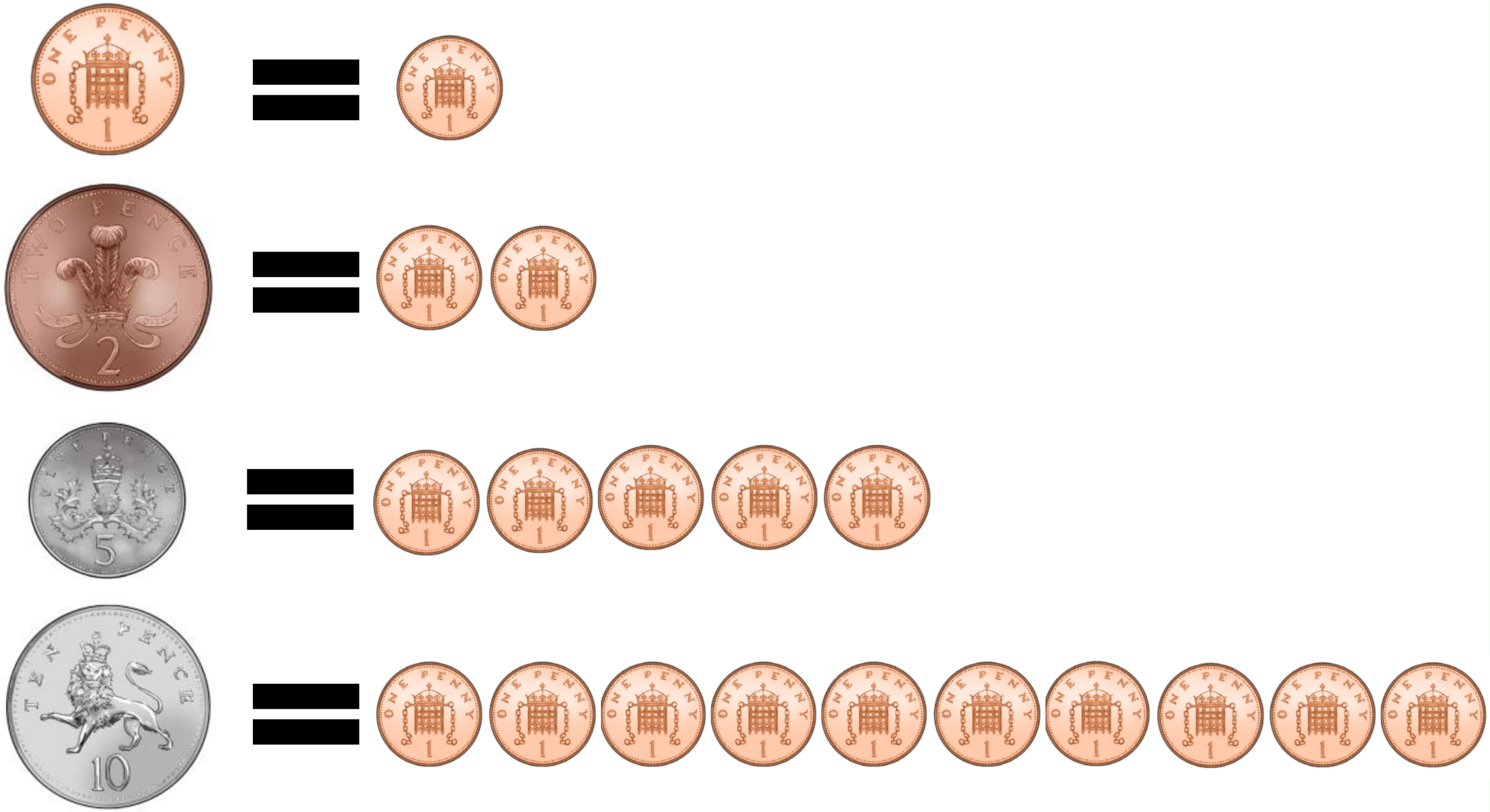

If someone gave you one of these coins, which would you want and why?

ONE PENNY
1
TWO PENCE
2
FIVE PENCE
5
TEN PENCE
10

Bronze coins

Silver coins

Gold coins

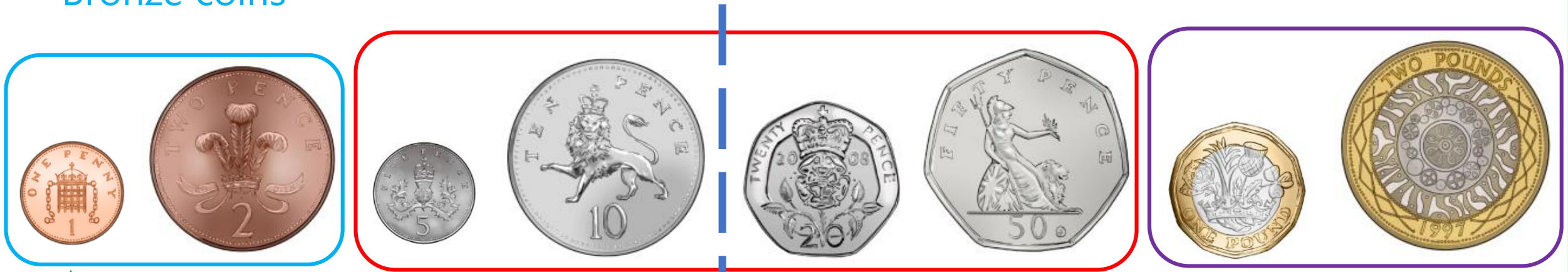

smallest

largest

1p 2p 5p 10p 20p 50p £1 £2

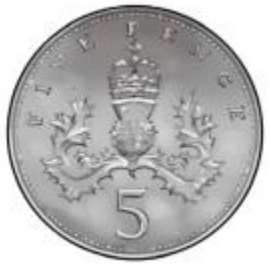

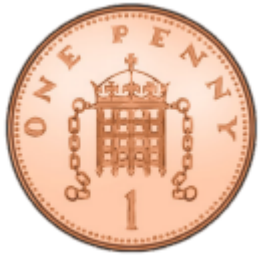

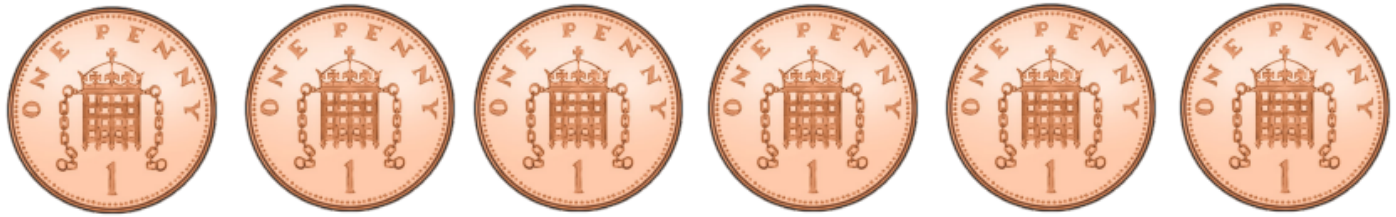

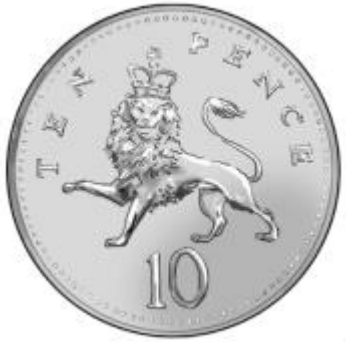

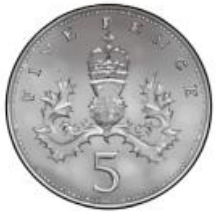

How much money do I have?

How much could I swap it for?

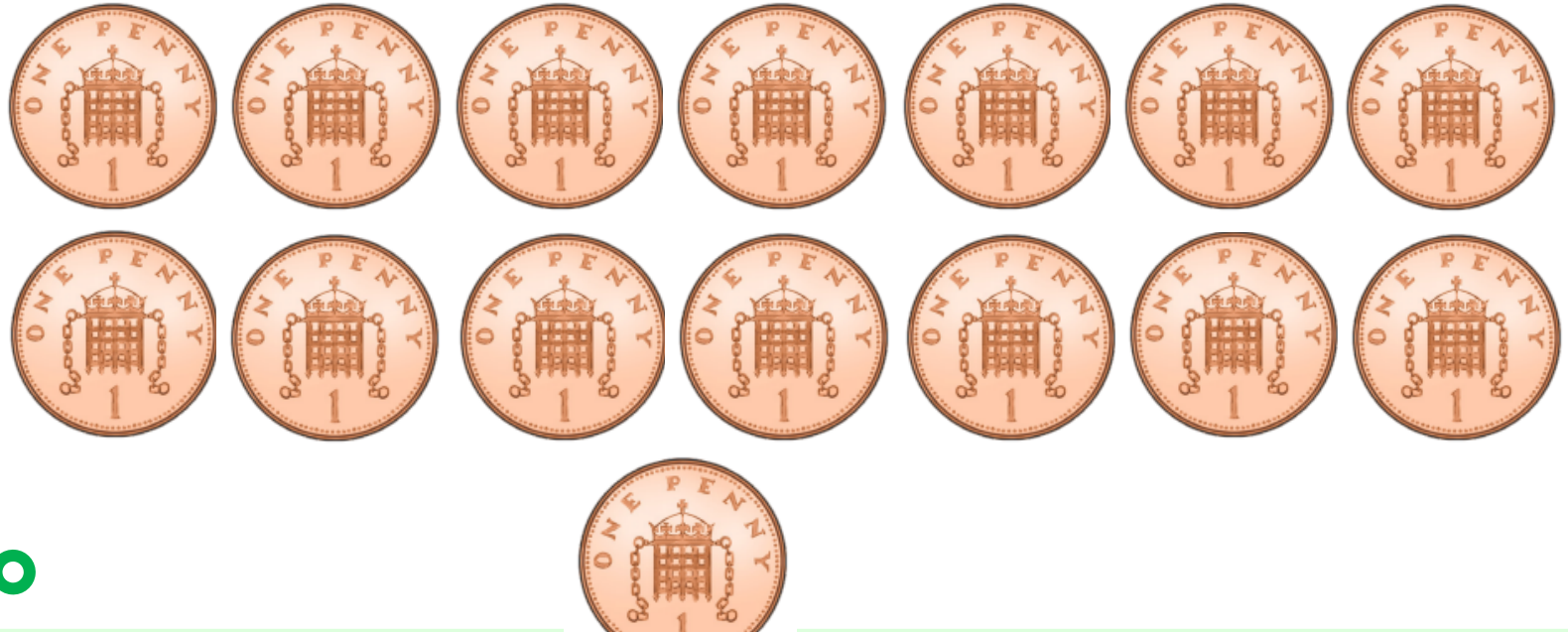

How much money do I have?

How much could I swap it for?

Tuesday

Recognising coins and their value

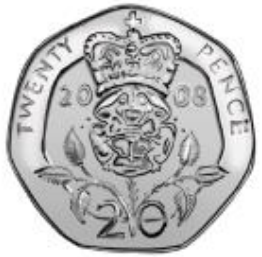

=

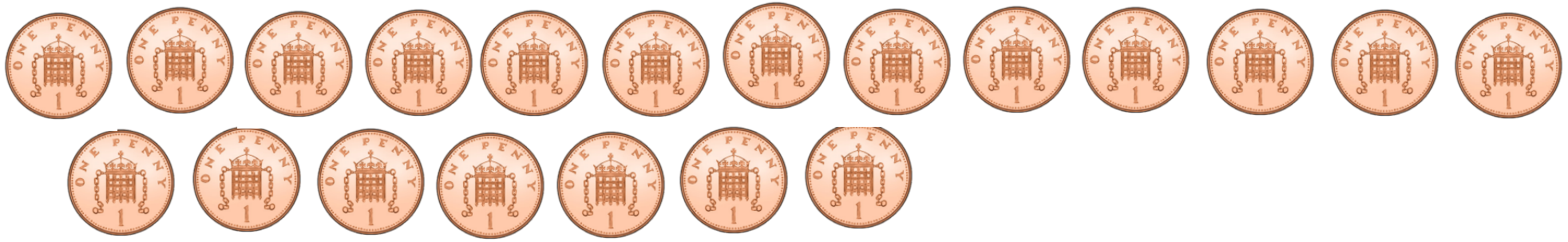

20p

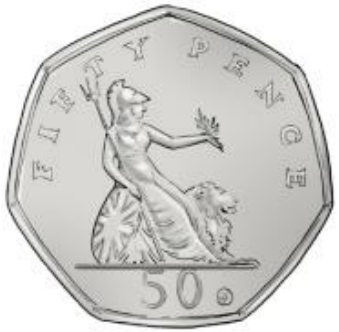

=

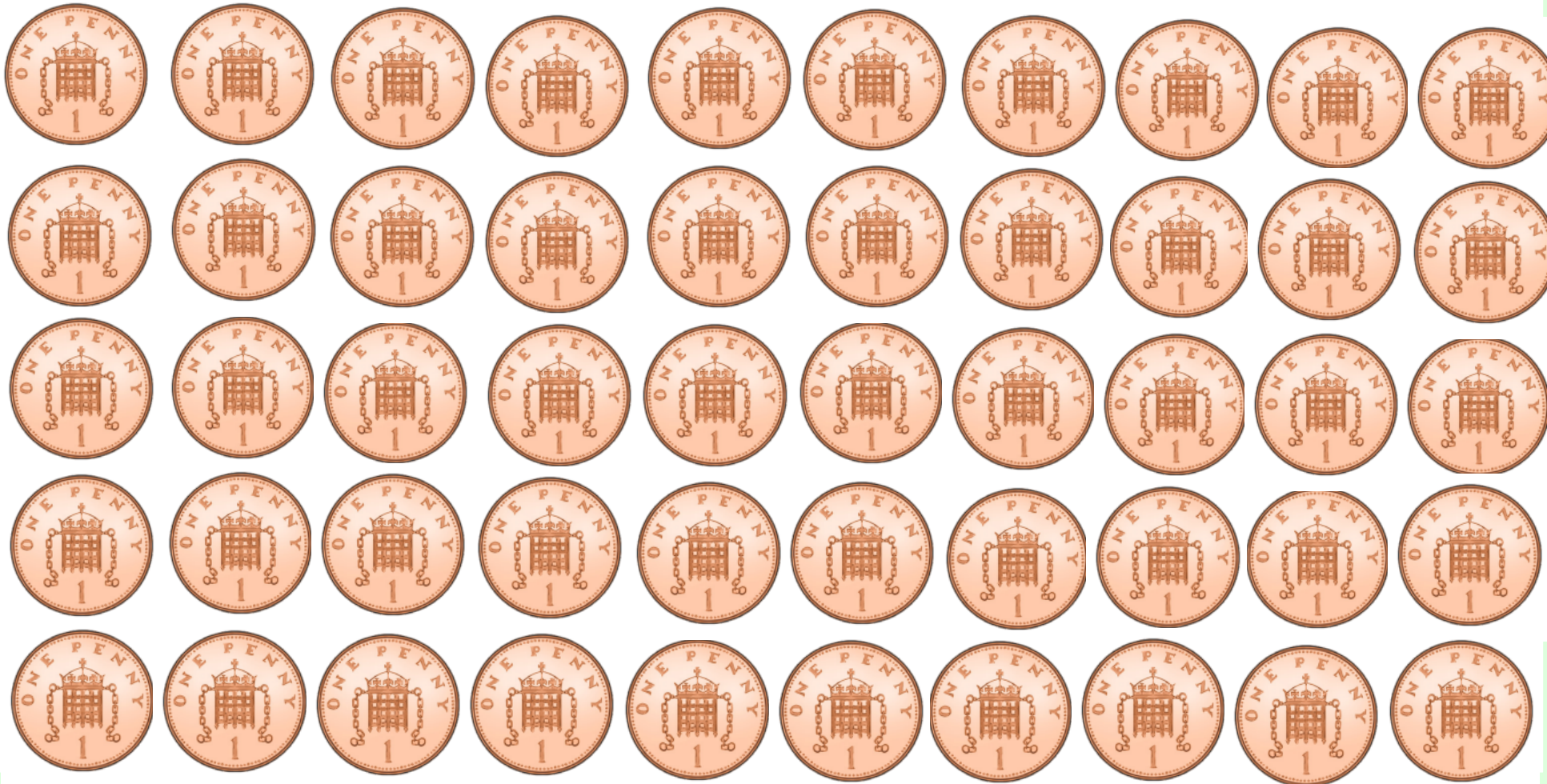

50p

=

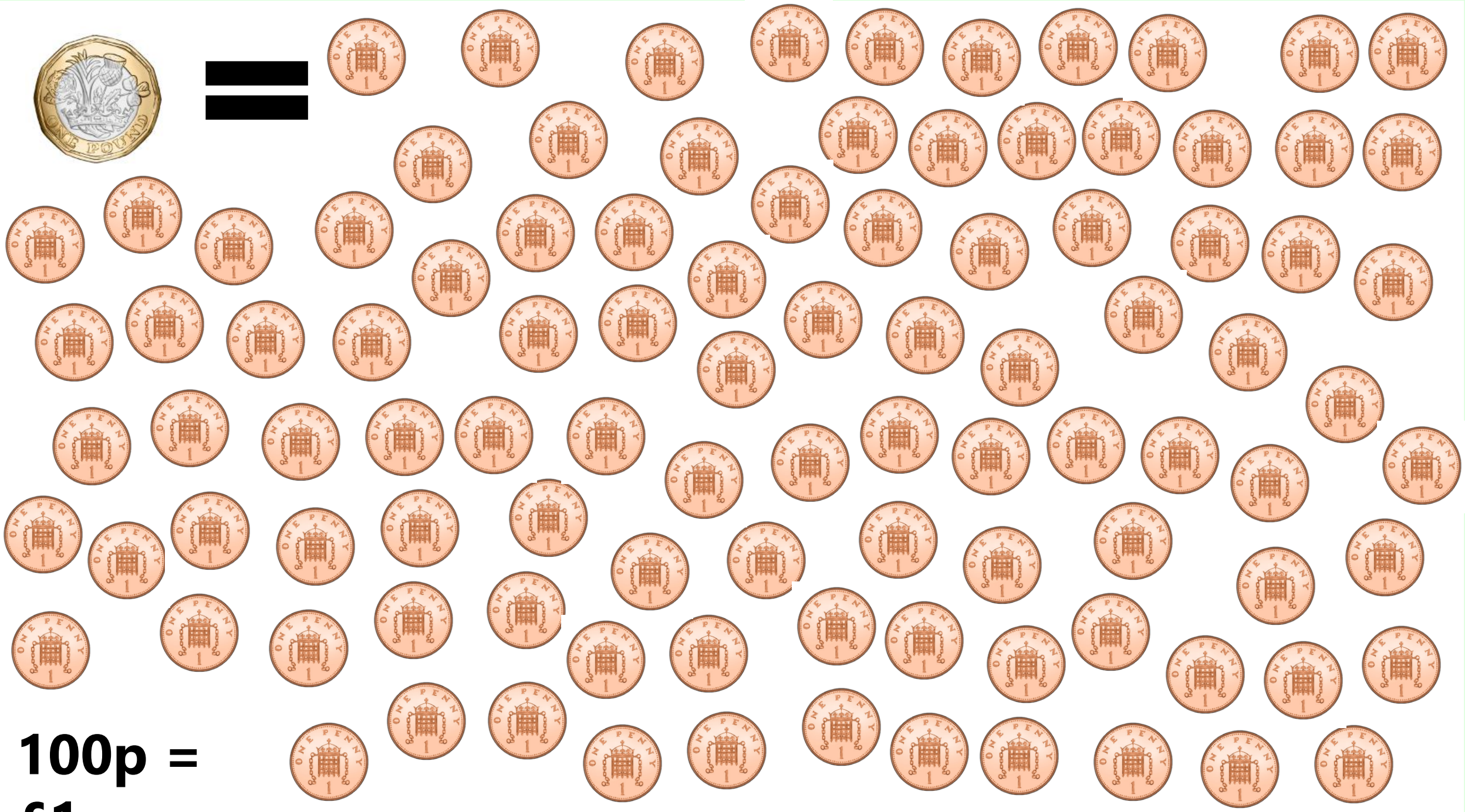

100p = £1

£2

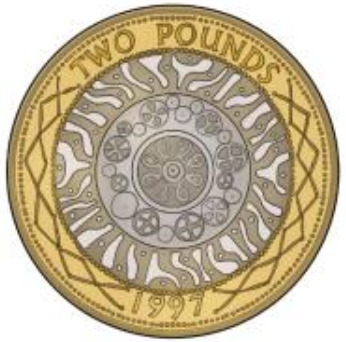

=

100p

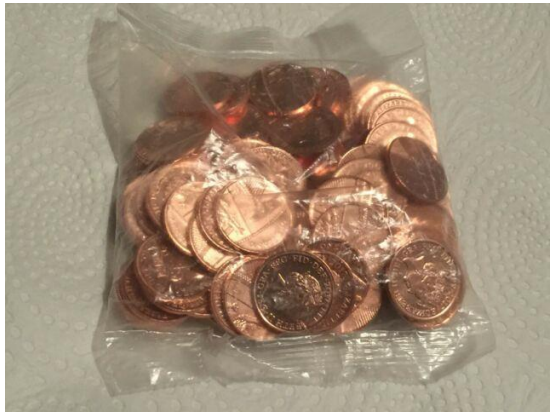

+

100p

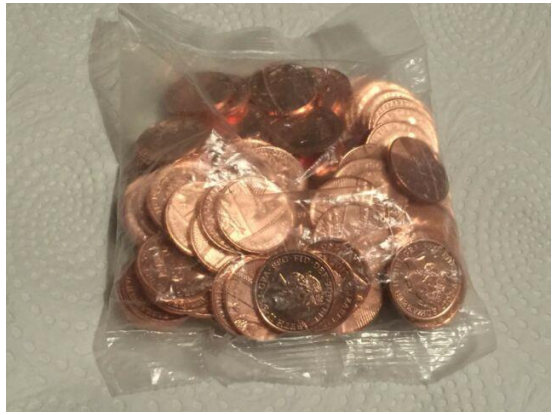

Practical

<u>I am thinking of a coin…</u>

I am silver

I am round

I am small

What coin am I?

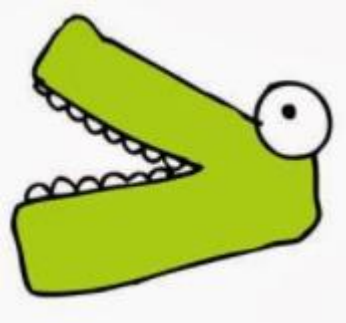

<u>I am thinking of a coin…</u>

I am big

I am round and silver

I have the highest value

I am also gold

What coin am I?

Comparing values

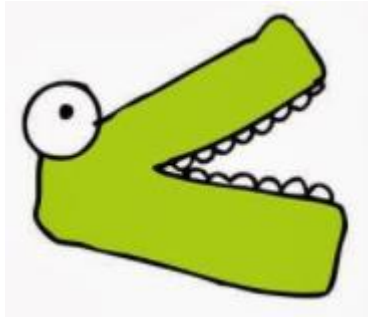

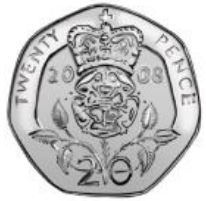

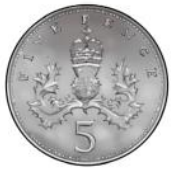

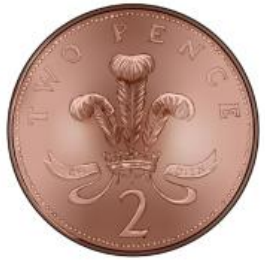

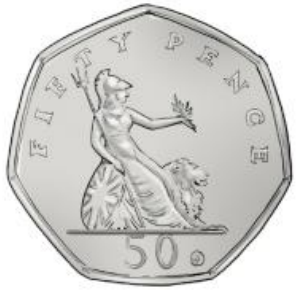

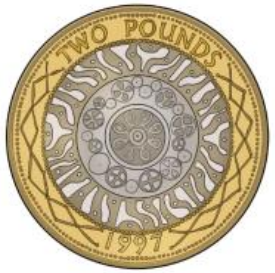

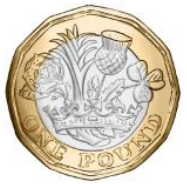

How much pocket money do I have?

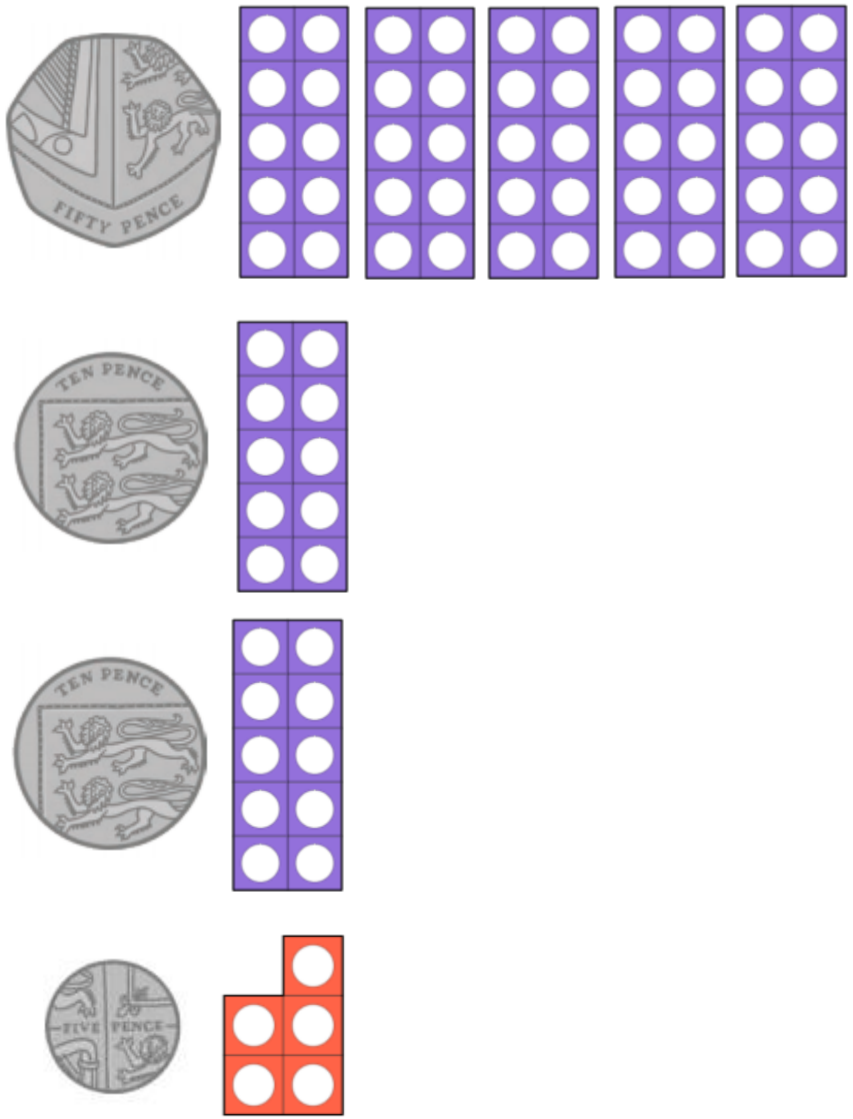

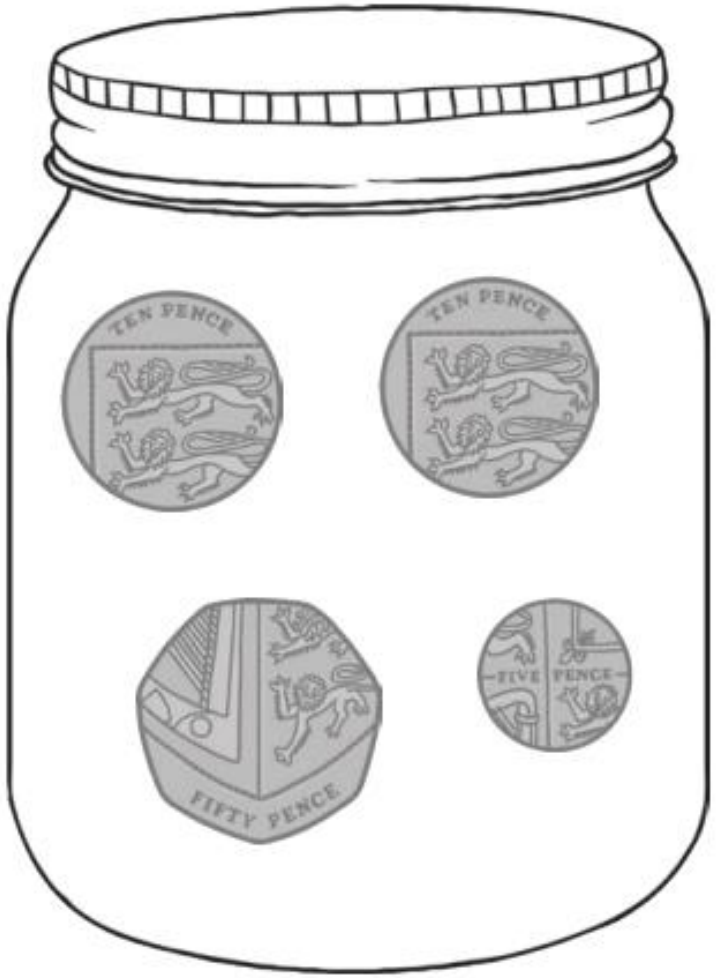

Wednesday

Making Money

Miss Owen, has completely forgotten how to order the coins in order of their value from lowest to highest.

Can you order your coins for me?

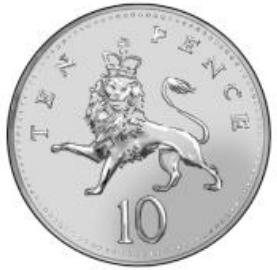

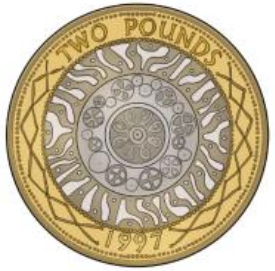

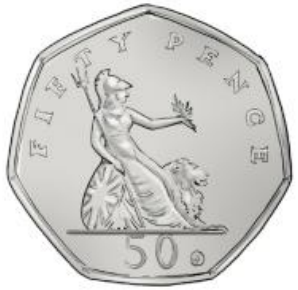

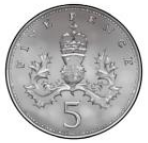

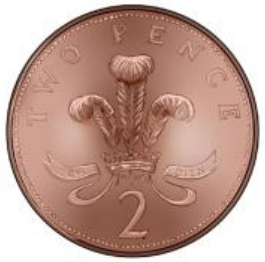

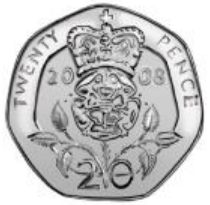

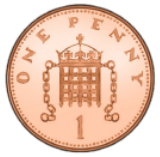

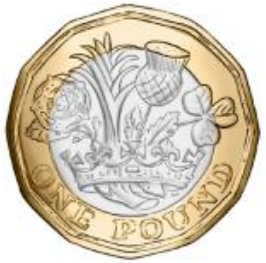

Isabelle has these coins…

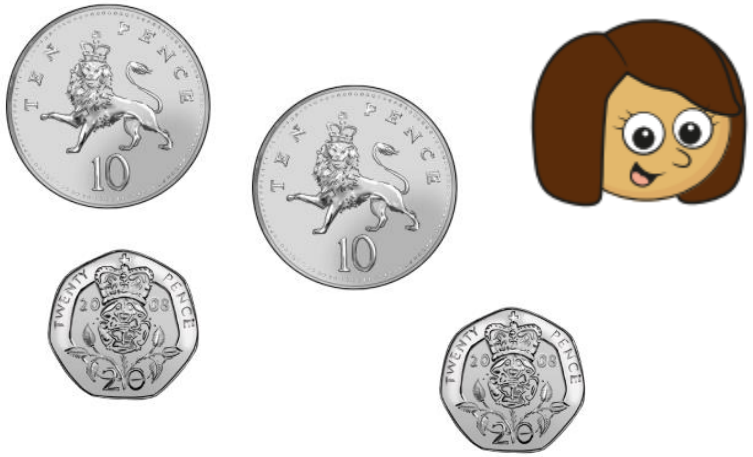

Isabelle thinks she has the most because she **more** coins than her brother.

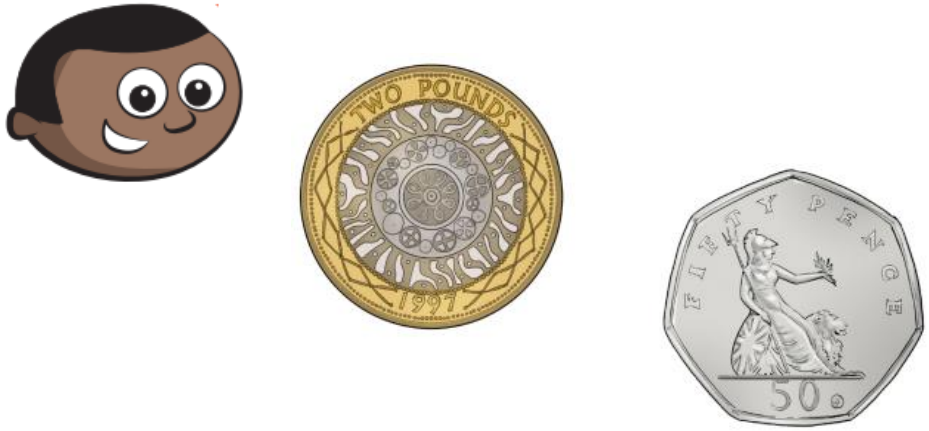

Freddie has these coins…

Freddie thinks he has the most money because he says his 2 coins are **worth more**.

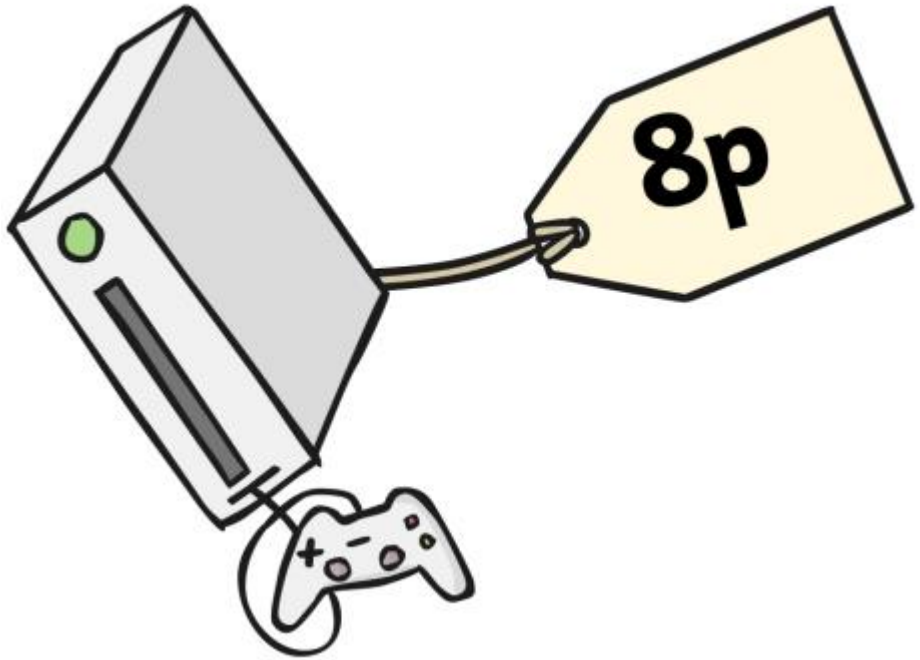

Who is right? Can you explain how you know?

Miss Owen really wants to buy this games console. Can you help her count out how much money she will need?

Miss Owen's Toy Superstore

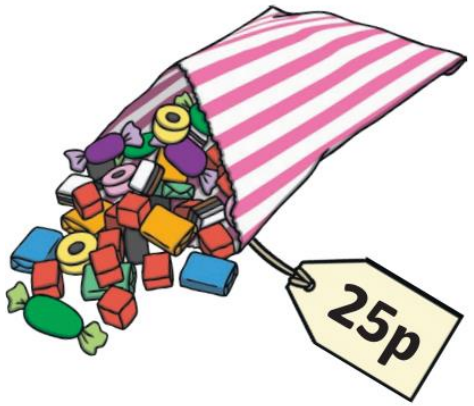

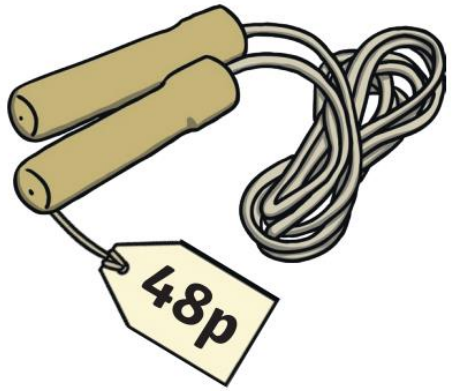

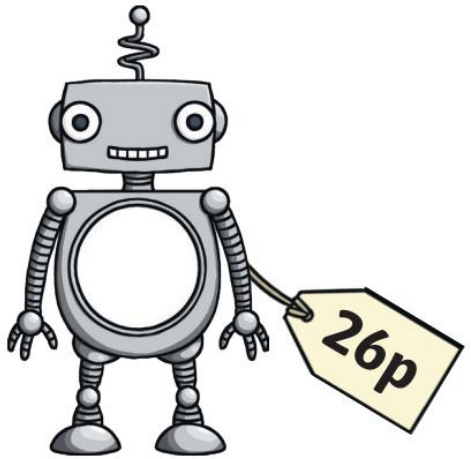

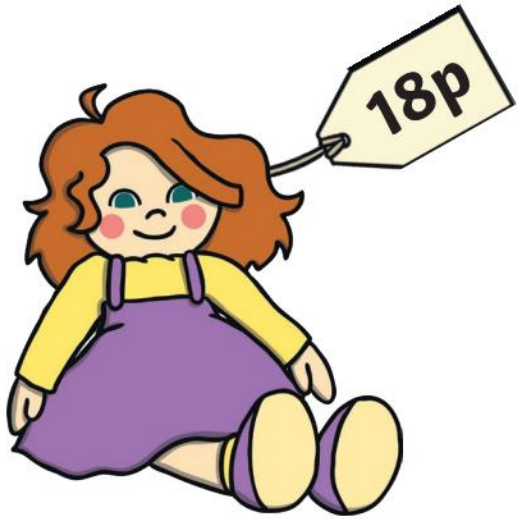

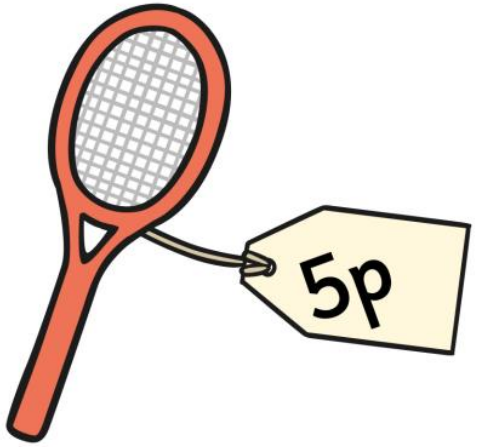

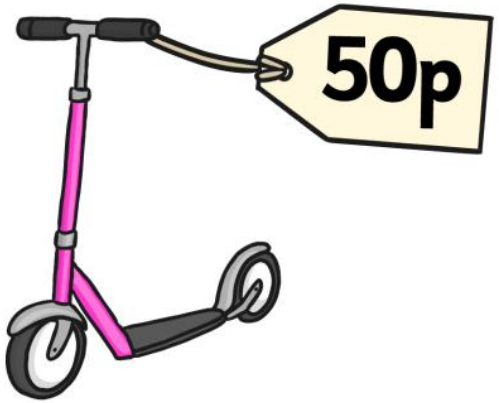

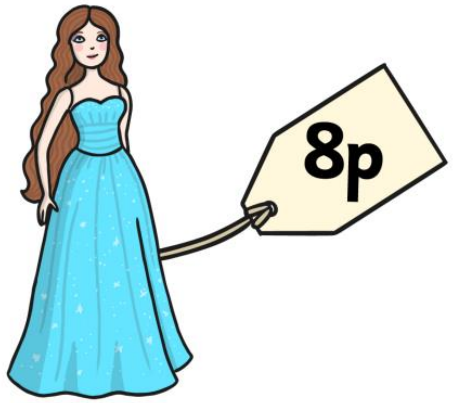