Y1 WALT: find $\frac{1}{2}$ or $\frac{1}{4}$ of an amount

I can 1) recognise one quarter as four equal parts 2)recognise that they must be equal 3)find quarter/half of an amount

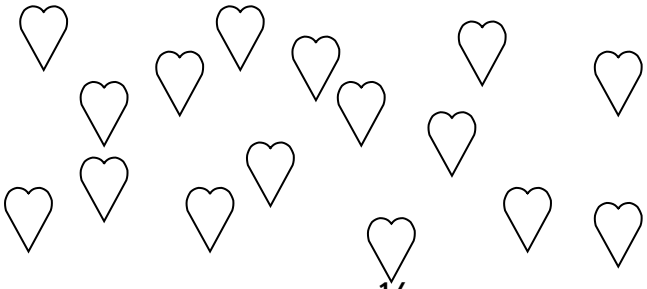

½_____

Number_____

¼_____

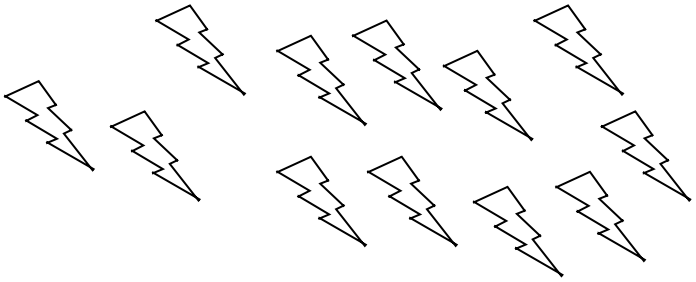

½_____

Number_____

¼_____

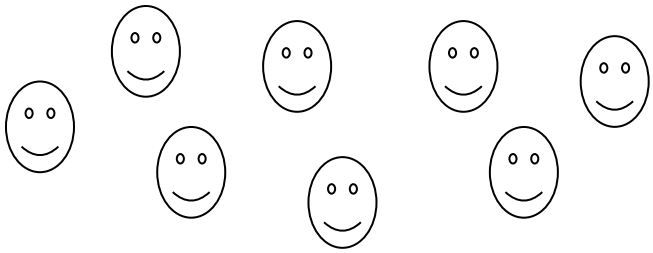

½_____

Number_____

¼_____

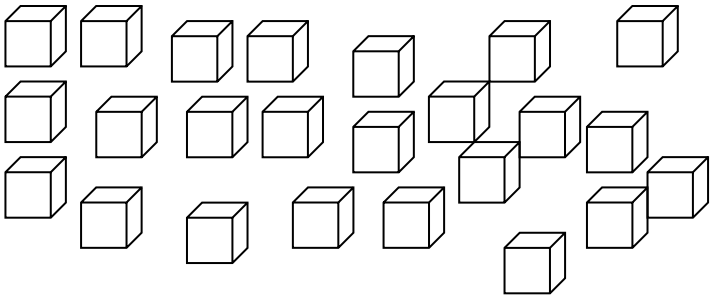

½_____

Number_____

¼_____

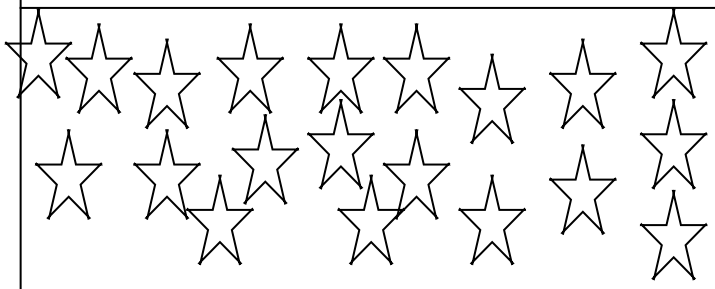

½_____

Number_____

¼_____

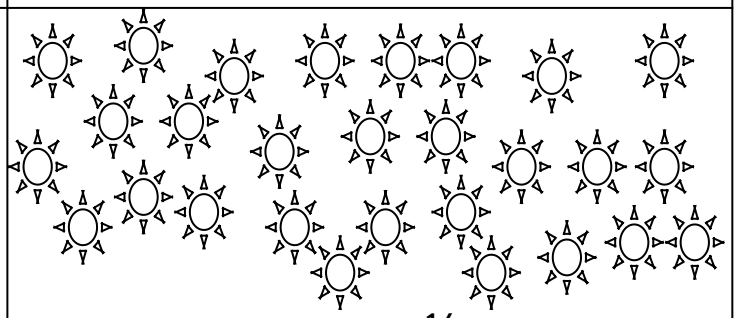

½_____

Number_____

¼_____