1 More 1 Less

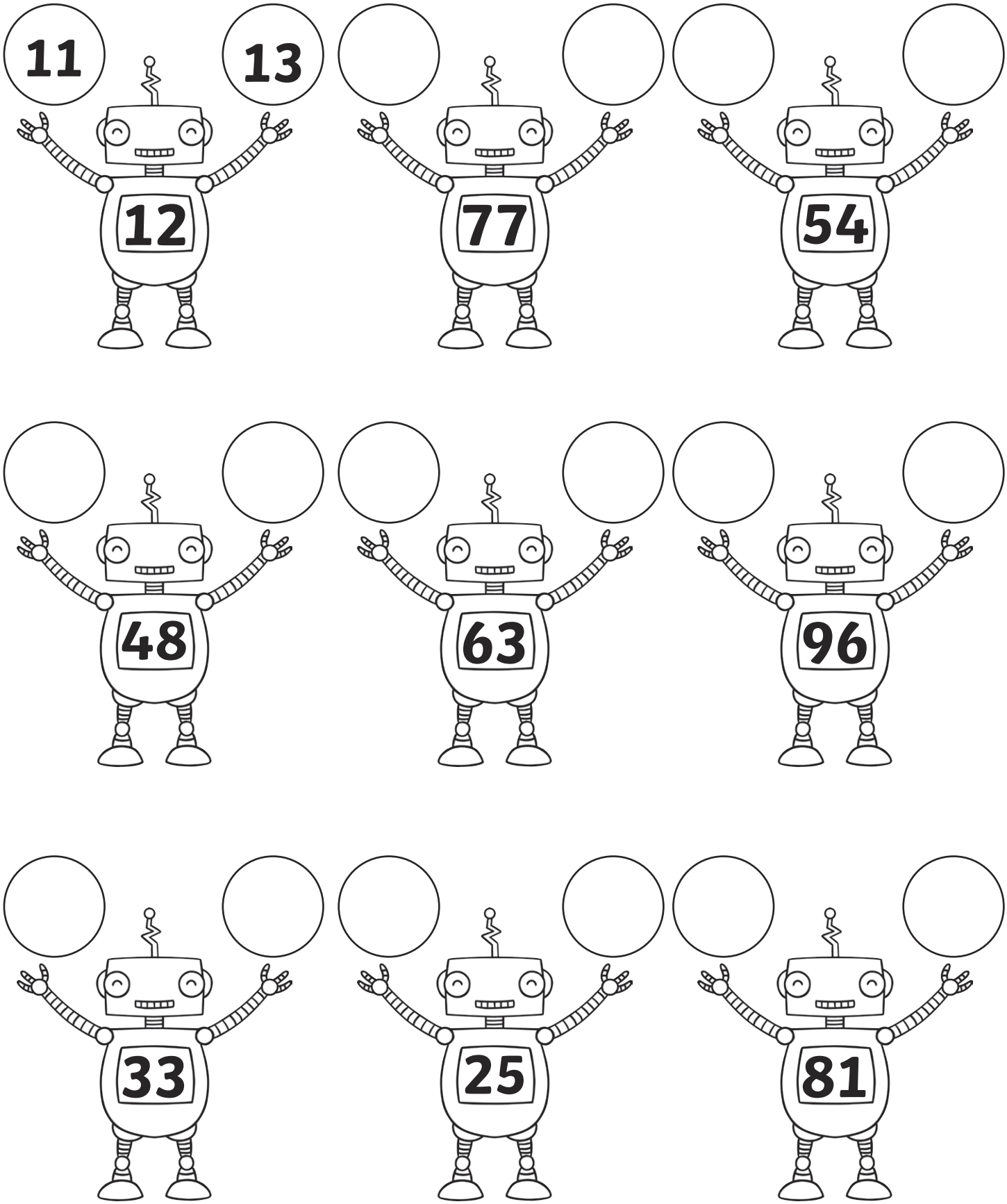

Can you find 1 more and 1 less than the number shown?

1 More 1 Less **Answers**

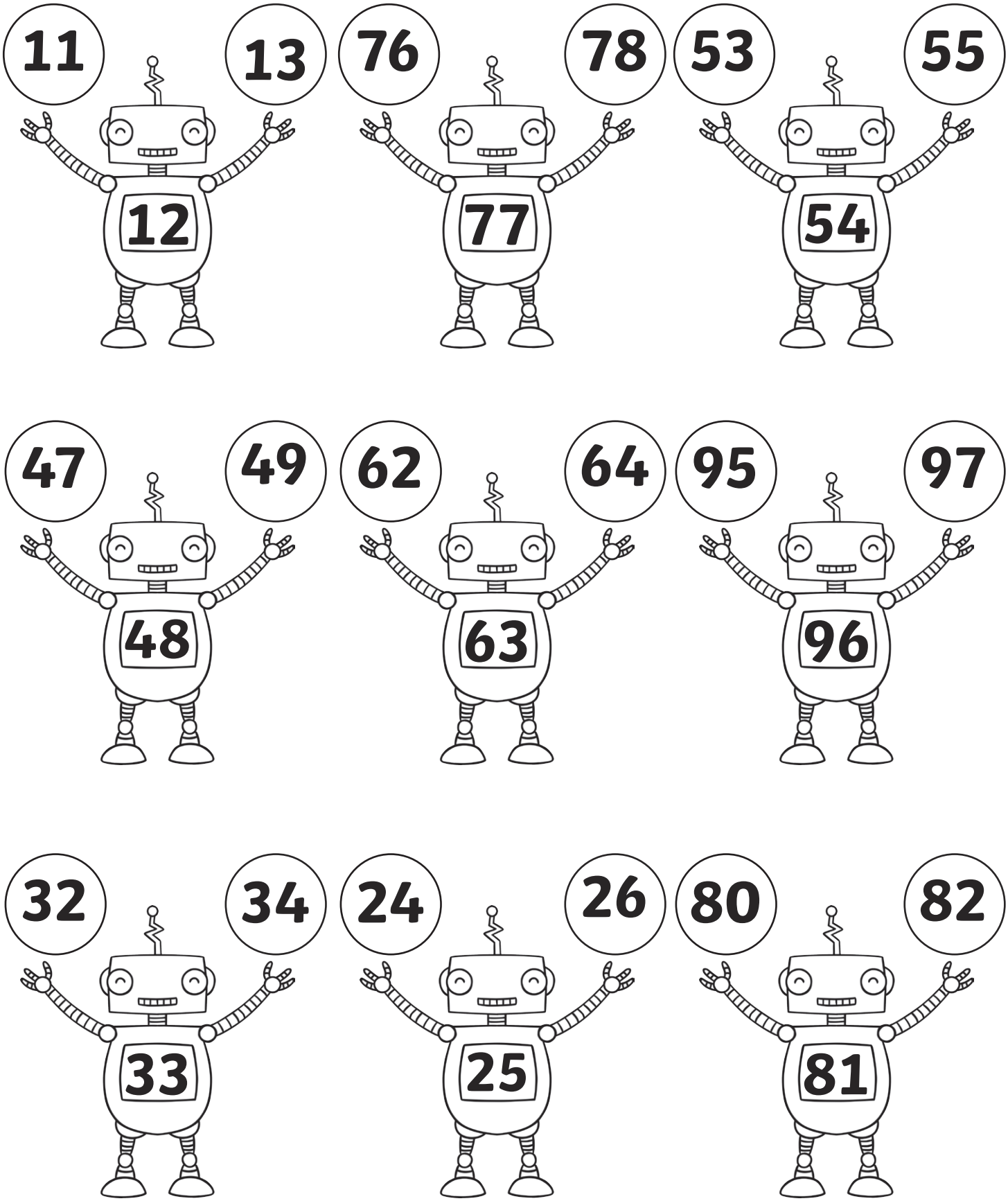