Count in 2s

Tuesday Maths

1 What are the numbers?

a)

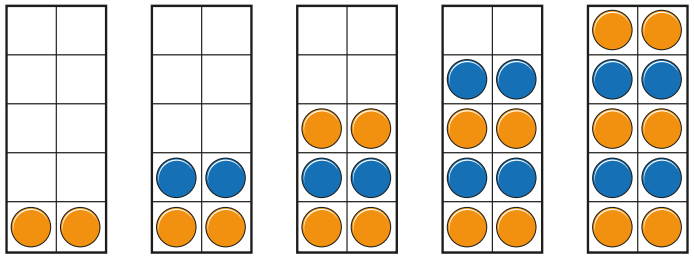

b)

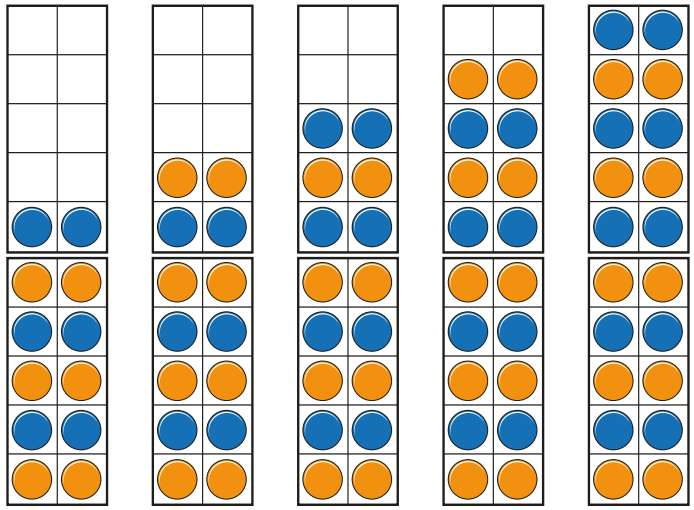

2

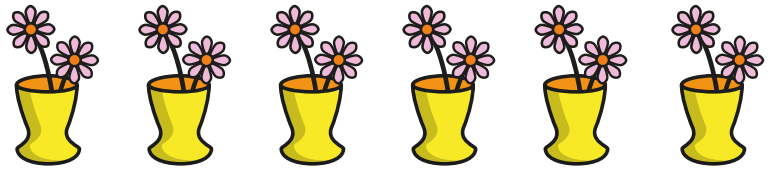

How many flowers are there?

There are ☐ flowers.

3

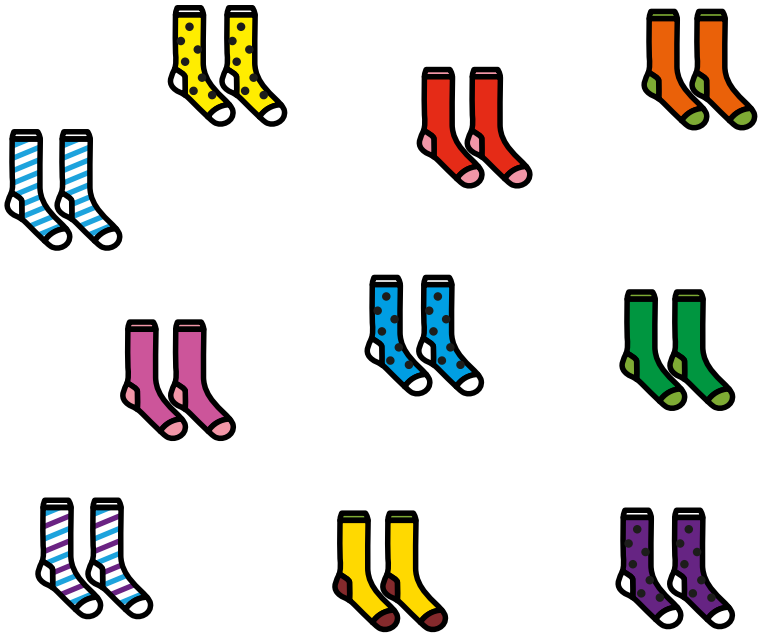

Circle 14 socks.

4 Fill in the missing numbers.

a)

0	2	4					

b)

18	16		12		8		

c)

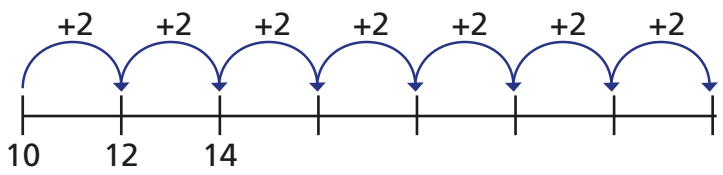

5 How far can you count up in 2s?

Work with a partner.

Can you count up to 50 together?

Now try counting down in 2s from 50

© White Rose Maths 2019