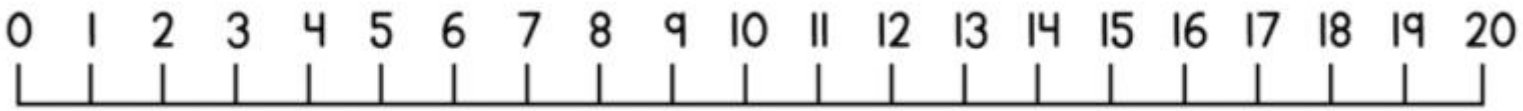

Tuesday – Level 2

1 more than 18 is _____

1 less than 27 is _____

1 more than 32 is _____

1 less than 48 is _____

1 more than 42 is _____

10 + 9 =

20 + 3 =

30 + 5 =

47 = 40 + ____

58 = 50 + ____

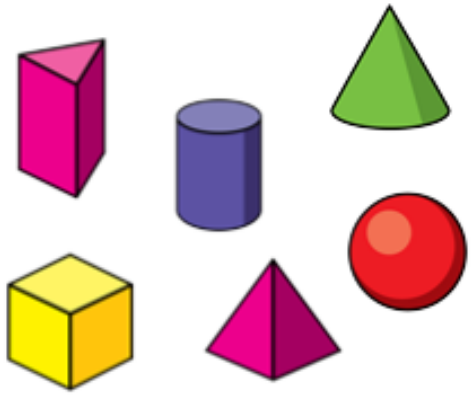

Circle the cone

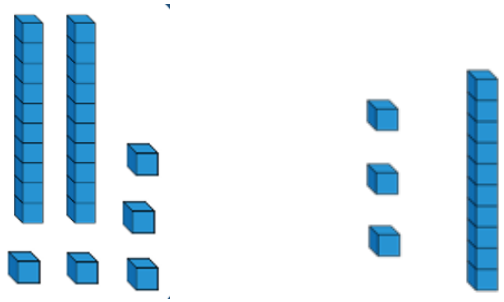

Circle the **smallest** amount

Match…

6 + 2	6
8 - 2	16
8 – 3	10
18 – 2	5
6 + 4	8

Write these numbers in words.

11 _____

10 _____

16 _____

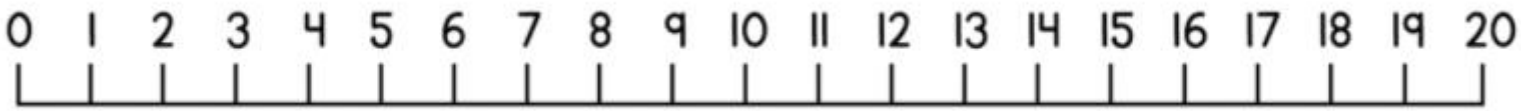

Tuesday - Level 3

38 is 1 more than _____

16 is 1 less than _____

30 is 1 more than _____

49 is 1 less than _____

18 - 8 =

27 - 7 =

34 - 30 =

40 = 42 - ____

6 = 56 - ____

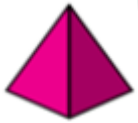

Complete the facts for this shape

Name:_____

Number of faces:_____

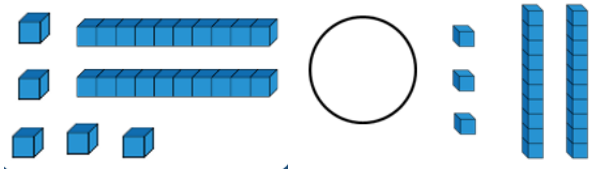

Compare the equipment using <, > or =

Match...

6 + 2	six
8 - 2	sixteen
8 - 3	ten
18 - 2	five
6 + 4	ten

Write these numbers in words.

19 _____

40 _____

32 _____

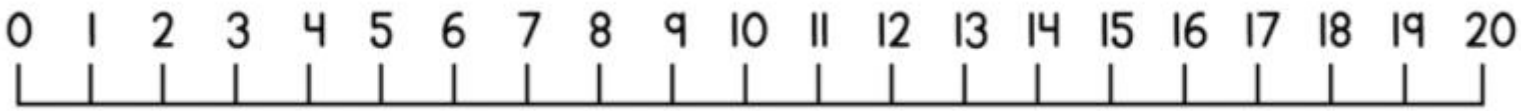

Tuesday Level 1

1 more than 6 is _____

1 **less** than 11 is _____

1 more than 14 is _____

1 **less** than 19 is _____

---

10 + 5 = _____

10 + 6 = _____

10 + 7 = _____

10 + 8 = _____

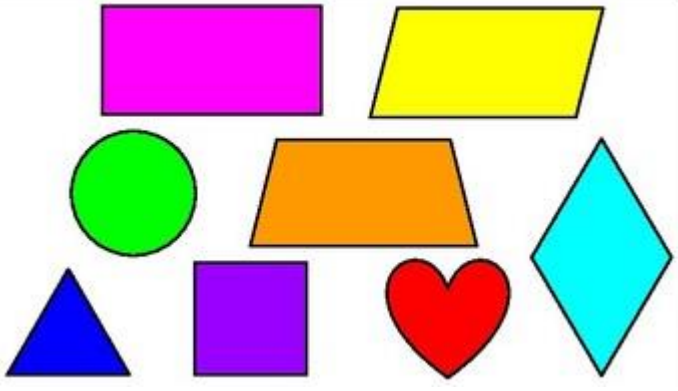

Find the square

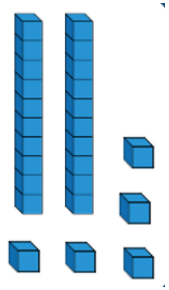

How many?

_____

Match…

6 + 2	2
3 - 2	8
5 – 3	1
3 + 2	7
3 + 4	5

Match…

6	ten
10	two
3	six
2	three

0 0 0 0 0

1 1 1 1 1

2 2 2 2 2

3 3 3 3 3

4 4 4 4 4

5 5 5 5 5

6 6 6 6 6

7 7 7 7 7

8 8 8 8 8

9 9 9 9 9