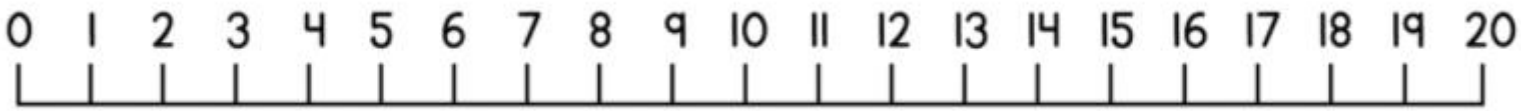

Wednesday – Level 2

1 more than 15 is _____

1 less than 29 is _____

1 more than 39 is _____

1 less than 41 is _____

1 more than 45 is _____

10 + 2 =

20 + 9 =

30 + 10 =

41 = 40 + ____

32 = 2 + ____

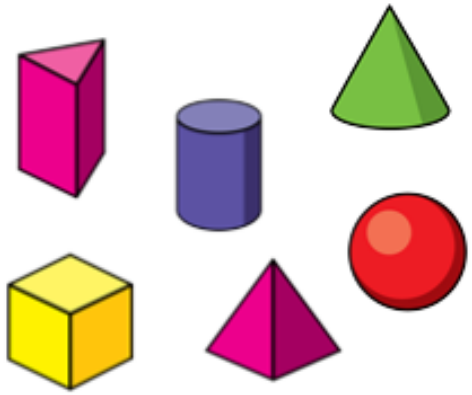

Circle the cylinder

Match…

16 + 2	4
18 - 2	18
8 – 4	10
6 – 2	4
5 + 5	16

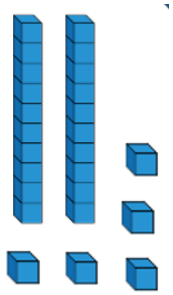

Circle the **smallest** amount

Write these numbers in words.

13 _____

5 _____

14 _____

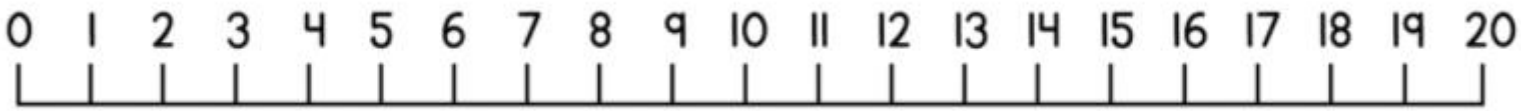

Wednesday - Level 3

thirsty two is 1 more than

_____

nineteen is one less than

_____

fifty is 1 more than

_____

18 - 8 =

27 - 7 =

34 - 30 =

40 = 42 - ____

6 = 56 - ____

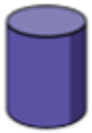

Complete the facts for this shape

Name:_____

Number of faces:_____

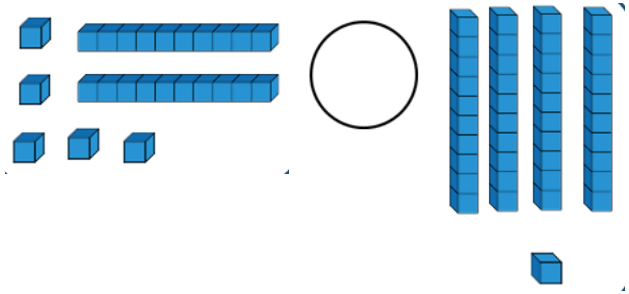

Compare the equipment using <, > or =

Match...

16 + 2	fifteen
18 - 2	sixteen
18 – 3	eighteen
18 – 12	twenty
16 + 4	six

Write these numbers in words.

36 _____

22 _____

65 _____

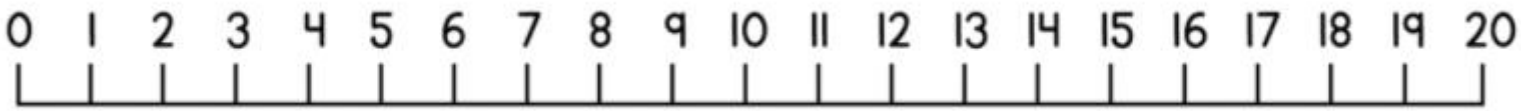

Wednesday Level 1

1 more than 12 is _____

1 **less** than 13 is _____

1 more than 19 is _____

1 **less** than 14 is _____

---

10 + 7 = _____

10 + 3 = _____

10 + 9 = _____

10 + 0 = _____

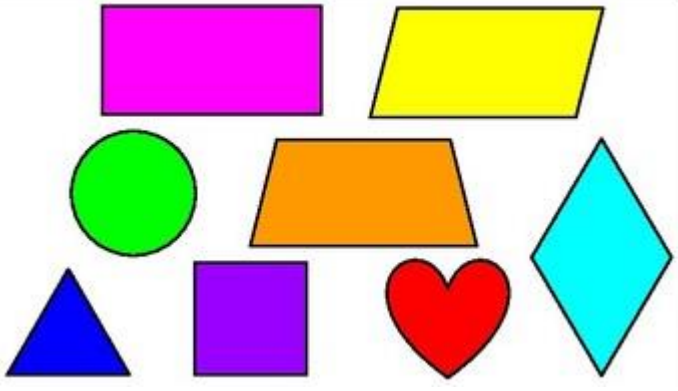

Find the rectangle

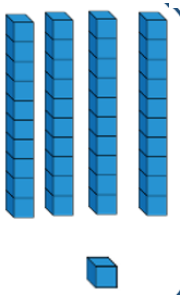

How many?

_____

Match…

5 + 2	7
4 - 2	4
3 – 3	2
2 + 2	0
4 + 1	5

Match…

5	five
4	nine
0	four
9	zero

0 0 0 0 0

1 1 1 1 1

2 2 2 2 2

3 3 3 3 3

4 4 4 4 4

5 5 5 5 5

6 6 6 6 6

7 7 7 7 7

8 8 8 8 8

9 9 9 9 9