Year 2 – Maths – Lesson 1
LO – To add a two-digit number to a two-digit number

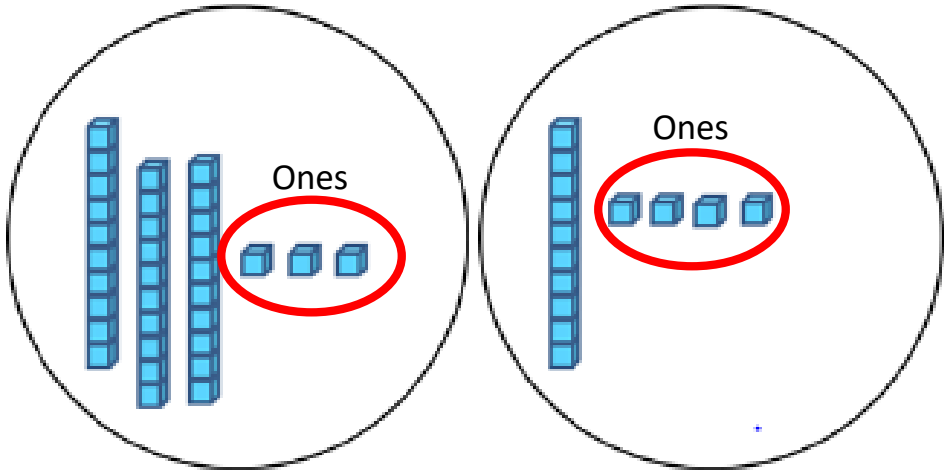

How many altogether?

32 + 14 = _____

Here we have 3 tens and 1 ten which is 4 tens.
30 + 10 = 40
Then we have three ones and four ones.
3 + 4 = 7

Altogether 40 + 7 = 47

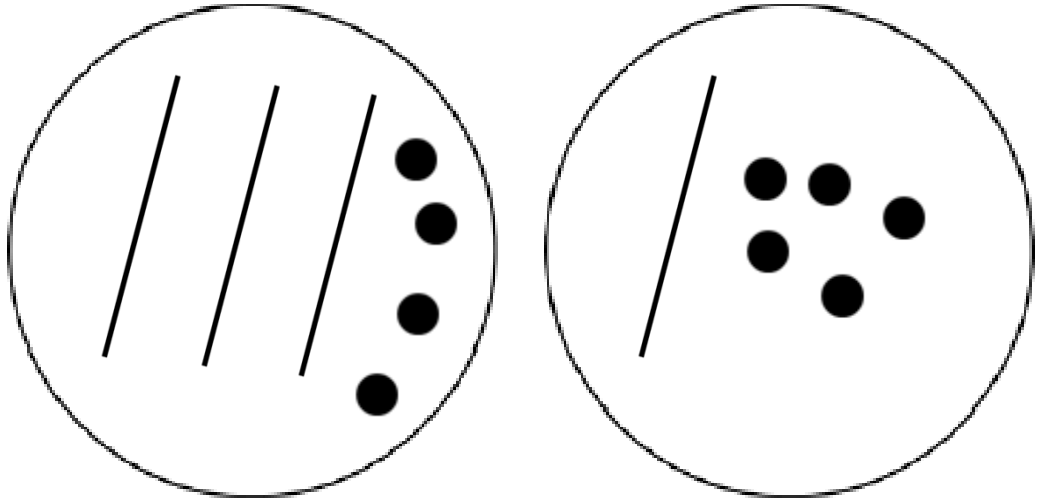

34 + 15 = _____

Here we have 3 tens and 1 ten which is 4 tens.
30 + 10 = 40
Then we have four ones and five ones.
4 + 5 = 9

Altogether 40 + 9 = 49

Task 2: Complete and write the number sentences.
You will need to count the total in each circle and add them all together.
You can use the 100s square if you need.

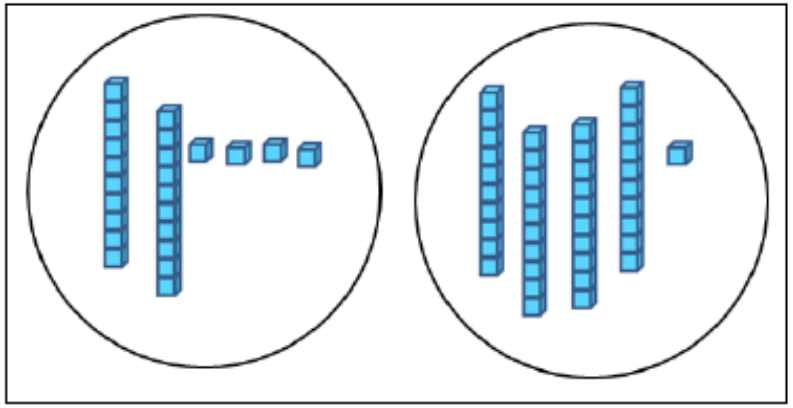

23 + 41 = _____

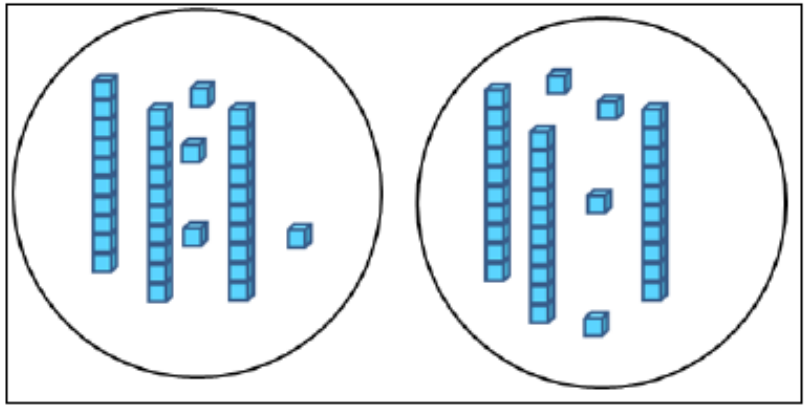

_____ + _____ = _____

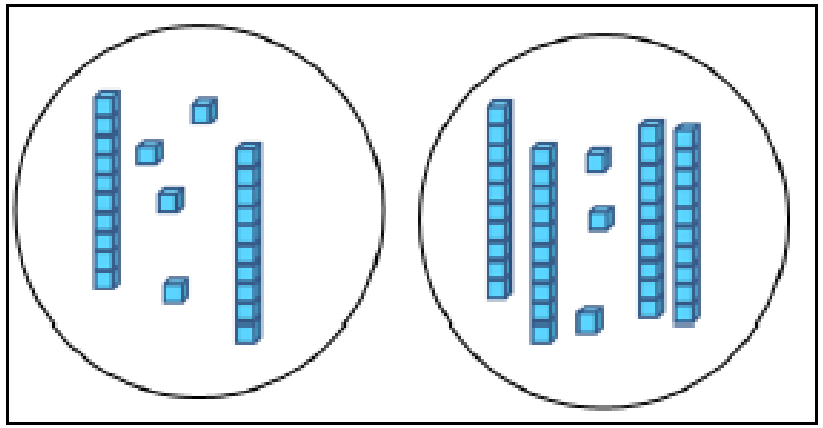

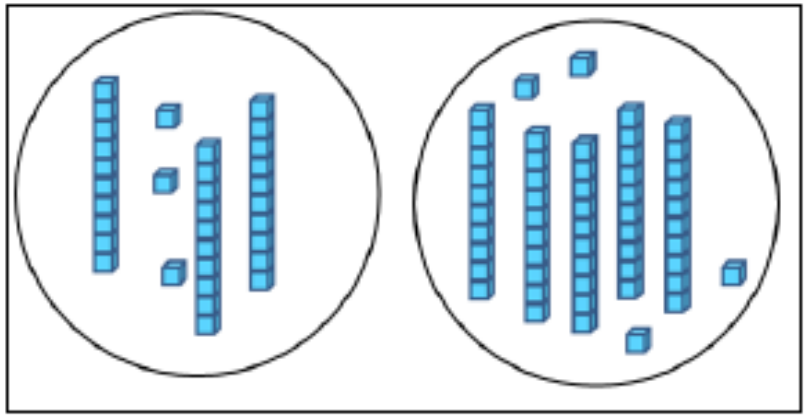

1	2	3	4	5	6	7	8	9	10
11	12	13	14	15	16	17	18	19	20
21	22	23	24	25	26	27	28	29	30
31	32	33	34	35	36	37	38	39	40
41	42	43	44	45	46	47	48	49	50
51	52	53	54	55	56	57	58	59	60
61	62	63	64	65	66	67	68	69	70
71	72	73	74	75	76	77	78	79	80
81	82	83	84	85	86	87	88	89	90
91	92	93	94	95	96	97	98	99	100